Trovare gli angoli mancanti

Nome:

Trova il valore dell'angolo 'A' e dell'angolo 'B'.

1)

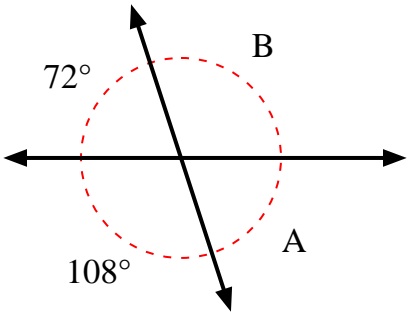

2)

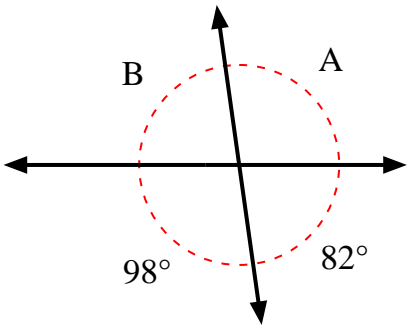

3)

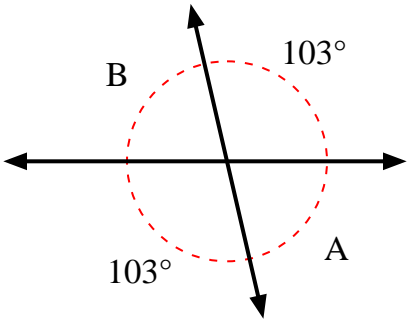

4)

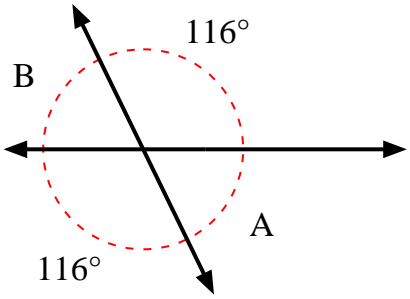

5)

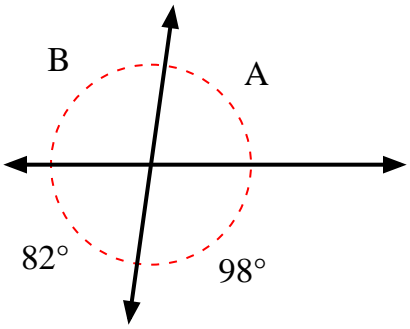

6)

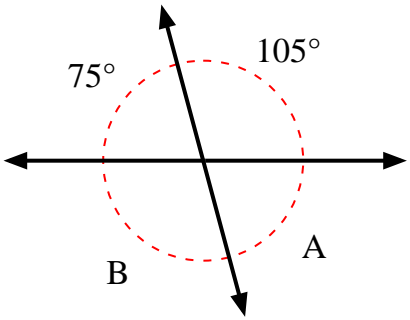

7)

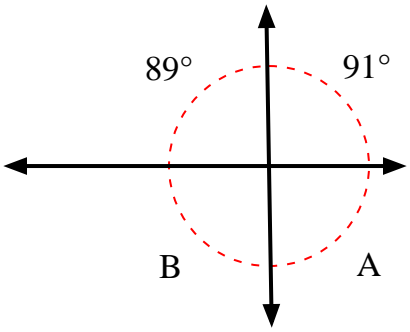

8)

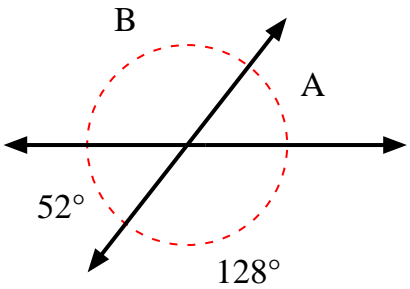

Risposte

1. _____ _____
2. _____ _____
3. _____ _____
4. _____ _____
5. _____ _____
6. _____ _____
7. _____ _____
8. _____ _____

1-8	88	75	63	50	38	25	13	0

Trovare gli angoli mancanti

Nome: **Soluzioni**

Trova il valore dell'angolo 'A' e dell'angolo 'B'.

1)

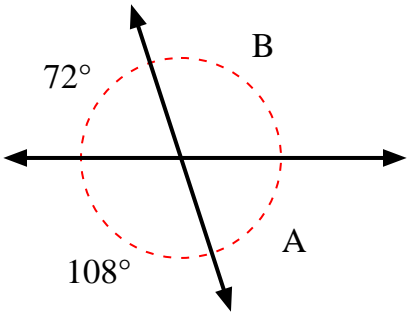

2)

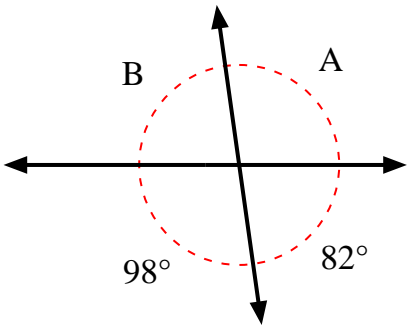

3)

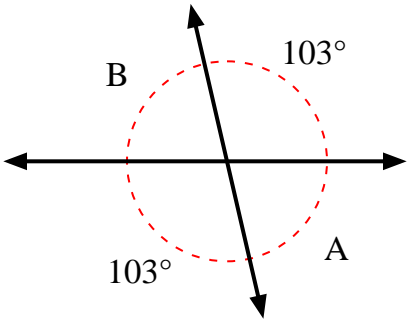

4)

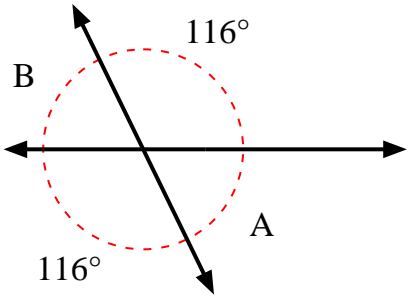

5)

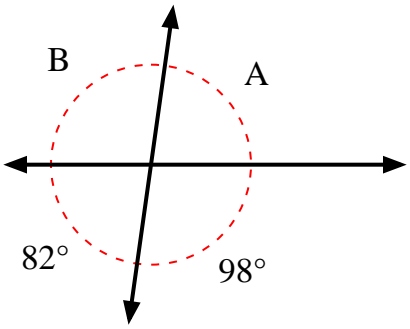

6)

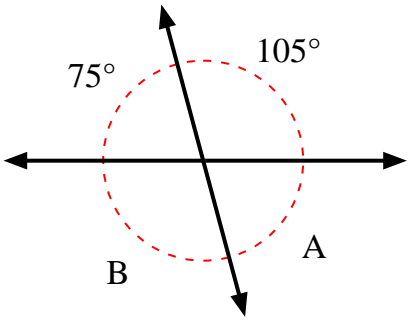

7)

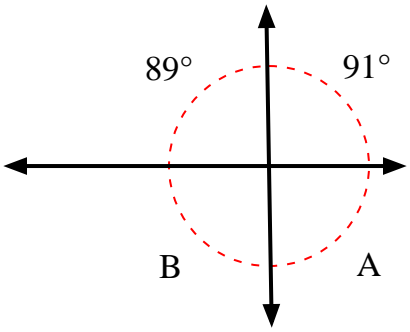

8)

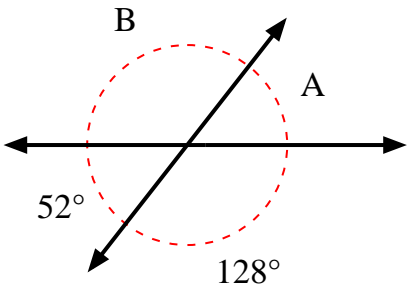

Risposte

1.	72°	108°
2.	98°	82°
3.	77°	77°
4.	64°	64°
5.	82°	98°
6.	75°	105°
7.	89°	91°
8.	52°	128°

1-8	88	75	63	50	38	25	13	0