Moltiplicare i decimali (Visivamente)

Nome:

Usa il modello visivo per risolvere ogni problema.

1) $0{,}2 \times 0{,}8 =$

2) $0{,}1 \times 0{,}5 =$

3) $0{,}3 \times 0{,}8 =$

4) $0{,}4 \times 0{,}5 =$

5) $0{,}6 \times 0{,}8 =$

6) $0{,}9 \times 0{,}5 =$

7) $0{,}5 \times 0{,}6 =$

8) $0{,}9 \times 0{,}3 =$

9) $0{,}5 \times 0{,}4 =$

10) $0{,}2 \times 0{,}1 =$

11) $0{,}5 \times 0{,}5 =$

12) $0{,}8 \times 0{,}9 =$

13) $0{,}1 \times 0{,}7 =$

14) $0{,}2 \times 0{,}4 =$

15) $0{,}9 \times 0{,}9 =$

Risposte

1. _____
2. _____
3. _____
4. _____
5. _____
6. _____
7. _____
8. _____
9. _____
10. _____
11. _____
12. _____
13. _____
14. _____
15. _____

1-10	93	87	80	73	67	60	53	47	40	33
11-15	27	20	13	7	0					

Moltiplicare i decimali (Visivamente) Nome: **Soluzioni**

Usa il modello visivo per risolvere ogni problema.

1)

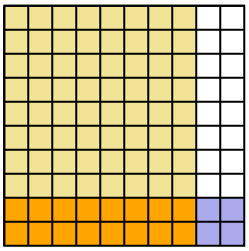

0,2 × 0,8 =

2)

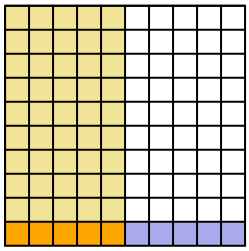

0,1 × 0,5 =

3)

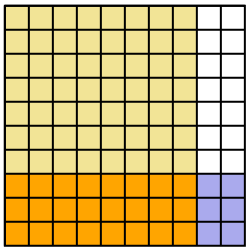

0,3 × 0,8 =

4)

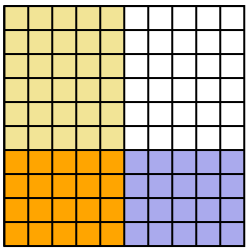

0,4 × 0,5 =

5)

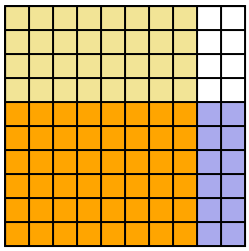

0,6 × 0,8 =

6)

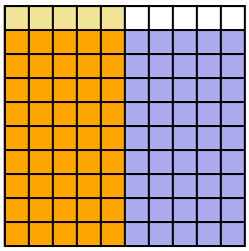

0,9 × 0,5 =

7)

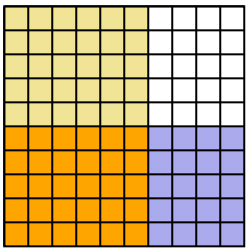

0,5 × 0,6 =

8)

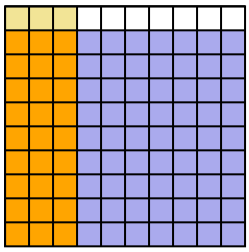

0,9 × 0,3 =

9)

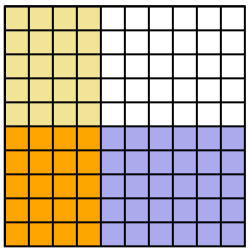

0,5 × 0,4 =

10)

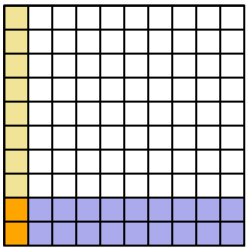

0,2 × 0,1 =

11)

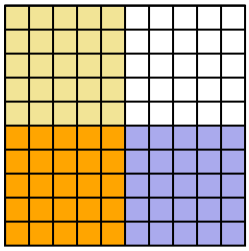

0,5 × 0,5 =

12)

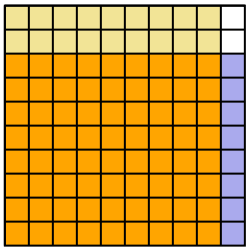

0,8 × 0,9 =

13)

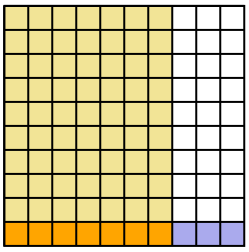

0,1 × 0,7 =

14)

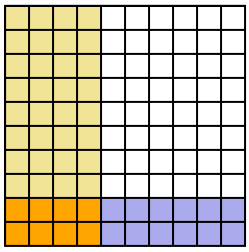

0,2 × 0,4 =

15)

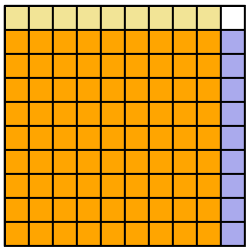

0,9 × 0,9 =

Risposte

1. $^{16}/_{100}$ = 0,16
2. $^{5}/_{100}$ = 0,05
3. $^{24}/_{100}$ = 0,24
4. $^{20}/_{100}$ = 0,2
5. $^{48}/_{100}$ = 0,48
6. $^{45}/_{100}$ = 0,45
7. $^{30}/_{100}$ = 0,3
8. $^{27}/_{100}$ = 0,27
9. $^{20}/_{100}$ = 0,2
10. $^{2}/_{100}$ = 0,02
11. $^{25}/_{100}$ = 0,25
12. $^{72}/_{100}$ = 0,72
13. $^{7}/_{100}$ = 0,07
14. $^{8}/_{100}$ = 0,08
15. $^{81}/_{100}$ = 0,81

1-10	93	87	80	73	67	60	53	47	40	33
11-15	27	20	13	7	0					