Abbina le addizioni

Nome:

Esprimi il problema visivo come un'equazione con risposta.

1)

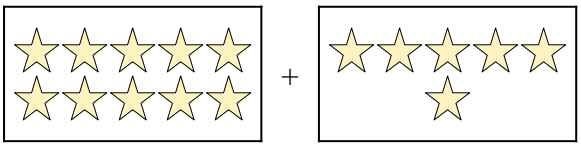

2)

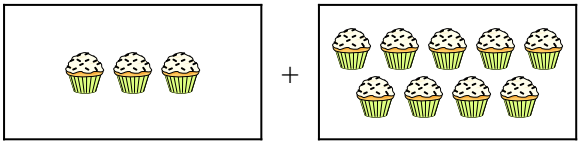

3)

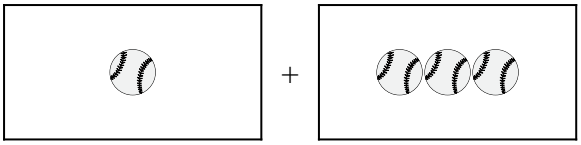

4)

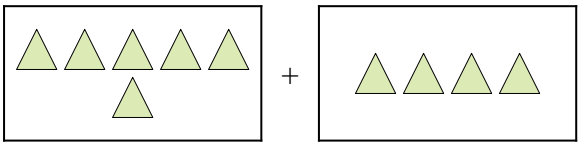

5)

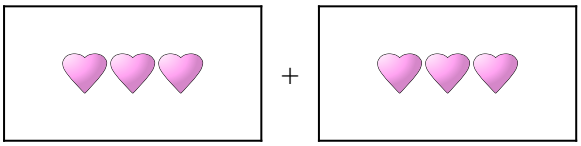

6)

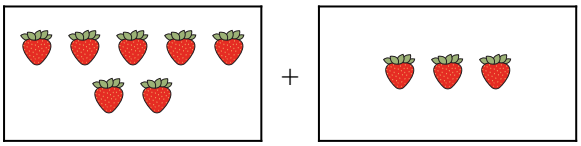

7)

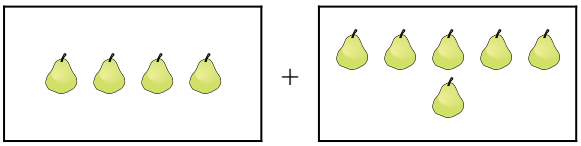

8)

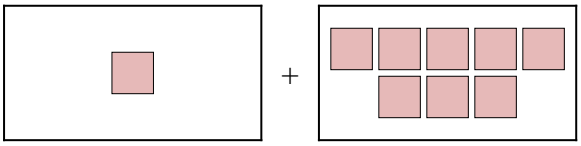

9)

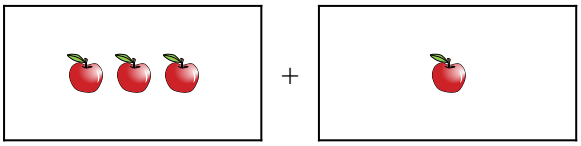

10)

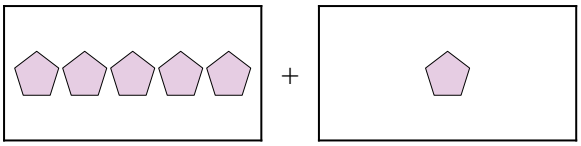

Risposte

1. _____
2. _____
3. _____
4. _____
5. _____
6. _____
7. _____
8. _____
9. _____
10. _____

1-10	90	80	70	60	50	40	30	20	10	0

Abbina le addizioni

Nome: **Soluzioni**

Esprimi il problema visivo come un'equazione con risposta.

1)

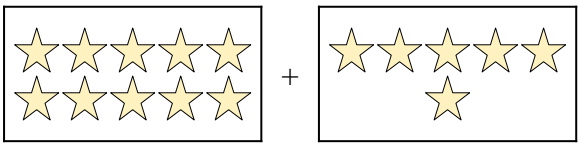

2)

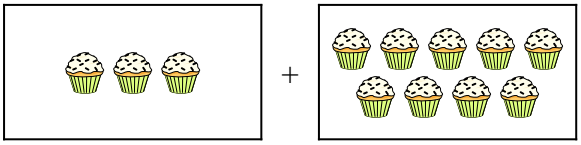

3)

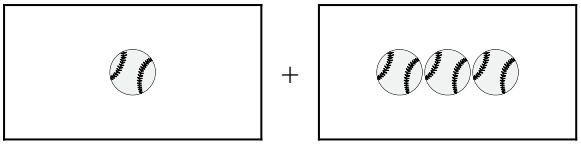

4)

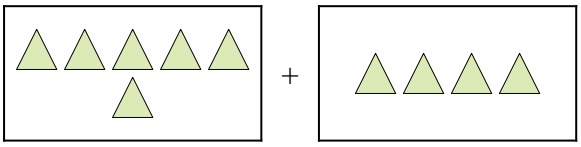

5)

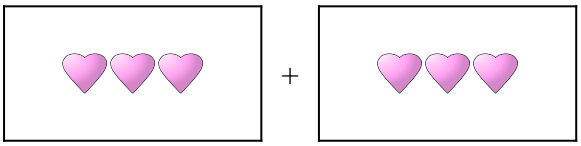

6)

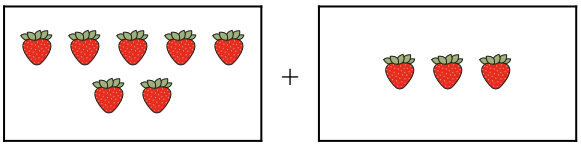

7)

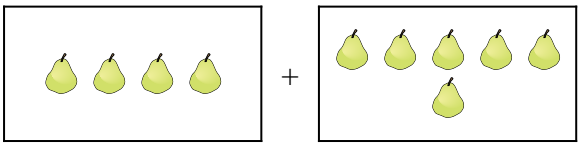

8)

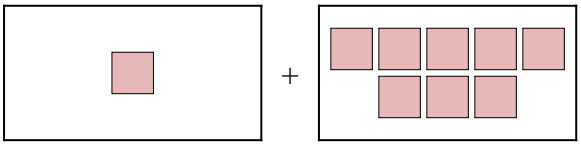

9)

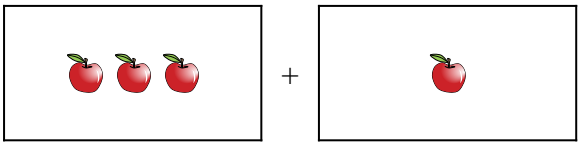

10)

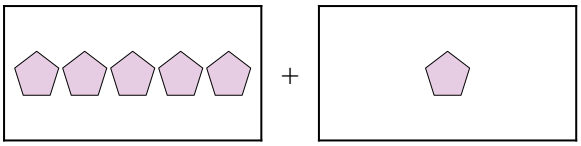

Risposte

1. **10 + 6 = 16**
2. **3 + 9 = 12**
3. **1 + 3 = 4**
4. **6 + 4 = 10**
5. **3 + 3 = 6**
6. **7 + 3 = 10**
7. **4 + 6 = 10**
8. **1 + 8 = 9**
9. **3 + 1 = 4**
10. **5 + 1 = 6**

1-10	90	80	70	60	50	40	30	20	10	0