Abbina le addizioni

Nome:

Esprimi il problema visivo come un'equazione con risposta.

1)

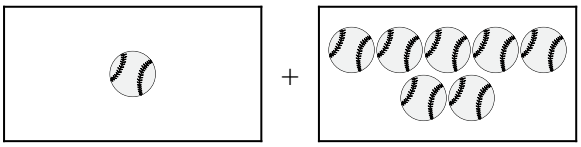

2)

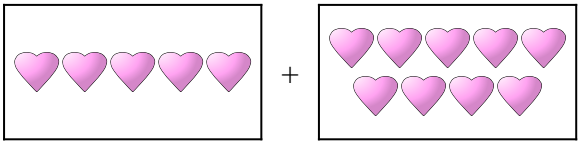

3)

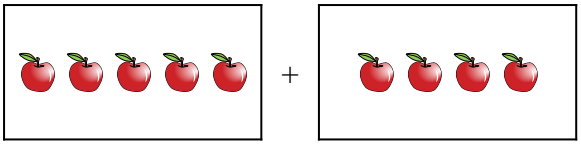

4)

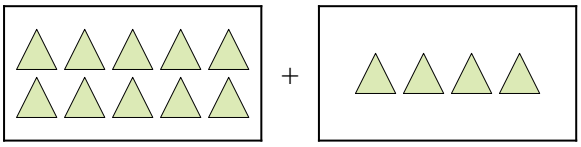

5)

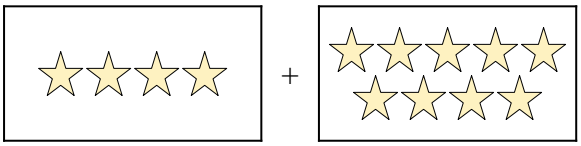

6)

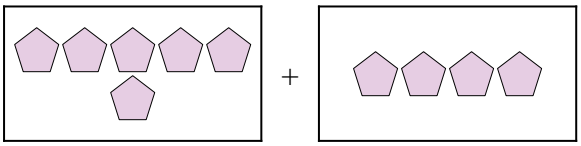

7)

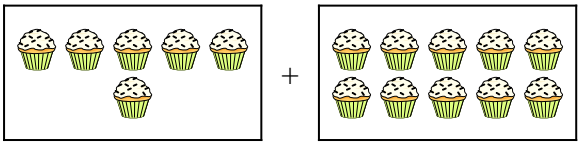

8)

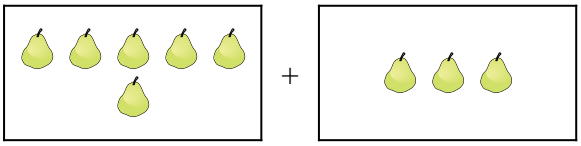

9)

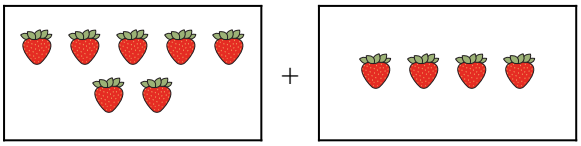

10)

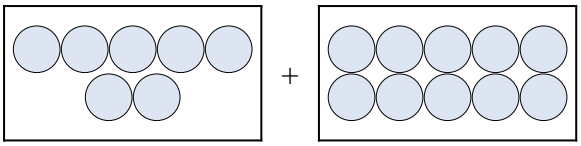

Risposte

1. _____
2. _____
3. _____
4. _____
5. _____
6. _____
7. _____
8. _____
9. _____
10. _____

1-10	90	80	70	60	50	40	30	20	10	0

Abbina le addizioni

Nome: **Soluzioni**

Esprimi il problema visivo come un'equazione con risposta.

1)

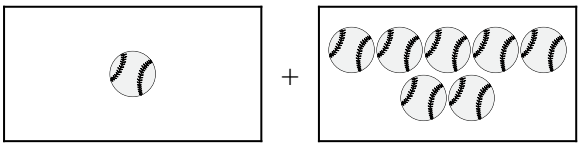

2)

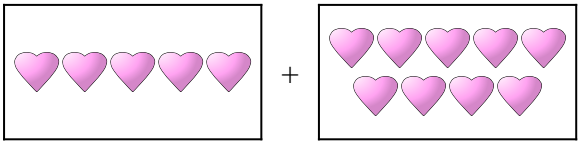

3)

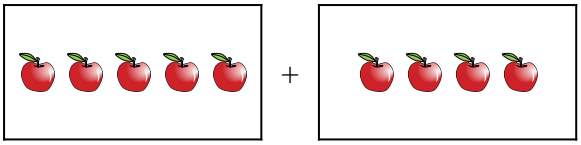

4)

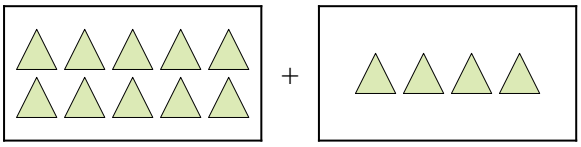

5)

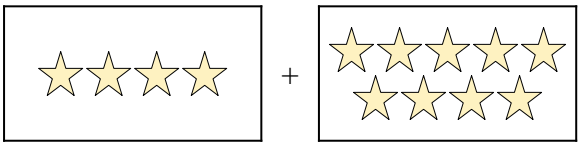

6)

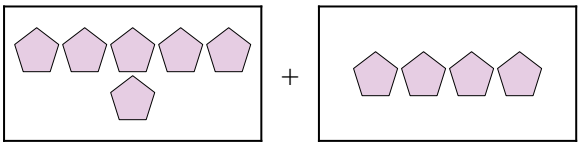

7)

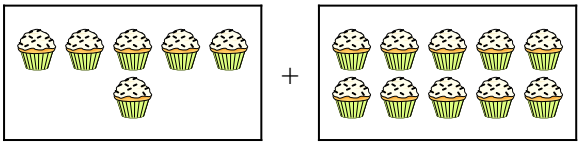

8)

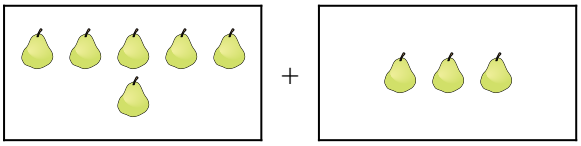

9)

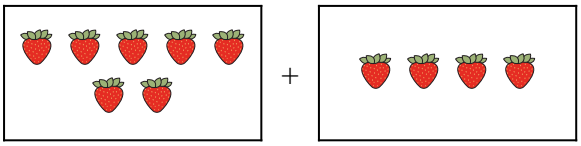

10)

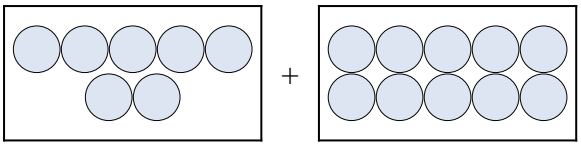

Risposte

1. **1 + 7 = 8**
2. **5 + 9 = 14**
3. **5 + 4 = 9**
4. **10 + 4 = 14**
5. **4 + 9 = 13**
6. **6 + 4 = 10**
7. **6 + 10 = 16**
8. **6 + 3 = 9**
9. **7 + 4 = 11**
10. **7 + 10 = 17**

1-10	90	80	70	60	50	40	30	20	10	0