Identifica la suddivisione delle forme

Nome:

Determina quale scelta (scelte) mostri la forma suddivisa in modo che ogni parte abbia la stessa area. Se nessuna, scrivi 'nessuna'.

1) A. 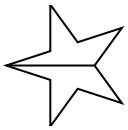 B. 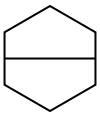 C. 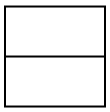 D. 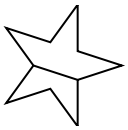

2) A. 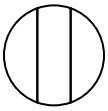 B. 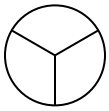 C. 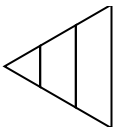 D. 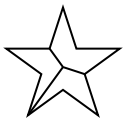

3) A. 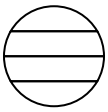 B. 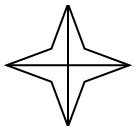 C. 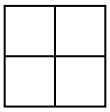 D. 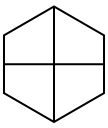

4) A. 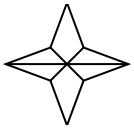 B. 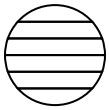 C. 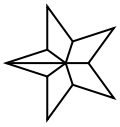 D. 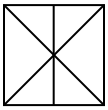

5) A. 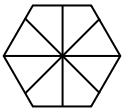 B. 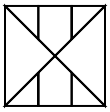 C. 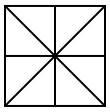 D. 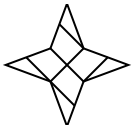

6) A. 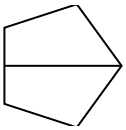 B. 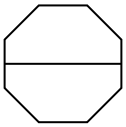 C. 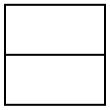 D. 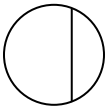

7) A. 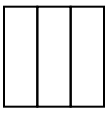 B. 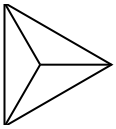 C. 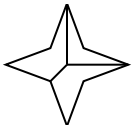 D. 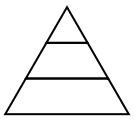

8) A. 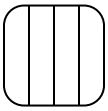 B. 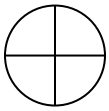 C. 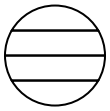 D. 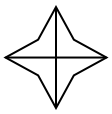

Risposte

1. _____
2. _____
3. _____
4. _____
5. _____
6. _____
7. _____
8. _____

1-8	88	75	63	50	38	25	13	0

Identifica la suddivisione delle forme

Nome: **Soluzioni**

Determina quale scelta (scelte) mostri la forma suddivisa in modo che ogni parte abbia la stessa area. Se nessuna, scrivi 'nessuna'.

1) A. 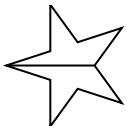 B. 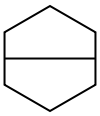 C. 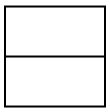 D. 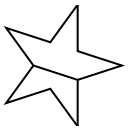

2) A. 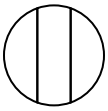 B. 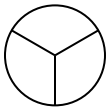 C. 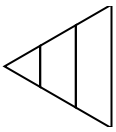 D. 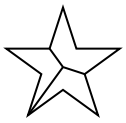

3) A. 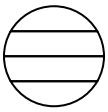 B. 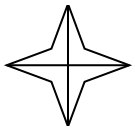 C. 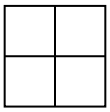 D. 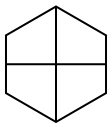

4) A. 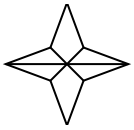 B. 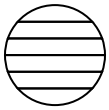 C. 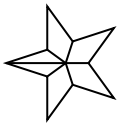 D. 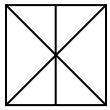

5) A. 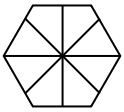 B. 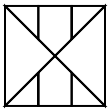 C. 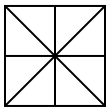 D. 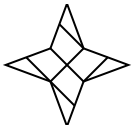

6) A. 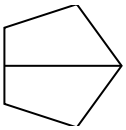 B. 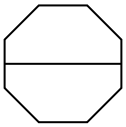 C. 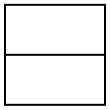 D. 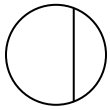

7) A. 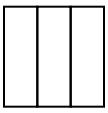 B. 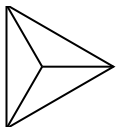 C. 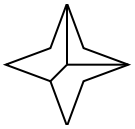 D. 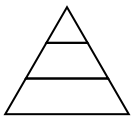

8) A. 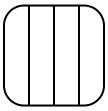 B. 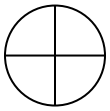 C. 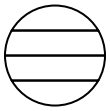 D. 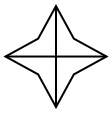

Risposte

1. **A,B,C**
2. **B**
3. **B,C,D**
4. **nessuna**
5. **C**
6. **A,B,C**
7. **A,B**
8. **B,D**

1-8	88	75	63	50	38	25	13	0