Divisioni sulla linea numerata Nome:

Usa la linea numerata per risolvere ogni problema. Il primo è un esempio.

1)

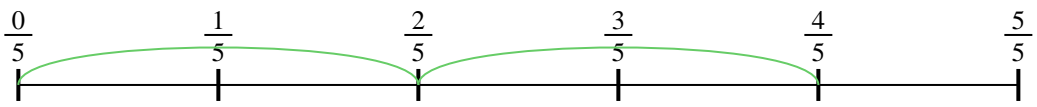

$\frac{4}{5}:2$

2)

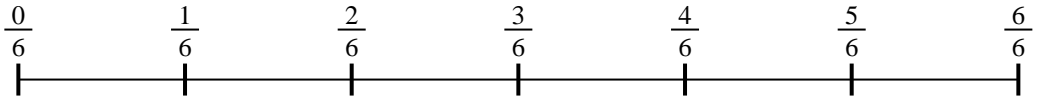

$\frac{5}{6}:2$

3)

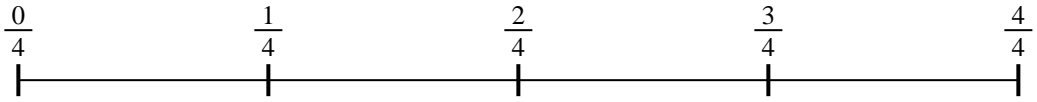

$\frac{3}{4}:4$

4)

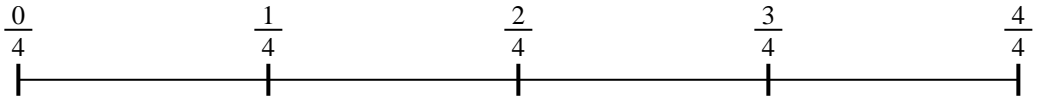

$\frac{3}{4}:3$

5)

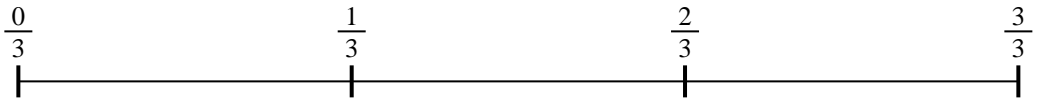

$\frac{2}{3}:3$

6)

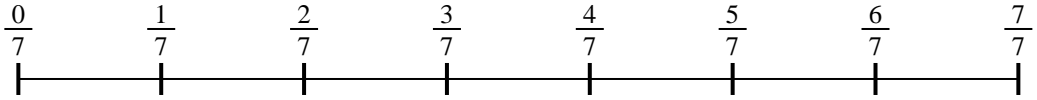

$\frac{6}{7}:6$

7)

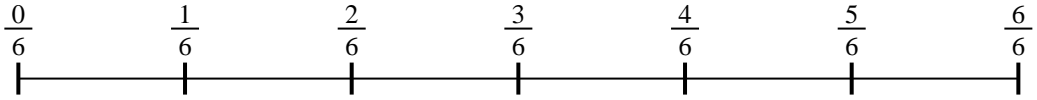

$\frac{4}{6}:3$

8)

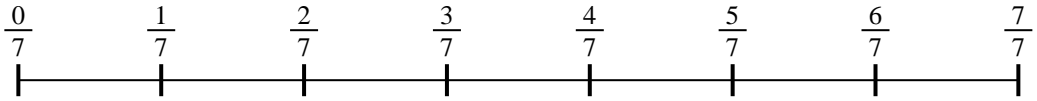

$\frac{6}{7}:2$

9)

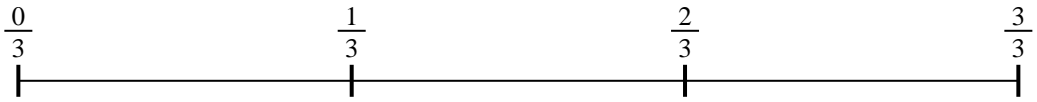

$\frac{2}{3}:5$

Risposte

1. _____
2. _____
3. _____
4. _____
5. _____
6. _____
7. _____
8. _____
9. _____

1-9	89	78	67	56	44	33	22	11	0

Divisioni sulla linea numerata Nome: **Soluzioni**

Usa la linea numerata per risolvere ogni problema. Il primo è un esempio.

1)

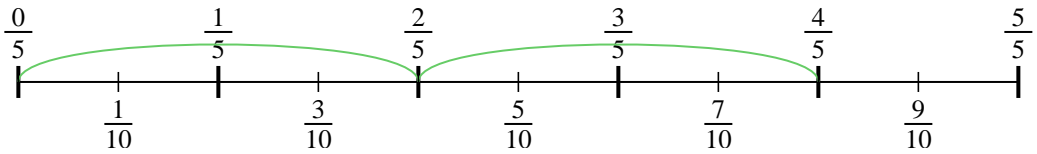

$\frac{4}{5}:2$

2)

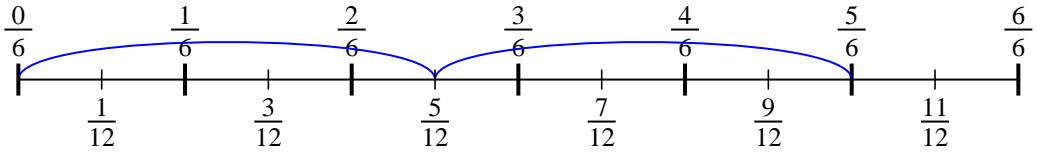

$\frac{5}{6}:2$

3)

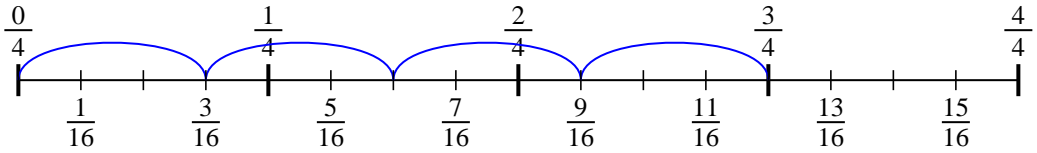

$\frac{3}{4}:4$

4)

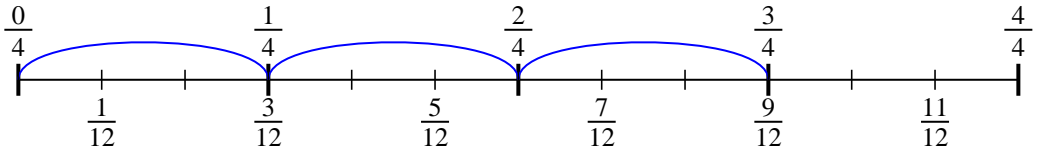

$\frac{3}{4}:3$

5)

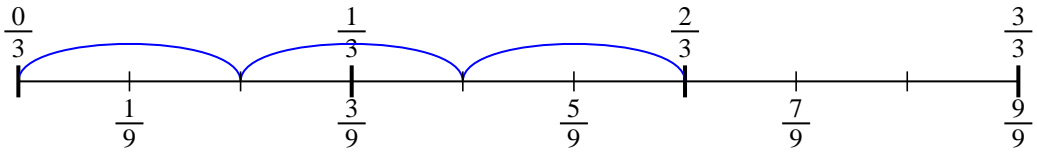

$\frac{2}{3}:3$

6)

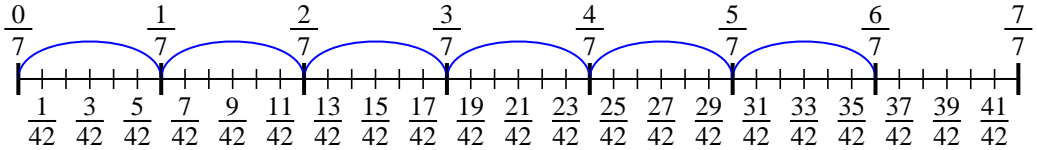

$\frac{6}{7}:6$

7)

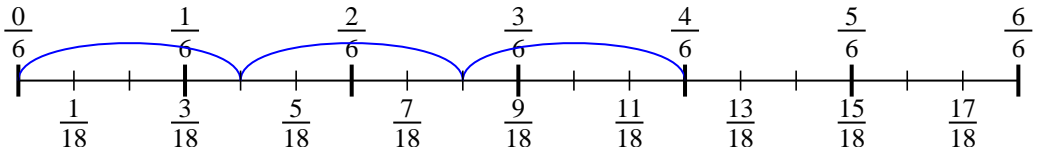

$\frac{4}{6}:3$

8)

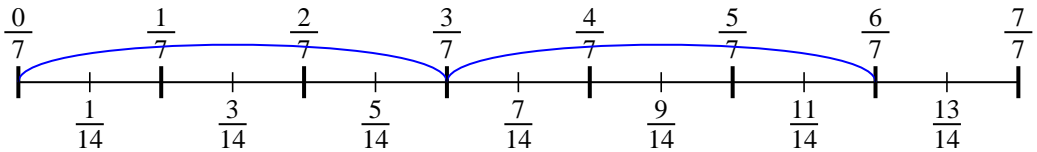

$\frac{6}{7}:2$

9)

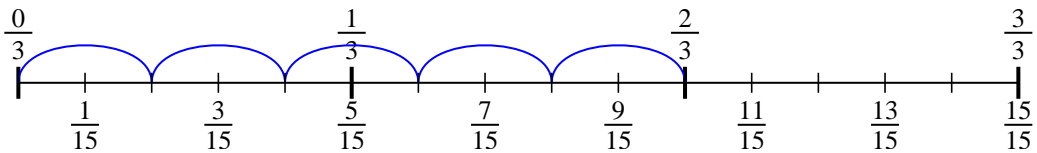

$\frac{2}{3}:5$

Risposte

1. $\frac{4}{10}$
2. $\frac{5}{12}$
3. $\frac{3}{16}$
4. $\frac{3}{12}$
5. $\frac{2}{9}$
6. $\frac{6}{42}$
7. $\frac{4}{18}$
8. $\frac{6}{14}$
9. $\frac{2}{15}$

1-9	89	78	67	56	44	33	22	11	0

Divisioni sulla linea numerata Nome:

Usa la linea numerata per risolvere ogni problema. Il primo è un esempio.

$^{6}/_{14}$	$^{4}/_{10}$	$^{3}/_{12}$	$^{2}/_{9}$
$^{2}/_{15}$	$^{6}/_{42}$	$^{4}/_{18}$	$^{3}/_{16}$
$^{5}/_{12}$			

1)

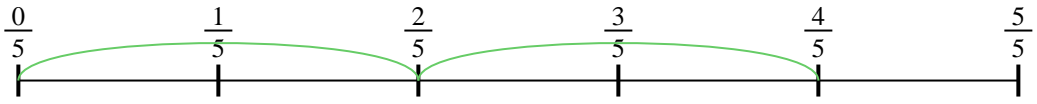

$^{4}/_{5}:2$

2)

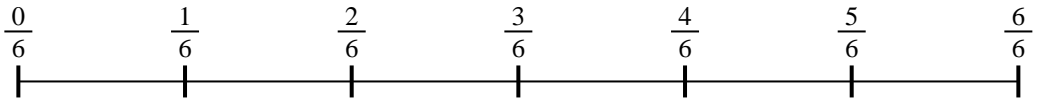

$^{5}/_{6}:2$

3)

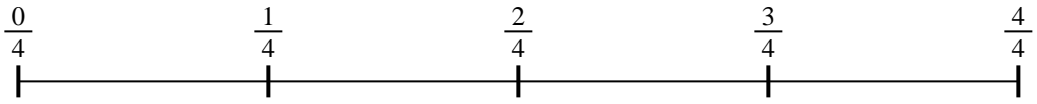

$^{3}/_{4}:4$

4)

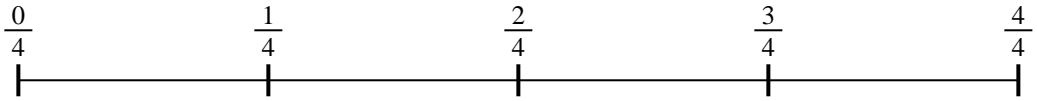

$^{3}/_{4}:3$

5)

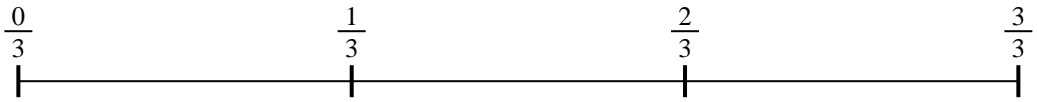

$^{2}/_{3}:3$

6)

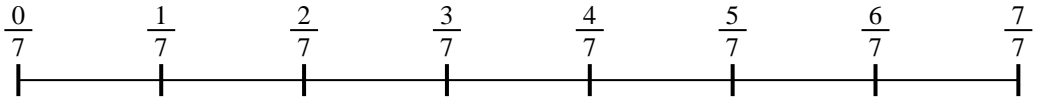

$^{6}/_{7}:6$

7)

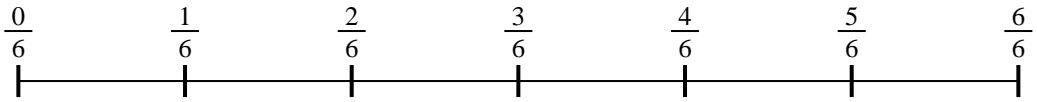

$^{4}/_{6}:3$

8)

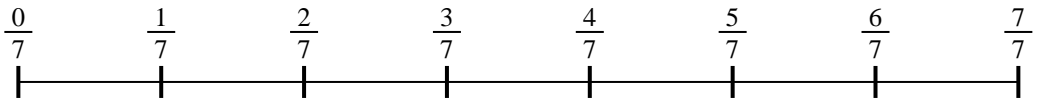

$^{6}/_{7}:2$

9)

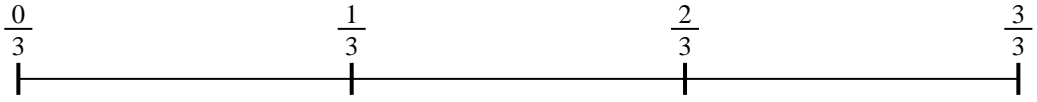

$^{2}/_{3}:5$

Risposte

1. _____
2. _____
3. _____
4. _____
5. _____
6. _____
7. _____
8. _____
9. _____

1-9	89	78	67	56	44	33	22	11	0