Divisioni sulla linea numerata Nome:

Usa la linea numerata per risolvere ogni problema. Il primo è un esempio.

1)

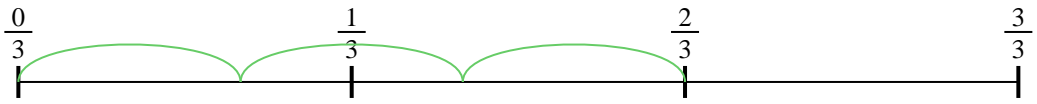

$\frac{2}{3}:3$

2)

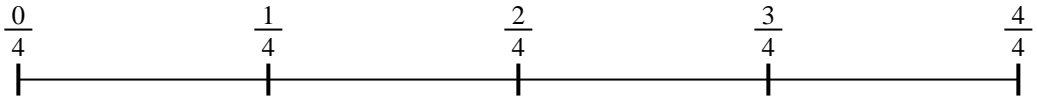

$\frac{3}{4}:2$

3)

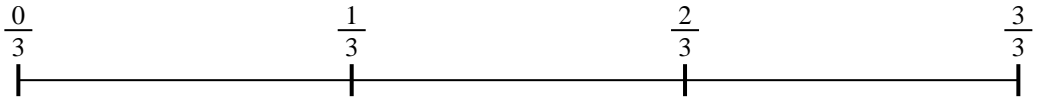

$\frac{2}{3}:5$

4)

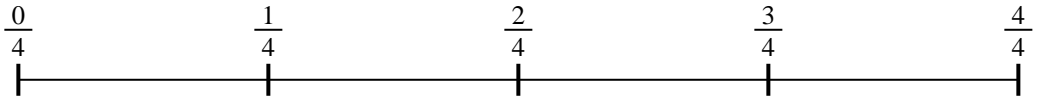

$\frac{3}{4}:6$

5)

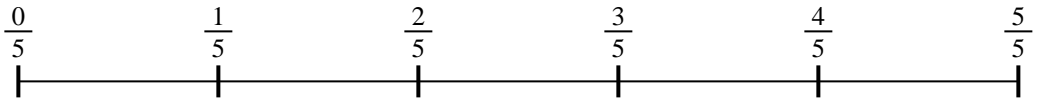

$\frac{4}{5}:3$

6)

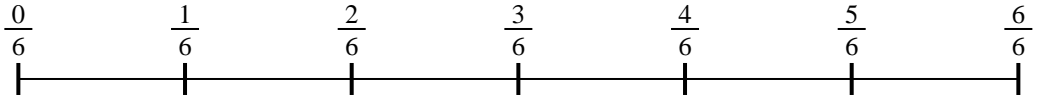

$\frac{4}{6}:2$

7)

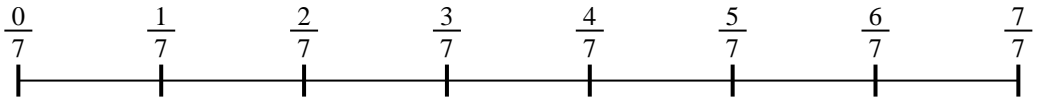

$\frac{3}{7}:4$

8)

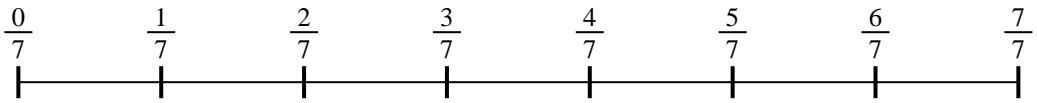

$\frac{6}{7}:3$

9)

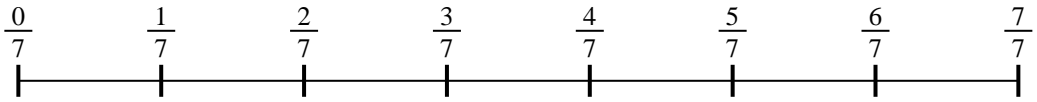

$\frac{3}{7}:5$

Risposte

1. _____
2. _____
3. _____
4. _____
5. _____
6. _____
7. _____
8. _____
9. _____

1-9	89	78	67	56	44	33	22	11	0

Divisioni sulla linea numerata Nome: **Soluzioni**

Usa la linea numerata per risolvere ogni problema. Il primo è un esempio.

1)

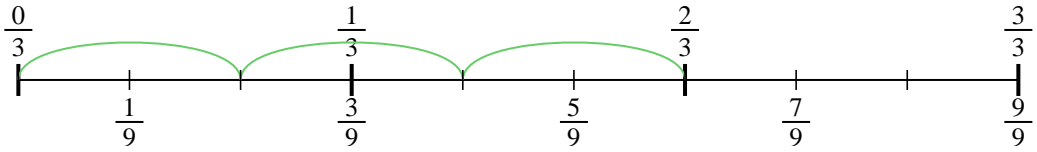

$\frac{2}{3}:3$

2)

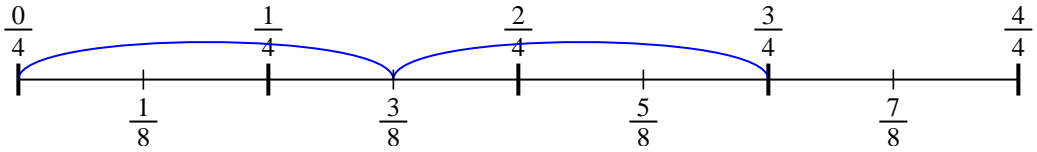

$\frac{3}{4}:2$

3)

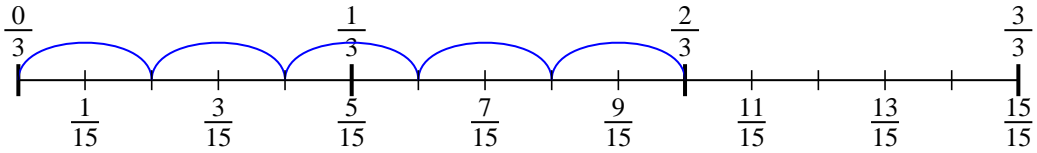

$\frac{2}{3}:5$

4)

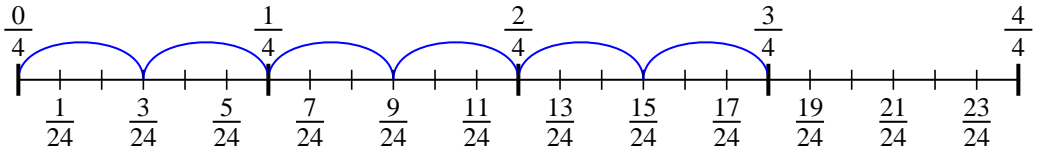

$\frac{3}{4}:6$

5)

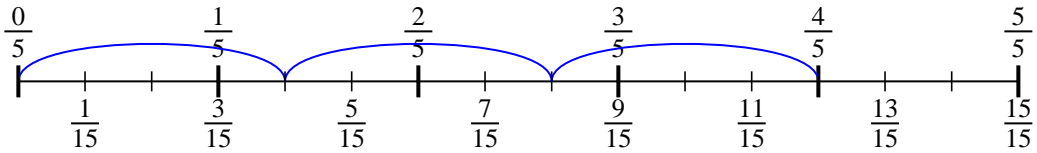

$\frac{4}{5}:3$

6)

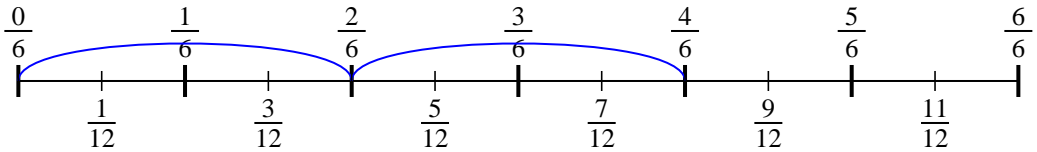

$\frac{4}{6}:2$

7)

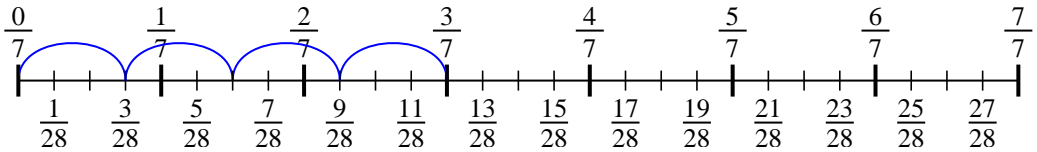

$\frac{3}{7}:4$

8)

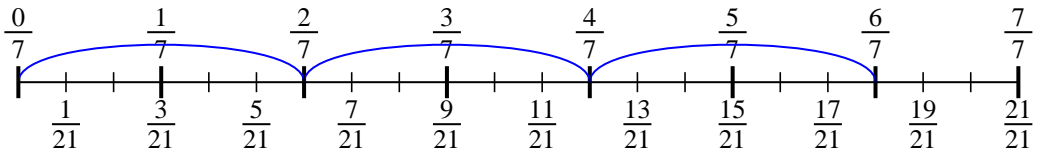

$\frac{6}{7}:3$

9)

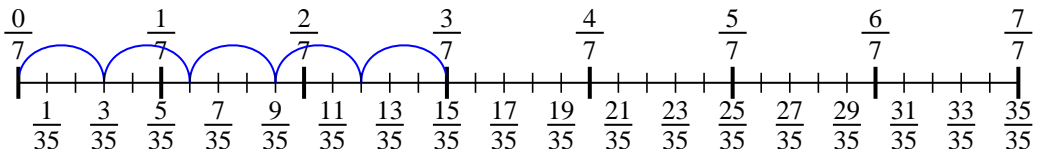

$\frac{3}{7}:5$

Risposte

1. $\frac{2}{9}$
2. $\frac{3}{8}$
3. $\frac{2}{15}$
4. $\frac{3}{24}$
5. $\frac{4}{15}$
6. $\frac{4}{12}$
7. $\frac{3}{28}$
8. $\frac{6}{21}$
9. $\frac{3}{35}$

1-9	89	78	67	56	44	33	22	11	0

Divisioni sulla linea numerata Nome:

Usa la linea numerata per risolvere ogni problema. Il primo è un esempio.

$^{3}/_{24}$	$^{2}/_{15}$	$^{3}/_{28}$	$^{2}/_{9}$
$^{6}/_{21}$	$^{4}/_{12}$	$^{3}/_{8}$	$^{3}/_{35}$
$^{4}/_{15}$			

1)

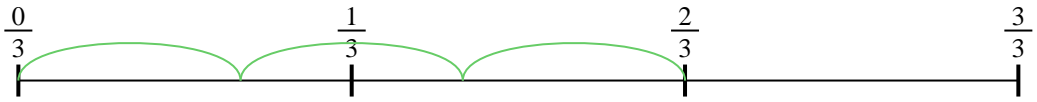

$^{2}/_{3}:3$

2)

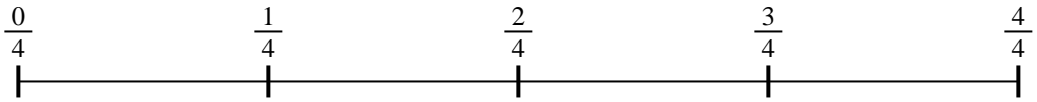

$^{3}/_{4}:2$

3)

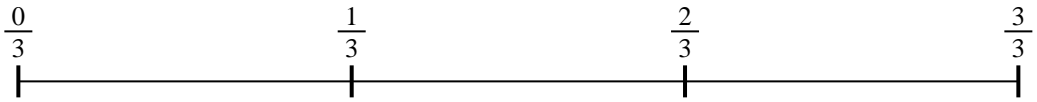

$^{2}/_{3}:5$

4)

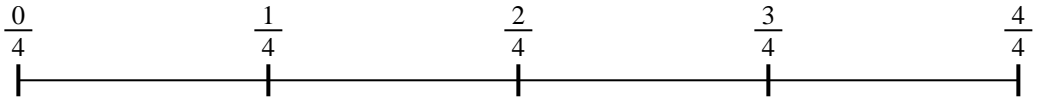

$^{3}/_{4}:6$

5)

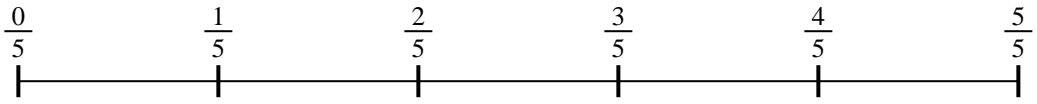

$^{4}/_{5}:3$

6)

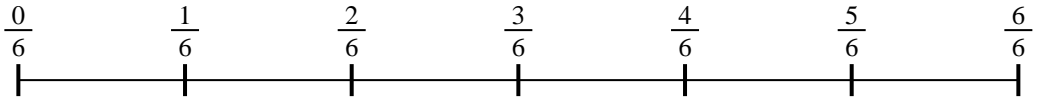

$^{4}/_{6}:2$

7)

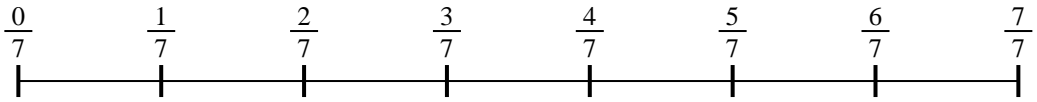

$^{3}/_{7}:4$

8)

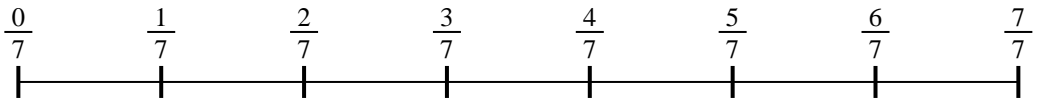

$^{6}/_{7}:3$

9)

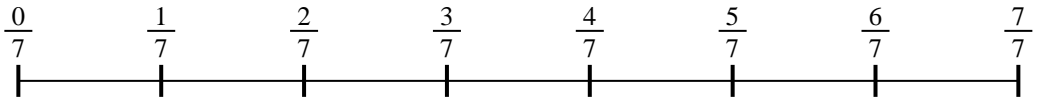

$^{3}/_{7}:5$

Risposte

1. _____
2. _____
3. _____
4. _____
5. _____
6. _____
7. _____
8. _____
9. _____

1-9	89	78	67	56	44	33	22	11	0

Divisioni sulla linea numerata Nome:

Usa la linea numerata per risolvere ogni problema. Il primo è un esempio.

1)

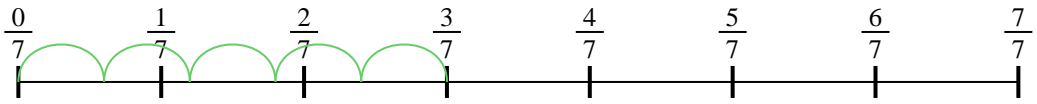

$^{3}/_{7}$:5

2)

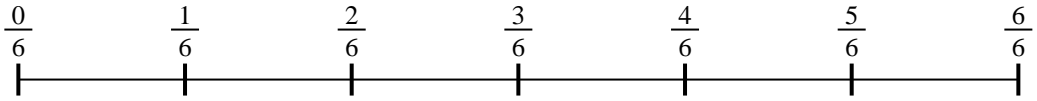

$^{2}/_{6}$:3

3)

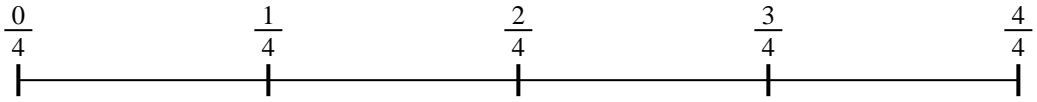

$^{2}/_{4}$:4

4)

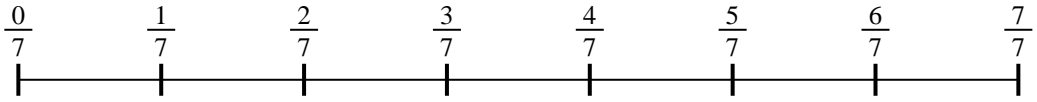

$^{2}/_{7}$:5

5)

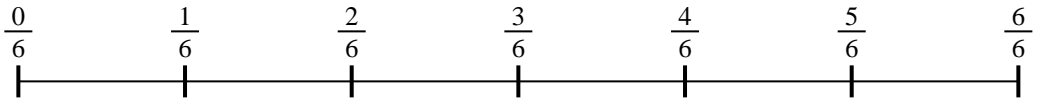

$^{4}/_{6}$:5

6)

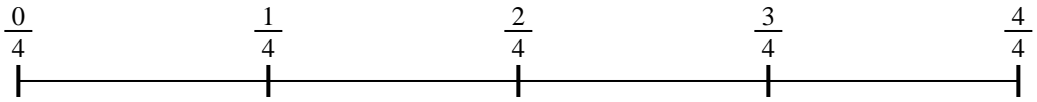

$^{2}/_{4}$:6

7)

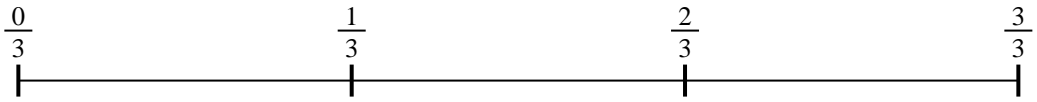

$^{2}/_{3}$:2

8)

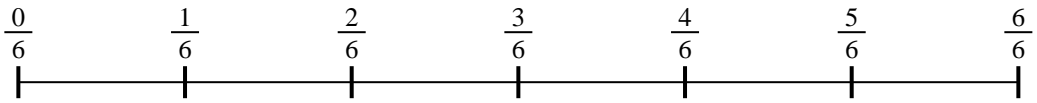

$^{5}/_{6}$:6

9)

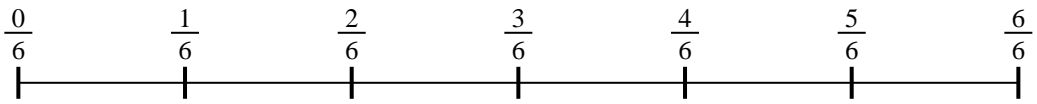

$^{4}/_{6}$:6

Risposte

1. _____
2. _____
3. _____
4. _____
5. _____
6. _____
7. _____
8. _____
9. _____

1-9	89	78	67	56	44	33	22	11	0

Divisioni sulla linea numerata Nome: **Soluzioni**

Usa la linea numerata per risolvere ogni problema. Il primo è un esempio.

1)

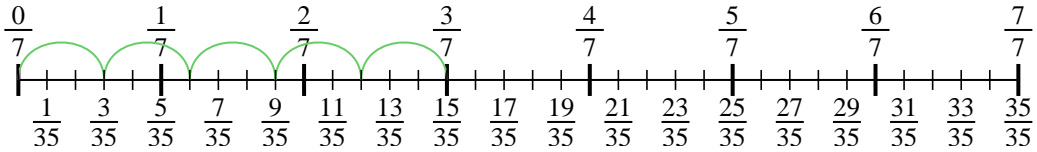

$^{3}/_{7}$:5

2)

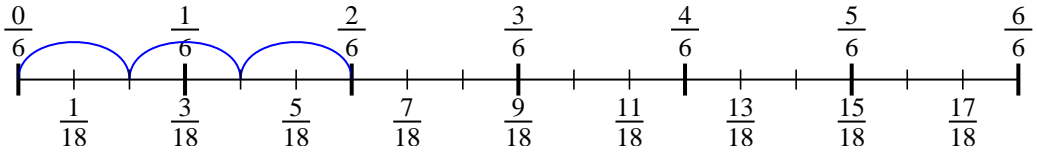

$^{2}/_{6}$:3

3)

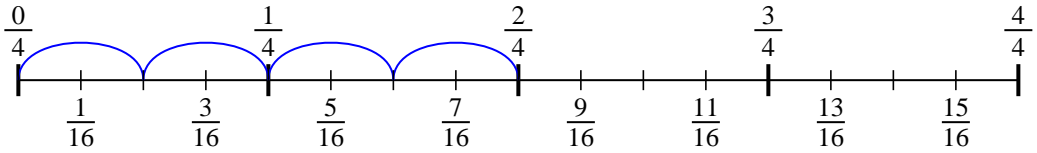

$^{2}/_{4}$:4

4)

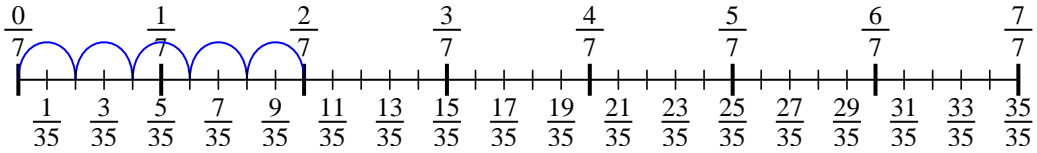

$^{2}/_{7}$:5

5)

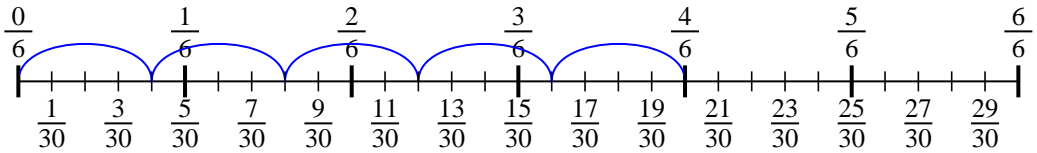

$^{4}/_{6}$:5

6)

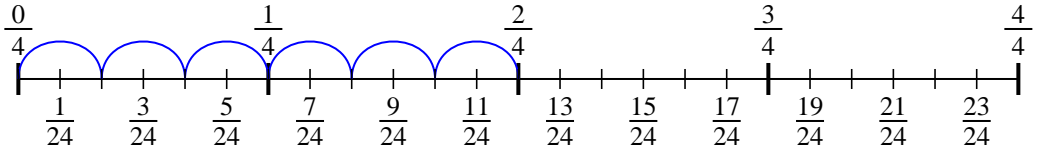

$^{2}/_{4}$:6

7)

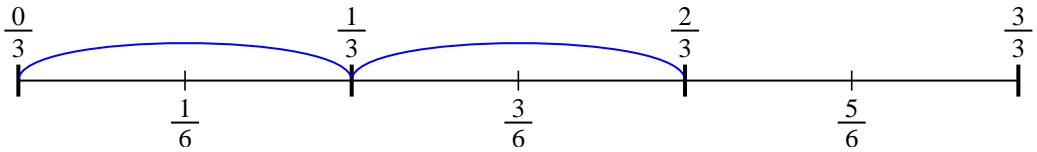

$^{2}/_{3}$:2

8)

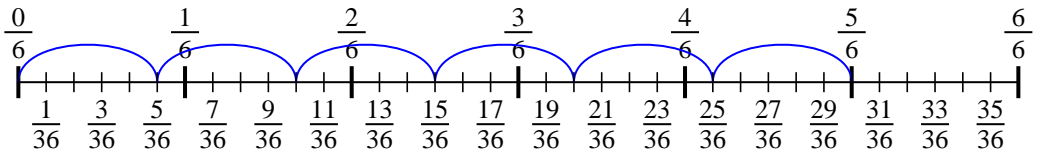

$^{5}/_{6}$:6

9)

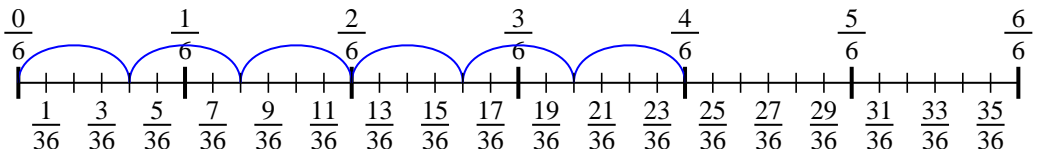

$^{4}/_{6}$:6

Risposte

1. $^{3}/_{35}$
2. $^{2}/_{18}$
3. $^{2}/_{16}$
4. $^{2}/_{35}$
5. $^{4}/_{30}$
6. $^{2}/_{24}$
7. $^{2}/_{6}$
8. $^{5}/_{36}$
9. $^{4}/_{36}$

1-9	89	78	67	56	44	33	22	11	0

Divisioni sulla linea numerata Nome:

Usa la linea numerata per risolvere ogni problema. Il primo è un esempio.

$^{2}/_{18}$	$^{2}/_{24}$	$^{5}/_{36}$	$^{2}/_{16}$
$^{4}/_{36}$	$^{3}/_{35}$	$^{2}/_{35}$	$^{4}/_{30}$
$^{2}/_{6}$			

1)

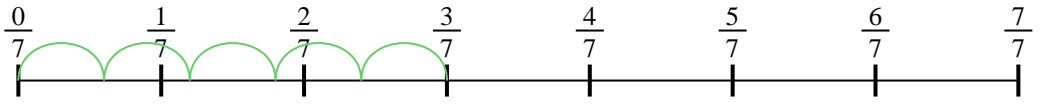

$^{3}/_{7}$:5

2)

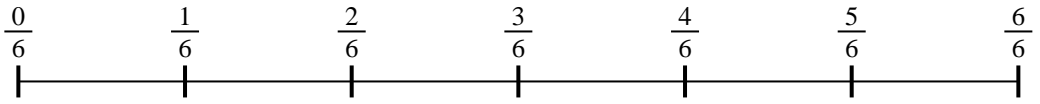

$^{2}/_{6}$:3

3)

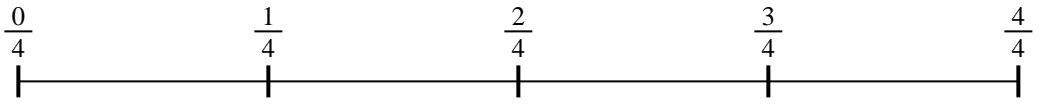

$^{2}/_{4}$:4

4)

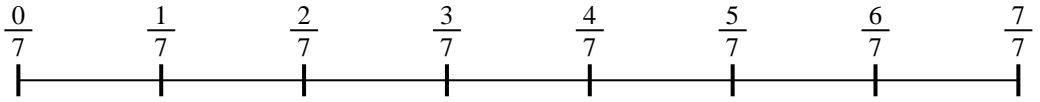

$^{2}/_{7}$:5

5)

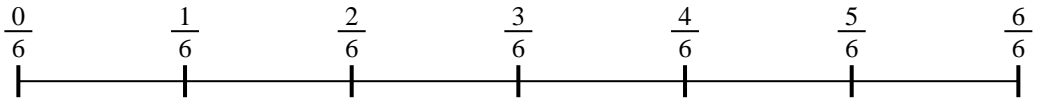

$^{4}/_{6}$:5

6)

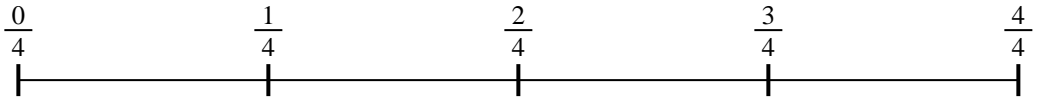

$^{2}/_{4}$:6

7)

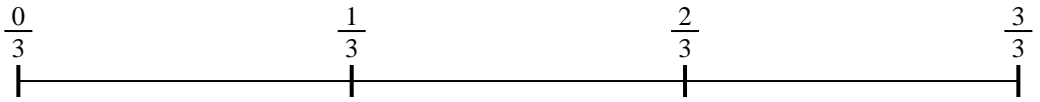

$^{2}/_{3}$:2

8)

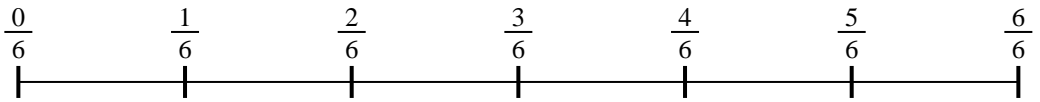

$^{5}/_{6}$:6

9)

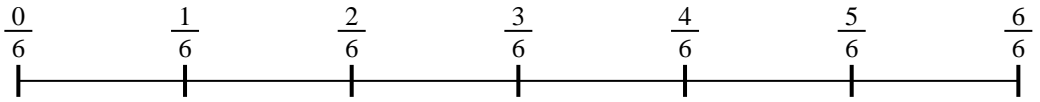

$^{4}/_{6}$:6

Risposte

1. _____
2. _____
3. _____
4. _____
5. _____
6. _____
7. _____
8. _____
9. _____

1-9	89	78	67	56	44	33	22	11	0

Divisioni sulla linea numerata Nome:

Usa la linea numerata per risolvere ogni problema. Il primo è un esempio.

1)

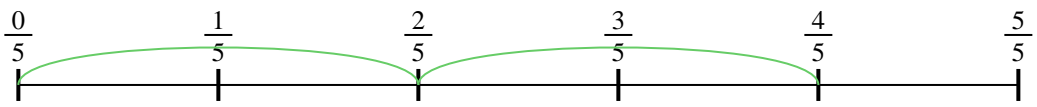

$\frac{4}{5}:2$

2)

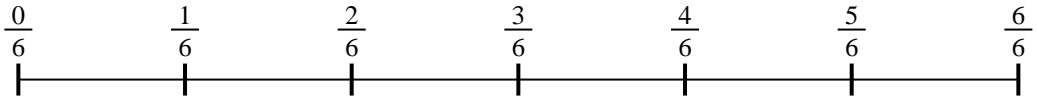

$\frac{5}{6}:2$

3)

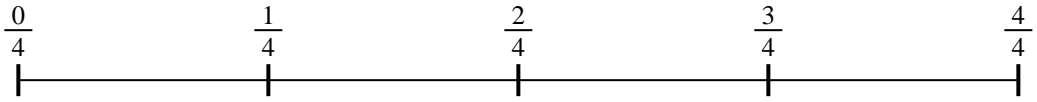

$\frac{3}{4}:4$

4)

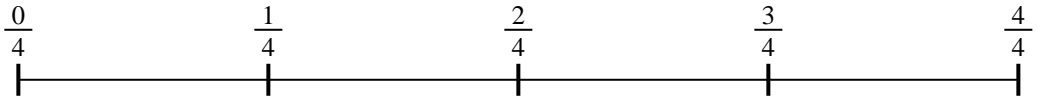

$\frac{3}{4}:3$

5)

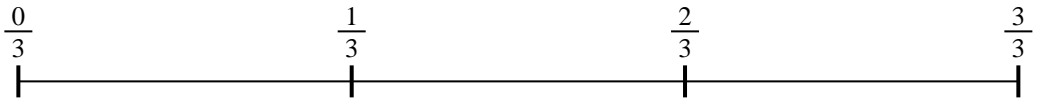

$\frac{2}{3}:3$

6)

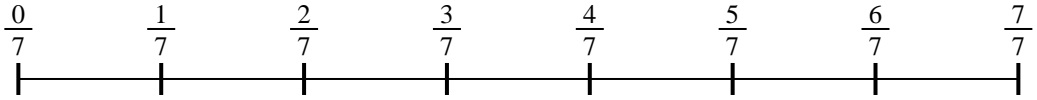

$\frac{6}{7}:6$

7)

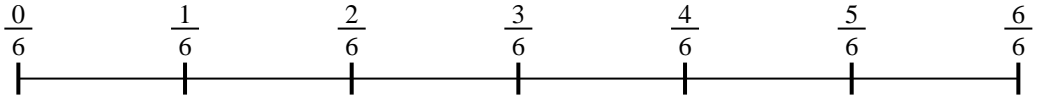

$\frac{4}{6}:3$

8)

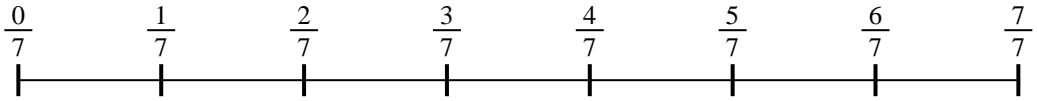

$\frac{6}{7}:2$

9)

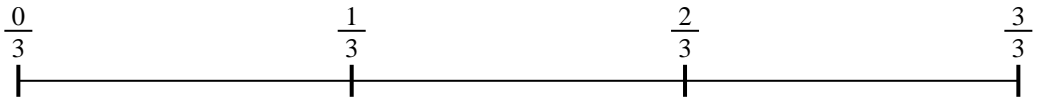

$\frac{2}{3}:5$

Risposte

1. _____
2. _____
3. _____
4. _____
5. _____
6. _____
7. _____
8. _____
9. _____

1-9	89	78	67	56	44	33	22	11	0

Divisioni sulla linea numerata Nome: **Soluzioni**

Usa la linea numerata per risolvere ogni problema. Il primo è un esempio.

1)

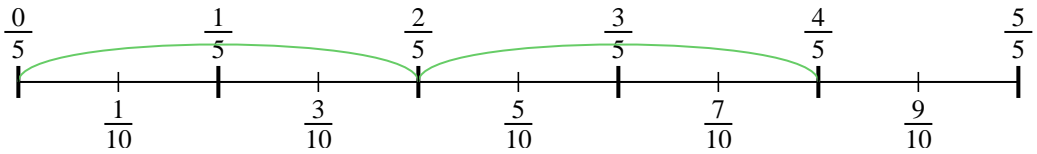

$\frac{4}{5}:2$

2)

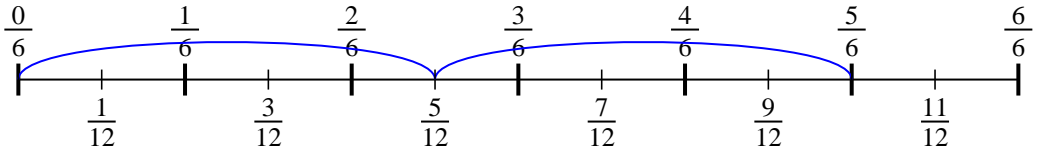

$\frac{5}{6}:2$

3)

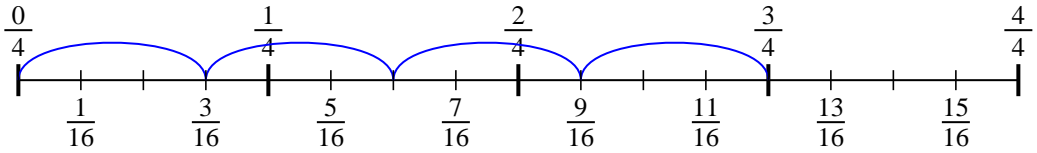

$\frac{3}{4}:4$

4)

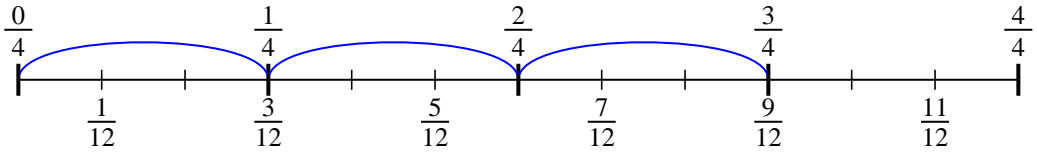

$\frac{3}{4}:3$

5)

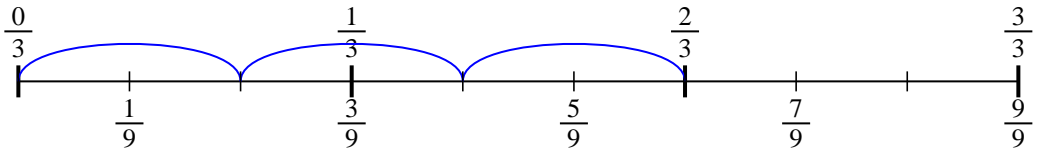

$\frac{2}{3}:3$

6)

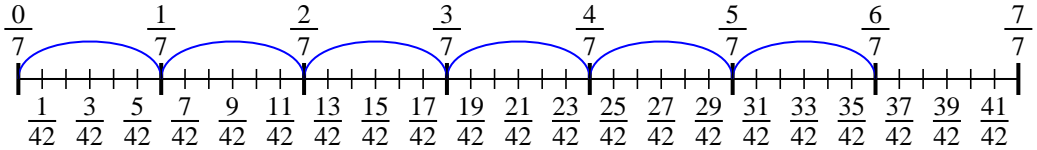

$\frac{6}{7}:6$

7)

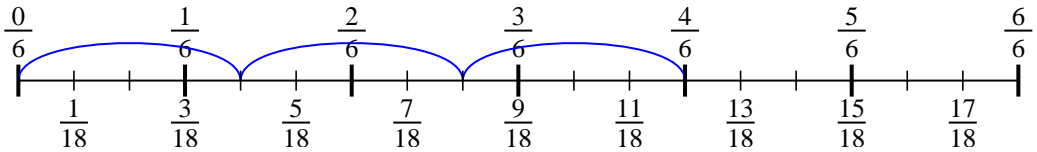

$\frac{4}{6}:3$

8)

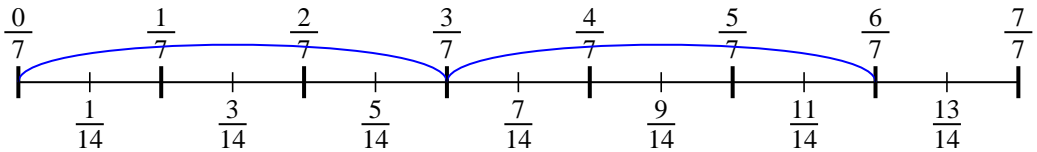

$\frac{6}{7}:2$

9)

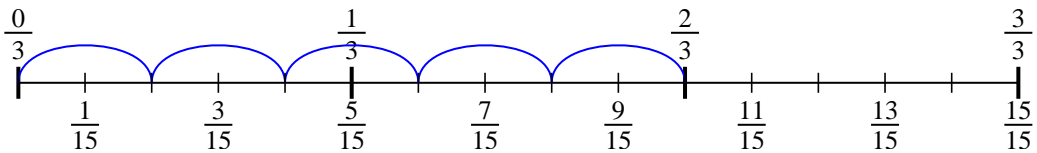

$\frac{2}{3}:5$

Risposte

1. $\frac{4}{10}$
2. $\frac{5}{12}$
3. $\frac{3}{16}$
4. $\frac{3}{12}$
5. $\frac{2}{9}$
6. $\frac{6}{42}$
7. $\frac{4}{18}$
8. $\frac{6}{14}$
9. $\frac{2}{15}$

1-9	89	78	67	56	44	33	22	11	0

Divisioni sulla linea numerata Nome:

Usa la linea numerata per risolvere ogni problema. Il primo è un esempio.

$^{6}/_{14}$	$^{4}/_{10}$	$^{3}/_{12}$	$^{2}/_{9}$
$^{2}/_{15}$	$^{6}/_{42}$	$^{4}/_{18}$	$^{3}/_{16}$
$^{5}/_{12}$			

1)

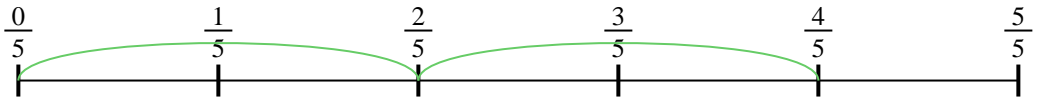

$^{4}/_{5}:2$

2)

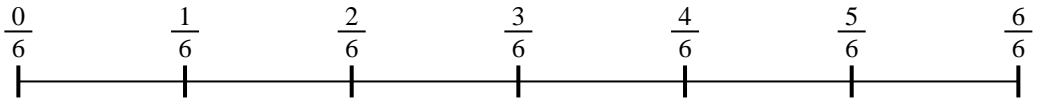

$^{5}/_{6}:2$

3)

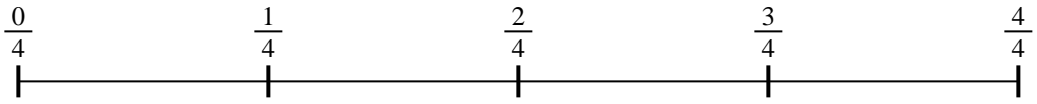

$^{3}/_{4}:4$

4)

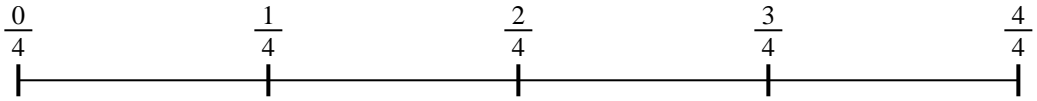

$^{3}/_{4}:3$

5)

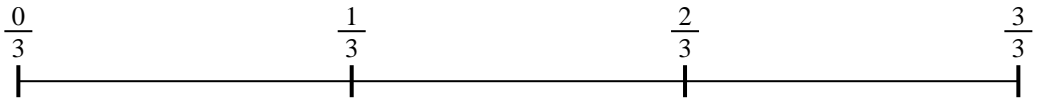

$^{2}/_{3}:3$

6)

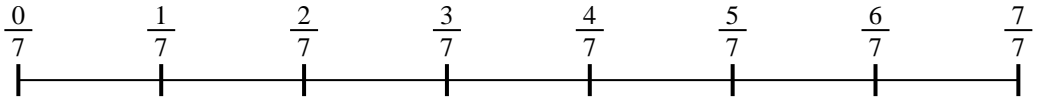

$^{6}/_{7}:6$

7)

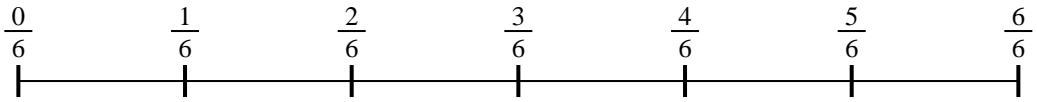

$^{4}/_{6}:3$

8)

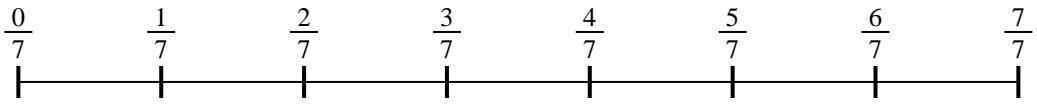

$^{6}/_{7}:2$

9)

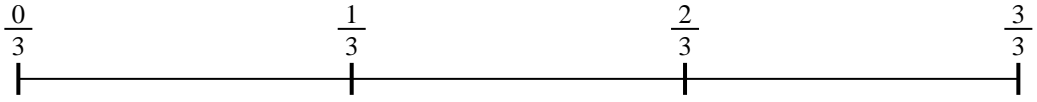

$^{2}/_{3}:5$

Risposte

1. _____
2. _____
3. _____
4. _____
5. _____
6. _____
7. _____
8. _____
9. _____

1-9	89	78	67	56	44	33	22	11	0

Divisioni sulla linea numerata Nome:

Usa la linea numerata per risolvere ogni problema. Il primo è un esempio.

1)

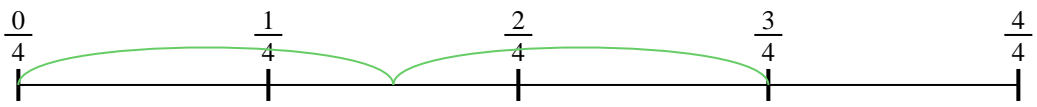

$\frac{3}{4}:2$

2)

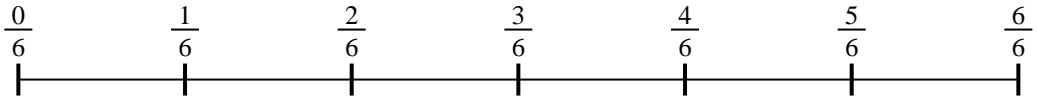

$\frac{3}{6}:5$

3)

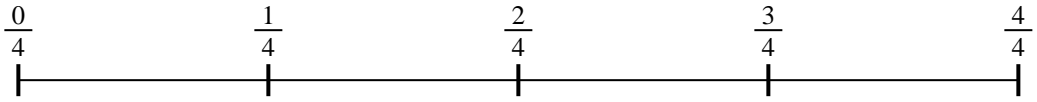

$\frac{2}{4}:3$

4)

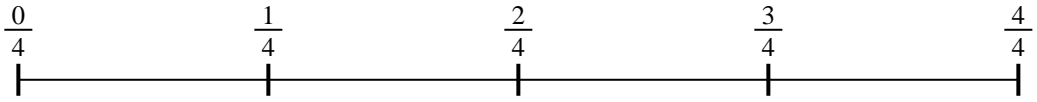

$\frac{2}{4}:6$

5)

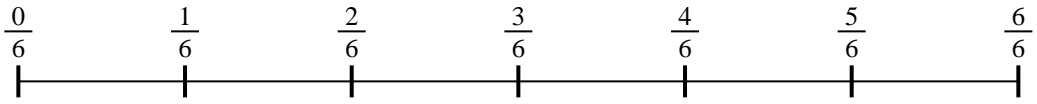

$\frac{4}{6}:4$

6)

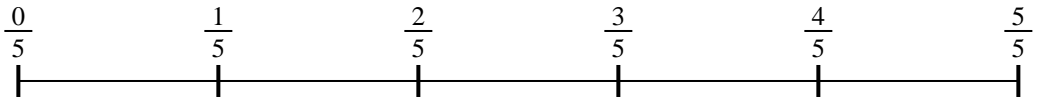

$\frac{2}{5}:4$

7)

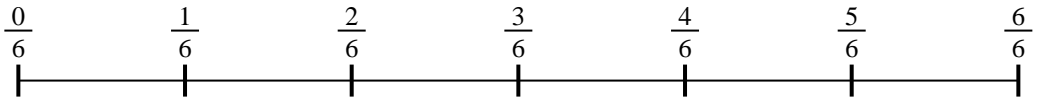

$\frac{3}{6}:4$

8)

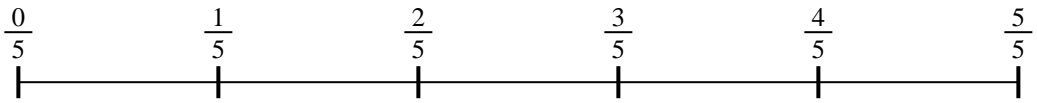

$\frac{3}{5}:6$

9)

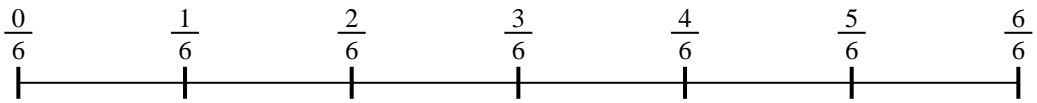

$\frac{3}{6}:3$

Risposte

1. _____
2. _____
3. _____
4. _____
5. _____
6. _____
7. _____
8. _____
9. _____

1-9	89	78	67	56	44	33	22	11	0

Divisioni sulla linea numerata Nome: **Soluzioni**

Usa la linea numerata per risolvere ogni problema. Il primo è un esempio.

1)

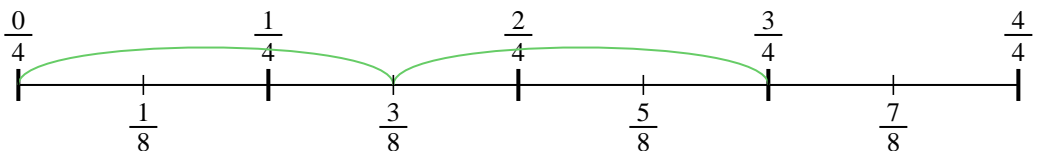

$\frac{3}{4}:2$

2)

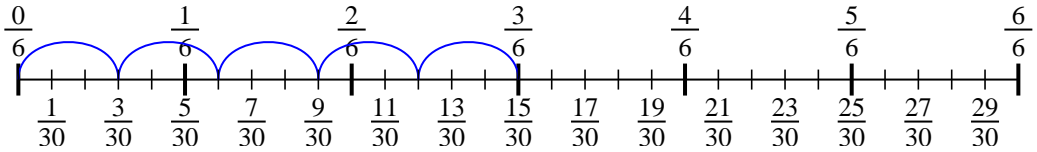

$\frac{3}{6}:5$

3)

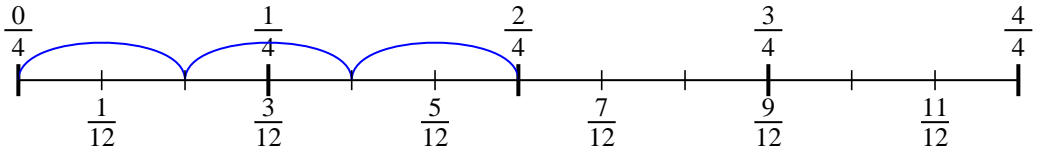

$\frac{2}{4}:3$

4)

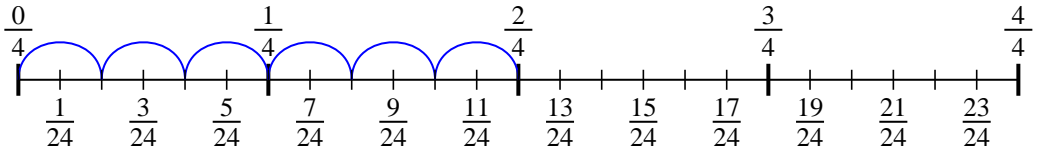

$\frac{2}{4}:6$

5)

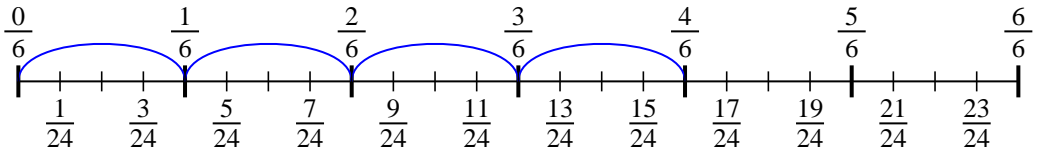

$\frac{4}{6}:4$

6)

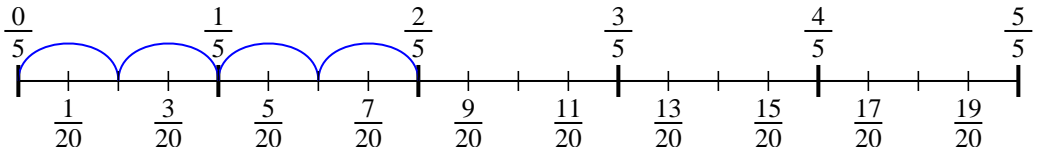

$\frac{2}{5}:4$

7)

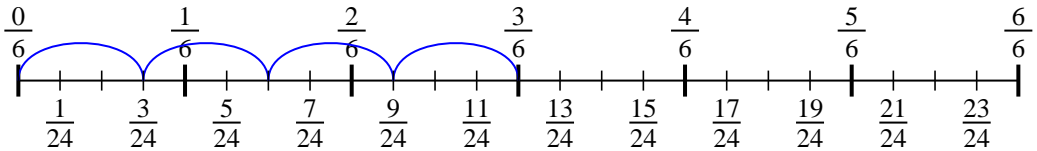

$\frac{3}{6}:4$

8)

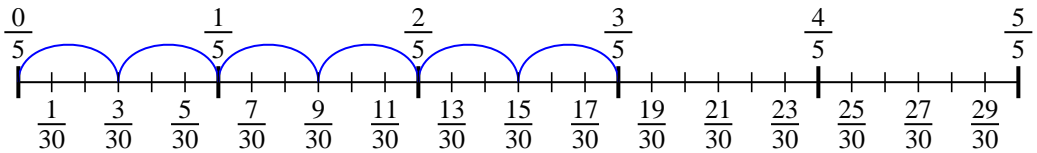

$\frac{3}{5}:6$

9)

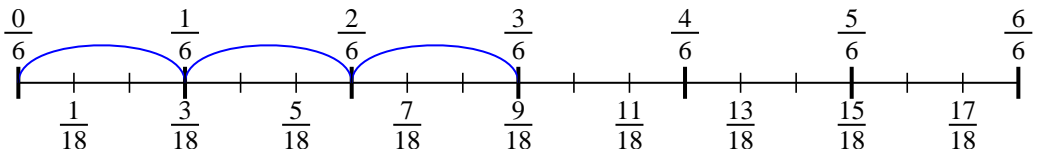

$\frac{3}{6}:3$

Risposte

1. $\frac{3}{8}$
2. $\frac{3}{30}$
3. $\frac{2}{12}$
4. $\frac{2}{24}$
5. $\frac{4}{24}$
6. $\frac{2}{20}$
7. $\frac{3}{24}$
8. $\frac{3}{30}$
9. $\frac{3}{18}$

1-9	89	78	67	56	44	33	22	11	0

Divisioni sulla linea numerata Nome:

Usa la linea numerata per risolvere ogni problema. Il primo è un esempio.

$^{3}/_{24}$	$^{3}/_{30}$	$^{2}/_{20}$	$^{3}/_{30}$
$^{4}/_{24}$	$^{2}/_{12}$	$^{3}/_{8}$	$^{2}/_{24}$
$^{3}/_{18}$			

1)

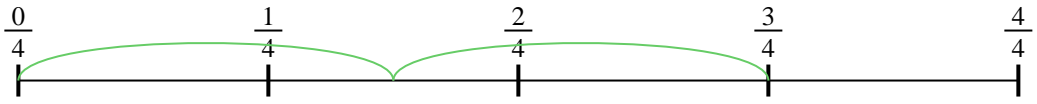

$^{3}/_{4}$:2

2)

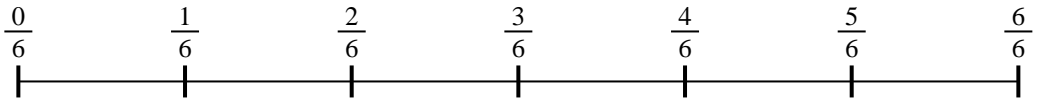

$^{3}/_{6}$:5

3)

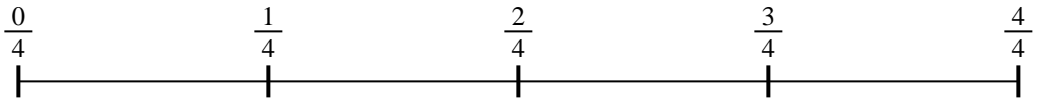

$^{2}/_{4}$:3

4)

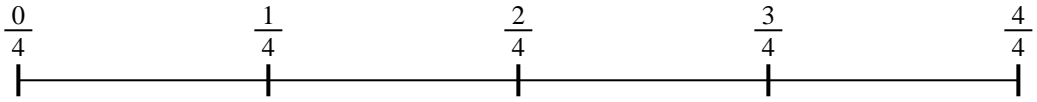

$^{2}/_{4}$:6

5)

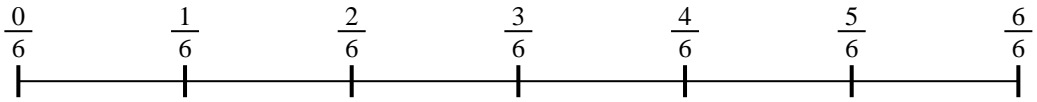

$^{4}/_{6}$:4

6)

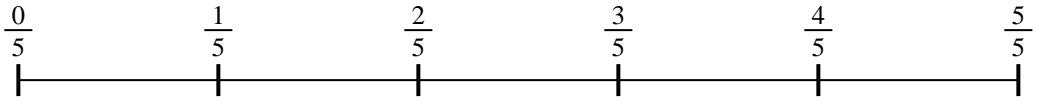

$^{2}/_{5}$:4

7)

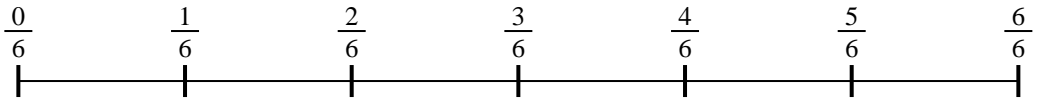

$^{3}/_{6}$:4

8)

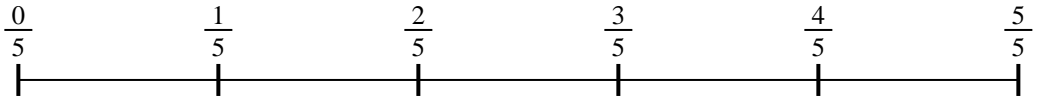

$^{3}/_{5}$:6

9)

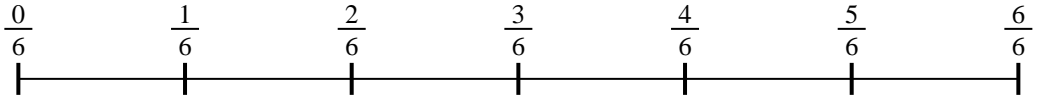

$^{3}/_{6}$:3

Risposte

1. _____
2. _____
3. _____
4. _____
5. _____
6. _____
7. _____
8. _____
9. _____

1-9	89	78	67	56	44	33	22	11	0

Divisioni sulla linea numerata Nome:

Usa la linea numerata per risolvere ogni problema. Il primo è un esempio.

1)

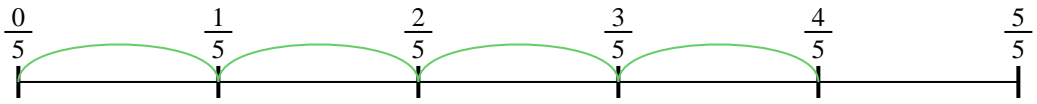

$^{4}/_{5}$:4

2)

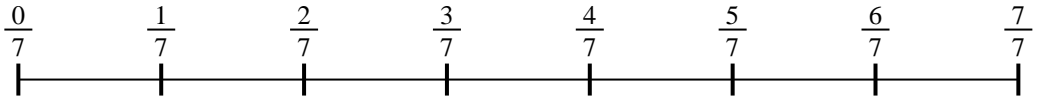

$^{3}/_{7}$:2

3)

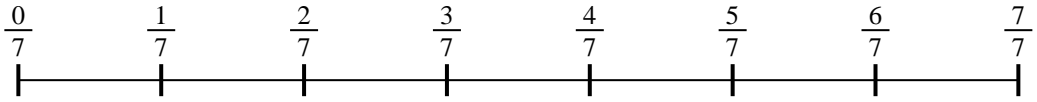

$^{2}/_{7}$:6

4)

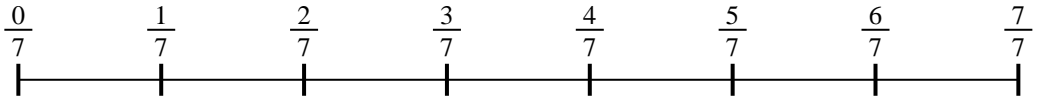

$^{5}/_{7}$:2

5)

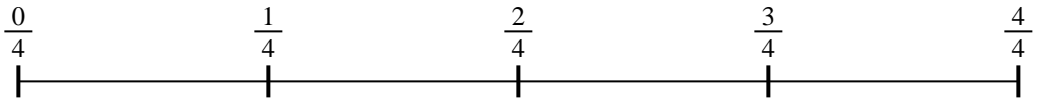

$^{2}/_{4}$:4

6)

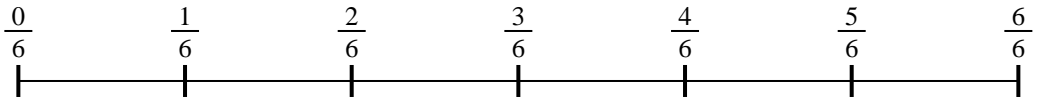

$^{4}/_{6}$:6

7)

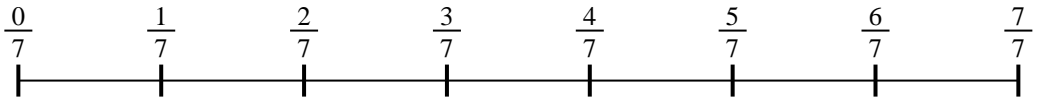

$^{2}/_{7}$:2

8)

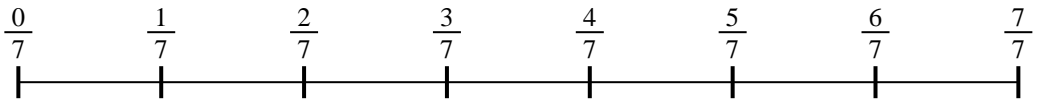

$^{2}/_{7}$:3

9)

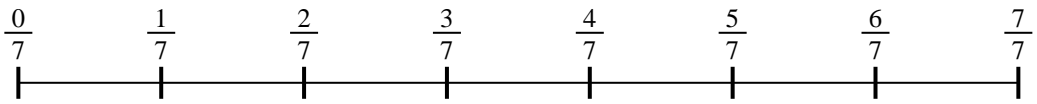

$^{6}/_{7}$:6

Risposte

1. _____
2. _____
3. _____
4. _____
5. _____
6. _____
7. _____
8. _____
9. _____

1-9	89	78	67	56	44	33	22	11	0

Divisioni sulla linea numerata Nome: **Soluzioni**

Usa la linea numerata per risolvere ogni problema. Il primo è un esempio.

1)

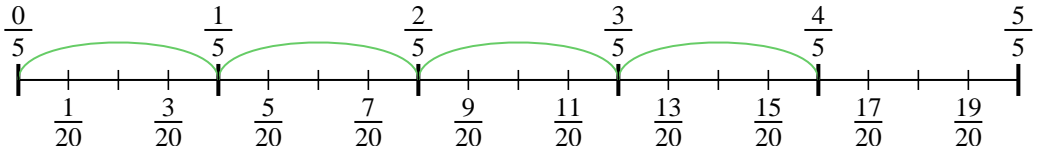

$\frac{4}{5}:4$

2)

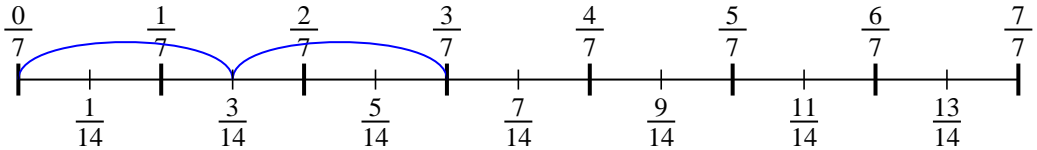

$\frac{3}{7}:2$

3)

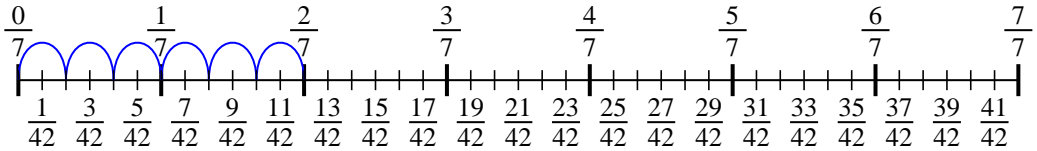

$\frac{2}{7}:6$

4)

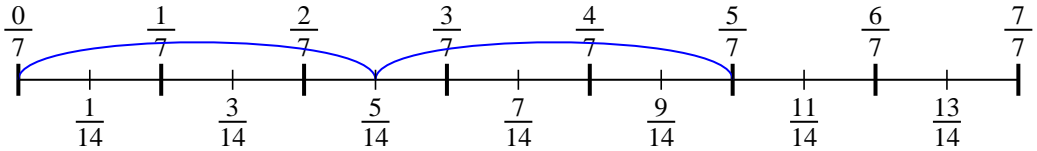

$\frac{5}{7}:2$

5)

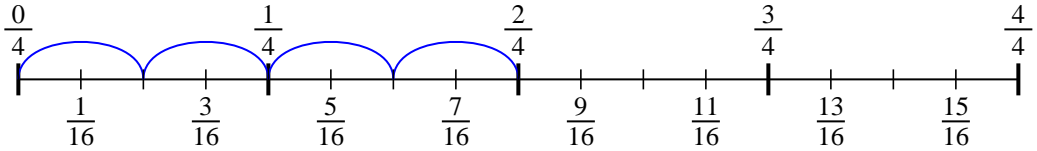

$\frac{2}{4}:4$

6)

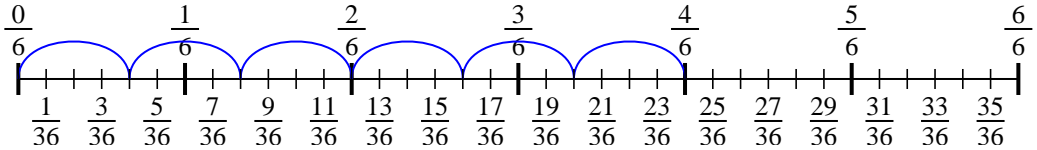

$\frac{4}{6}:6$

7)

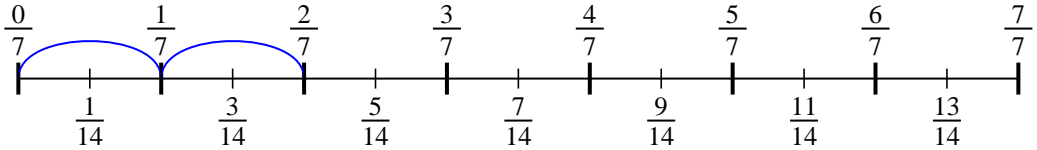

$\frac{2}{7}:2$

8)

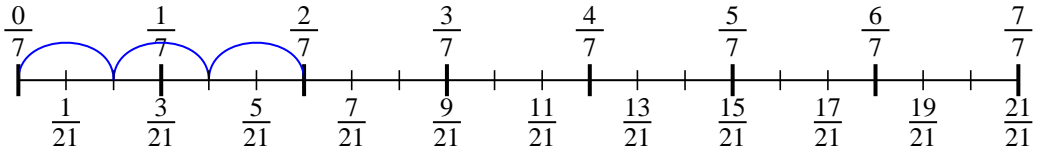

$\frac{2}{7}:3$

9)

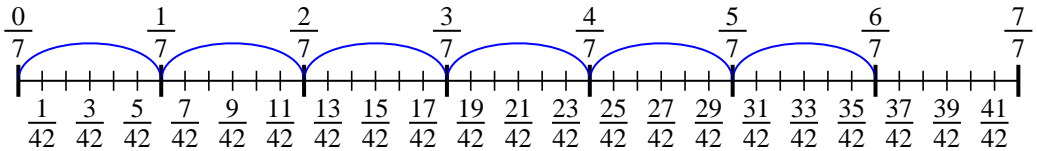

$\frac{6}{7}:6$

Risposte

1. $\frac{4}{20}$
2. $\frac{3}{14}$
3. $\frac{2}{42}$
4. $\frac{5}{14}$
5. $\frac{2}{16}$
6. $\frac{4}{36}$
7. $\frac{2}{14}$
8. $\frac{2}{21}$
9. $\frac{6}{42}$

1-9	89	78	67	56	44	33	22	11	0

Divisioni sulla linea numerata Nome:

Usa la linea numerata per risolvere ogni problema. Il primo è un esempio.

$^{2}/_{21}$	$^{4}/_{20}$	$^{3}/_{14}$	$^{4}/_{36}$
$^{2}/_{16}$	$^{6}/_{42}$	$^{2}/_{14}$	$^{5}/_{14}$
$^{2}/_{42}$			

1)

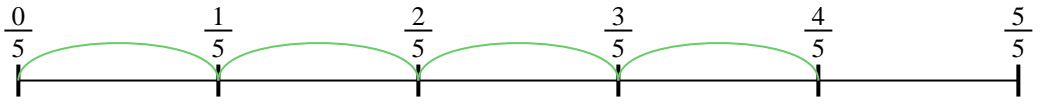

$^{4}/_{5}$:4

2)

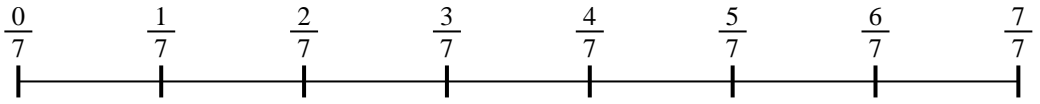

$^{3}/_{7}$:2

3)

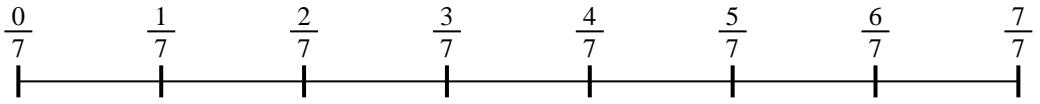

$^{2}/_{7}$:6

4)

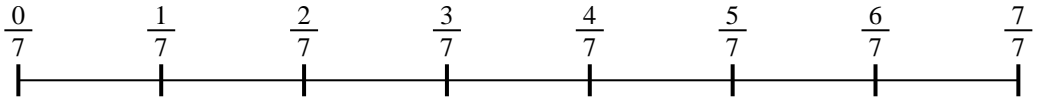

$^{5}/_{7}$:2

5)

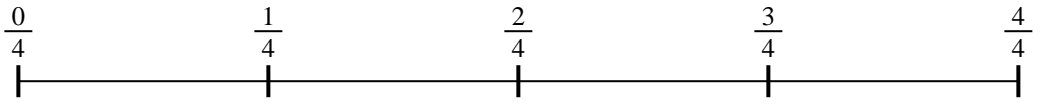

$^{2}/_{4}$:4

6)

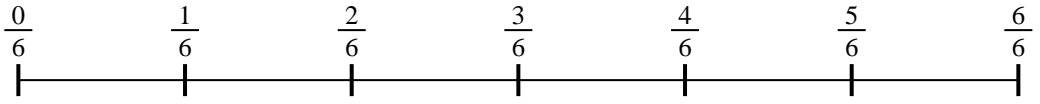

$^{4}/_{6}$:6

7)

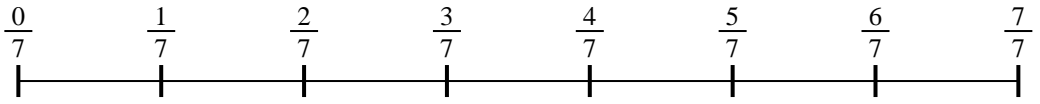

$^{2}/_{7}$:2

8)

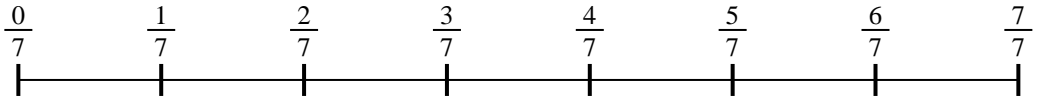

$^{2}/_{7}$:3

9)

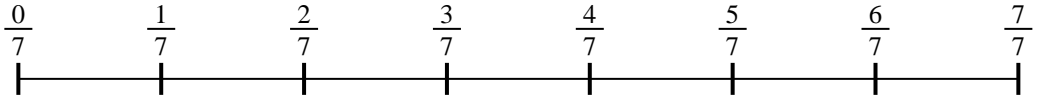

$^{6}/_{7}$:6

Risposte

1. _____
2. _____
3. _____
4. _____
5. _____
6. _____
7. _____
8. _____
9. _____

1-9	89	78	67	56	44	33	22	11	0

Divisioni sulla linea numerata Nome:

Usa la linea numerata per risolvere ogni problema. Il primo è un esempio.

1)

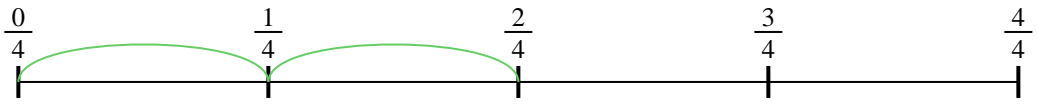

$^{2}/_{4}$:2

2)

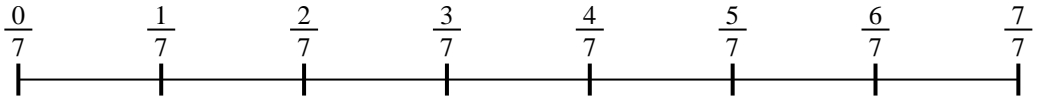

$^{6}/_{7}$:2

3)

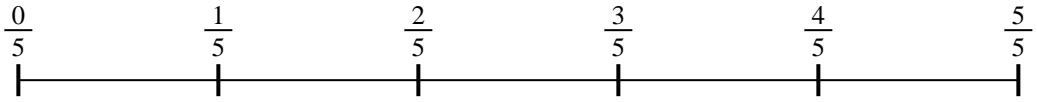

$^{2}/_{5}$:3

4)

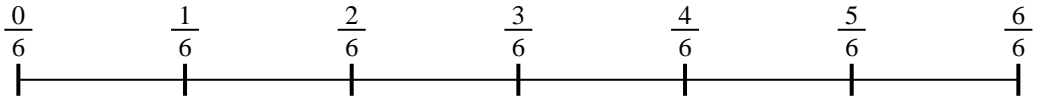

$^{5}/_{6}$:2

5)

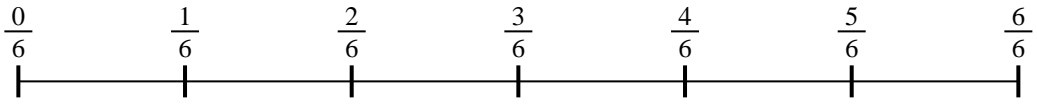

$^{3}/_{6}$:3

6)

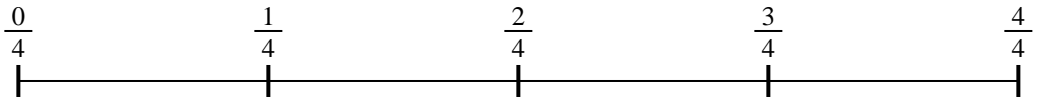

$^{3}/_{4}$:4

7)

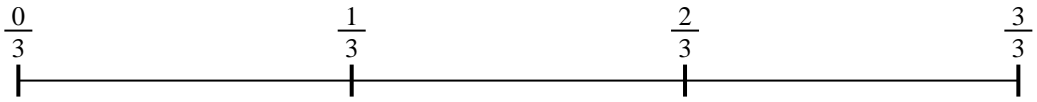

$^{2}/_{3}$:4

8)

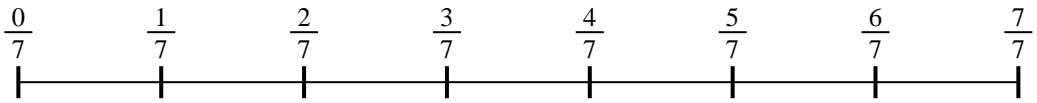

$^{2}/_{7}$:5

9)

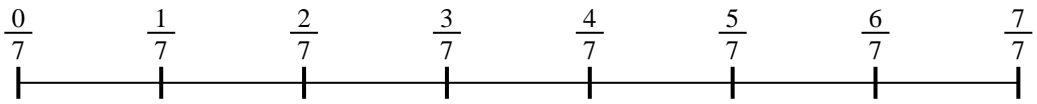

$^{3}/_{7}$:2

Risposte

1. _____
2. _____
3. _____
4. _____
5. _____
6. _____
7. _____
8. _____
9. _____

1-9	89	78	67	56	44	33	22	11	0

Divisioni sulla linea numerata Nome: **Soluzioni**

Usa la linea numerata per risolvere ogni problema. Il primo è un esempio.

1)

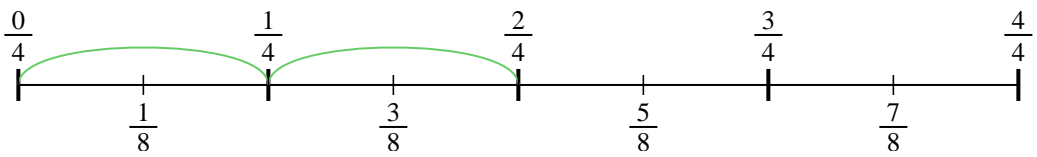

$\frac{2}{4}:2$

2)

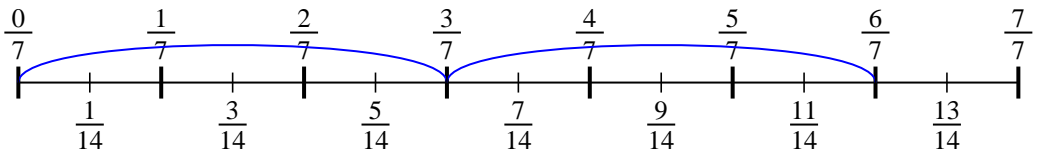

$\frac{6}{7}:2$

3)

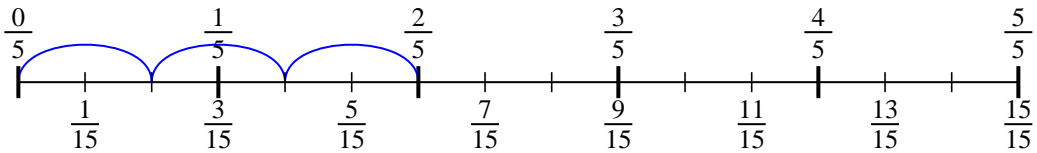

$\frac{2}{5}:3$

4)

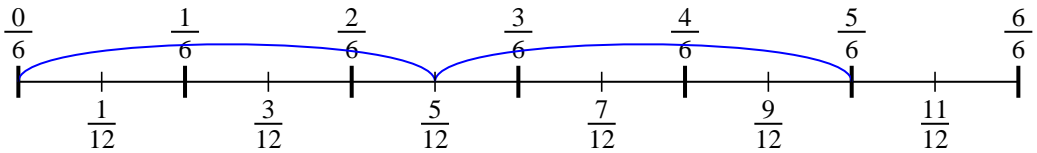

$\frac{5}{6}:2$

5)

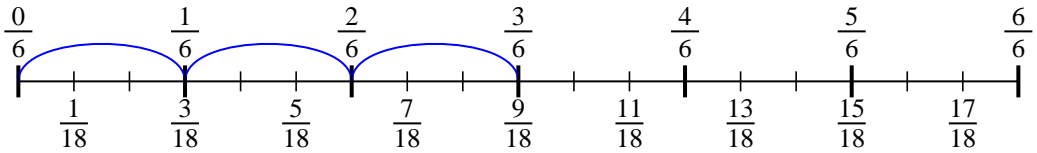

$\frac{3}{6}:3$

6)

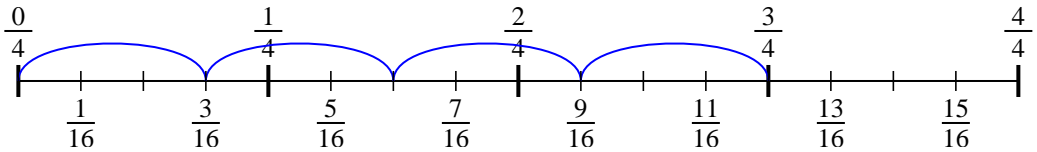

$\frac{3}{4}:4$

7)

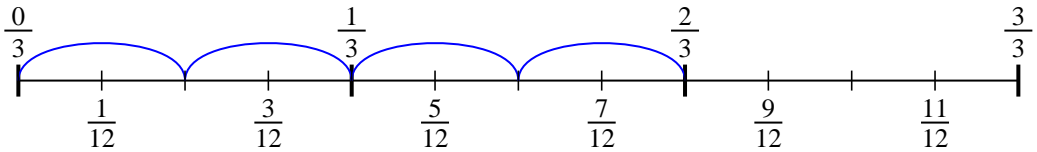

$\frac{2}{3}:4$

8)

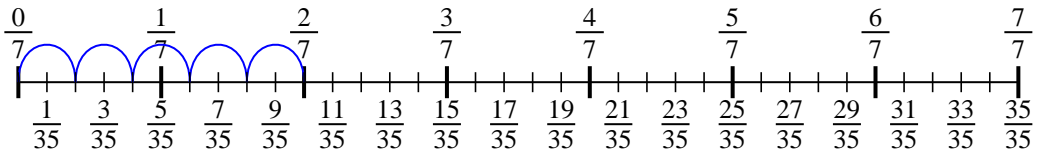

$\frac{2}{7}:5$

9)

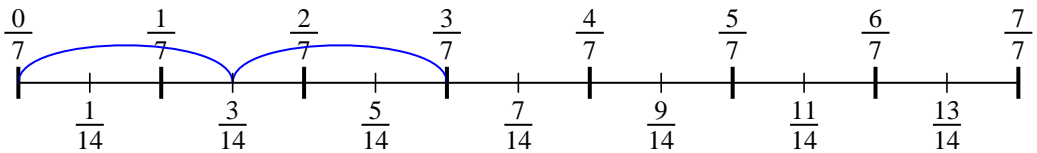

$\frac{3}{7}:2$

Risposte

1. $\frac{2}{8}$
2. $\frac{6}{14}$
3. $\frac{2}{15}$
4. $\frac{5}{12}$
5. $\frac{3}{18}$
6. $\frac{3}{16}$
7. $\frac{2}{12}$
8. $\frac{2}{35}$
9. $\frac{3}{14}$

1-9	89	78	67	56	44	33	22	11	0

Divisioni sulla linea numerata Nome:

Usa la linea numerata per risolvere ogni problema. Il primo è un esempio.

$^{2}/_{15}$	$^{2}/_{8}$	$^{2}/_{35}$	$^{5}/_{12}$
$^{2}/_{12}$	$^{3}/_{18}$	$^{6}/_{14}$	$^{3}/_{14}$
$^{3}/_{16}$			

1)

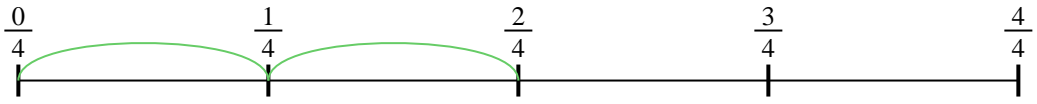

$^{2}/_{4}:2$

2)

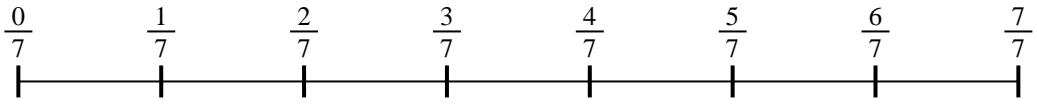

$^{6}/_{7}:2$

3)

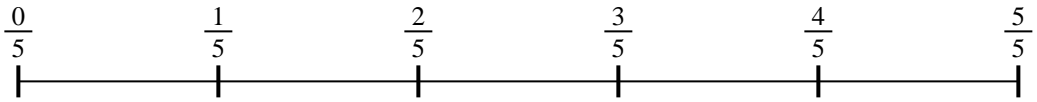

$^{2}/_{5}:3$

4)

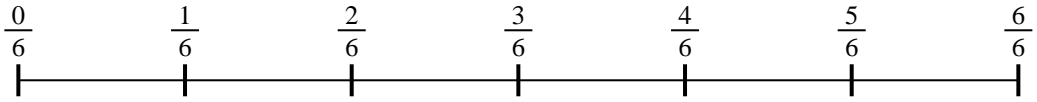

$^{5}/_{6}:2$

5)

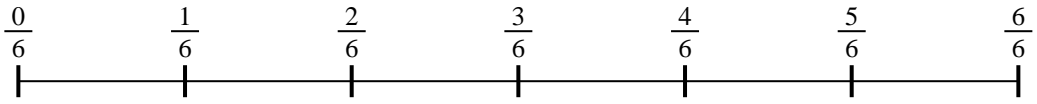

$^{3}/_{6}:3$

6)

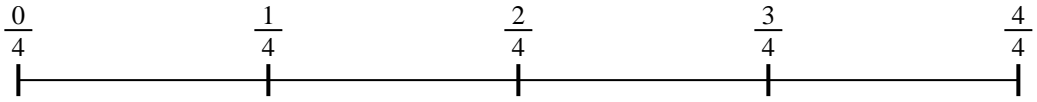

$^{3}/_{4}:4$

7)

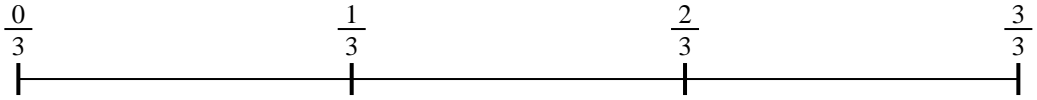

$^{2}/_{3}:4$

8)

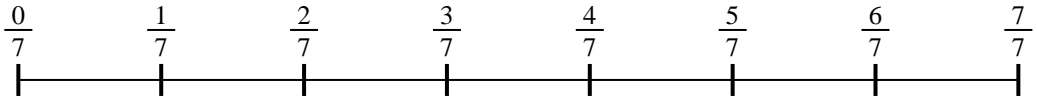

$^{2}/_{7}:5$

9)

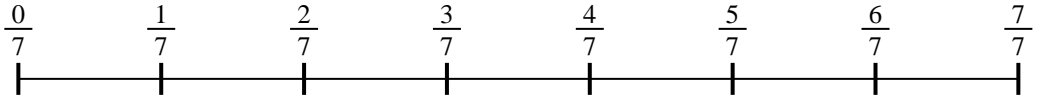

$^{3}/_{7}:2$

Risposte

1. _____
2. _____
3. _____
4. _____
5. _____
6. _____
7. _____
8. _____
9. _____

1-9	89	78	67	56	44	33	22	11	0

Divisioni sulla linea numerata Nome:

Usa la linea numerata per risolvere ogni problema. Il primo è un esempio.

1)

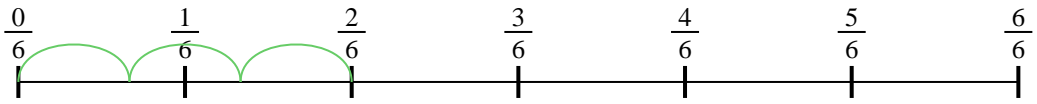

$^{2}/_{6}$:3

2)

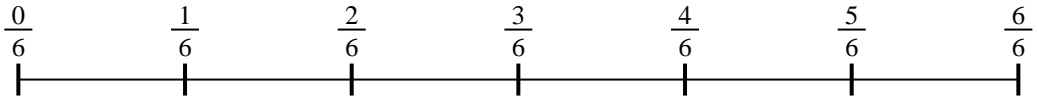

$^{2}/_{6}$:6

3)

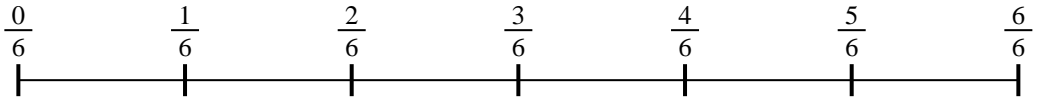

$^{3}/_{6}$:2

4)

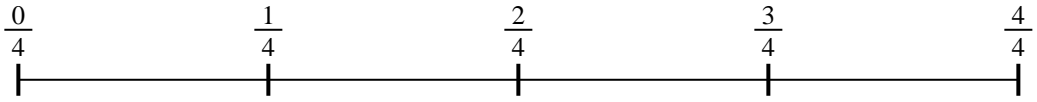

$^{2}/_{4}$:2

5)

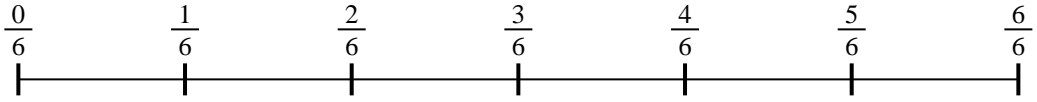

$^{4}/_{6}$:5

6)

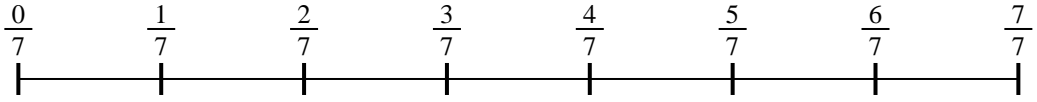

$^{6}/_{7}$:5

7)

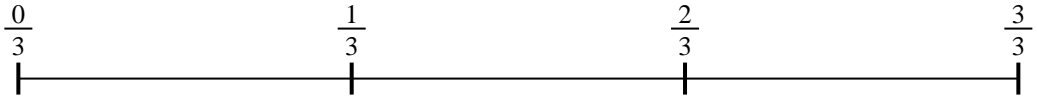

$^{2}/_{3}$:4

8)

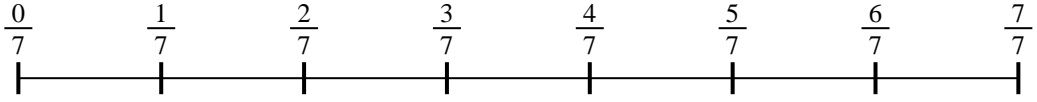

$^{5}/_{7}$:5

9)

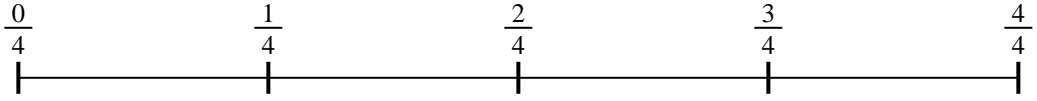

$^{3}/_{4}$:3

Risposte

1. _____
2. _____
3. _____
4. _____
5. _____
6. _____
7. _____
8. _____
9. _____

1-9	89	78	67	56	44	33	22	11	0

Divisioni sulla linea numerata Nome: **Soluzioni**

Usa la linea numerata per risolvere ogni problema. Il primo è un esempio.

1)

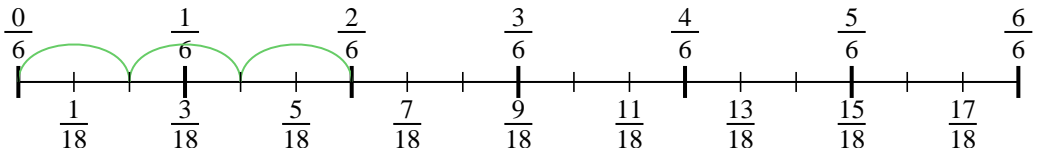

$\frac{2}{6}:3$

2)

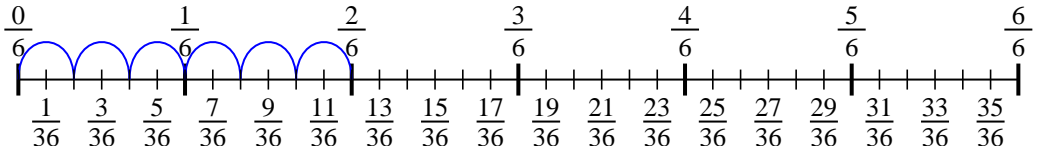

$\frac{2}{6}:6$

3)

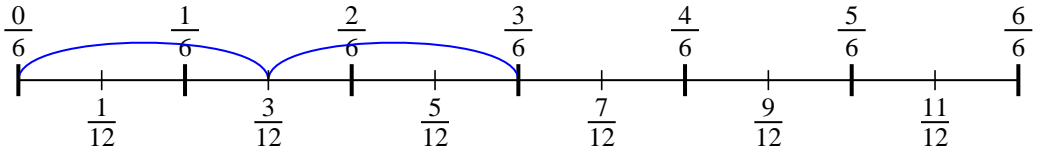

$\frac{3}{6}:2$

4)

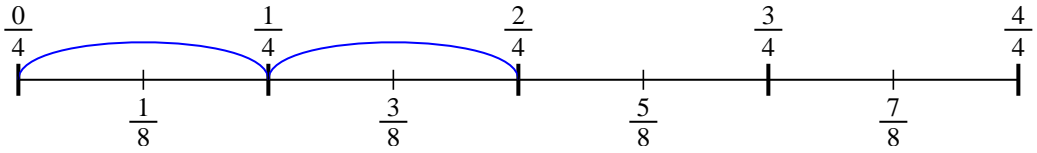

$\frac{2}{4}:2$

5)

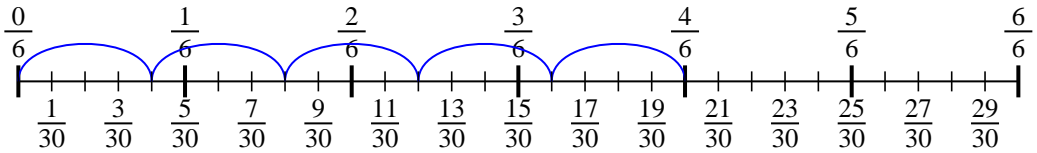

$\frac{4}{6}:5$

6)

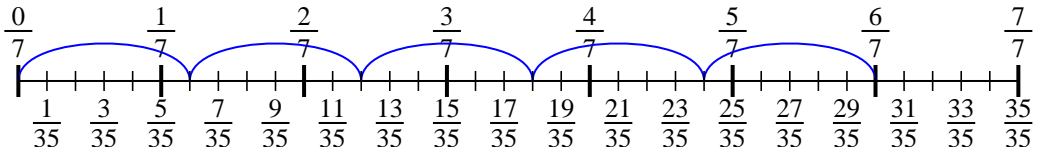

$\frac{6}{7}:5$

7)

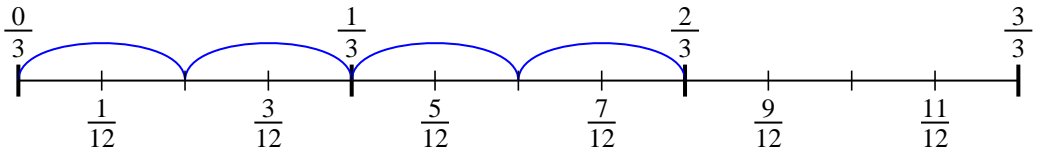

$\frac{2}{3}:4$

8)

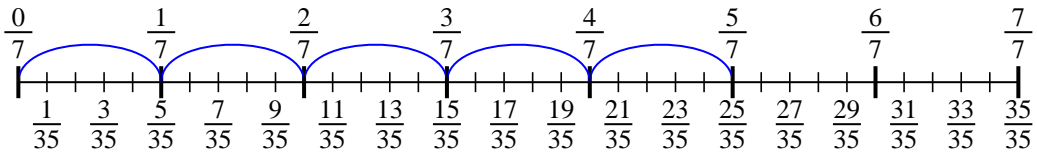

$\frac{5}{7}:5$

9)

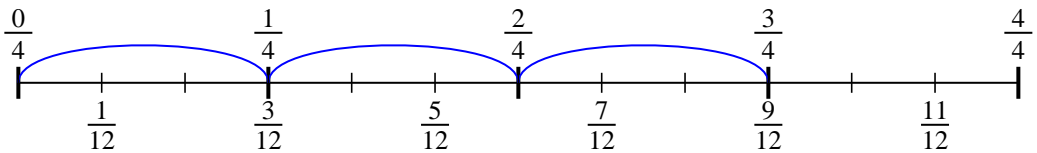

$\frac{3}{4}:3$

Risposte

1. $\frac{2}{18}$
2. $\frac{2}{36}$
3. $\frac{3}{12}$
4. $\frac{2}{8}$
5. $\frac{4}{30}$
6. $\frac{6}{35}$
7. $\frac{2}{12}$
8. $\frac{5}{35}$
9. $\frac{3}{12}$

1-9	89	78	67	56	44	33	22	11	0

Divisioni sulla linea numerata Nome:

Usa la linea numerata per risolvere ogni problema. Il primo è un esempio.

$^{2}/_{18}$	$^{2}/_{8}$	$^{2}/_{36}$	$^{3}/_{12}$
$^{6}/_{35}$	$^{5}/_{35}$	$^{4}/_{30}$	$^{2}/_{12}$
$^{3}/_{12}$			

1)

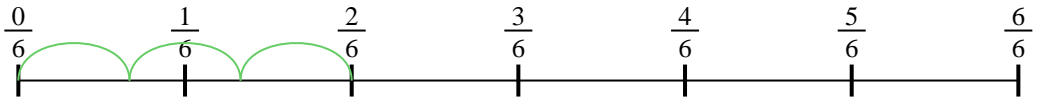

$^{2}/_{6}$:3

2)

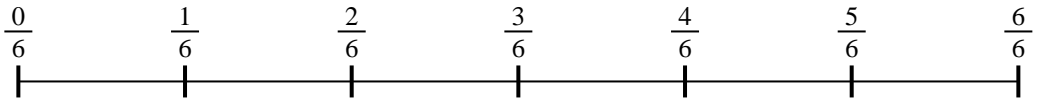

$^{2}/_{6}$:6

3)

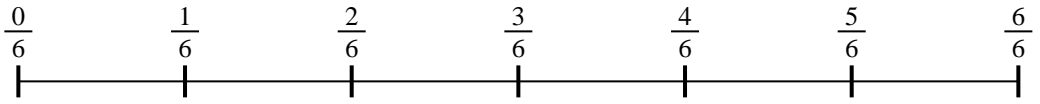

$^{3}/_{6}$:2

4)

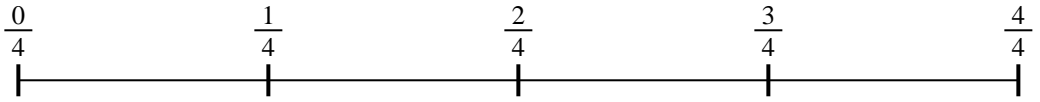

$^{2}/_{4}$:2

5)

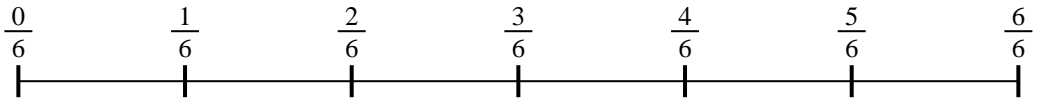

$^{4}/_{6}$:5

6)

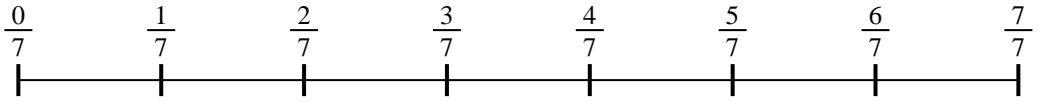

$^{6}/_{7}$:5

7)

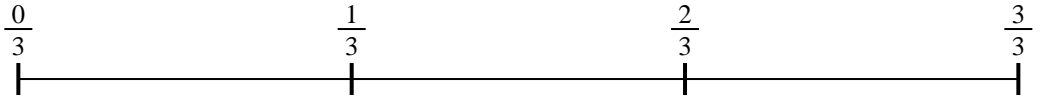

$^{2}/_{3}$:4

8)

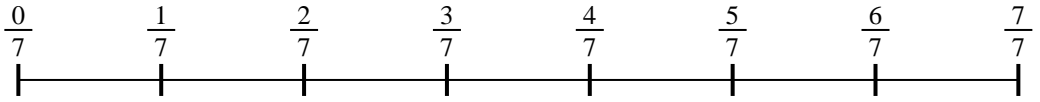

$^{5}/_{7}$:5

9)

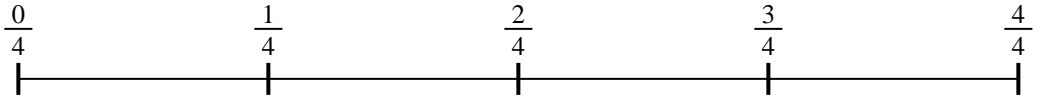

$^{3}/_{4}$:3

Risposte

1. _____
2. _____
3. _____
4. _____
5. _____
6. _____
7. _____
8. _____
9. _____

1-9	89	78	67	56	44	33	22	11	0

Divisioni sulla linea numerata Nome:

Usa la linea numerata per risolvere ogni problema. Il primo è un esempio.

1)

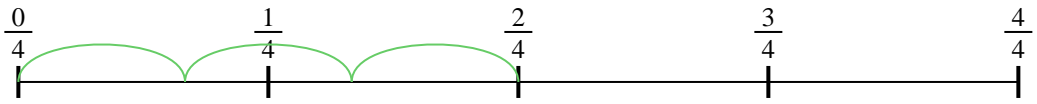

$^{2}/_{4}:3$

2)

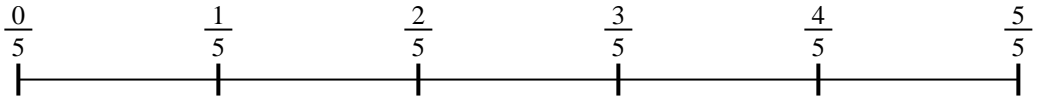

$^{4}/_{5}:3$

3)

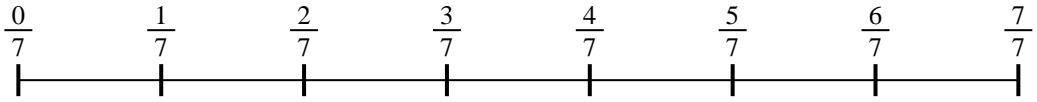

$^{5}/_{7}:4$

4)

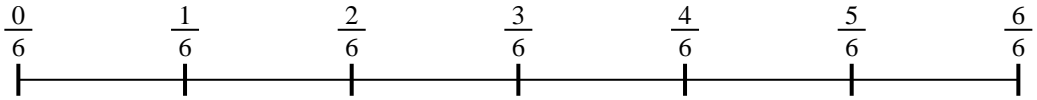

$^{3}/_{6}:6$

5)

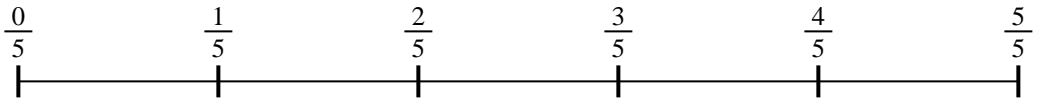

$^{4}/_{5}:5$

6)

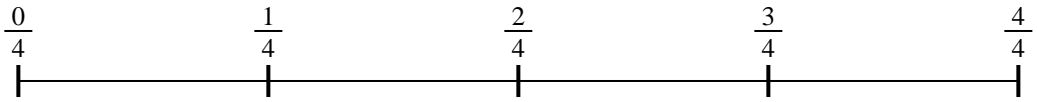

$^{3}/_{4}:5$

7)

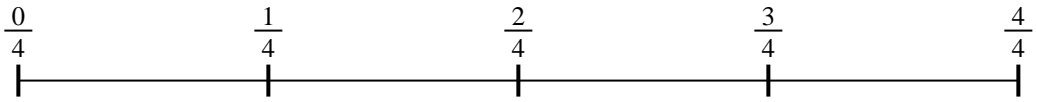

$^{3}/_{4}:2$

8)

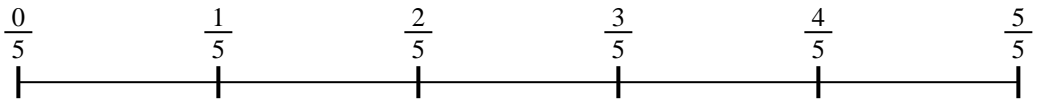

$^{4}/_{5}:4$

9)

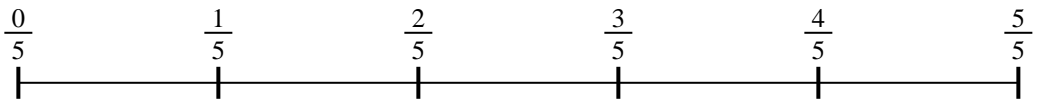

$^{3}/_{5}:4$

Risposte

1. _____
2. _____
3. _____
4. _____
5. _____
6. _____
7. _____
8. _____
9. _____

1-9	89	78	67	56	44	33	22	11	0

Divisioni sulla linea numerata Nome: **Soluzioni**

Usa la linea numerata per risolvere ogni problema. Il primo è un esempio.

1)

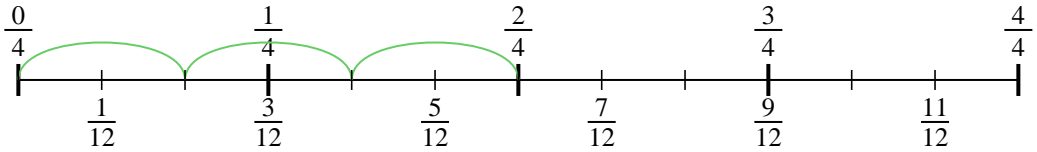

$\frac{2}{4}:3$

2)

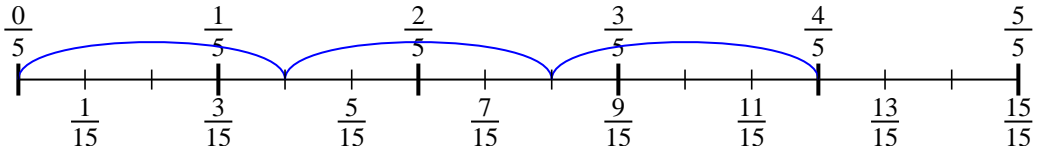

$\frac{4}{5}:3$

3)

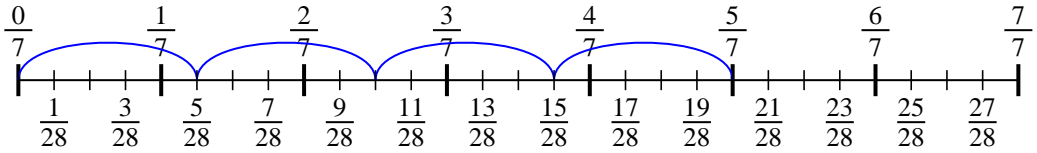

$\frac{5}{7}:4$

4)

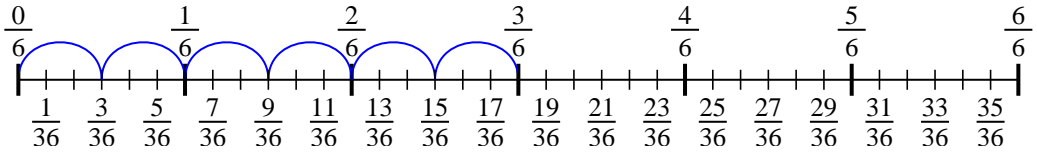

$\frac{3}{6}:6$

5)

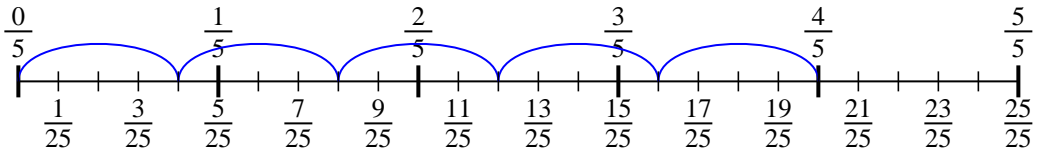

$\frac{4}{5}:5$

6)

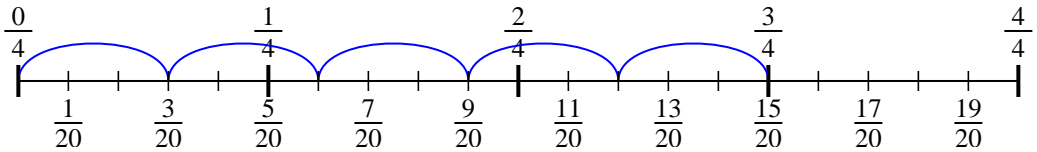

$\frac{3}{4}:5$

7)

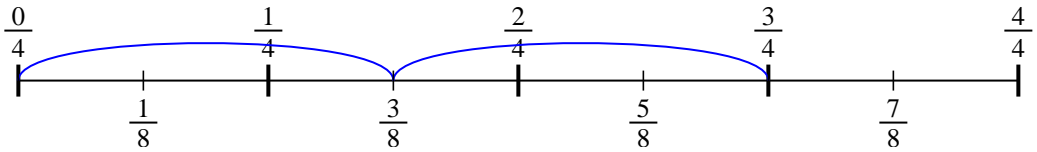

$\frac{3}{4}:2$

8)

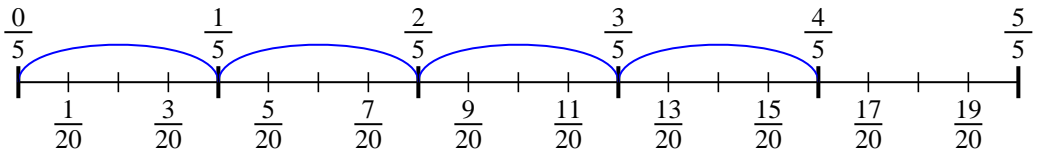

$\frac{4}{5}:4$

9)

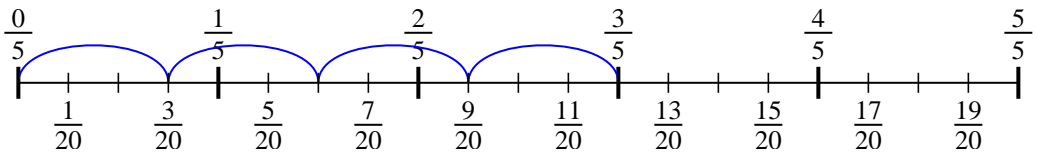

$\frac{3}{5}:4$

Risposte

1. $\frac{2}{12}$
2. $\frac{4}{15}$
3. $\frac{5}{28}$
4. $\frac{3}{36}$
5. $\frac{4}{25}$
6. $\frac{3}{20}$
7. $\frac{3}{8}$
8. $\frac{4}{20}$
9. $\frac{3}{20}$

1-9	89	78	67	56	44	33	22	11	0

Divisioni sulla linea numerata Nome:

Usa la linea numerata per risolvere ogni problema. Il primo è un esempio.

$^{3}/_{20}$	$^{3}/_{20}$	$^{3}/_{36}$	$^{4}/_{15}$
$^{4}/_{20}$	$^{3}/_{8}$	$^{2}/_{12}$	$^{4}/_{25}$
$^{5}/_{28}$			

1)

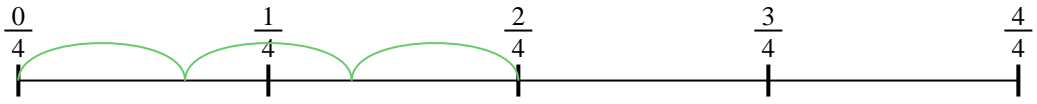

$^{2}/_{4}:3$

2)

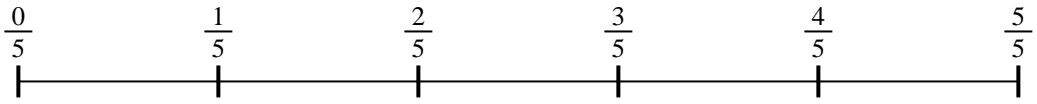

$^{4}/_{5}:3$

3)

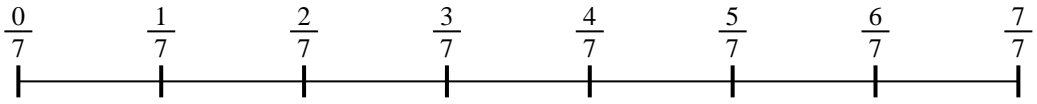

$^{5}/_{7}:4$

4)

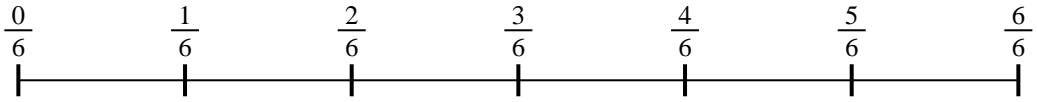

$^{3}/_{6}:6$

5)

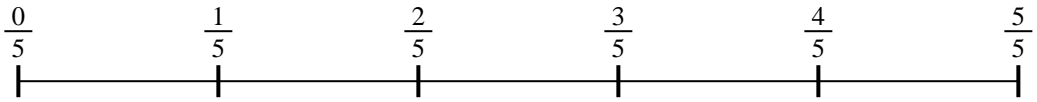

$^{4}/_{5}:5$

6)

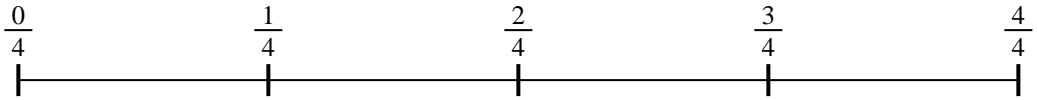

$^{3}/_{4}:5$

7)

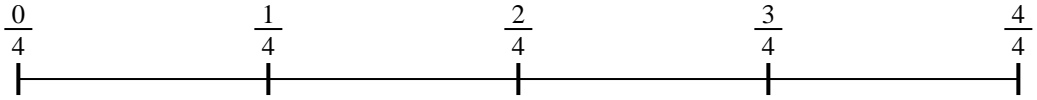

$^{3}/_{4}:2$

8)

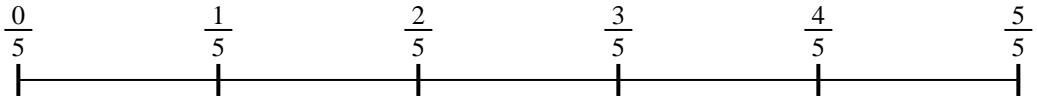

$^{4}/_{5}:4$

9)

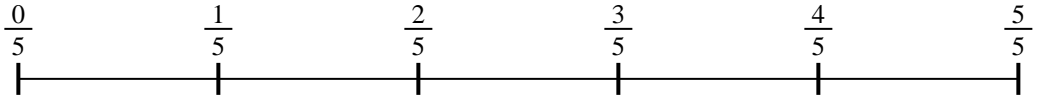

$^{3}/_{5}:4$

Risposte

1. _____
2. _____
3. _____
4. _____
5. _____
6. _____
7. _____
8. _____
9. _____

1-9	89	78	67	56	44	33	22	11	0

Divisioni sulla linea numerata Nome:

Usa la linea numerata per risolvere ogni problema. Il primo è un esempio.

1)

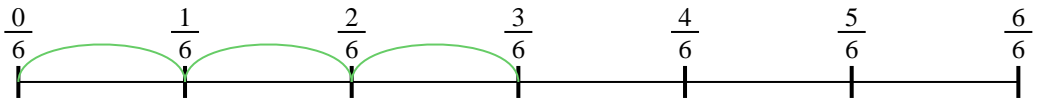

$\frac{3}{6}:3$

2)

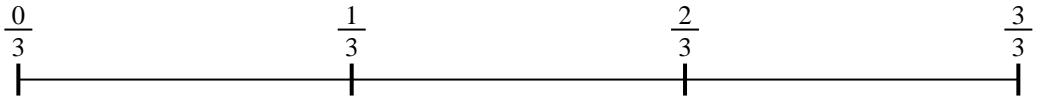

$\frac{2}{3}:6$

3)

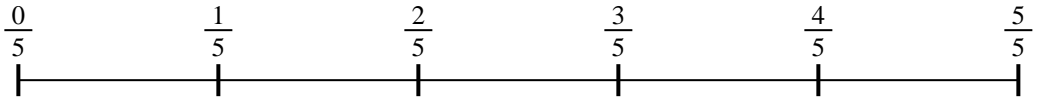

$\frac{4}{5}:6$

4)

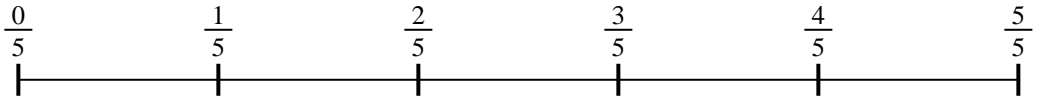

$\frac{2}{5}:2$

5)

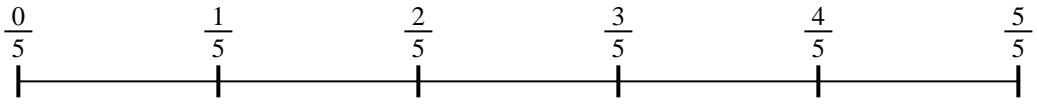

$\frac{3}{5}:5$

6)

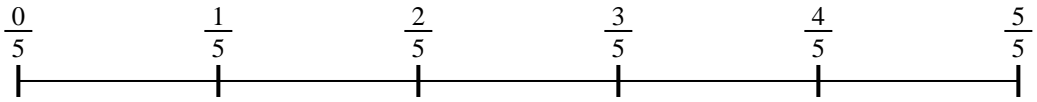

$\frac{4}{5}:4$

7)

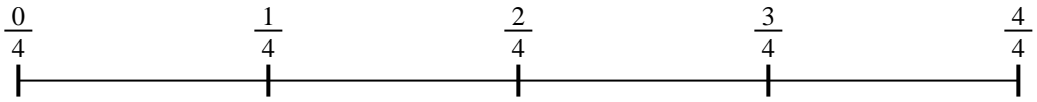

$\frac{2}{4}:5$

8)

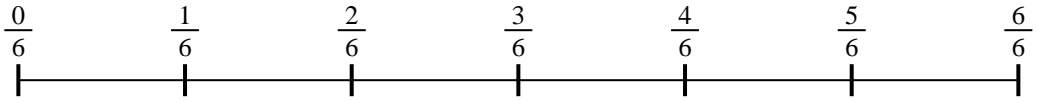

$\frac{3}{6}:4$

9)

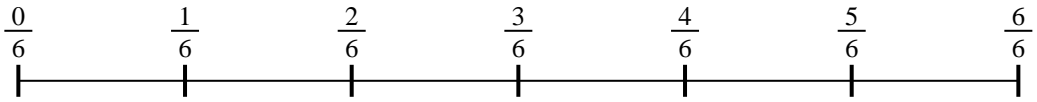

$\frac{3}{6}:6$

Risposte

1. _____
2. _____
3. _____
4. _____
5. _____
6. _____
7. _____
8. _____
9. _____

1-9	89	78	67	56	44	33	22	11	0

Divisioni sulla linea numerata Nome: **Soluzioni**

Usa la linea numerata per risolvere ogni problema. Il primo è un esempio.

1)

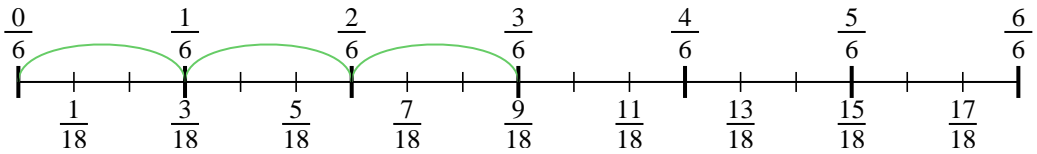

$^{3}/_{6}$:3

2)

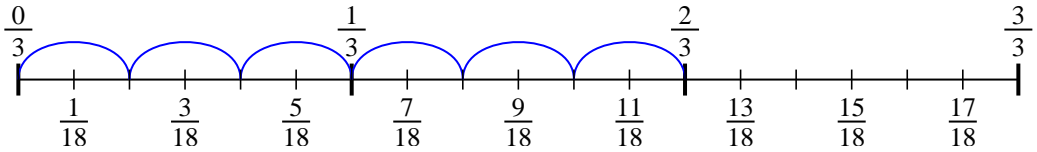

$^{2}/_{3}$:6

3)

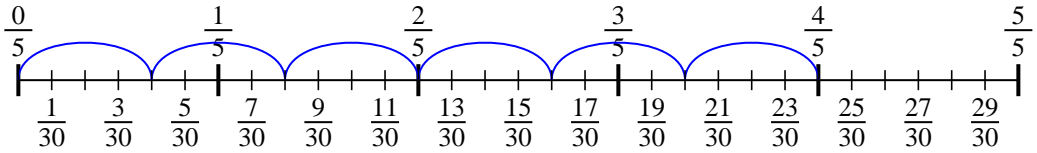

$^{4}/_{5}$:6

4)

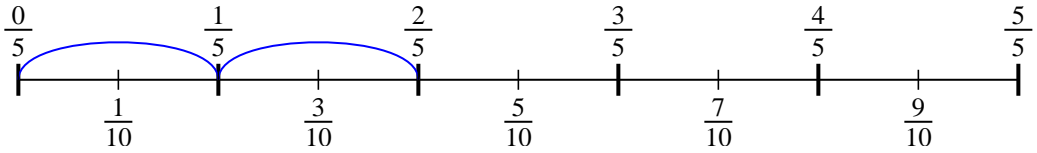

$^{2}/_{5}$:2

5)

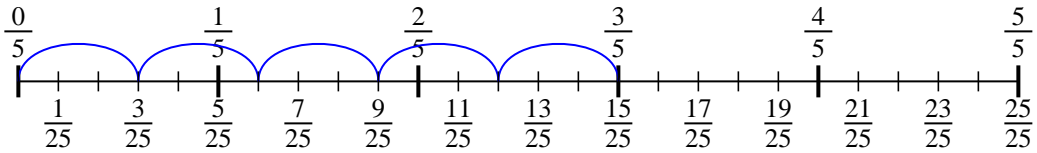

$^{3}/_{5}$:5

6)

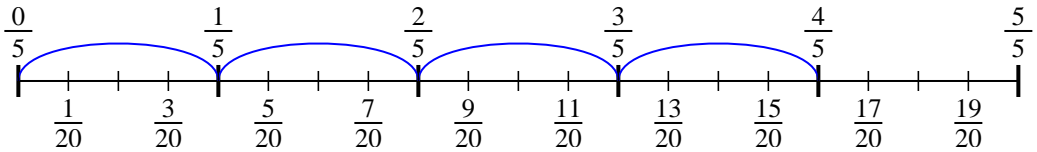

$^{4}/_{5}$:4

7)

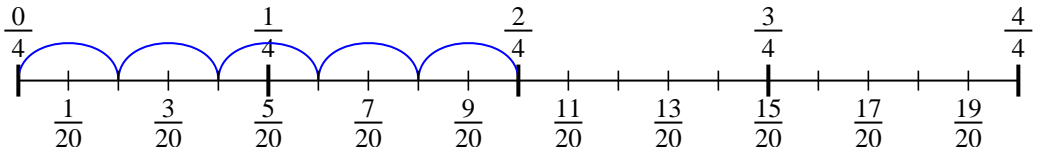

$^{2}/_{4}$:5

8)

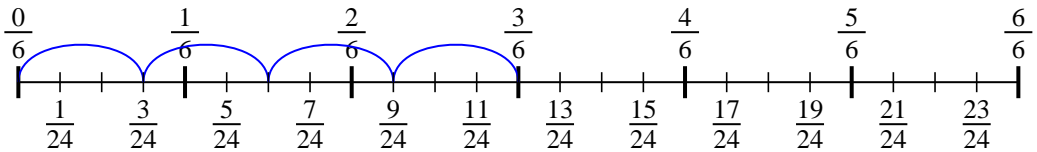

$^{3}/_{6}$:4

9)

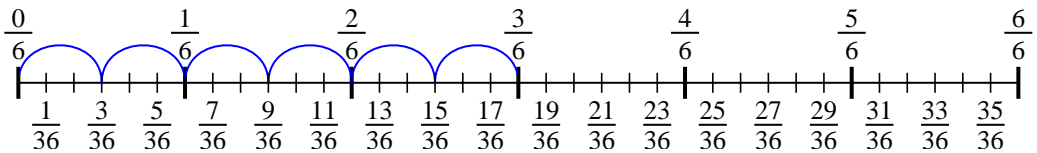

$^{3}/_{6}$:6

Risposte

1. $^{3}/_{18}$
2. $^{2}/_{18}$
3. $^{4}/_{30}$
4. $^{2}/_{10}$
5. $^{3}/_{25}$
6. $^{4}/_{20}$
7. $^{2}/_{20}$
8. $^{3}/_{24}$
9. $^{3}/_{36}$

1-9	89	78	67	56	44	33	22	11	0

Divisioni sulla linea numerata Nome:

Usa la linea numerata per risolvere ogni problema. Il primo è un esempio.

$^{3}/_{24}$	$^{2}/_{20}$	$^{4}/_{20}$	$^{2}/_{18}$
$^{2}/_{10}$	$^{3}/_{18}$	$^{4}/_{30}$	$^{3}/_{25}$
$^{3}/_{36}$			

1)

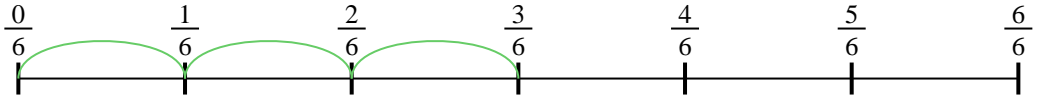

$^{3}/_{6}$:3

2)

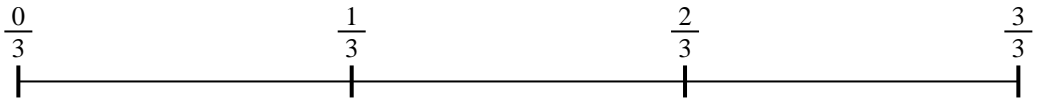

$^{2}/_{3}$:6

3)

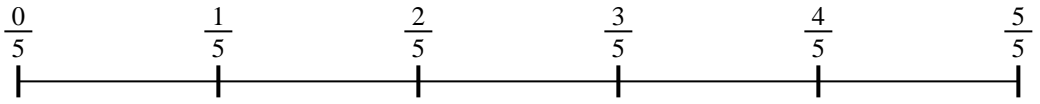

$^{4}/_{5}$:6

4)

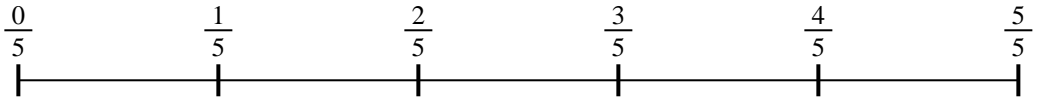

$^{2}/_{5}$:2

5)

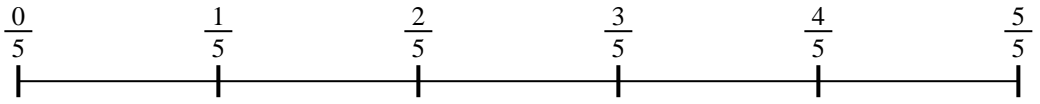

$^{3}/_{5}$:5

6)

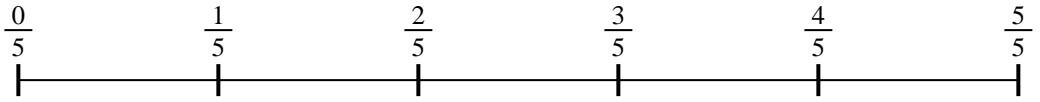

$^{4}/_{5}$:4

7)

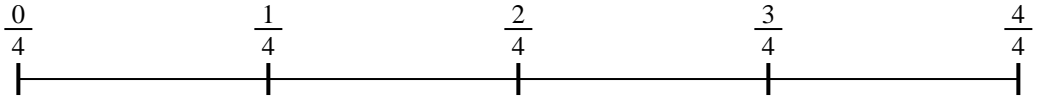

$^{2}/_{4}$:5

8)

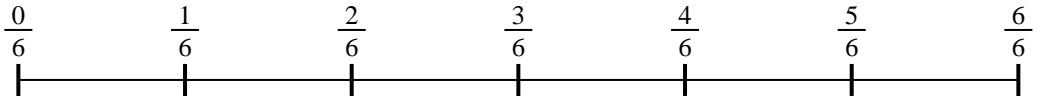

$^{3}/_{6}$:4

9)

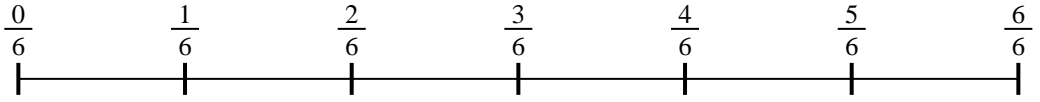

$^{3}/_{6}$:6

Risposte

1. _____
2. _____
3. _____
4. _____
5. _____
6. _____
7. _____
8. _____
9. _____

1-9	89	78	67	56	44	33	22	11	0

Divisioni sulla linea numerata Nome:

Usa la linea numerata per risolvere ogni problema. Il primo è un esempio.

1)

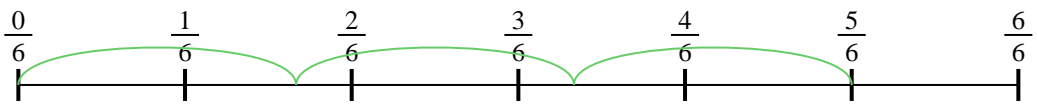

$\frac{5}{6}:3$

2)

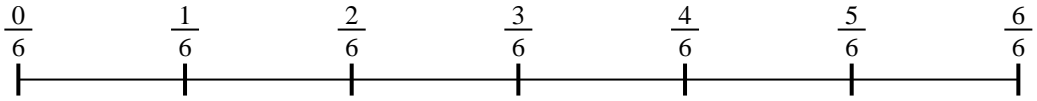

$\frac{5}{6}:6$

3)

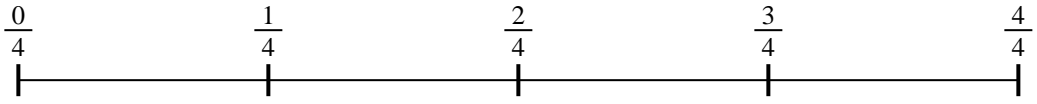

$\frac{3}{4}:5$

4)

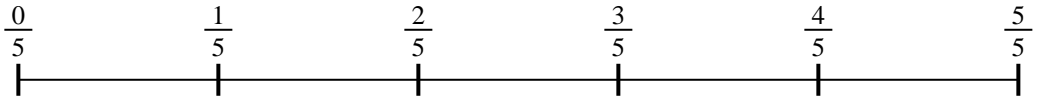

$\frac{4}{5}:2$

5)

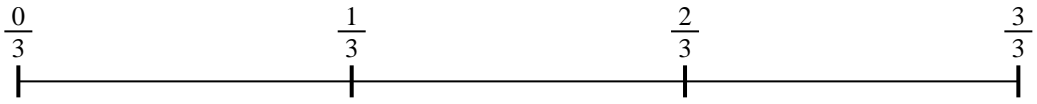

$\frac{2}{3}:5$

6)

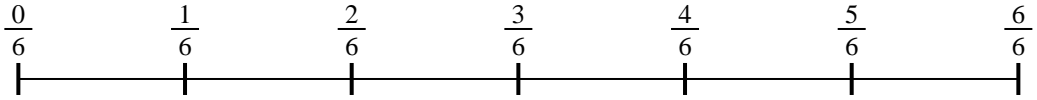

$\frac{5}{6}:5$

7)

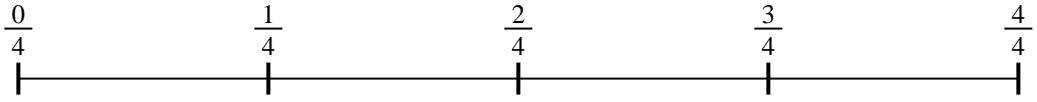

$\frac{3}{4}:3$

8)

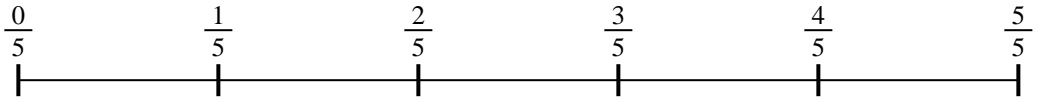

$\frac{3}{5}:4$

9)

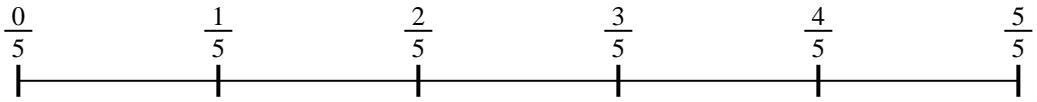

$\frac{4}{5}:3$

Risposte

1. _____
2. _____
3. _____
4. _____
5. _____
6. _____
7. _____
8. _____
9. _____

1-9	89	78	67	56	44	33	22	11	0

Divisioni sulla linea numerata Nome: **Soluzioni**

Usa la linea numerata per risolvere ogni problema. Il primo è un esempio.

1)

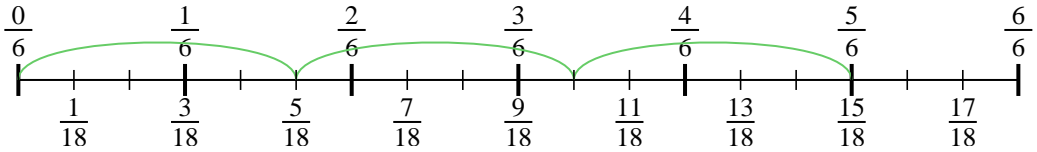

$\frac{5}{6}:3$

2)

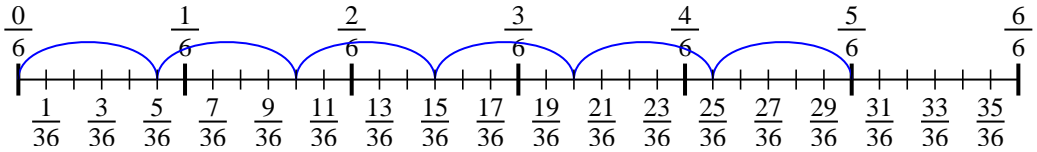

$\frac{5}{6}:6$

3)

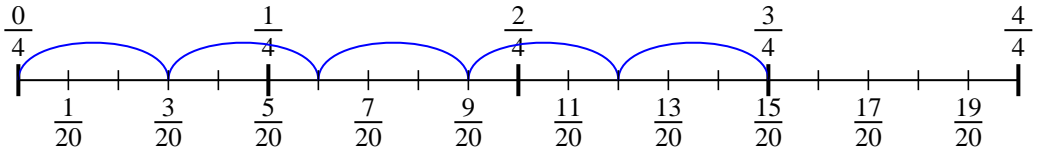

$\frac{3}{4}:5$

4)

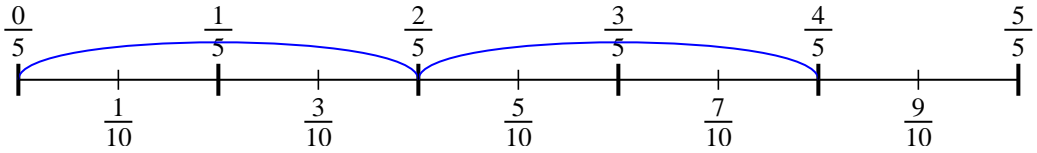

$\frac{4}{5}:2$

5)

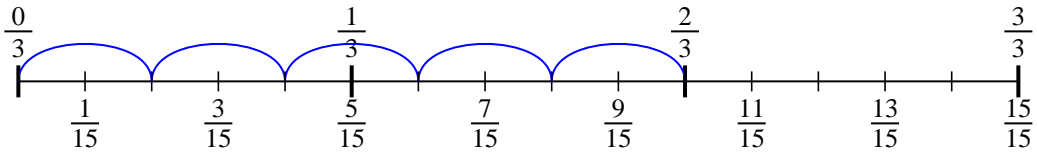

$\frac{2}{3}:5$

6)

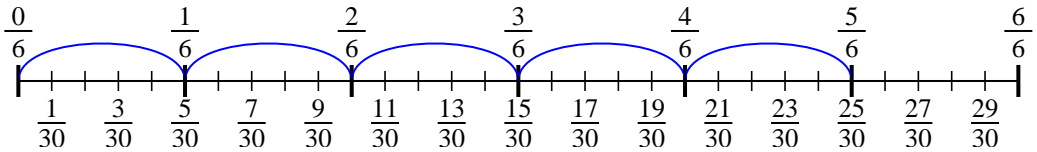

$\frac{5}{6}:5$

7)

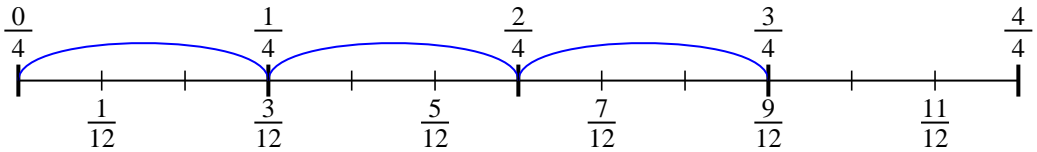

$\frac{3}{4}:3$

8)

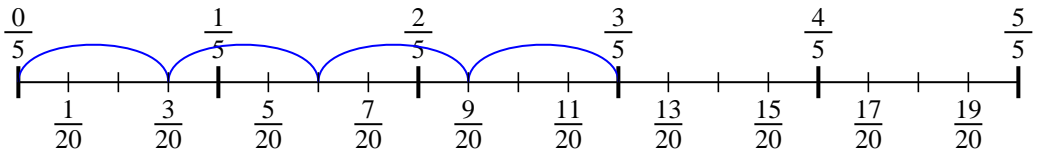

$\frac{3}{5}:4$

9)

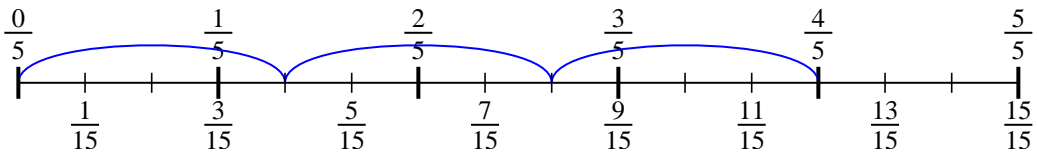

$\frac{4}{5}:3$

Risposte

1. $\frac{5}{18}$
2. $\frac{5}{36}$
3. $\frac{3}{20}$
4. $\frac{4}{10}$
5. $\frac{2}{15}$
6. $\frac{5}{30}$
7. $\frac{3}{12}$
8. $\frac{3}{20}$
9. $\frac{4}{15}$

1-9	89	78	67	56	44	33	22	11	0

Divisioni sulla linea numerata Nome:

Usa la linea numerata per risolvere ogni problema. Il primo è un esempio.

$^{3}/_{20}$	$^{4}/_{15}$	$^{4}/_{10}$	$^{5}/_{18}$
$^{5}/_{30}$	$^{3}/_{12}$	$^{5}/_{36}$	$^{3}/_{20}$
$^{2}/_{15}$			

1)

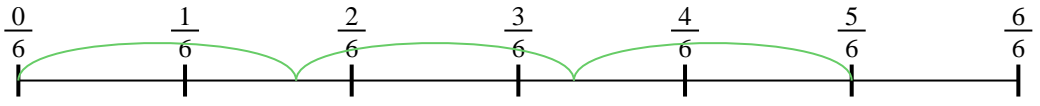

$^{5}/_{6}:3$

2)

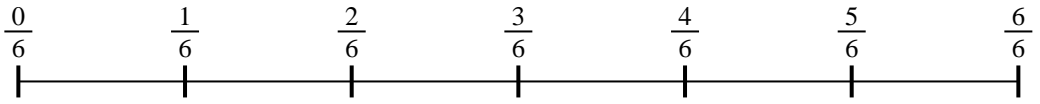

$^{5}/_{6}:6$

3)

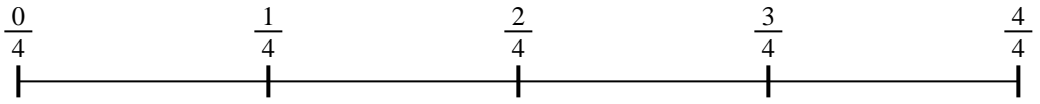

$^{3}/_{4}:5$

4)

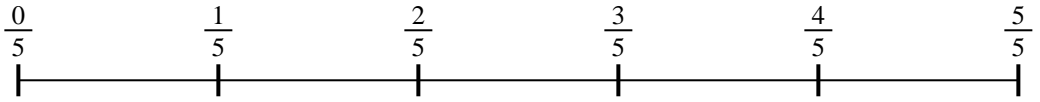

$^{4}/_{5}:2$

5)

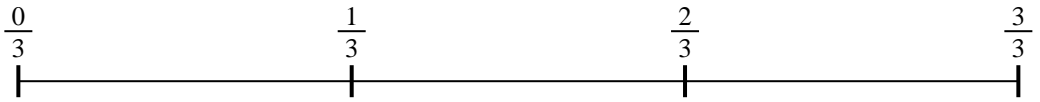

$^{2}/_{3}:5$

6)

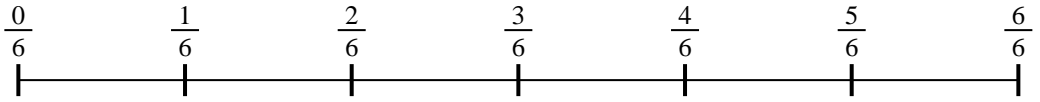

$^{5}/_{6}:5$

7)

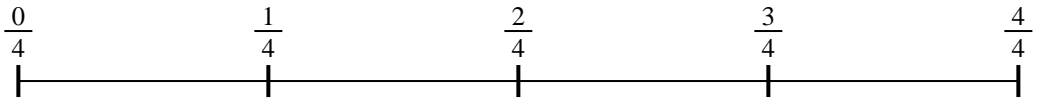

$^{3}/_{4}:3$

8)

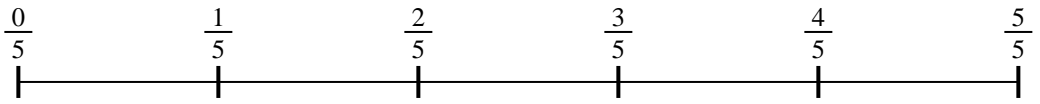

$^{3}/_{5}:4$

9)

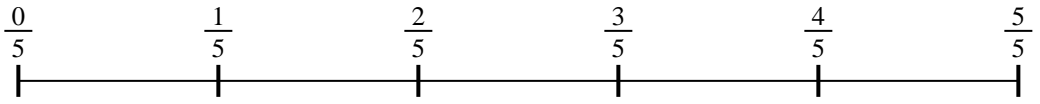

$^{4}/_{5}:3$

Risposte

1. _____
2. _____
3. _____
4. _____
5. _____
6. _____
7. _____
8. _____
9. _____

1-9	89	78	67	56	44	33	22	11	0