Divisioni sulla linea numerata Nome:

Usa la linea numerata per risolvere ogni problema. Il primo è un esempio.

1)

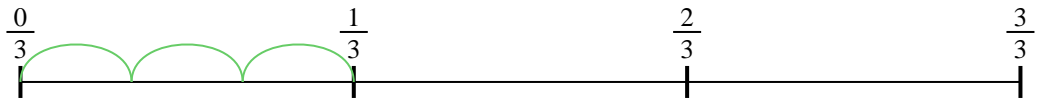

$\frac{1}{3}:3$

2)

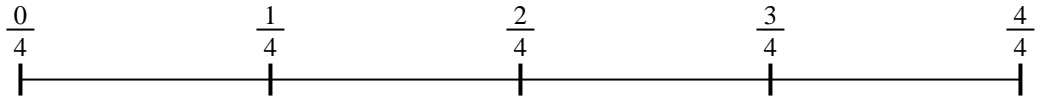

$\frac{1}{4}:2$

3)

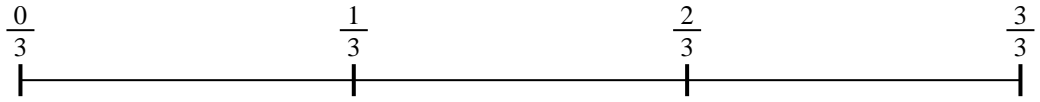

$\frac{1}{3}:6$

4)

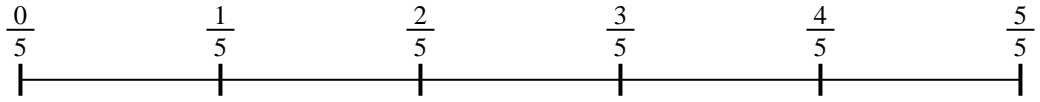

$\frac{1}{5}:5$

5)

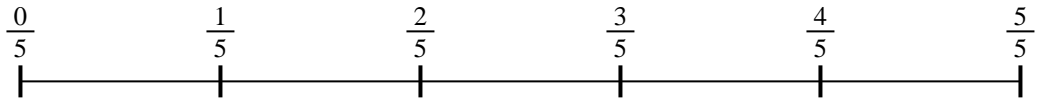

$\frac{1}{5}:3$

6)

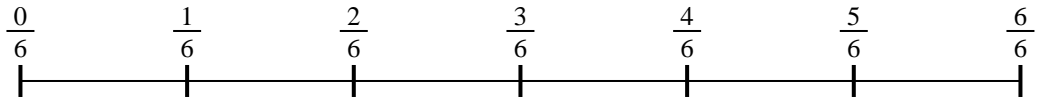

$\frac{1}{6}:5$

7)

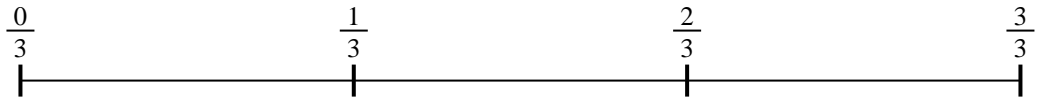

$\frac{1}{3}:4$

8)

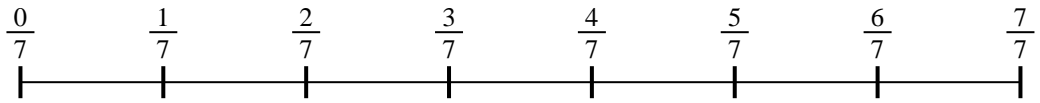

$\frac{1}{7}:2$

9)

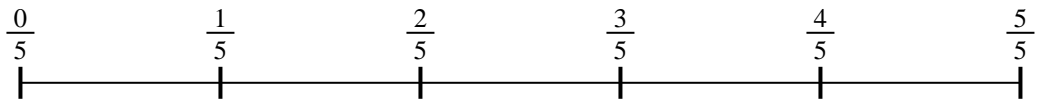

$\frac{1}{5}:2$

Risposte

1. _____
2. _____
3. _____
4. _____
5. _____
6. _____
7. _____
8. _____
9. _____

1-9	89	78	67	56	44	33	22	11	0

Divisioni sulla linea numerata

Nome: **Soluzioni**

Usa la linea numerata per risolvere ogni problema. Il primo è un esempio.

1)

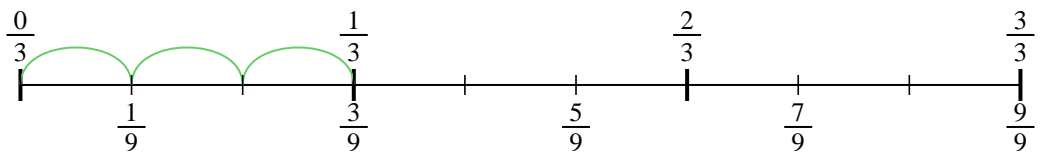

$\frac{1}{3}:3$

2)

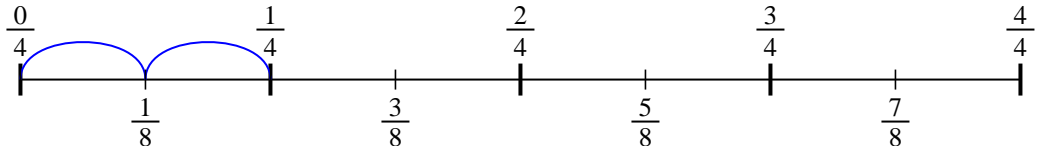

$\frac{1}{4}:2$

3)

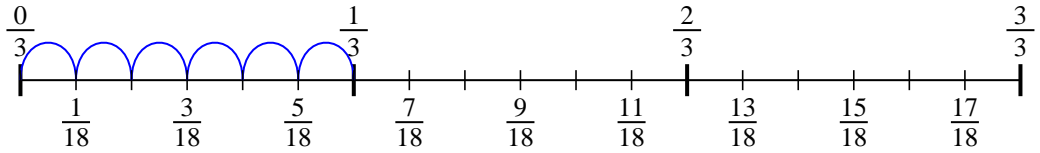

$\frac{1}{3}:6$

4)

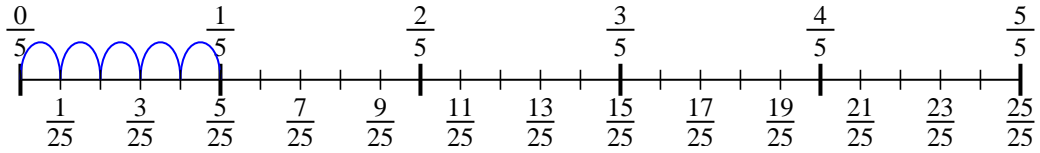

$\frac{1}{5}:5$

5)

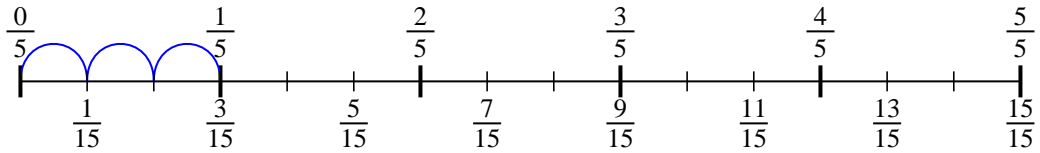

$\frac{1}{5}:3$

6)

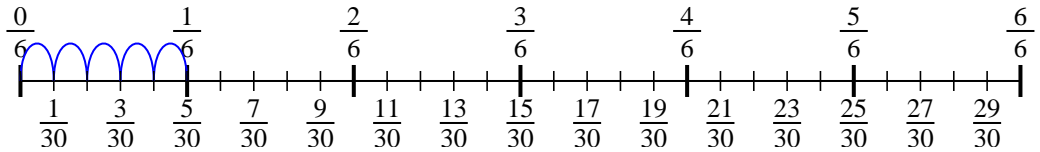

$\frac{1}{6}:5$

7)

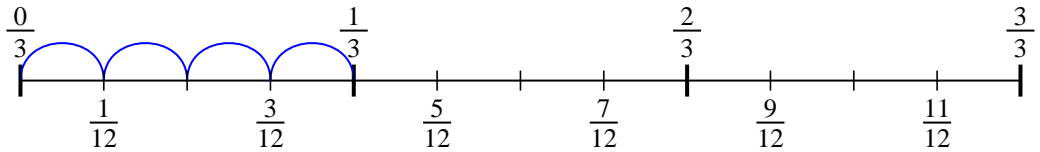

$\frac{1}{3}:4$

8)

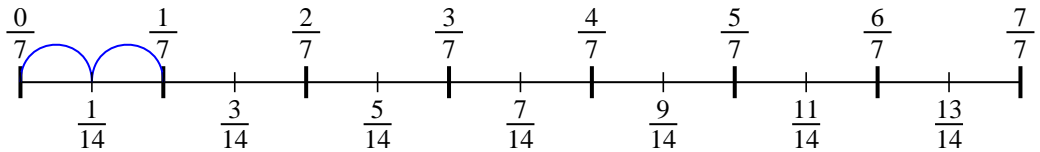

$\frac{1}{7}:2$

9)

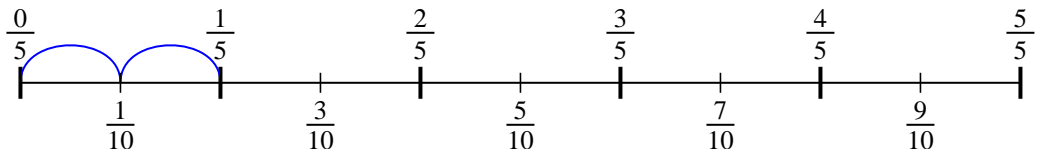

$\frac{1}{5}:2$

Risposte

1. $\frac{1}{9}$
2. $\frac{1}{8}$
3. $\frac{1}{18}$
4. $\frac{1}{25}$
5. $\frac{1}{15}$
6. $\frac{1}{30}$
7. $\frac{1}{12}$
8. $\frac{1}{14}$
9. $\frac{1}{10}$

1-9	89	78	67	56	44	33	22	11	0

Divisioni sulla linea numerata

Nome:

Usa la linea numerata per risolvere ogni problema. Il primo è un esempio.

$1/14$	$1/9$	$1/30$	$1/10$
$1/18$	$1/8$	$1/25$	$1/15$
$1/12$			

1)

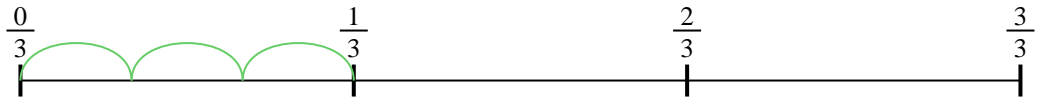

$1/3 : 3$

2)

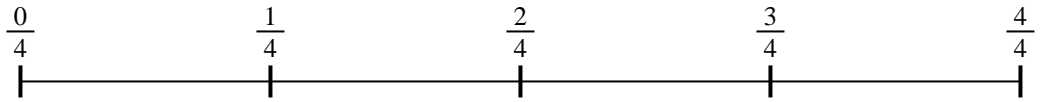

$1/4 : 2$

3)

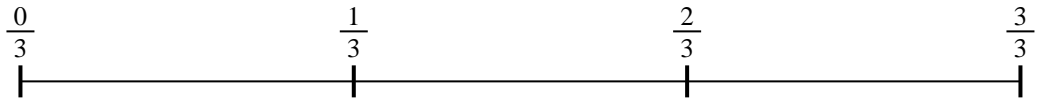

$1/3 : 6$

4)

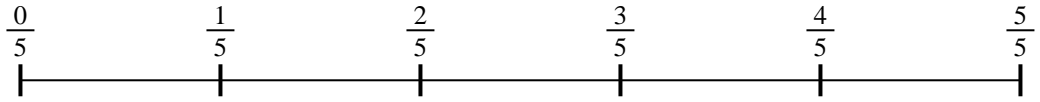

$1/5 : 5$

5)

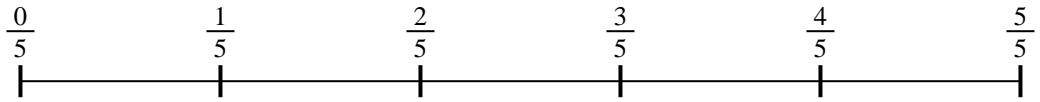

$1/5 : 3$

6)

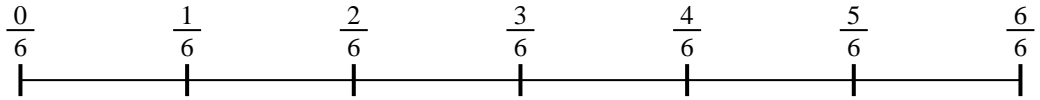

$1/6 : 5$

7)

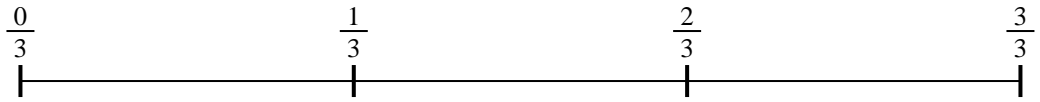

$1/3 : 4$

8)

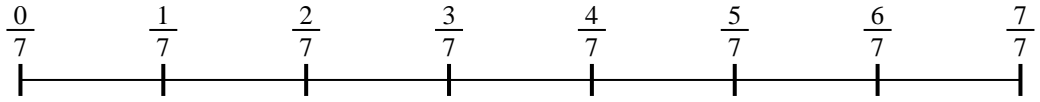

$1/7 : 2$

9)

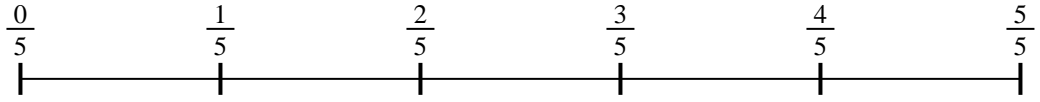

$1/5 : 2$

Risposte

1. _____
2. _____
3. _____
4. _____
5. _____
6. _____
7. _____
8. _____
9. _____

1-9	89	78	67	56	44	33	22	11	0

Divisioni sulla linea numerata Nome:

Usa la linea numerata per risolvere ogni problema. Il primo è un esempio.

1)

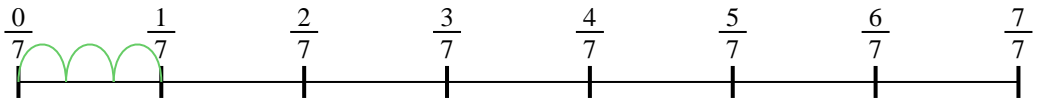

$\frac{1}{7}:3$

2)

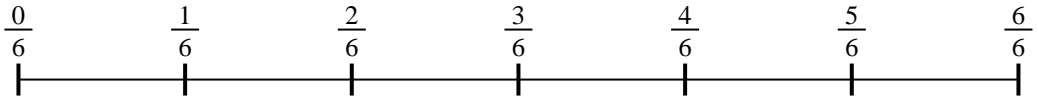

$\frac{1}{6}:5$

3)

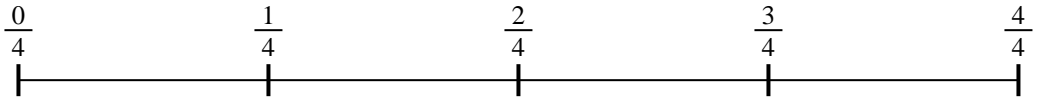

$\frac{1}{4}:3$

4)

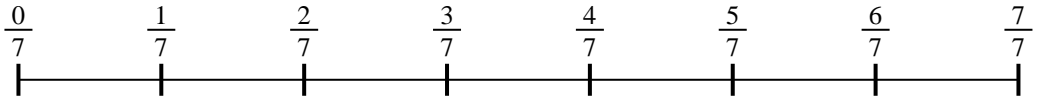

$\frac{1}{7}:2$

5)

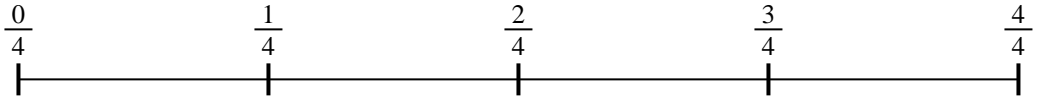

$\frac{1}{4}:5$

6)

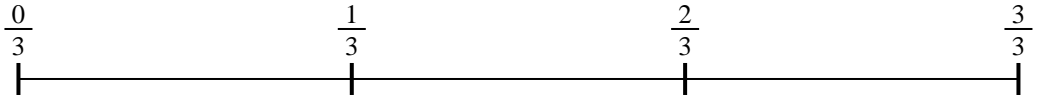

$\frac{1}{3}:6$

7)

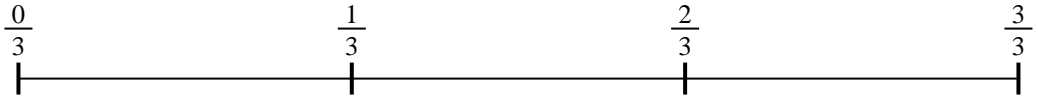

$\frac{1}{3}:4$

8)

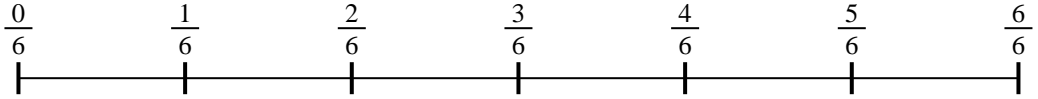

$\frac{1}{6}:3$

9)

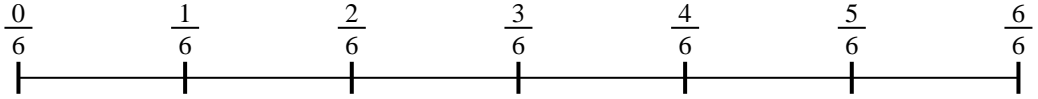

$\frac{1}{6}:2$

Risposte

1. _____
2. _____
3. _____
4. _____
5. _____
6. _____
7. _____
8. _____
9. _____

1-9	89	78	67	56	44	33	22	11	0

Divisioni sulla linea numerata Nome: **Soluzioni**

Usa la linea numerata per risolvere ogni problema. Il primo è un esempio.

1)

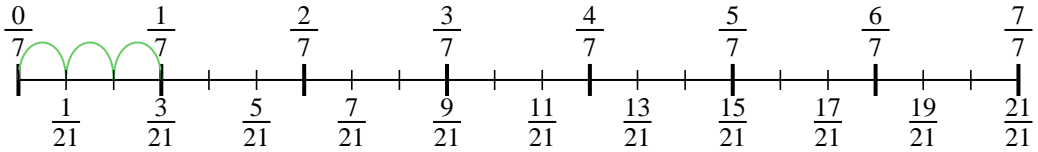

$\frac{1}{7}:3$

2)

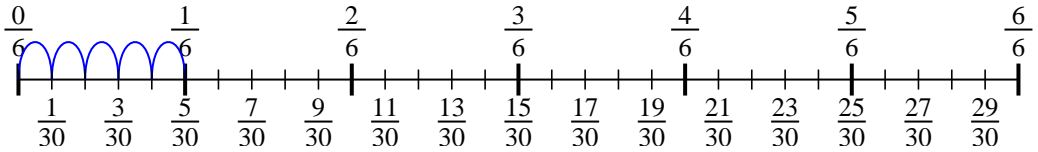

$\frac{1}{6}:5$

3)

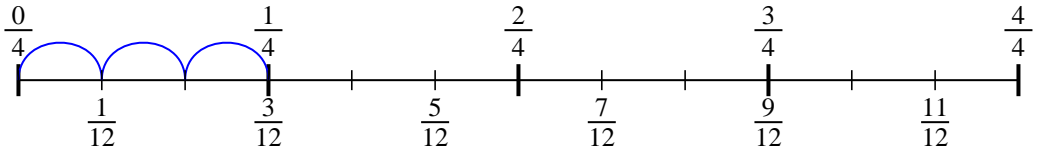

$\frac{1}{4}:3$

4)

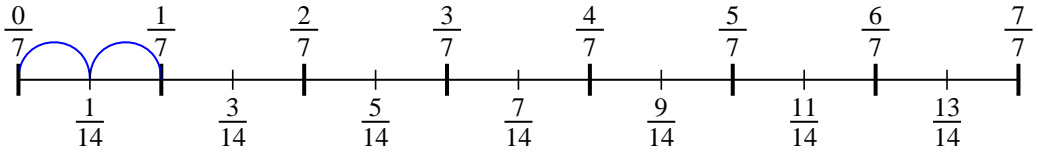

$\frac{1}{7}:2$

5)

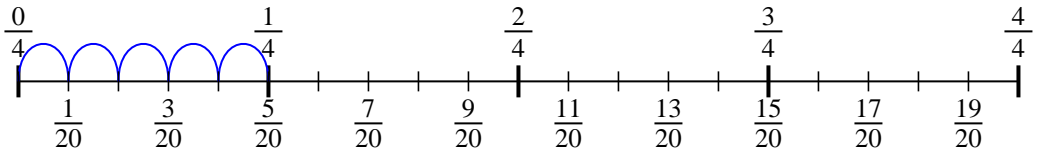

$\frac{1}{4}:5$

6)

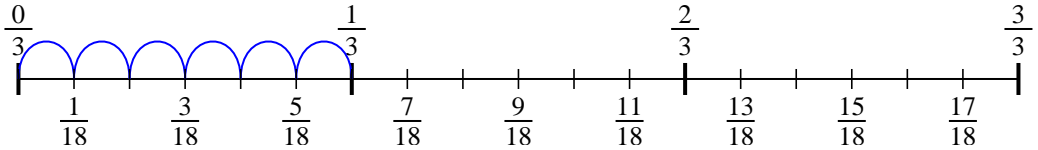

$\frac{1}{3}:6$

7)

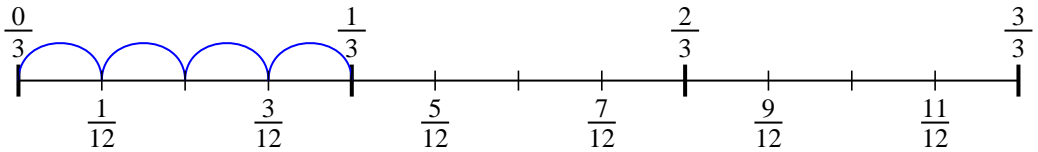

$\frac{1}{3}:4$

8)

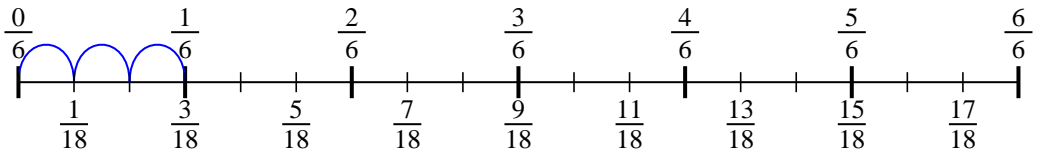

$\frac{1}{6}:3$

9)

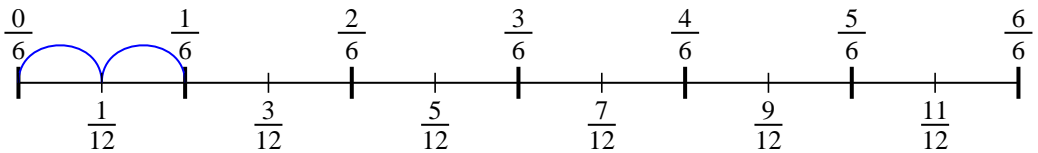

$\frac{1}{6}:2$

Risposte

1. $\frac{1}{21}$
2. $\frac{1}{30}$
3. $\frac{1}{12}$
4. $\frac{1}{14}$
5. $\frac{1}{20}$
6. $\frac{1}{18}$
7. $\frac{1}{12}$
8. $\frac{1}{18}$
9. $\frac{1}{12}$

1-9	89	78	67	56	44	33	22	11	0

Divisioni sulla linea numerata Nome:

Usa la linea numerata per risolvere ogni problema. Il primo è un esempio.

$1/30$	$1/12$	$1/12$	$1/20$
$1/21$	$1/18$	$1/18$	$1/12$
$1/14$			

1)

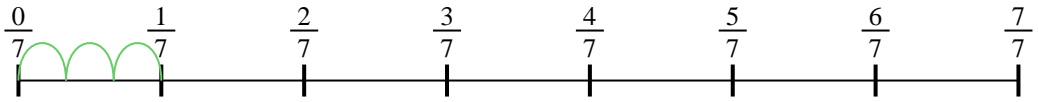

$1/7 : 3$

2)

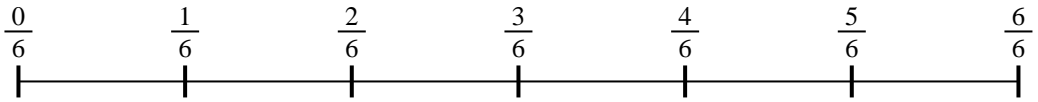

$1/6 : 5$

3)

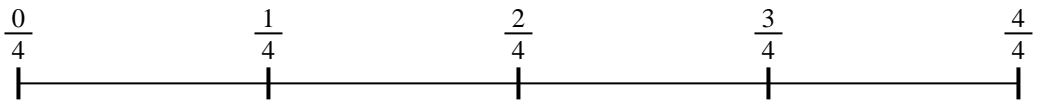

$1/4 : 3$

4)

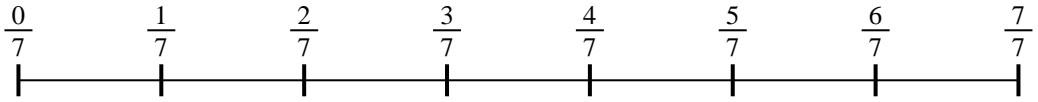

$1/7 : 2$

5)

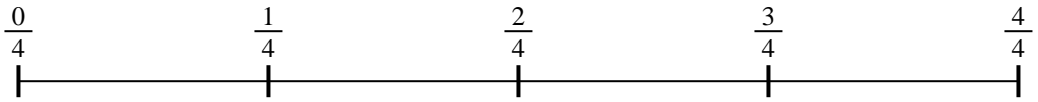

$1/4 : 5$

6)

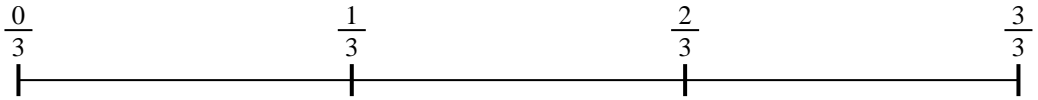

$1/3 : 6$

7)

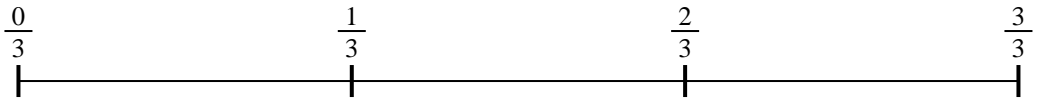

$1/3 : 4$

8)

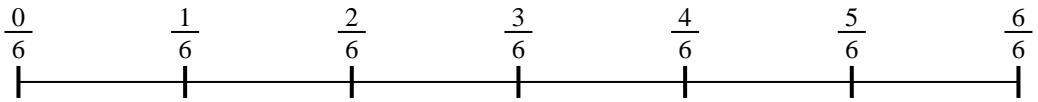

$1/6 : 3$

9)

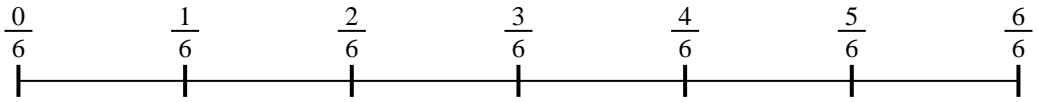

$1/6 : 2$

Risposte

1. _____
2. _____
3. _____
4. _____
5. _____
6. _____
7. _____
8. _____
9. _____

1-9	89	78	67	56	44	33	22	11	0

Divisioni sulla linea numerata Nome:

Usa la linea numerata per risolvere ogni problema. Il primo è un esempio.

1)

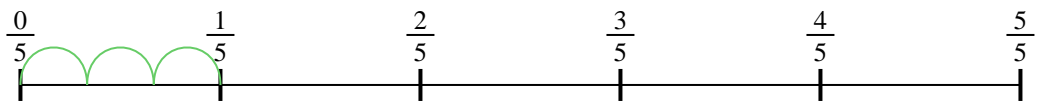

$\frac{1}{5}:3$

2)

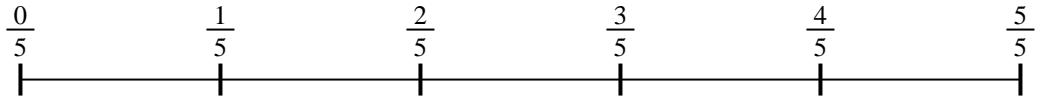

$\frac{1}{5}:2$

3)

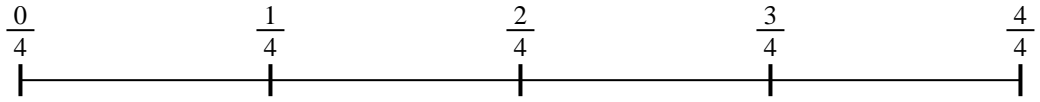

$\frac{1}{4}:3$

4)

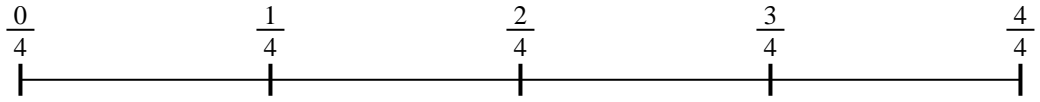

$\frac{1}{4}:4$

5)

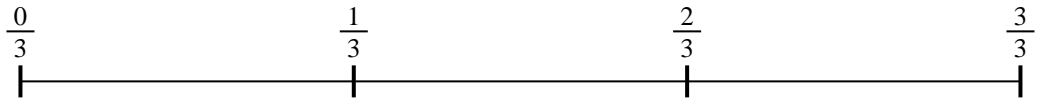

$\frac{1}{3}:4$

6)

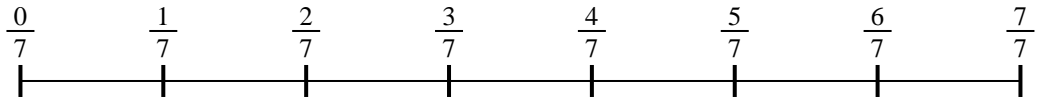

$\frac{1}{7}:6$

7)

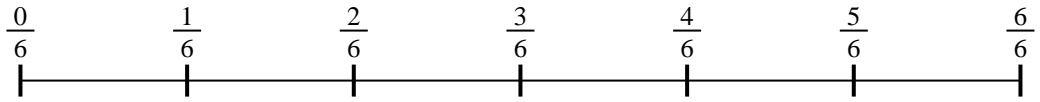

$\frac{1}{6}:4$

8)

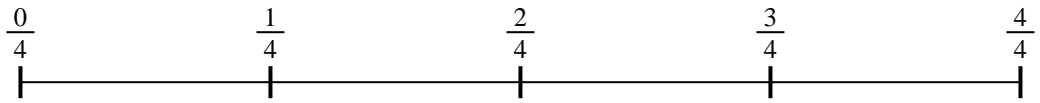

$\frac{1}{4}:6$

9)

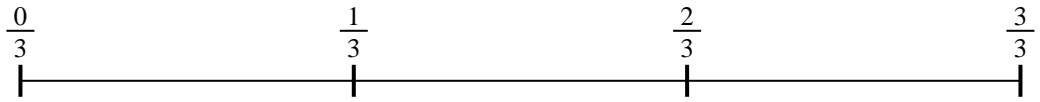

$\frac{1}{3}:2$

Risposte

1. _____
2. _____
3. _____
4. _____
5. _____
6. _____
7. _____
8. _____
9. _____

1-9	89	78	67	56	44	33	22	11	0

Divisioni sulla linea numerata

Nome: **Soluzioni**

Usa la linea numerata per risolvere ogni problema. Il primo è un esempio.

1)

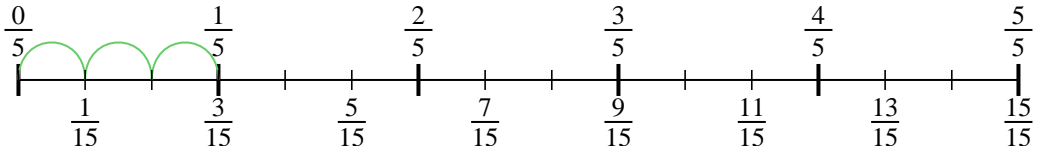

$\frac{1}{5}:3$

2)

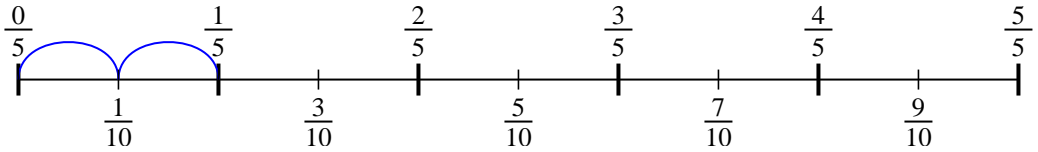

$\frac{1}{5}:2$

3)

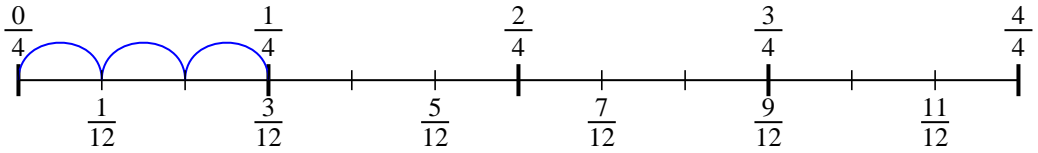

$\frac{1}{4}:3$

4)

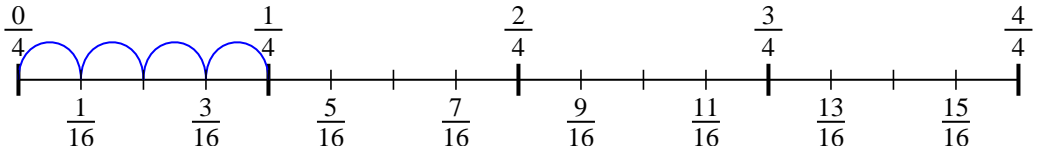

$\frac{1}{4}:4$

5)

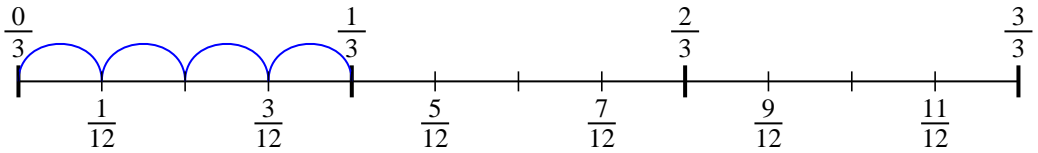

$\frac{1}{3}:4$

6)

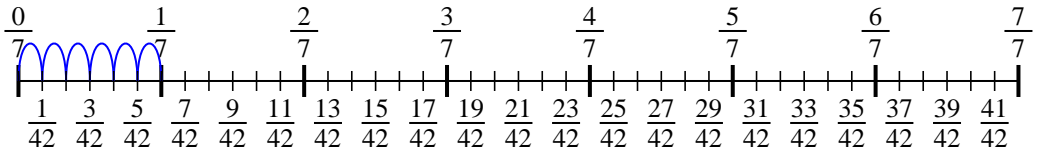

$\frac{1}{7}:6$

7)

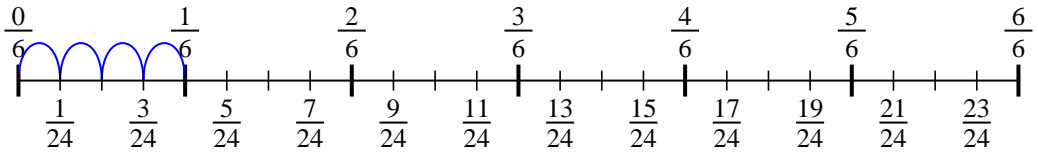

$\frac{1}{6}:4$

8)

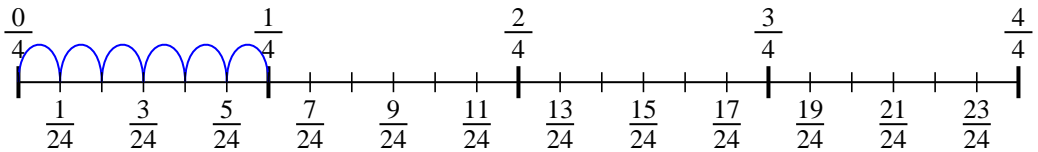

$\frac{1}{4}:6$

9)

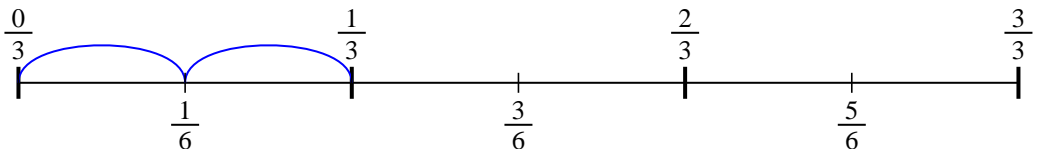

$\frac{1}{3}:2$

Risposte

1. $\frac{1}{15}$
2. $\frac{1}{10}$
3. $\frac{1}{12}$
4. $\frac{1}{16}$
5. $\frac{1}{12}$
6. $\frac{1}{42}$
7. $\frac{1}{24}$
8. $\frac{1}{24}$
9. $\frac{1}{6}$

1-9	89	78	67	56	44	33	22	11	0

Divisioni sulla linea numerata

Nome:

Usa la linea numerata per risolvere ogni problema. Il primo è un esempio.

$^1/_{16}$	$^1/_{15}$	$^1/_{12}$	$^1/_{42}$
$^1/_{12}$	$^1/_{10}$	$^1/_{24}$	$^1/_{6}$
$^1/_{24}$			

1)

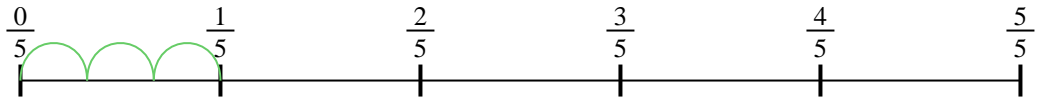

$^1/_5 : 3$

2)

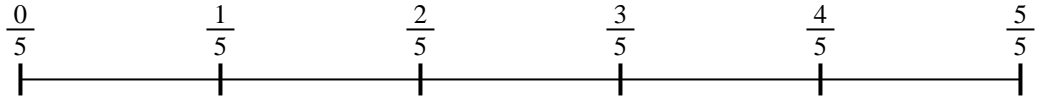

$^1/_5 : 2$

3)

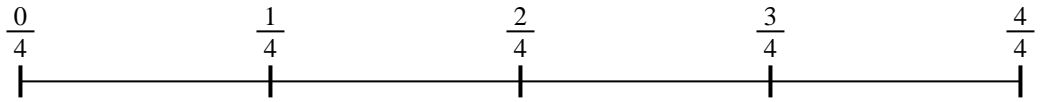

$^1/_4 : 3$

4)

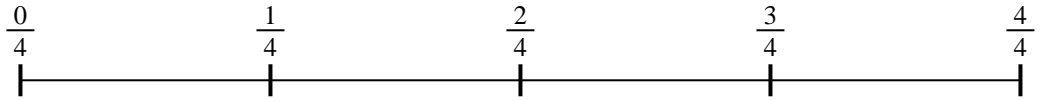

$^1/_4 : 4$

5)

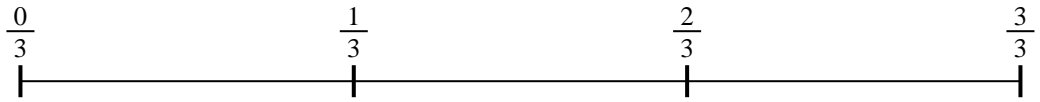

$^1/_3 : 4$

6)

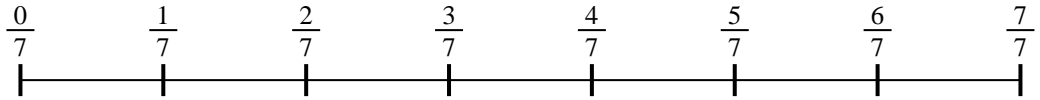

$^1/_7 : 6$

7)

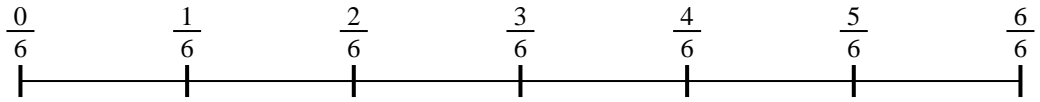

$^1/_6 : 4$

8)

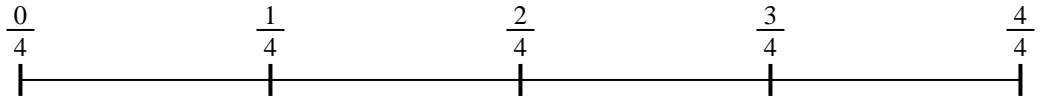

$^1/_4 : 6$

9)

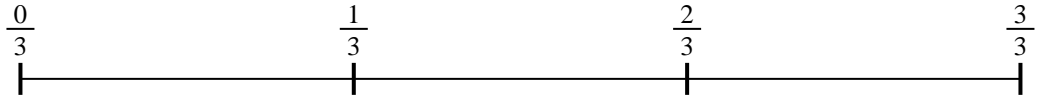

$^1/_3 : 2$

Risposte

1. _____
2. _____
3. _____
4. _____
5. _____
6. _____
7. _____
8. _____
9. _____

1-9	89	78	67	56	44	33	22	11	0

Divisioni sulla linea numerata Nome:

Usa la linea numerata per risolvere ogni problema. Il primo è un esempio.

1)

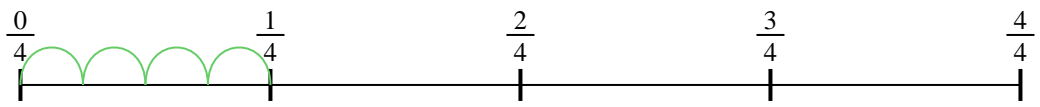

$\frac{1}{4}:4$

2)

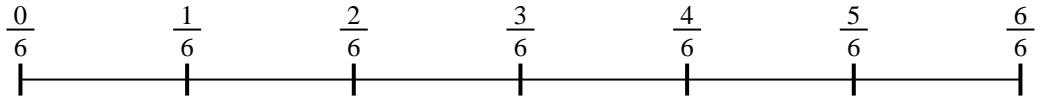

$\frac{1}{6}:3$

3)

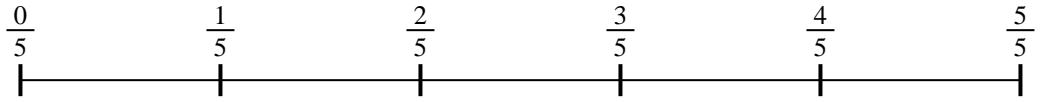

$\frac{1}{5}:4$

4)

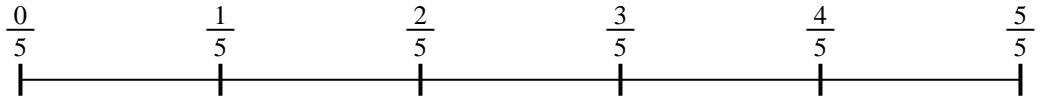

$\frac{1}{5}:6$

5)

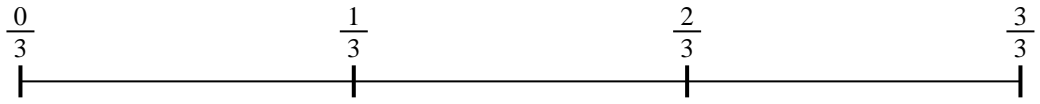

$\frac{1}{3}:3$

6)

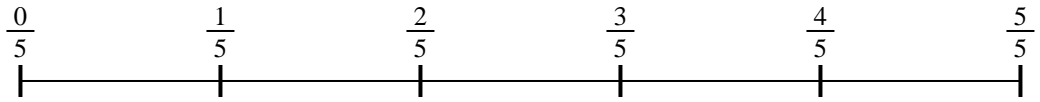

$\frac{1}{5}:5$

7)

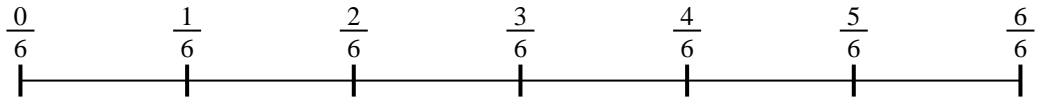

$\frac{1}{6}:4$

8)

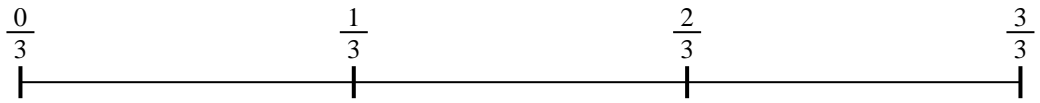

$\frac{1}{3}:5$

9)

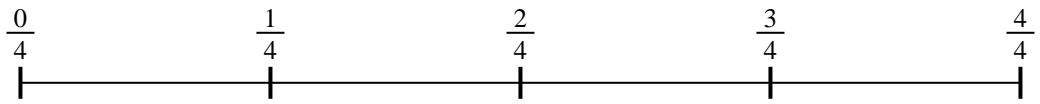

$\frac{1}{4}:6$

Risposte

1. _____
2. _____
3. _____
4. _____
5. _____
6. _____
7. _____
8. _____
9. _____

1-9	89	78	67	56	44	33	22	11	0

Divisioni sulla linea numerata Nome: **Soluzioni**

Usa la linea numerata per risolvere ogni problema. Il primo è un esempio.

1)

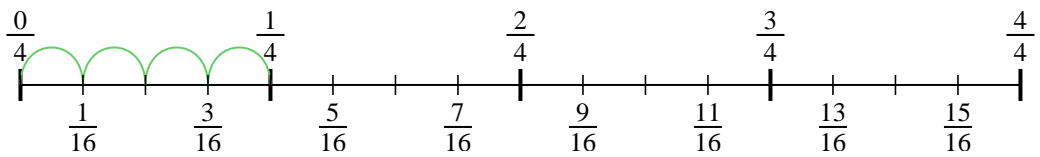

$\frac{1}{4}:4$

2)

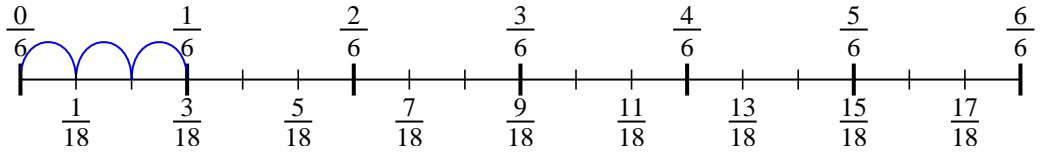

$\frac{1}{6}:3$

3)

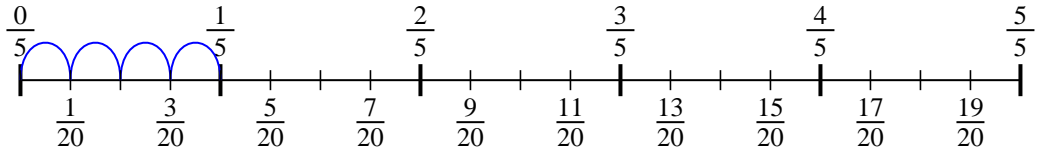

$\frac{1}{5}:4$

4)

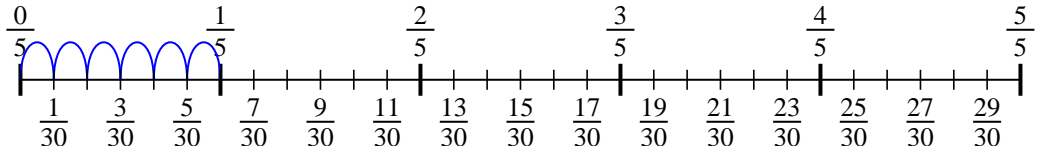

$\frac{1}{5}:6$

5)

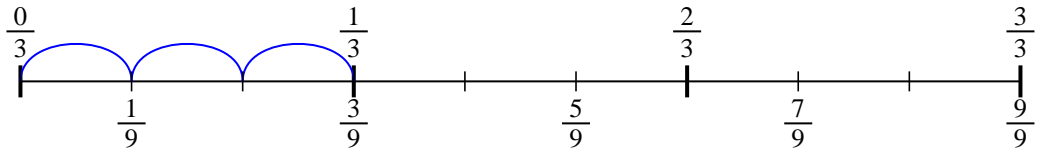

$\frac{1}{3}:3$

6)

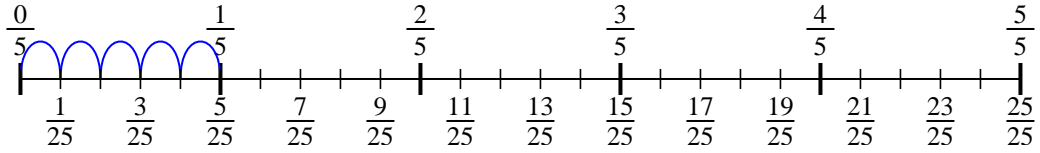

$\frac{1}{5}:5$

7)

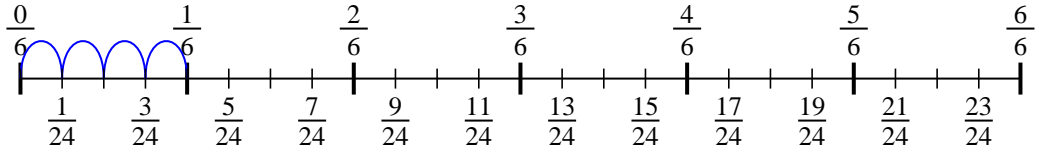

$\frac{1}{6}:4$

8)

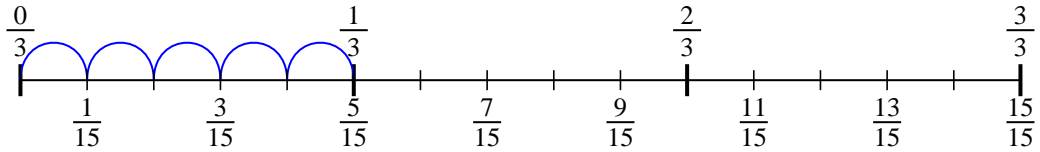

$\frac{1}{3}:5$

9)

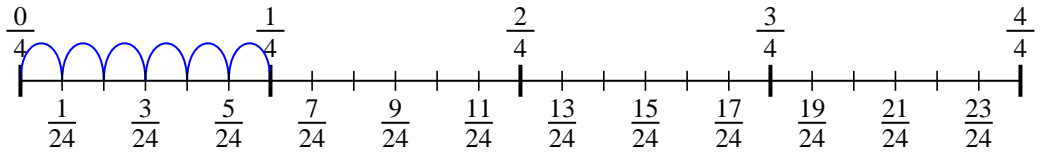

$\frac{1}{4}:6$

Risposte

1. $\frac{1}{16}$
2. $\frac{1}{18}$
3. $\frac{1}{20}$
4. $\frac{1}{30}$
5. $\frac{1}{9}$
6. $\frac{1}{25}$
7. $\frac{1}{24}$
8. $\frac{1}{15}$
9. $\frac{1}{24}$

1-9	89	78	67	56	44	33	22	11	0

Divisioni sulla linea numerata

Nome:

Usa la linea numerata per risolvere ogni problema. Il primo è un esempio.

$1/30$	$1/9$	$1/20$	$1/24$
$1/25$	$1/24$	$1/18$	$1/16$
$1/15$			

1)

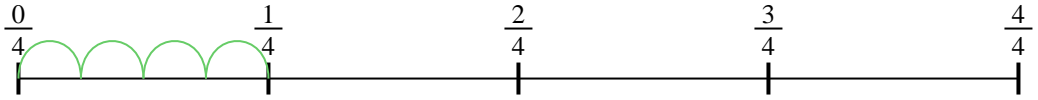

$1/4 : 4$

2)

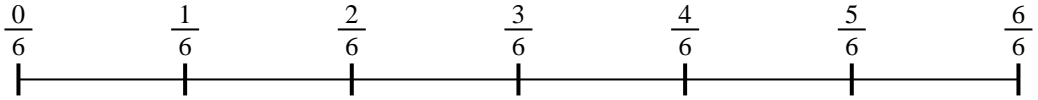

$1/6 : 3$

3)

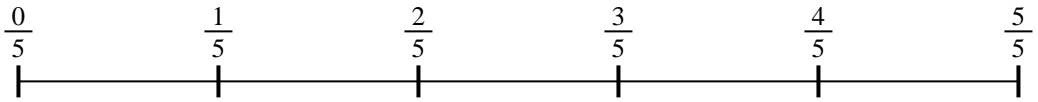

$1/5 : 4$

4)

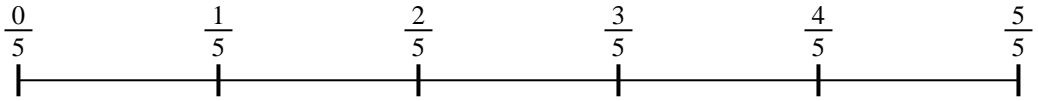

$1/5 : 6$

5)

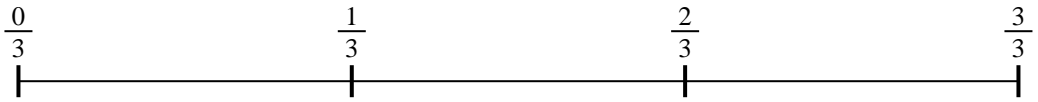

$1/3 : 3$

6)

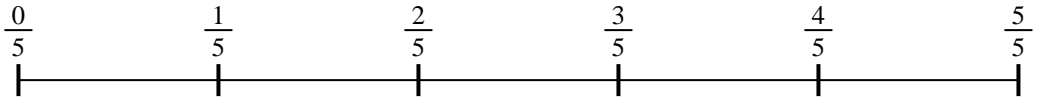

$1/5 : 5$

7)

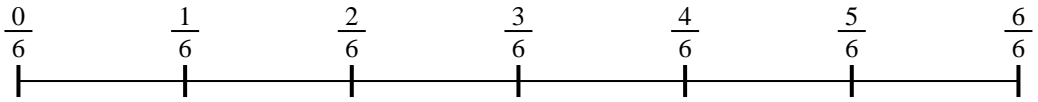

$1/6 : 4$

8)

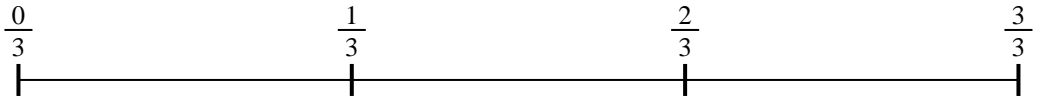

$1/3 : 5$

9)

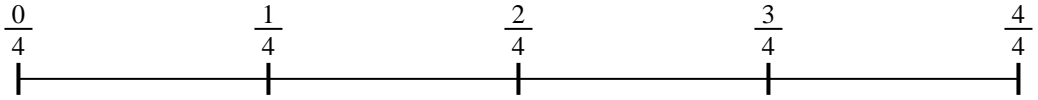

$1/4 : 6$

Risposte

1. _____
2. _____
3. _____
4. _____
5. _____
6. _____
7. _____
8. _____
9. _____

1-9	89	78	67	56	44	33	22	11	0

Divisioni sulla linea numerata Nome:

Usa la linea numerata per risolvere ogni problema. Il primo è un esempio.

1)

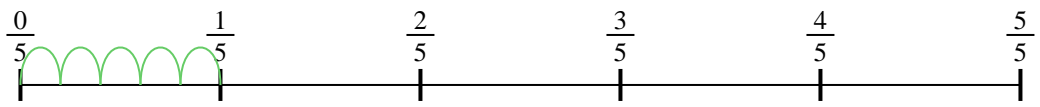

$\frac{1}{5}:5$

2)

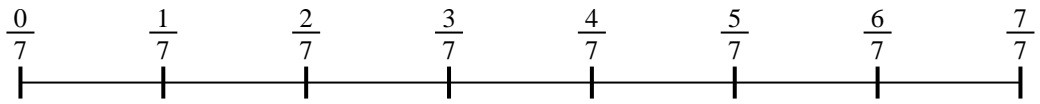

$\frac{1}{7}:3$

3)

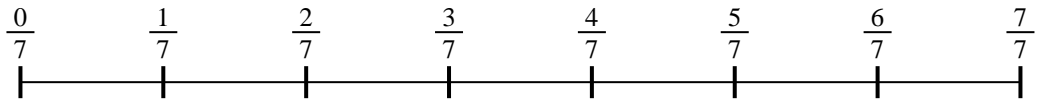

$\frac{1}{7}:2$

4)

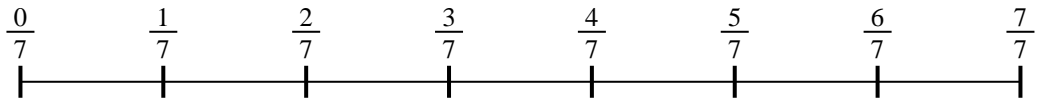

$\frac{1}{7}:5$

5)

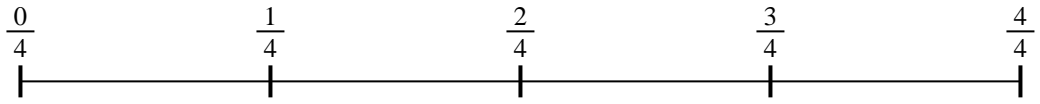

$\frac{1}{4}:6$

6)

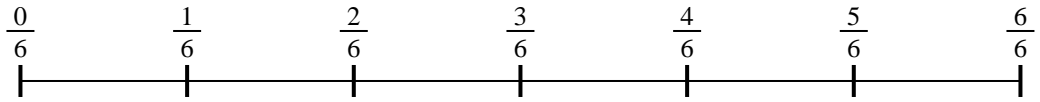

$\frac{1}{6}:3$

7)

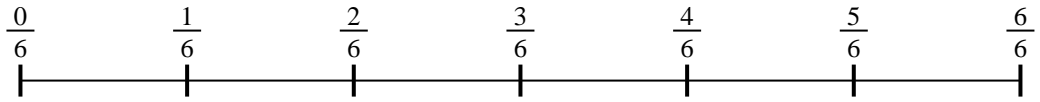

$\frac{1}{6}:4$

8)

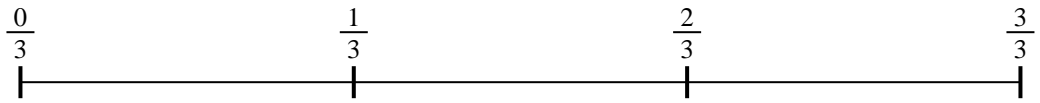

$\frac{1}{3}:6$

9)

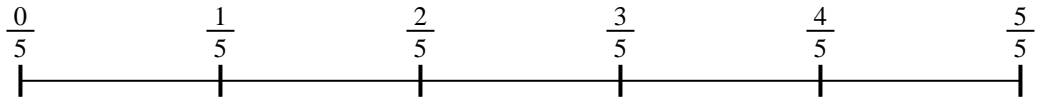

$\frac{1}{5}:2$

Risposte

1. _____
2. _____
3. _____
4. _____
5. _____
6. _____
7. _____
8. _____
9. _____

1-9	89	78	67	56	44	33	22	11	0

Divisioni sulla linea numerata

Nome: **Soluzioni**

Usa la linea numerata per risolvere ogni problema. Il primo è un esempio.

1)

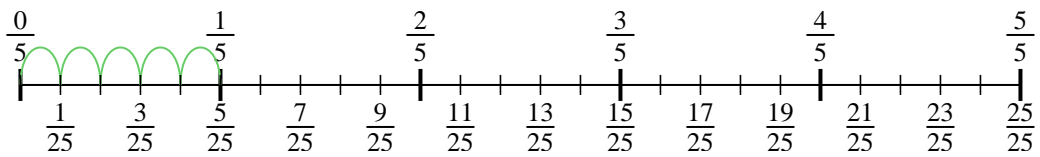

$\frac{1}{5}:5$

2)

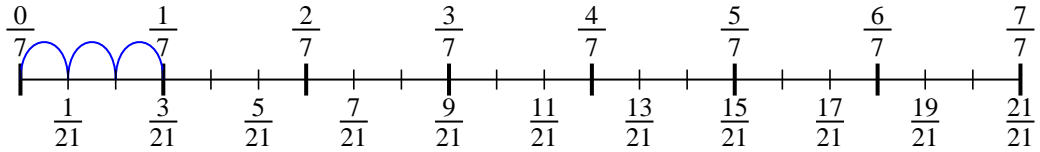

$\frac{1}{7}:3$

3)

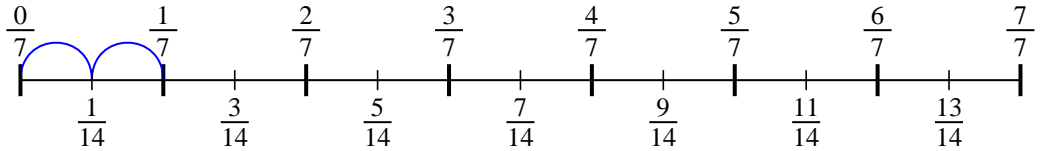

$\frac{1}{7}:2$

4)

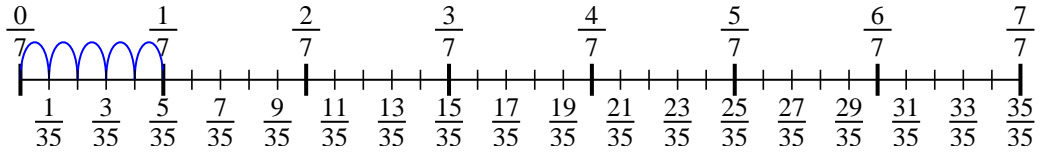

$\frac{1}{7}:5$

5)

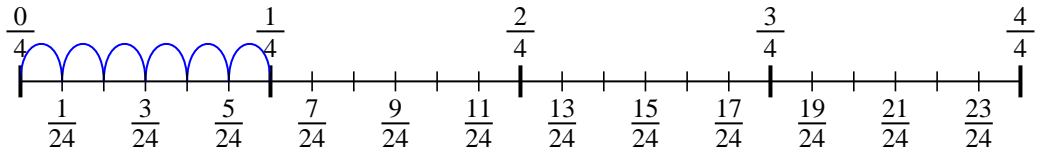

$\frac{1}{4}:6$

6)

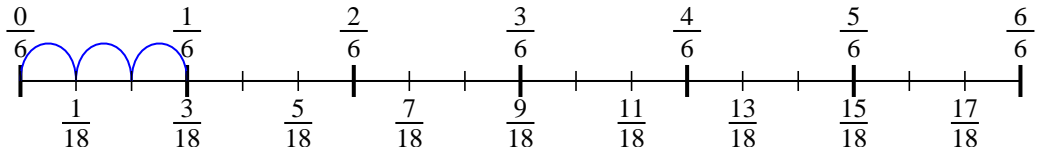

$\frac{1}{6}:3$

7)

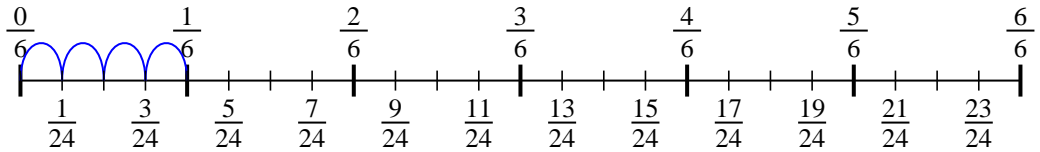

$\frac{1}{6}:4$

8)

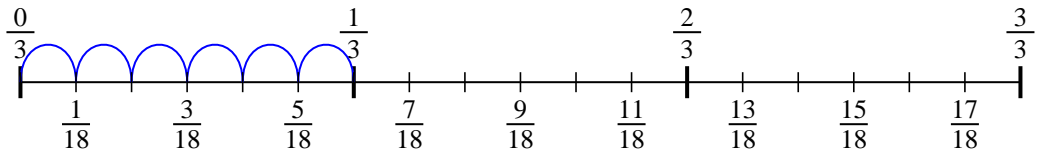

$\frac{1}{3}:6$

9)

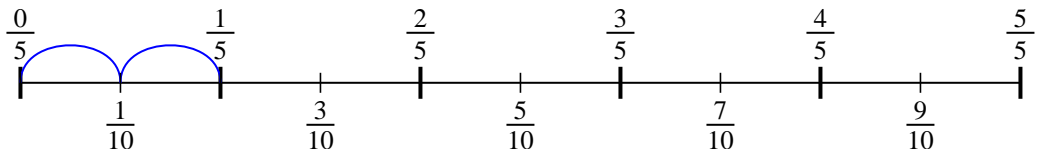

$\frac{1}{5}:2$

Risposte

1. $\frac{1}{25}$
2. $\frac{1}{21}$
3. $\frac{1}{14}$
4. $\frac{1}{35}$
5. $\frac{1}{24}$
6. $\frac{1}{18}$
7. $\frac{1}{24}$
8. $\frac{1}{18}$
9. $\frac{1}{10}$

1-9	89	78	67	56	44	33	22	11	0

Divisioni sulla linea numerata

Nome:

Usa la linea numerata per risolvere ogni problema. Il primo è un esempio.

$1/18$	$1/35$	$1/18$	$1/21$
$1/24$	$1/14$	$1/10$	$1/25$
$1/24$			

1)

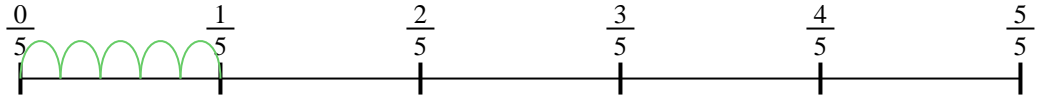

$1/5 : 5$

2)

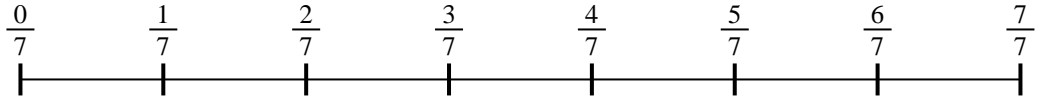

$1/7 : 3$

3)

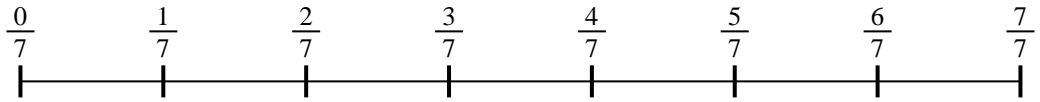

$1/7 : 2$

4)

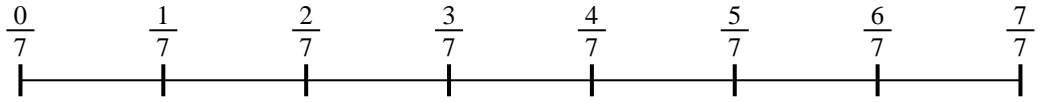

$1/7 : 5$

5)

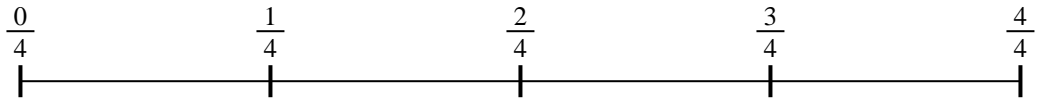

$1/4 : 6$

6)

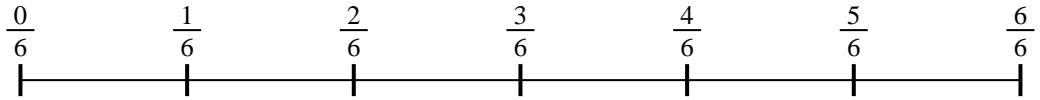

$1/6 : 3$

7)

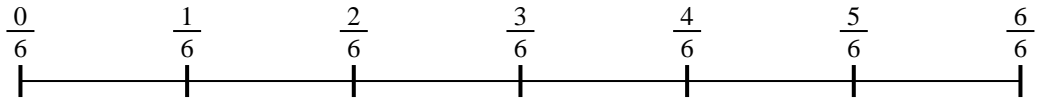

$1/6 : 4$

8)

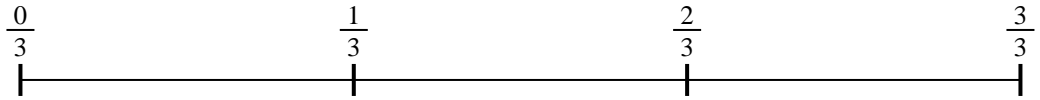

$1/3 : 6$

9)

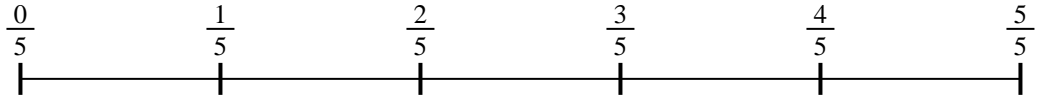

$1/5 : 2$

Risposte

1. _____
2. _____
3. _____
4. _____
5. _____
6. _____
7. _____
8. _____
9. _____

1-9	89	78	67	56	44	33	22	11	0

Divisioni sulla linea numerata Nome:

Usa la linea numerata per risolvere ogni problema. Il primo è un esempio.

1)

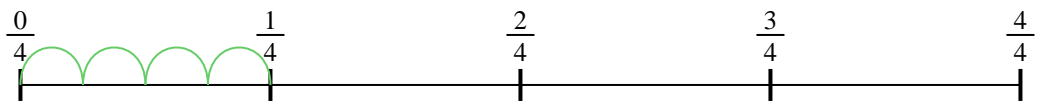

$\frac{1}{4}:4$

2)

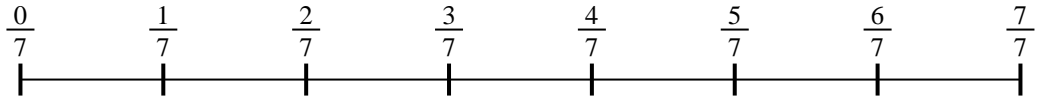

$\frac{1}{7}:6$

3)

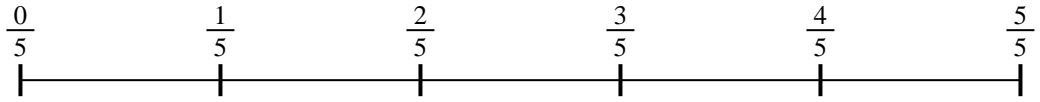

$\frac{1}{5}:5$

4)

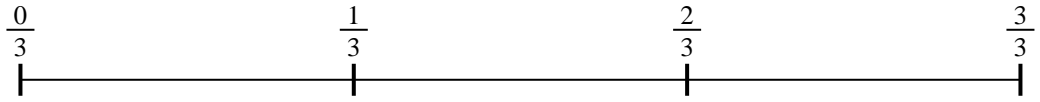

$\frac{1}{3}:3$

5)

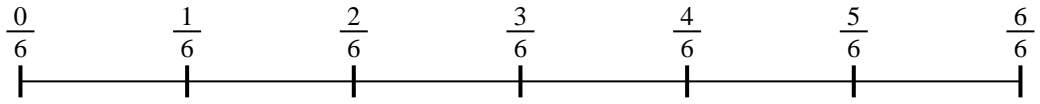

$\frac{1}{6}:6$

6)

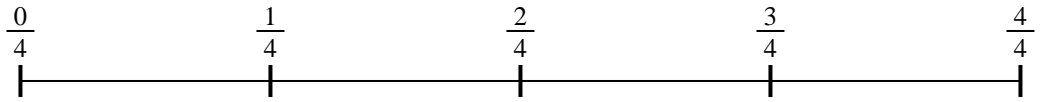

$\frac{1}{4}:5$

7)

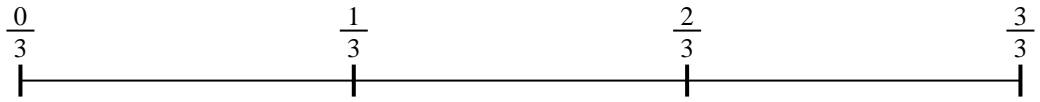

$\frac{1}{3}:6$

8)

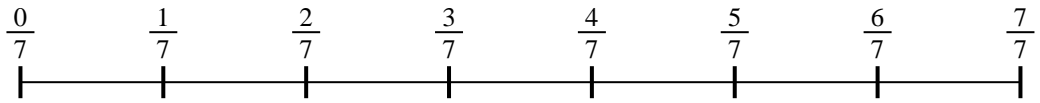

$\frac{1}{7}:2$

9)

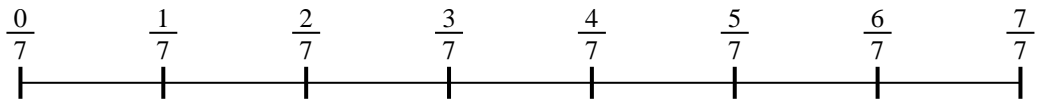

$\frac{1}{7}:3$

Risposte

1. _____
2. _____
3. _____
4. _____
5. _____
6. _____
7. _____
8. _____
9. _____

1-9	89	78	67	56	44	33	22	11	0

Divisioni sulla linea numerata Nome: **Soluzioni**

Usa la linea numerata per risolvere ogni problema. Il primo è un esempio.

1)

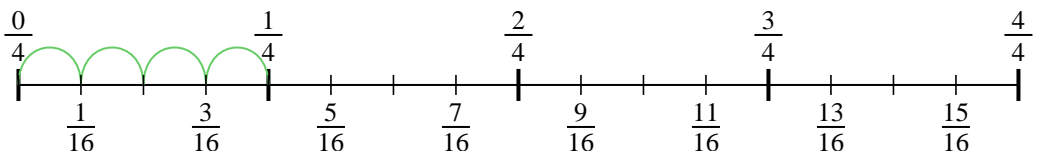

$\frac{1}{4}:4$

2)

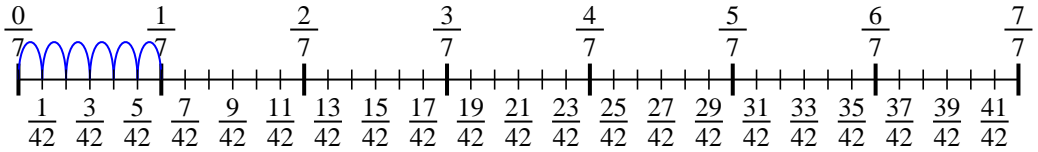

$\frac{1}{7}:6$

3)

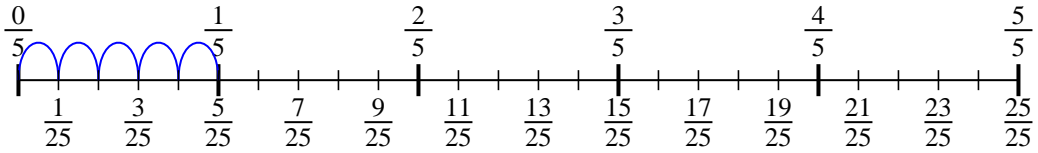

$\frac{1}{5}:5$

4)

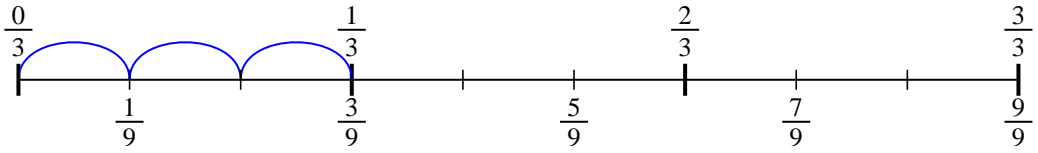

$\frac{1}{3}:3$

5)

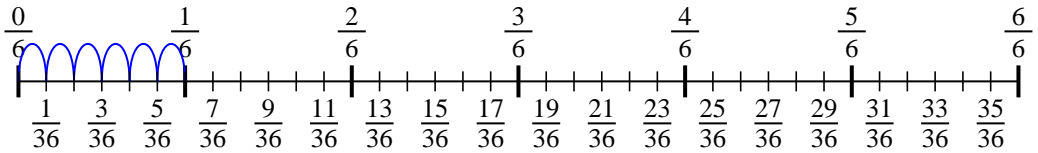

$\frac{1}{6}:6$

6)

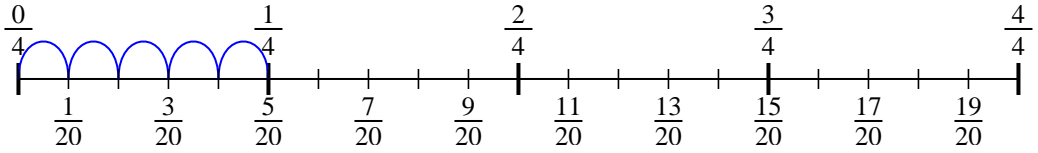

$\frac{1}{4}:5$

7)

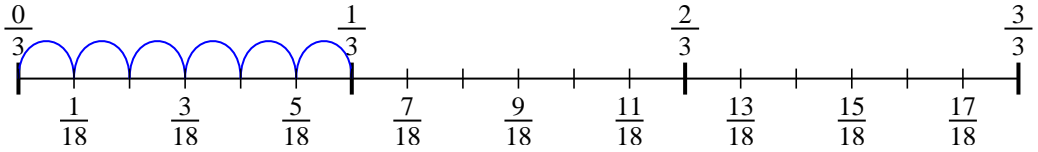

$\frac{1}{3}:6$

8)

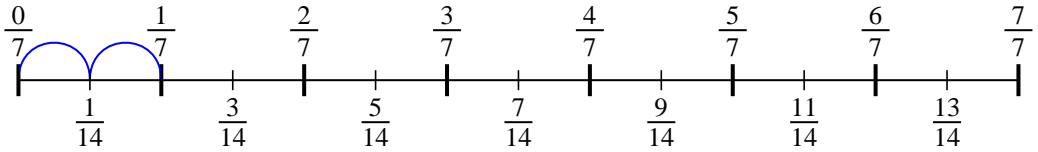

$\frac{1}{7}:2$

9)

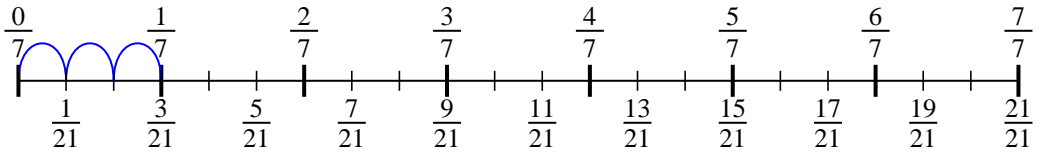

$\frac{1}{7}:3$

Risposte

1. $\frac{1}{16}$
2. $\frac{1}{42}$
3. $\frac{1}{25}$
4. $\frac{1}{9}$
5. $\frac{1}{36}$
6. $\frac{1}{20}$
7. $\frac{1}{18}$
8. $\frac{1}{14}$
9. $\frac{1}{21}$

1-9	89	78	67	56	44	33	22	11	0

Divisioni sulla linea numerata Nome:

Usa la linea numerata per risolvere ogni problema. Il primo è un esempio.

$^1/_{42}$	$^1/_{20}$	$^1/_{14}$	$^1/_{21}$
$^1/_{36}$	$^1/_{25}$	$^1/_{16}$	$^1/_{9}$
$^1/_{18}$			

1)

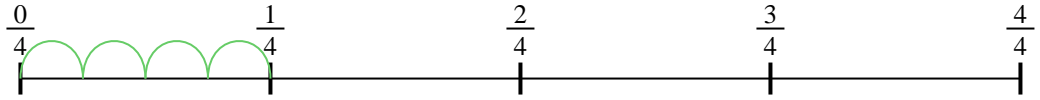

$^1/_4 : 4$

2)

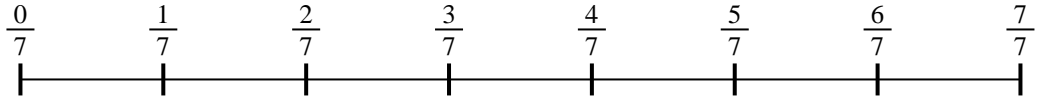

$^1/_7 : 6$

3)

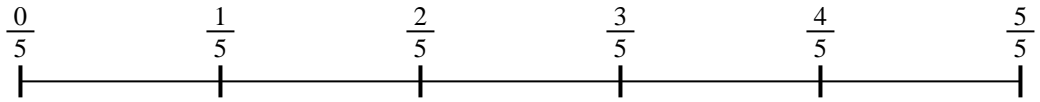

$^1/_5 : 5$

4)

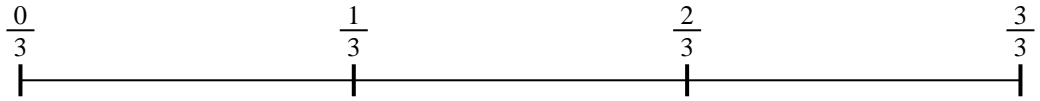

$^1/_3 : 3$

5)

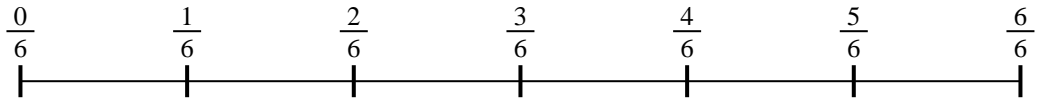

$^1/_6 : 6$

6)

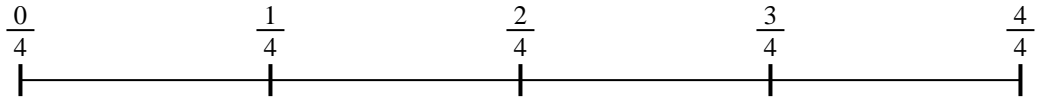

$^1/_4 : 5$

7)

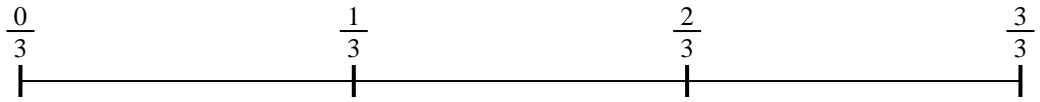

$^1/_3 : 6$

8)

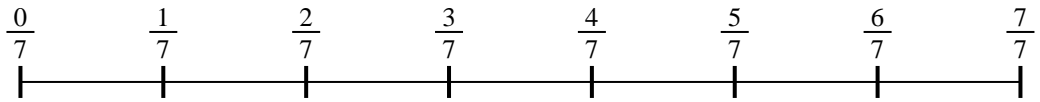

$^1/_7 : 2$

9)

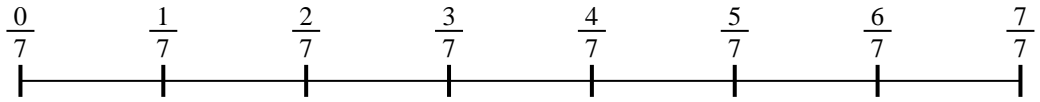

$^1/_7 : 3$

Risposte

1. _____
2. _____
3. _____
4. _____
5. _____
6. _____
7. _____
8. _____
9. _____

1-9	89	78	67	56	44	33	22	11	0

Divisioni sulla linea numerata Nome:

Usa la linea numerata per risolvere ogni problema. Il primo è un esempio.

1)

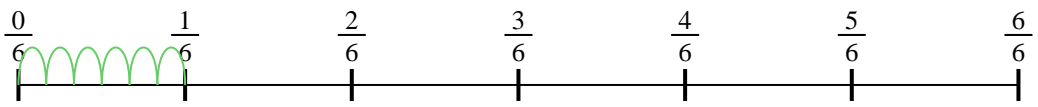

$\frac{1}{6}:6$

2)

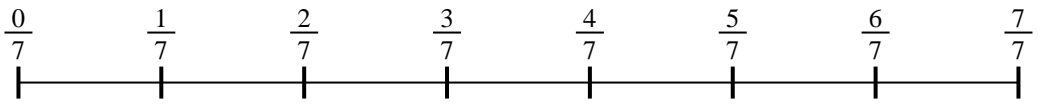

$\frac{1}{7}:6$

3)

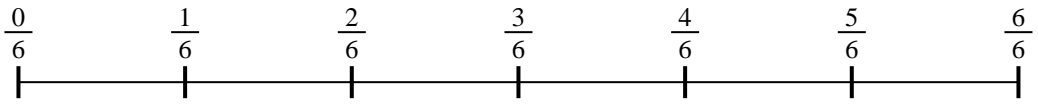

$\frac{1}{6}:4$

4)

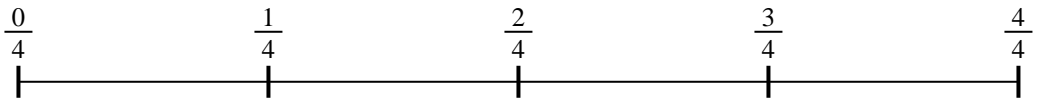

$\frac{1}{4}:6$

5)

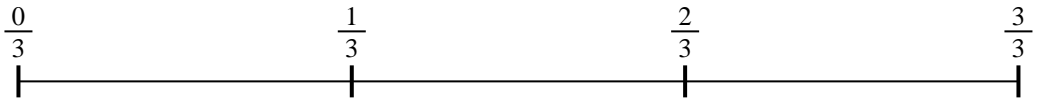

$\frac{1}{3}:4$

6)

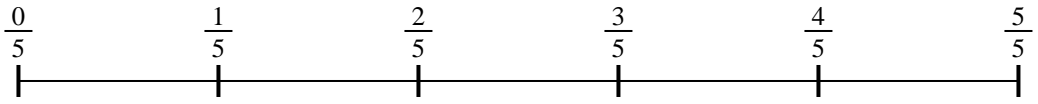

$\frac{1}{5}:4$

7)

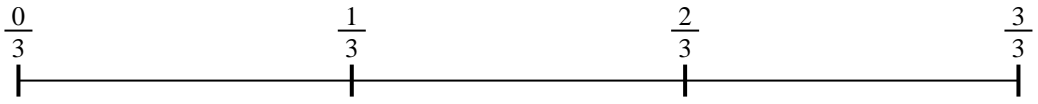

$\frac{1}{3}:2$

8)

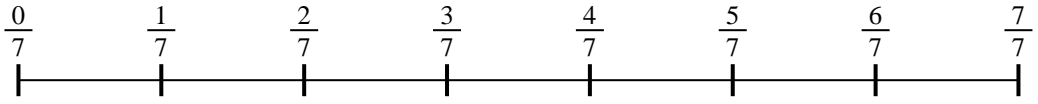

$\frac{1}{7}:5$

9)

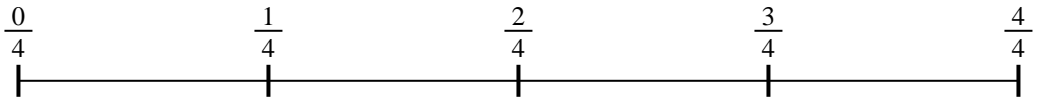

$\frac{1}{4}:5$

Risposte

1. _____
2. _____
3. _____
4. _____
5. _____
6. _____
7. _____
8. _____
9. _____

1-9	89	78	67	56	44	33	22	11	0

Divisioni sulla linea numerata Nome: **Soluzioni**

Usa la linea numerata per risolvere ogni problema. Il primo è un esempio.

1)

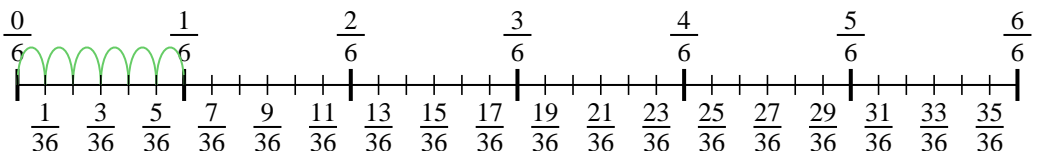

$\frac{1}{6}:6$

2)

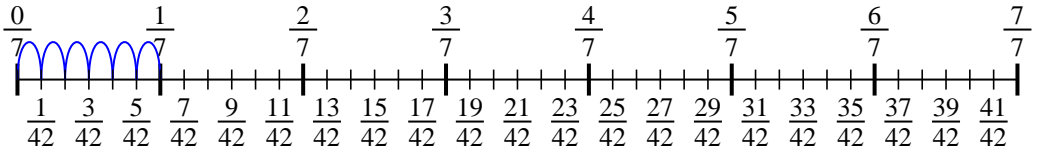

$\frac{1}{7}:6$

3)

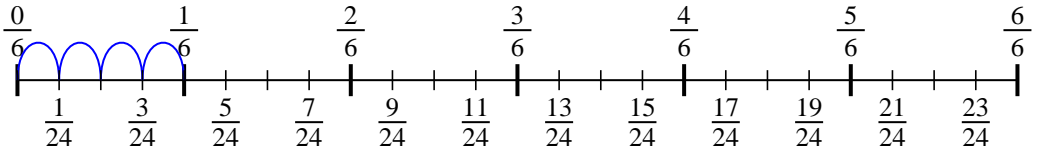

$\frac{1}{6}:4$

4)

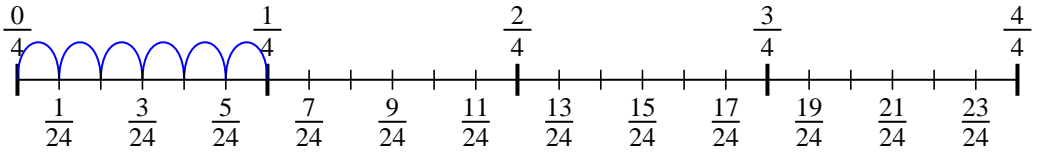

$\frac{1}{4}:6$

5)

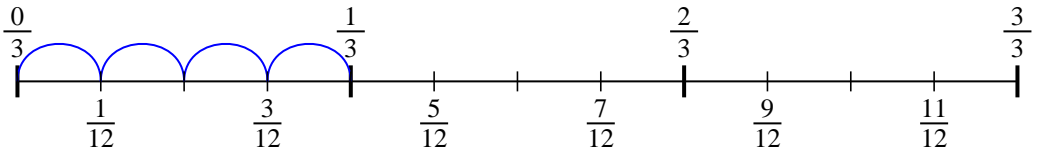

$\frac{1}{3}:4$

6)

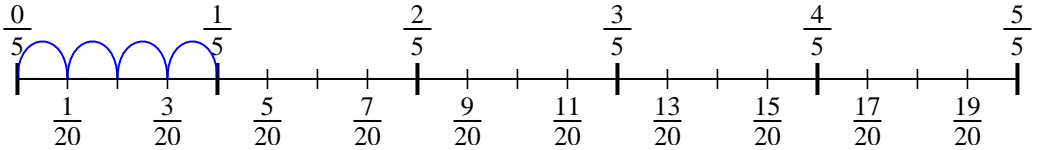

$\frac{1}{5}:4$

7)

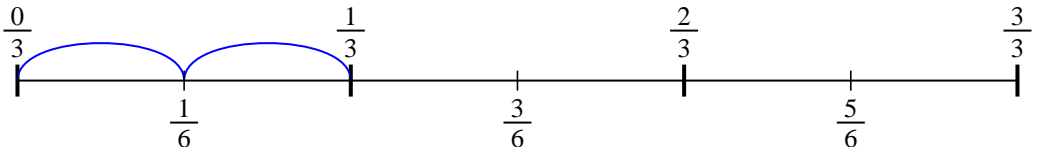

$\frac{1}{3}:2$

8)

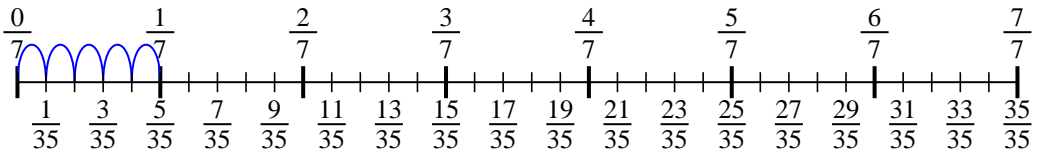

$\frac{1}{7}:5$

9)

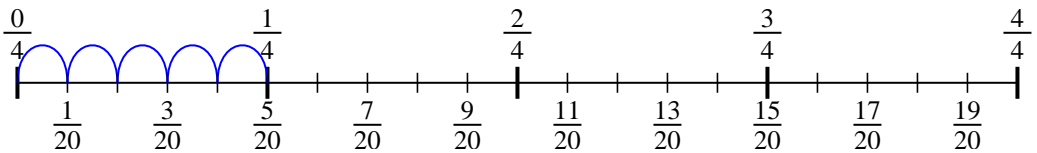

$\frac{1}{4}:5$

Risposte

1. $\frac{1}{36}$
2. $\frac{1}{42}$
3. $\frac{1}{24}$
4. $\frac{1}{24}$
5. $\frac{1}{12}$
6. $\frac{1}{20}$
7. $\frac{1}{6}$
8. $\frac{1}{35}$
9. $\frac{1}{20}$

1-9	89	78	67	56	44	33	22	11	0

Divisioni sulla linea numerata Nome:

Usa la linea numerata per risolvere ogni problema. Il primo è un esempio.

$1/35$	$1/6$	$1/24$	$1/42$
$1/24$	$1/36$	$1/20$	$1/20$
$1/12$			

1)

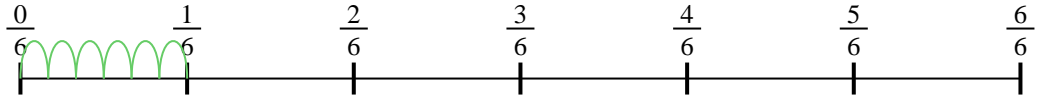

$1/6 : 6$

2)

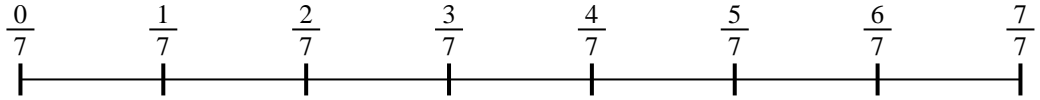

$1/7 : 6$

3)

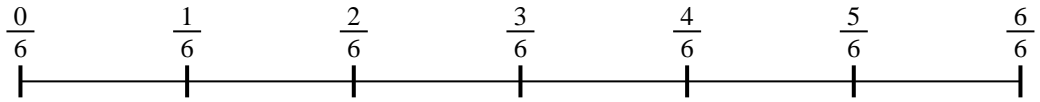

$1/6 : 4$

4)

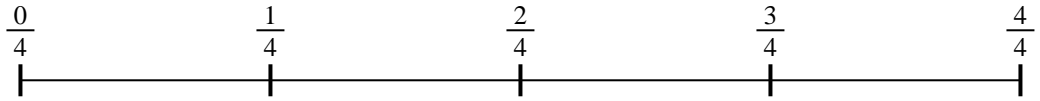

$1/4 : 6$

5)

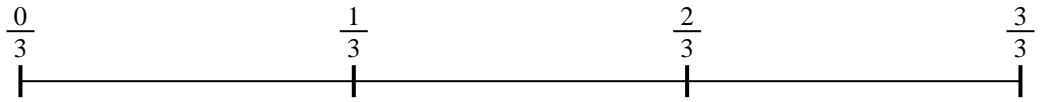

$1/3 : 4$

6)

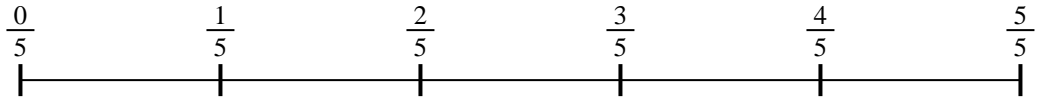

$1/5 : 4$

7)

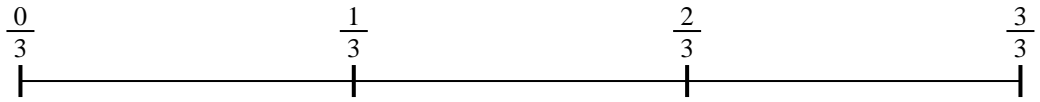

$1/3 : 2$

8)

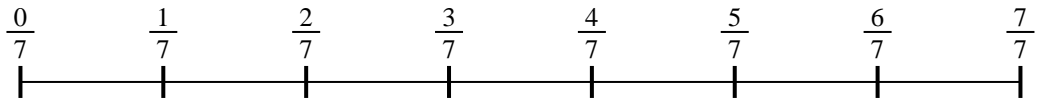

$1/7 : 5$

9)

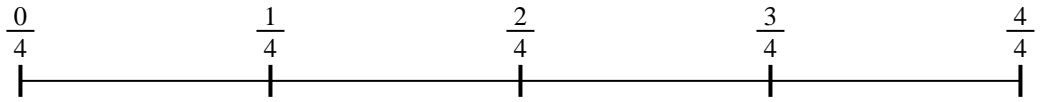

$1/4 : 5$

Risposte

1. _____
2. _____
3. _____
4. _____
5. _____
6. _____
7. _____
8. _____
9. _____

1-9	89	78	67	56	44	33	22	11	0

Divisioni sulla linea numerata Nome:

Usa la linea numerata per risolvere ogni problema. Il primo è un esempio.

1)

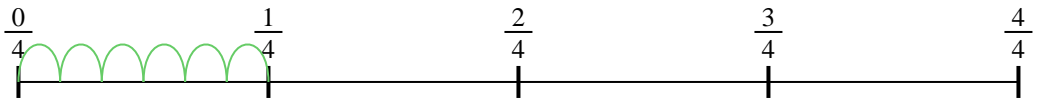

$\frac{1}{4}:6$

2)

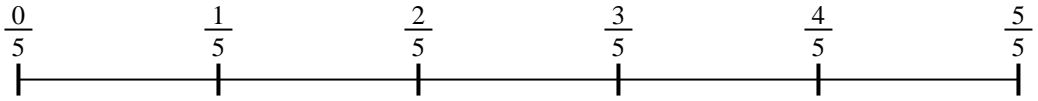

$\frac{1}{5}:2$

3)

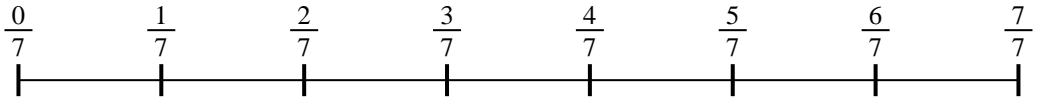

$\frac{1}{7}:5$

4)

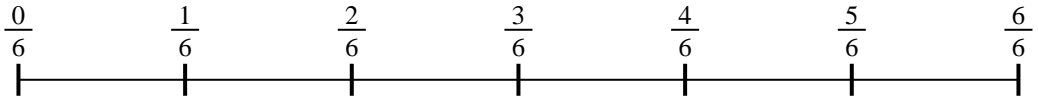

$\frac{1}{6}:5$

5)

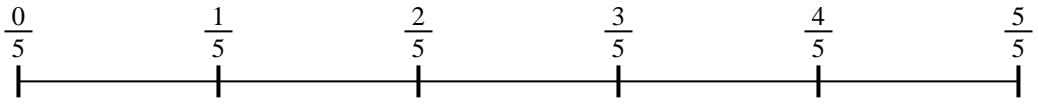

$\frac{1}{5}:6$

6)

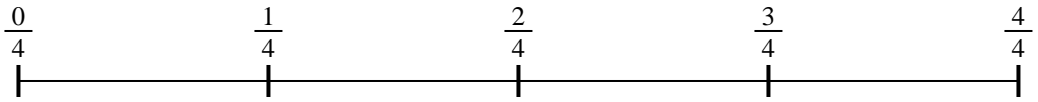

$\frac{1}{4}:5$

7)

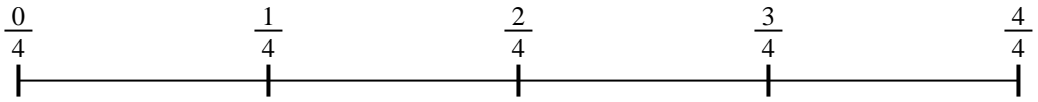

$\frac{1}{4}:2$

8)

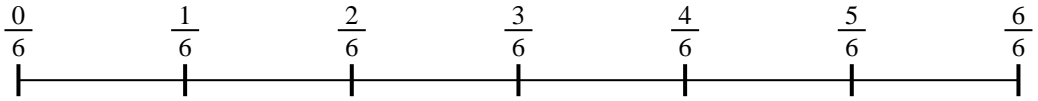

$\frac{1}{6}:6$

9)

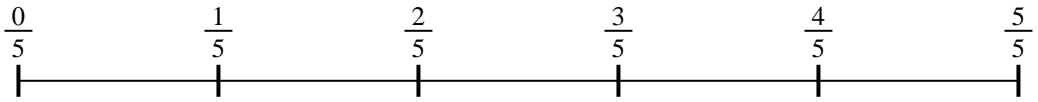

$\frac{1}{5}:3$

Risposte

1. _____
2. _____
3. _____
4. _____
5. _____
6. _____
7. _____
8. _____
9. _____

1-9	89	78	67	56	44	33	22	11	0

Divisioni sulla linea numerata Nome: **Soluzioni**

Usa la linea numerata per risolvere ogni problema. Il primo è un esempio.

1)

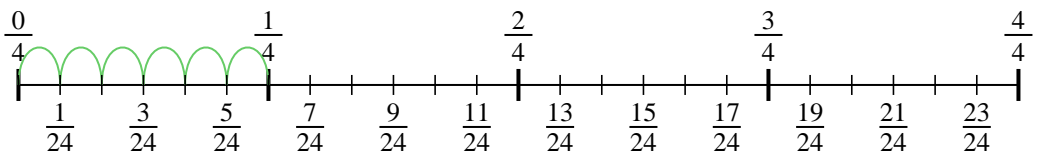

$\frac{1}{4}:6$

2)

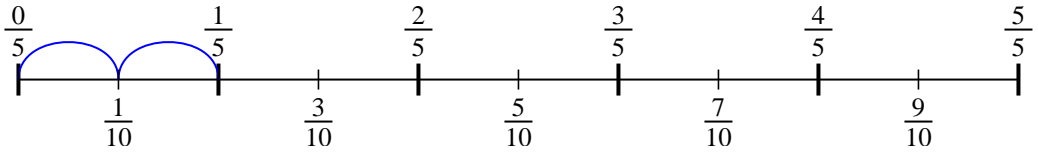

$\frac{1}{5}:2$

3)

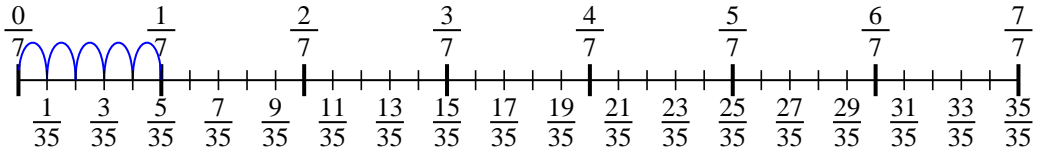

$\frac{1}{7}:5$

4)

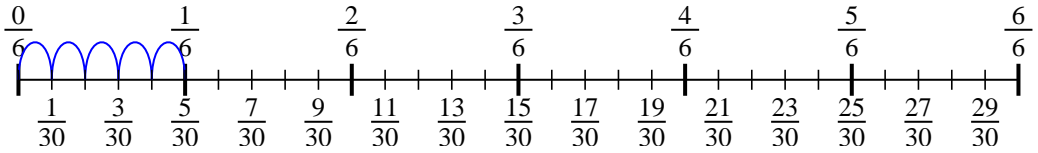

$\frac{1}{6}:5$

5)

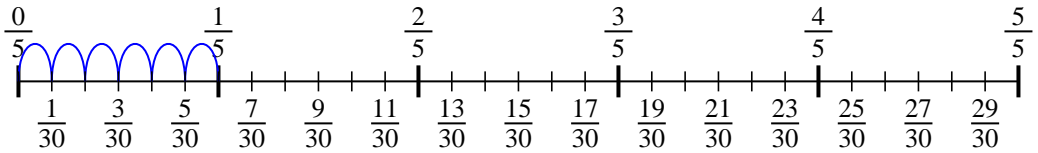

$\frac{1}{5}:6$

6)

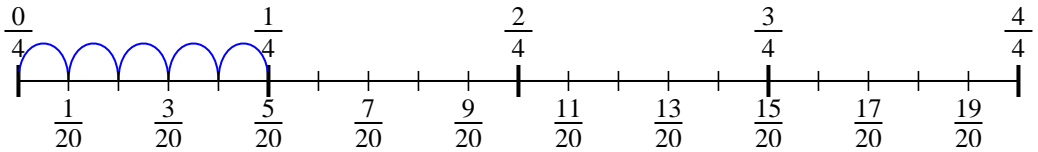

$\frac{1}{4}:5$

7)

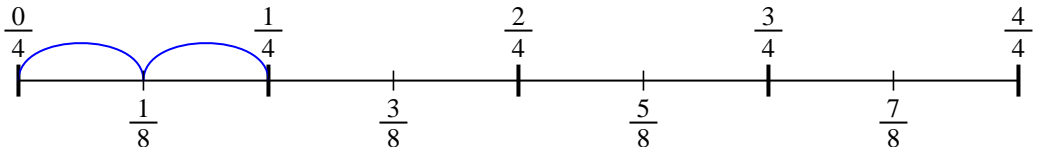

$\frac{1}{4}:2$

8)

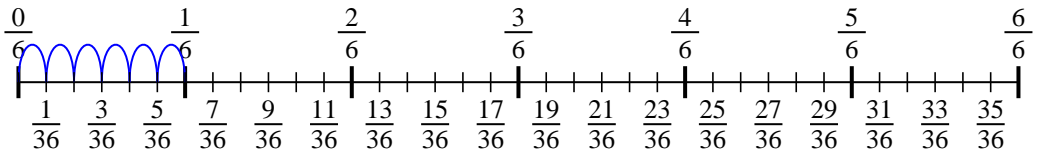

$\frac{1}{6}:6$

9)

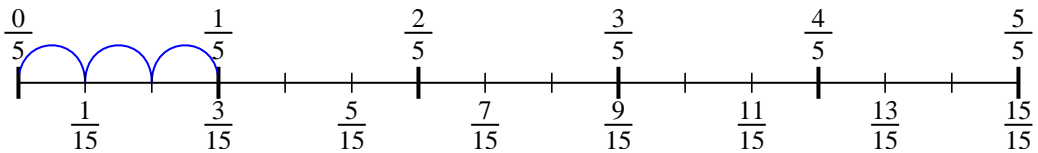

$\frac{1}{5}:3$

Risposte

1. $\frac{1}{24}$
2. $\frac{1}{10}$
3. $\frac{1}{35}$
4. $\frac{1}{30}$
5. $\frac{1}{30}$
6. $\frac{1}{20}$
7. $\frac{1}{8}$
8. $\frac{1}{36}$
9. $\frac{1}{15}$

1-9	89	78	67	56	44	33	22	11	0

Divisioni sulla linea numerata Nome:

Usa la linea numerata per risolvere ogni problema. Il primo è un esempio.

$1/30$	$1/36$	$1/20$	$1/8$
$1/15$	$1/24$	$1/30$	$1/35$
$1/10$			

1)

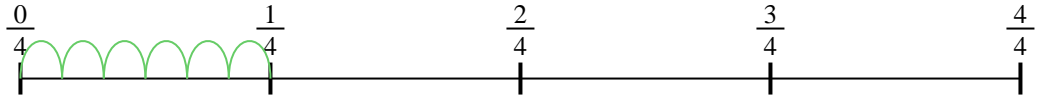

$1/4 : 6$

2)

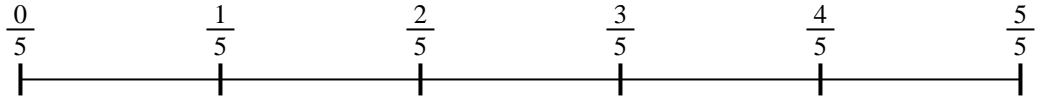

$1/5 : 2$

3)

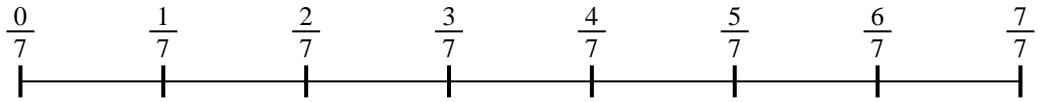

$1/7 : 5$

4)

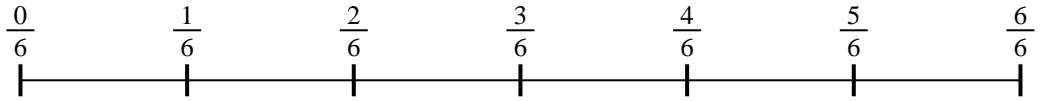

$1/6 : 5$

5)

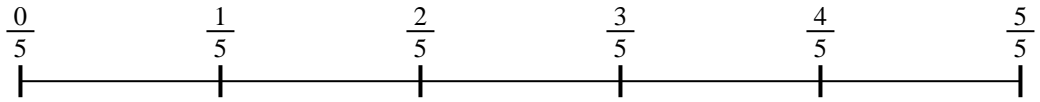

$1/5 : 6$

6)

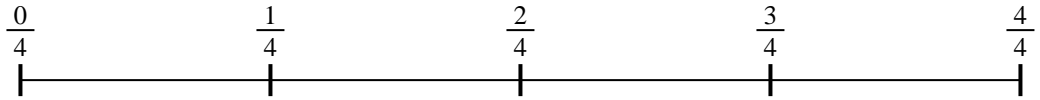

$1/4 : 5$

7)

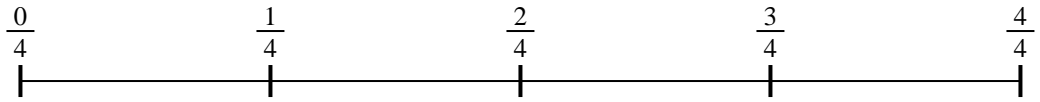

$1/4 : 2$

8)

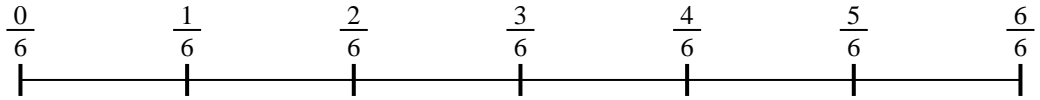

$1/6 : 6$

9)

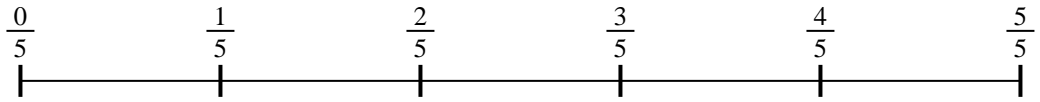

$1/5 : 3$

Risposte

1. _____
2. _____
3. _____
4. _____
5. _____
6. _____
7. _____
8. _____
9. _____

1-9	89	78	67	56	44	33	22	11	0

Divisioni sulla linea numerata Nome:

Usa la linea numerata per risolvere ogni problema. Il primo è un esempio.

1)

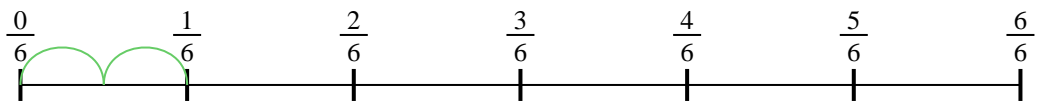

$\frac{1}{6}:2$

2)

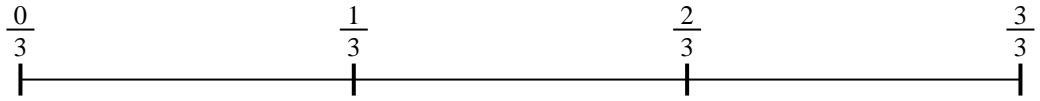

$\frac{1}{3}:5$

3)

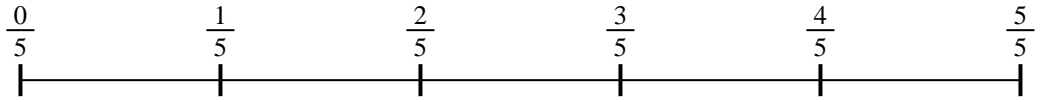

$\frac{1}{5}:3$

4)

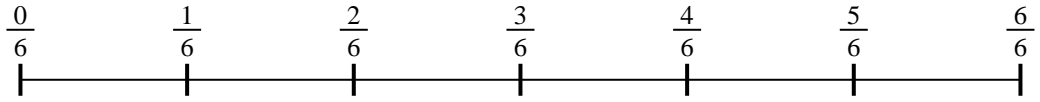

$\frac{1}{6}:6$

5)

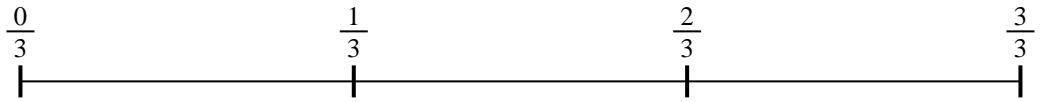

$\frac{1}{3}:4$

6)

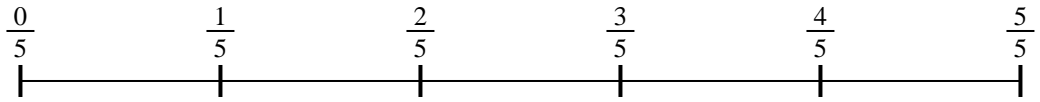

$\frac{1}{5}:2$

7)

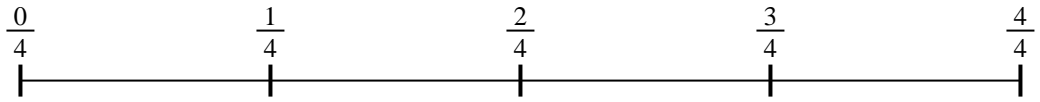

$\frac{1}{4}:4$

8)

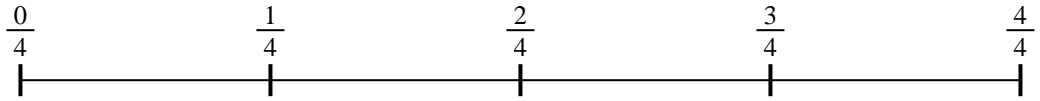

$\frac{1}{4}:3$

9)

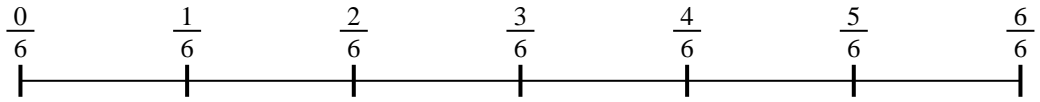

$\frac{1}{6}:5$

Risposte

1. _____
2. _____
3. _____
4. _____
5. _____
6. _____
7. _____
8. _____
9. _____

1-9	89	78	67	56	44	33	22	11	0

Divisioni sulla linea numerata Nome: **Soluzioni**

Usa la linea numerata per risolvere ogni problema. Il primo è un esempio.

1)

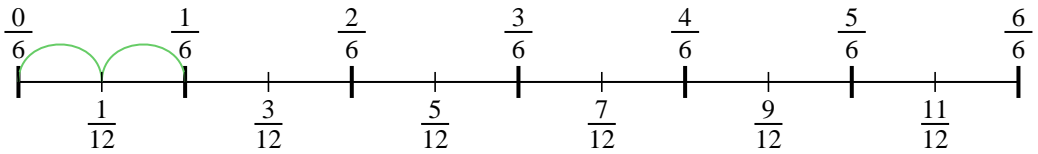

$\frac{1}{6}:2$

2)

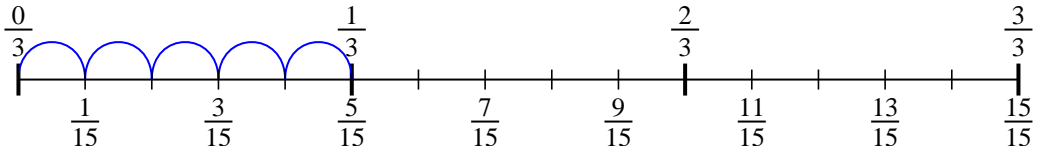

$\frac{1}{3}:5$

3)

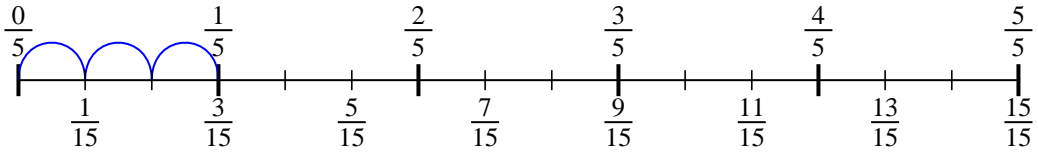

$\frac{1}{5}:3$

4)

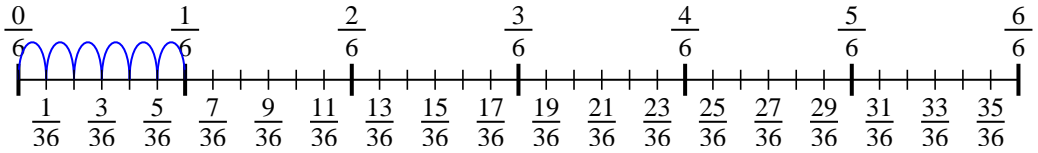

$\frac{1}{6}:6$

5)

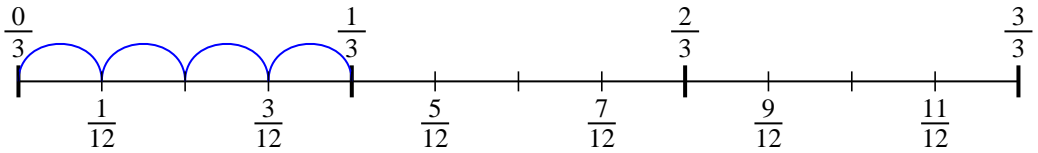

$\frac{1}{3}:4$

6)

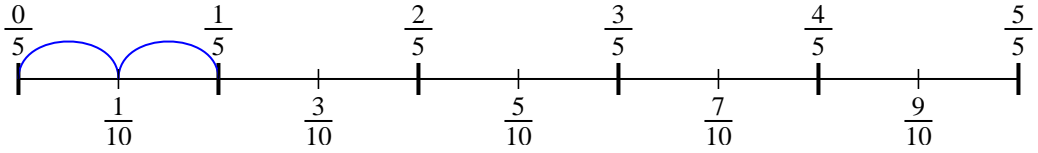

$\frac{1}{5}:2$

7)

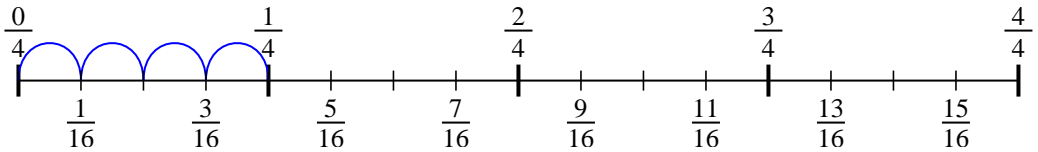

$\frac{1}{4}:4$

8)

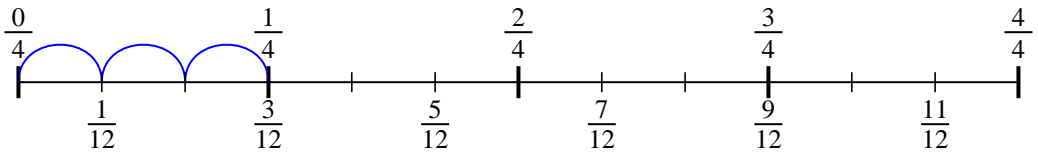

$\frac{1}{4}:3$

9)

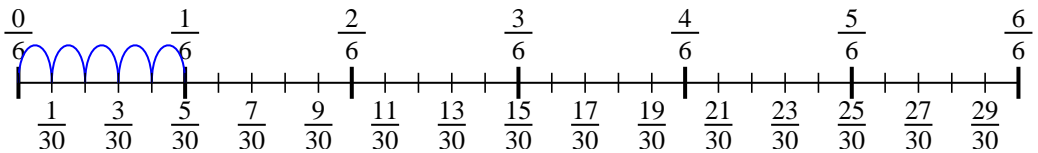

$\frac{1}{6}:5$

Risposte

1. $\frac{1}{12}$
2. $\frac{1}{15}$
3. $\frac{1}{15}$
4. $\frac{1}{36}$
5. $\frac{1}{12}$
6. $\frac{1}{10}$
7. $\frac{1}{16}$
8. $\frac{1}{12}$
9. $\frac{1}{30}$

1-9	89	78	67	56	44	33	22	11	0

Divisioni sulla linea numerata Nome:

Usa la linea numerata per risolvere ogni problema. Il primo è un esempio.

$\frac{1}{36}$	$\frac{1}{12}$	$\frac{1}{30}$	$\frac{1}{12}$
$\frac{1}{15}$	$\frac{1}{10}$	$\frac{1}{12}$	$\frac{1}{16}$
$\frac{1}{15}$			

1)

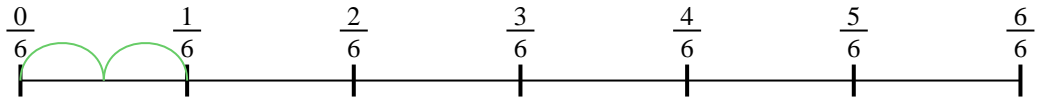

$\frac{1}{6}:2$

2)

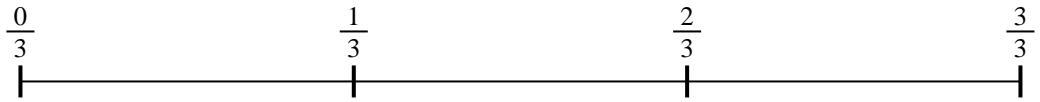

$\frac{1}{3}:5$

3)

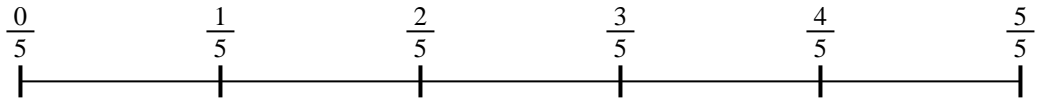

$\frac{1}{5}:3$

4)

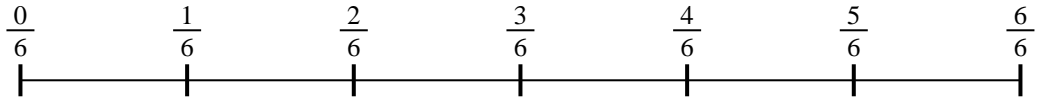

$\frac{1}{6}:6$

5)

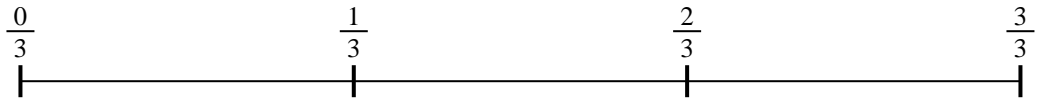

$\frac{1}{3}:4$

6)

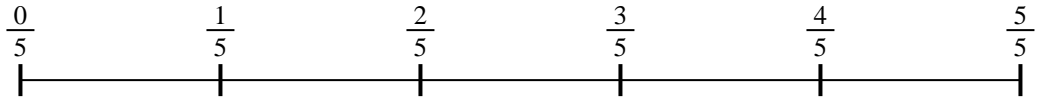

$\frac{1}{5}:2$

7)

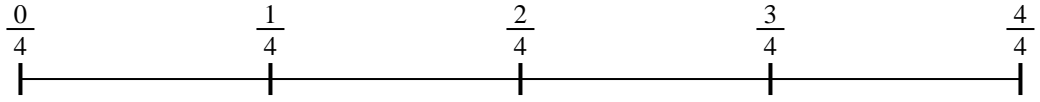

$\frac{1}{4}:4$

8)

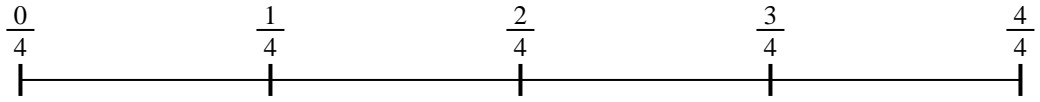

$\frac{1}{4}:3$

9)

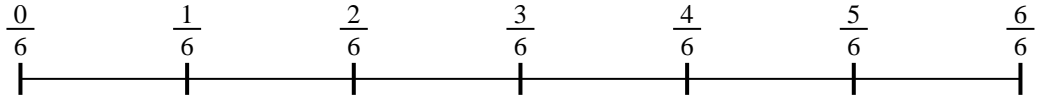

$\frac{1}{6}:5$

Risposte

1. _____
2. _____
3. _____
4. _____
5. _____
6. _____
7. _____
8. _____
9. _____

1-9	89	78	67	56	44	33	22	11	0

Divisioni sulla linea numerata Nome:

Usa la linea numerata per risolvere ogni problema. Il primo è un esempio.

1)

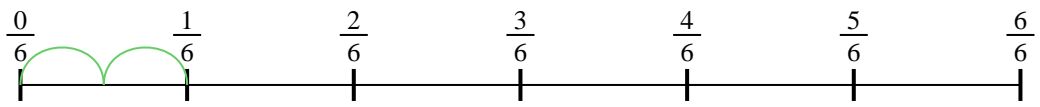

$\frac{1}{6}:2$

2)

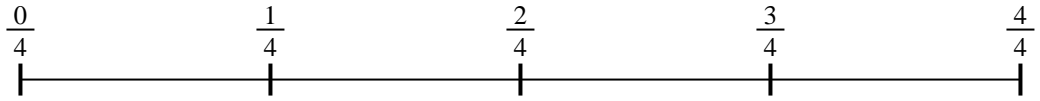

$\frac{1}{4}:2$

3)

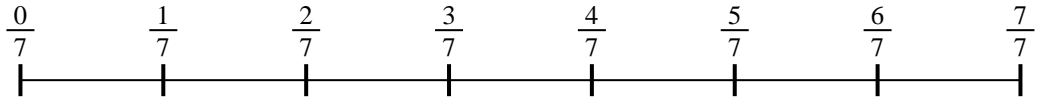

$\frac{1}{7}:2$

4)

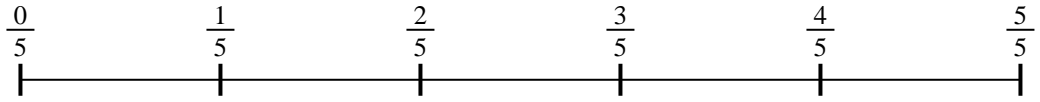

$\frac{1}{5}:4$

5)

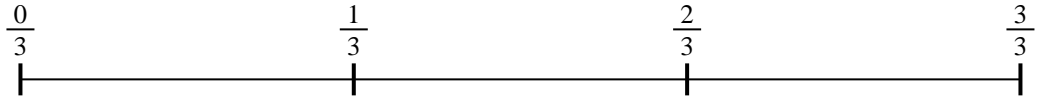

$\frac{1}{3}:6$

6)

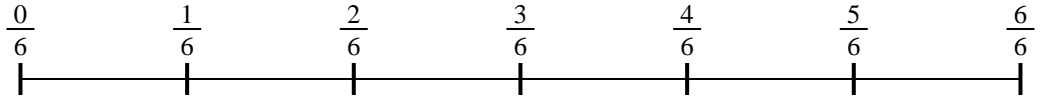

$\frac{1}{6}:6$

7)

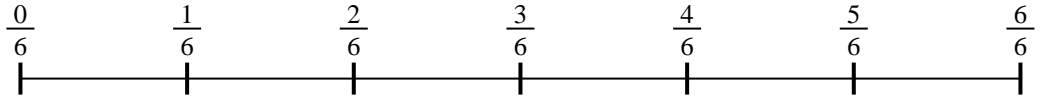

$\frac{1}{6}:5$

8)

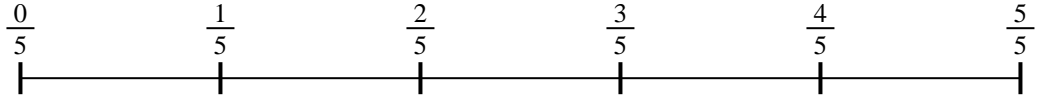

$\frac{1}{5}:5$

9)

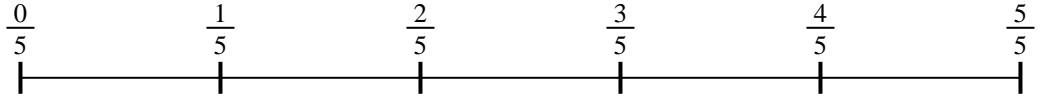

$\frac{1}{5}:2$

Risposte

1. _____
2. _____
3. _____
4. _____
5. _____
6. _____
7. _____
8. _____
9. _____

1-9	89	78	67	56	44	33	22	11	0

Divisioni sulla linea numerata Nome: **Soluzioni**

Usa la linea numerata per risolvere ogni problema. Il primo è un esempio.

1)

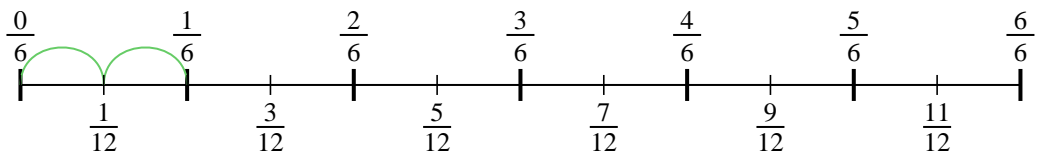

$\frac{1}{6}:2$

2)

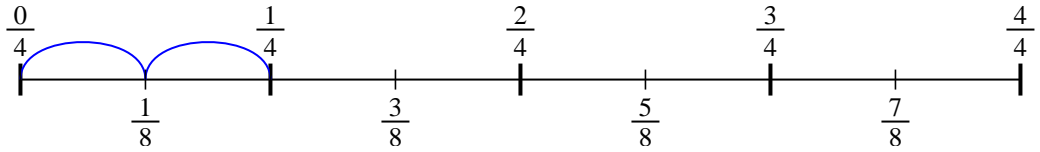

$\frac{1}{4}:2$

3)

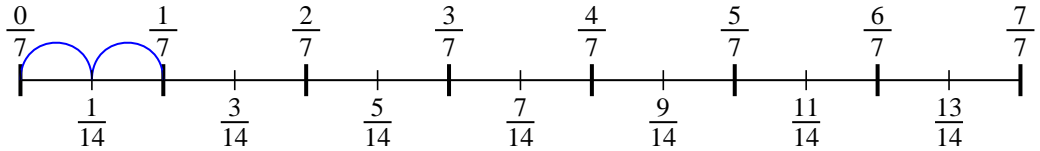

$\frac{1}{7}:2$

4)

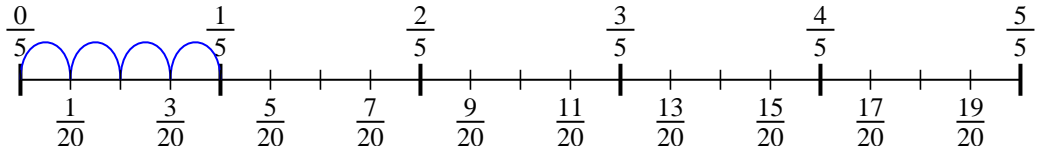

$\frac{1}{5}:4$

5)

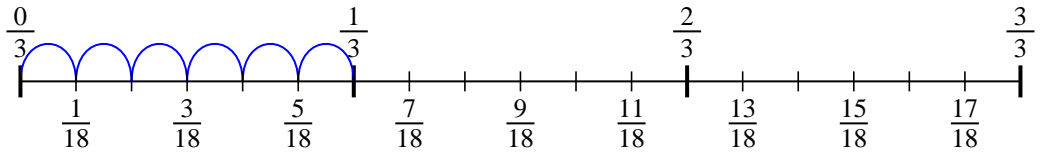

$\frac{1}{3}:6$

6)

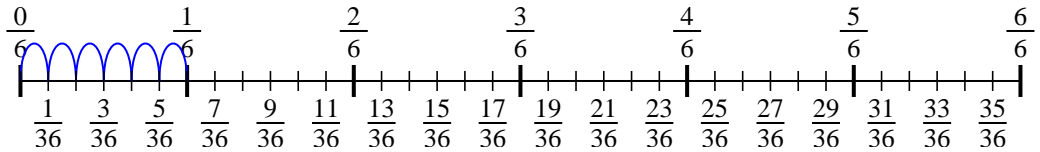

$\frac{1}{6}:6$

7)

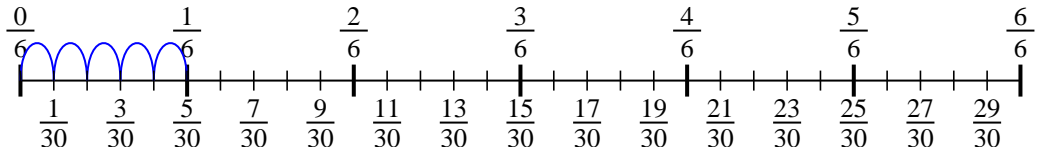

$\frac{1}{6}:5$

8)

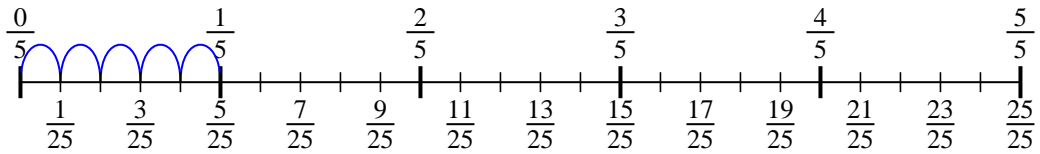

$\frac{1}{5}:5$

9)

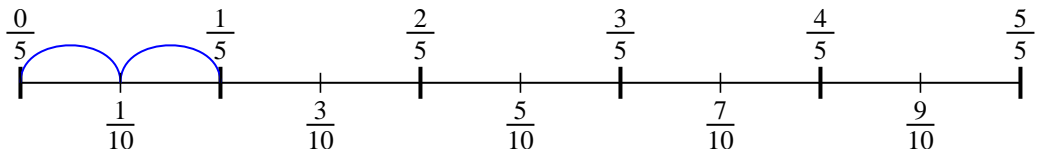

$\frac{1}{5}:2$

Risposte

1. $\frac{1}{12}$
2. $\frac{1}{8}$
3. $\frac{1}{14}$
4. $\frac{1}{20}$
5. $\frac{1}{18}$
6. $\frac{1}{36}$
7. $\frac{1}{30}$
8. $\frac{1}{25}$
9. $\frac{1}{10}$

1-9	89	78	67	56	44	33	22	11	0

Divisioni sulla linea numerata Nome:

Usa la linea numerata per risolvere ogni problema. Il primo è un esempio.

$\frac{1}{30}$	$\frac{1}{12}$	$\frac{1}{36}$	$\frac{1}{8}$
$\frac{1}{18}$	$\frac{1}{25}$	$\frac{1}{14}$	$\frac{1}{20}$
$\frac{1}{10}$			

1)

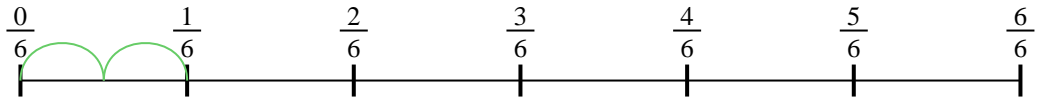

$\frac{1}{6}:2$

2)

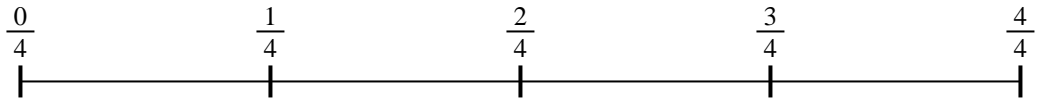

$\frac{1}{4}:2$

3)

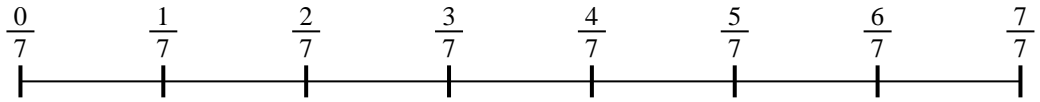

$\frac{1}{7}:2$

4)

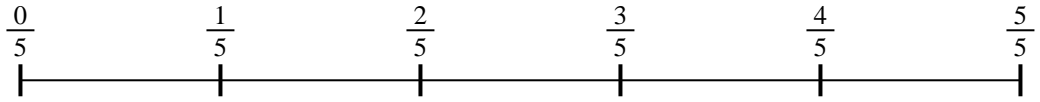

$\frac{1}{5}:4$

5)

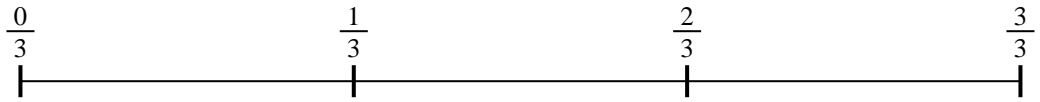

$\frac{1}{3}:6$

6)

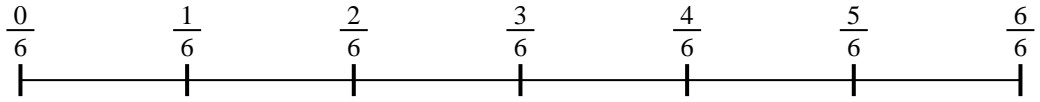

$\frac{1}{6}:6$

7)

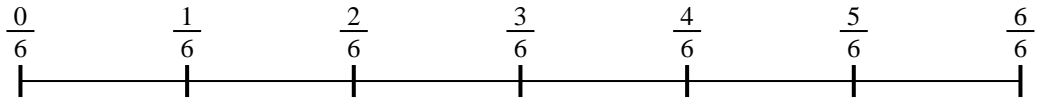

$\frac{1}{6}:5$

8)

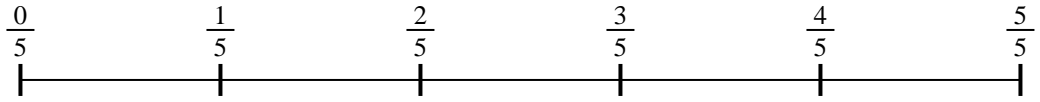

$\frac{1}{5}:5$

9)

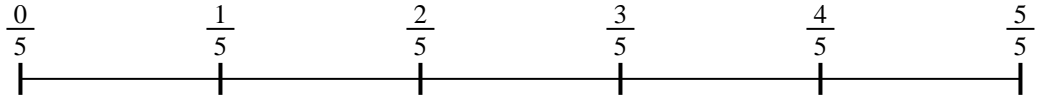

$\frac{1}{5}:2$

Risposte

1. _____
2. _____
3. _____
4. _____
5. _____
6. _____
7. _____
8. _____
9. _____

1-9	89	78	67	56	44	33	22	11	0