Divisioni sulla linea numerata

Nome:

Usa la linea numerata per risolvere ogni problema. Il primo è un esempio.

1)

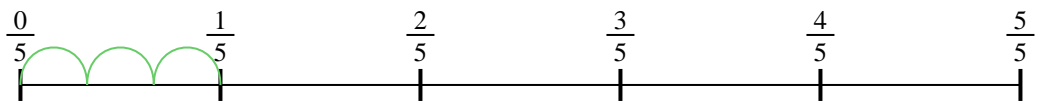

$\frac{1}{5}:3$

2)

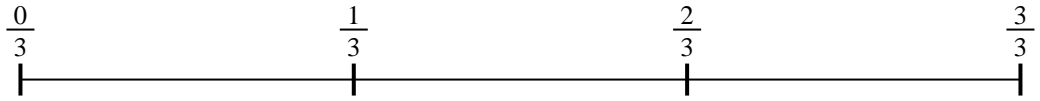

$\frac{1}{3}:4$

3)

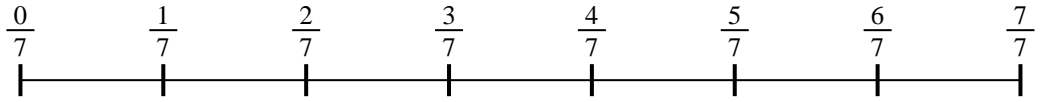

$\frac{1}{7}:6$

4)

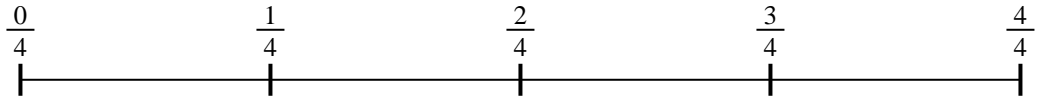

$\frac{1}{4}:5$

5)

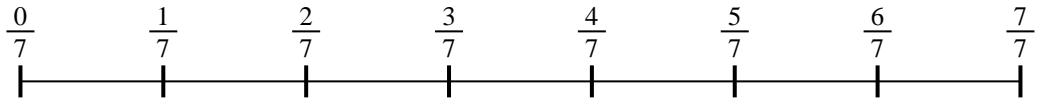

$\frac{1}{7}:5$

6)

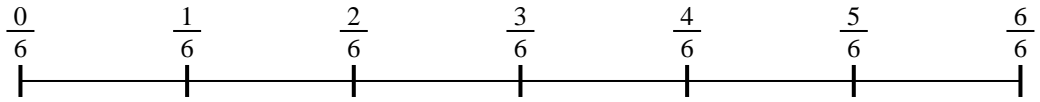

$\frac{1}{6}:5$

7)

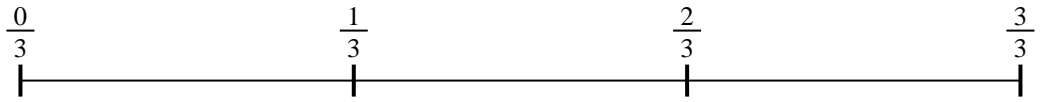

$\frac{1}{3}:3$

8)

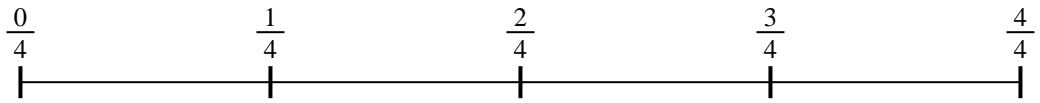

$\frac{1}{4}:4$

9)

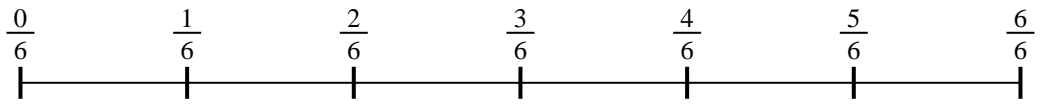

$\frac{1}{6}:4$

Risposte

1. _____
2. _____
3. _____
4. _____
5. _____
6. _____
7. _____
8. _____
9. _____

1-9	89	78	67	56	44	33	22	11	0

Divisioni sulla linea numerata Nome: **Soluzioni**

Usa la linea numerata per risolvere ogni problema. Il primo è un esempio.

1)

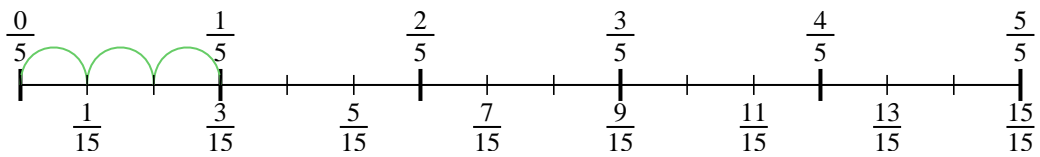

$\frac{1}{5}:3$

2)

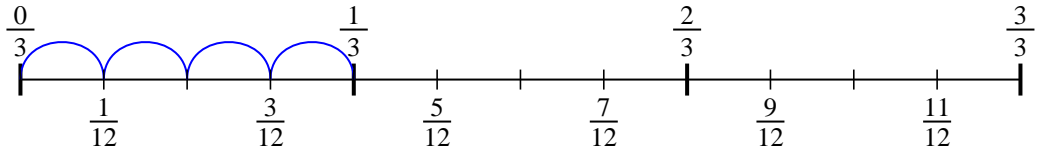

$\frac{1}{3}:4$

3)

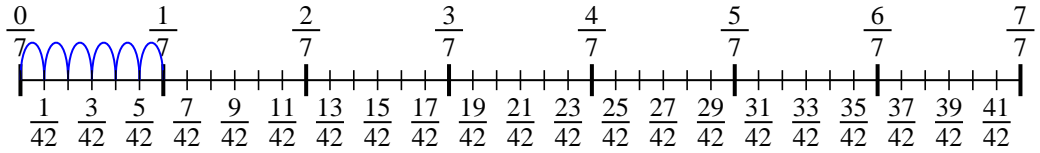

$\frac{1}{7}:6$

4)

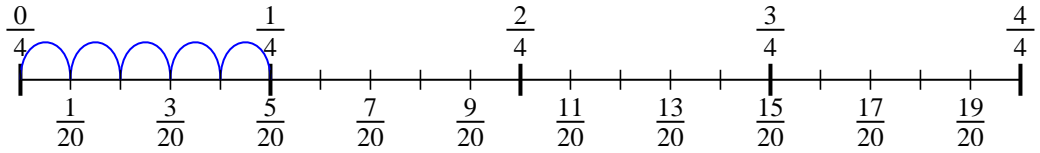

$\frac{1}{4}:5$

5)

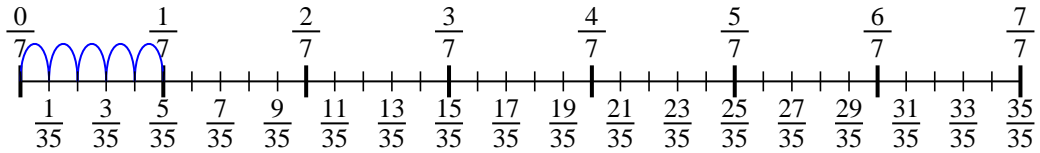

$\frac{1}{7}:5$

6)

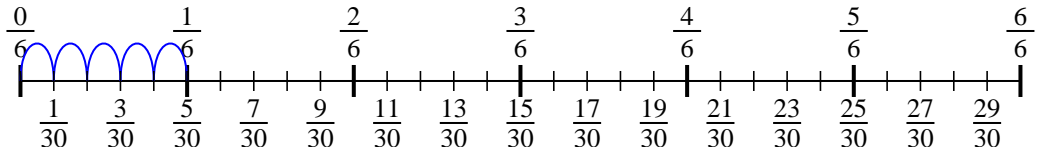

$\frac{1}{6}:5$

7)

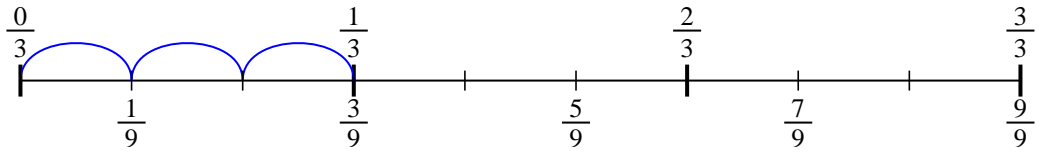

$\frac{1}{3}:3$

8)

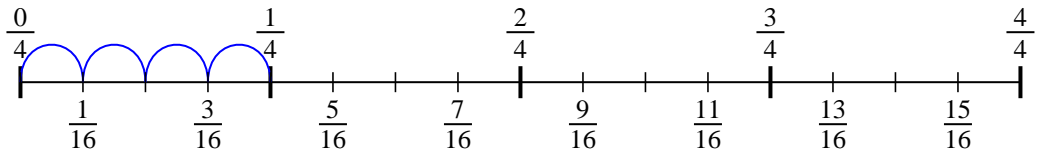

$\frac{1}{4}:4$

9)

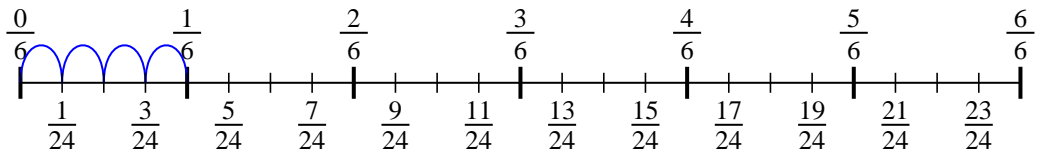

$\frac{1}{6}:4$

Risposte

1. $\frac{1}{15}$
2. $\frac{1}{12}$
3. $\frac{1}{42}$
4. $\frac{1}{20}$
5. $\frac{1}{35}$
6. $\frac{1}{30}$
7. $\frac{1}{9}$
8. $\frac{1}{16}$
9. $\frac{1}{24}$

Divisioni sulla linea numerata Nome:

Usa la linea numerata per risolvere ogni problema. Il primo è un esempio.

$1/16$	$1/35$	$1/20$	$1/9$
$1/30$	$1/24$	$1/15$	$1/42$
$1/12$			

1)

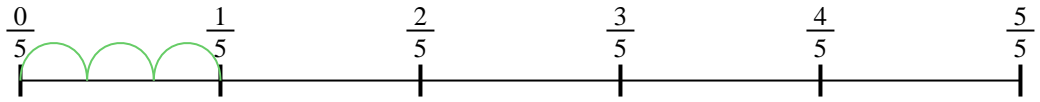

$1/5 : 3$

2)

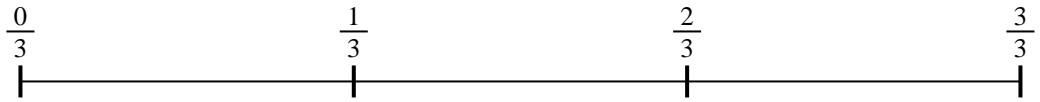

$1/3 : 4$

3)

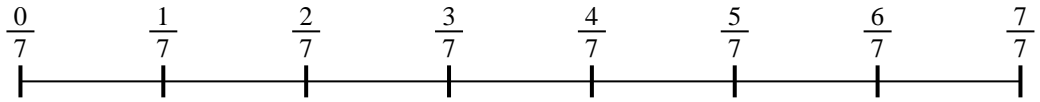

$1/7 : 6$

4)

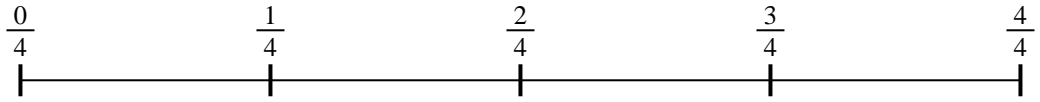

$1/4 : 5$

5)

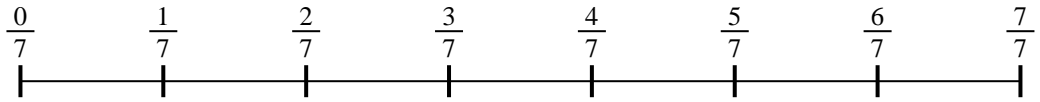

$1/7 : 5$

6)

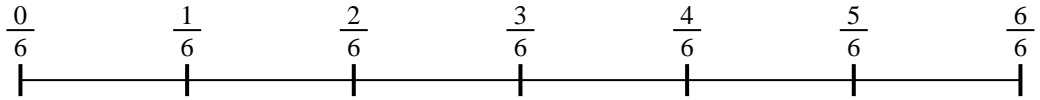

$1/6 : 5$

7)

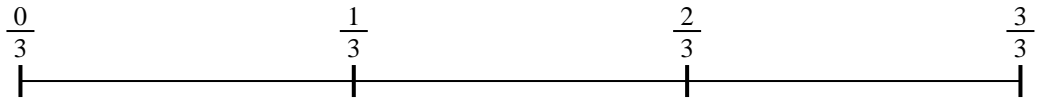

$1/3 : 3$

8)

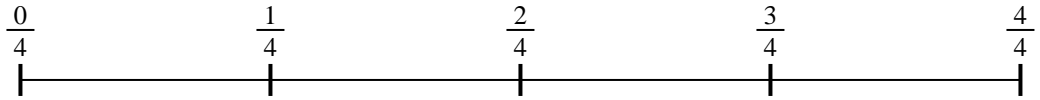

$1/4 : 4$

9)

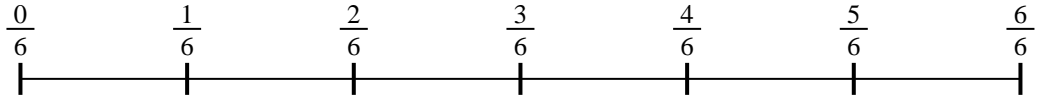

$1/6 : 4$

Risposte

1. _____
2. _____
3. _____
4. _____
5. _____
6. _____
7. _____
8. _____
9. _____

1-9	89	78	67	56	44	33	22	11	0