Reticolato 3 a 2 Nome:

Usa la moltiplicazione del reticolo per risolvere ogni problema.

1)

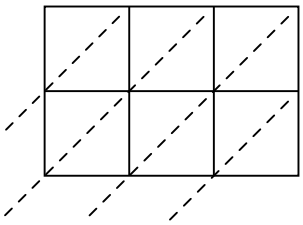

$828 \times 35 =$

2)

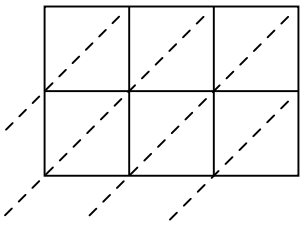

$953 \times 85 =$

3)

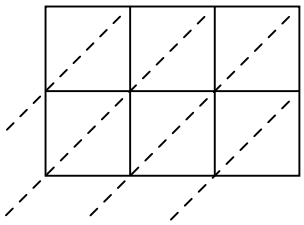

$706 \times 55 =$

4)

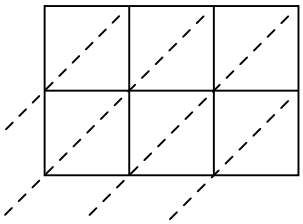

$862 \times 57 =$

5)

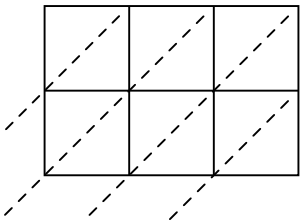

$350 \times 99 =$

6)

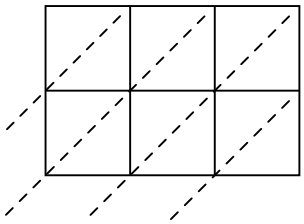

$488 \times 19 =$

7)

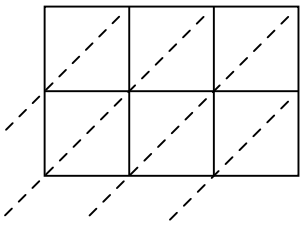

$543 \times 53 =$

8)

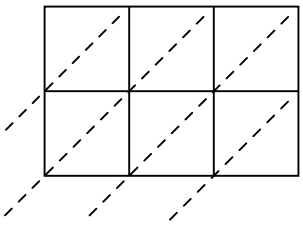

$387 \times 83 =$

9)

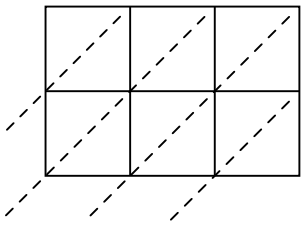

$702 \times 60 =$

10)

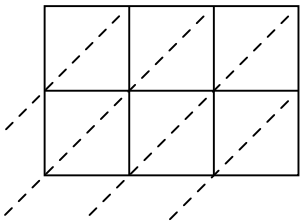

$244 \times 16 =$

11)

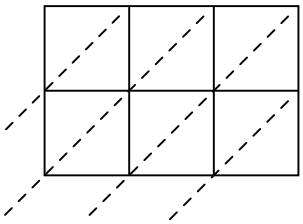

$848 \times 21 =$

12)

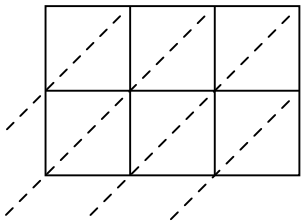

$673 \times 70 =$

Risposte

1. _____
2. _____
3. _____
4. _____
5. _____
6. _____
7. _____
8. _____
9. _____
10. _____
11. _____
12. _____

1-10	92	83	75	67	58	50	42	33	25	17
11-12	8	0								

Reticolato 3 a 2 Nome: **Soluzioni**

Usa la moltiplicazione del reticolo per risolvere ogni problema.

1)

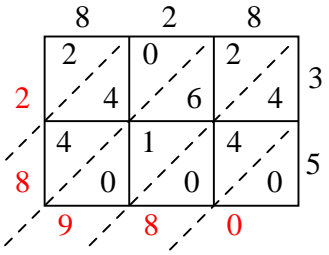

828 × 35 =

2)

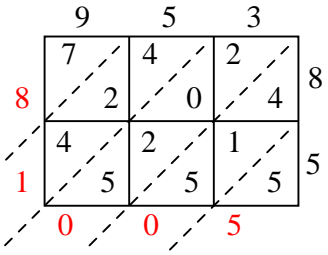

953 × 85 =

3)

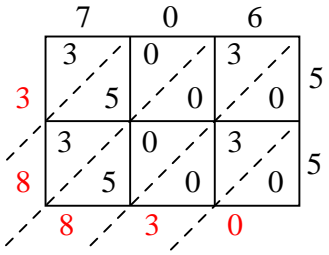

706 × 55 =

4)

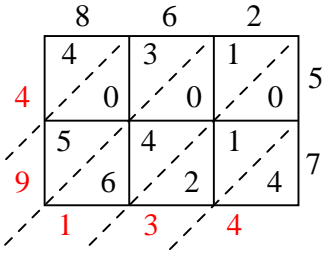

862 × 57 =

5)

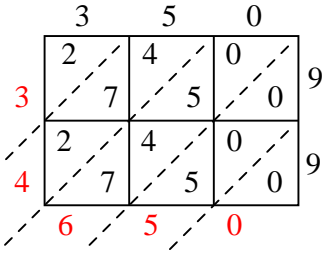

350 × 99 =

6)

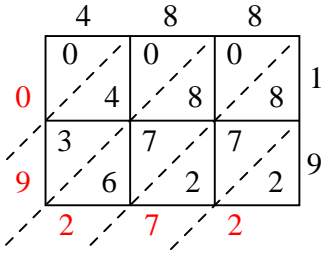

488 × 19 =

7)

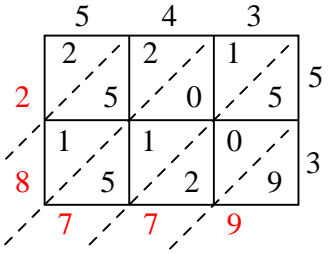

543 × 53 =

8)

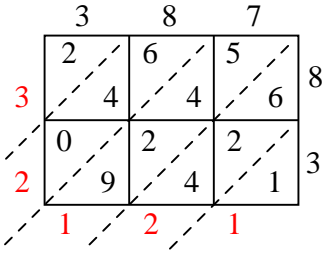

387 × 83 =

9)

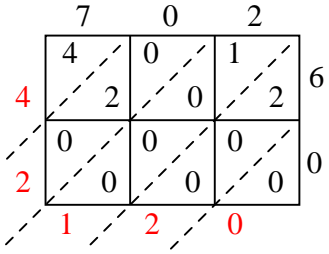

702 × 60 =

10)

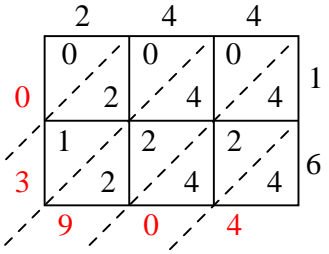

244 × 16 =

11)

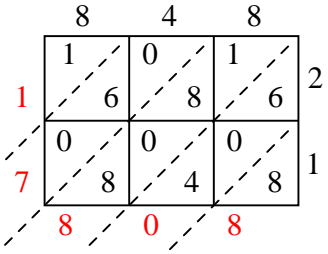

848 × 21 =

12)

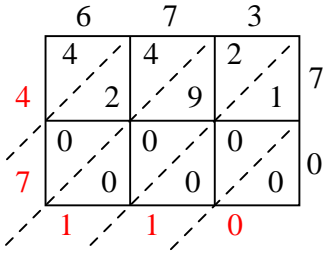

673 × 70 =

Risposte

1. **28.980**
2. **81.005**
3. **38.830**
4. **49.134**
5. **34.650**
6. **9.272**
7. **28.779**
8. **32.121**
9. **42.120**
10. **3.904**
11. **17.808**
12. **47.110**

1-10	92	83	75	67	58	50	42	33	25	17
11-12	8	0								