Moltiplicazioni con le griglie vuote (con fattori di 10) Nome:

Usa le griglie fornite per risolvere ogni operazione.

1) $39 \times 30 =$

2) $28 \times 20 =$

3) $21 \times 20 =$

4) $27 \times 20 =$

5) $20 \times 28 =$

6) $20 \times 21 =$

Risposte

1. _____
2. _____
3. _____
4. _____
5. _____
6. _____

1-6	83	67	50	33	17	0

Moltiplicazioni con le griglie vuote (con fattori di 10) Nome: **Soluzioni**

Usa le griglie fornite per risolvere ogni operazione.

1)

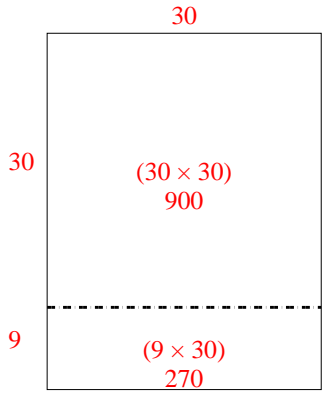

39×30 =

2)

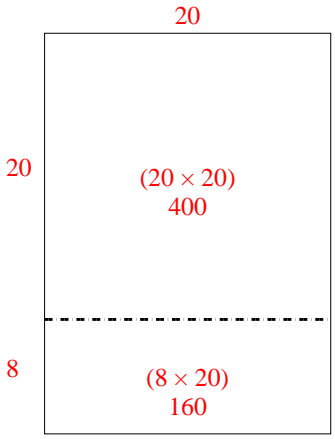

28×20 =

3)

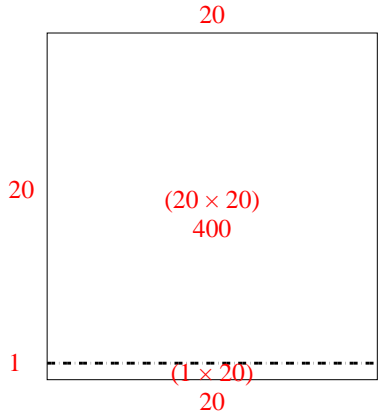

21×20 =

4)

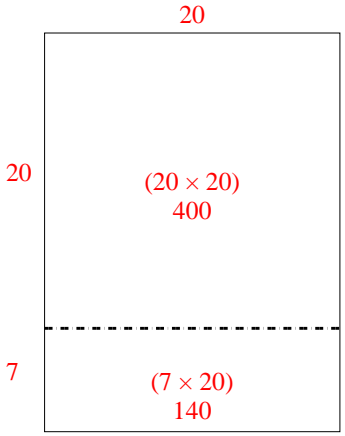

27×20 =

5)

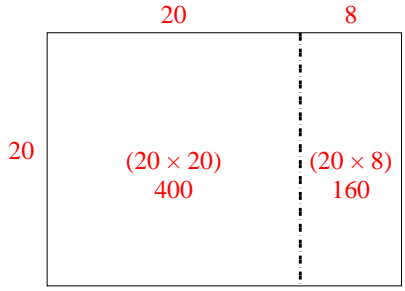

20×28 =

6)

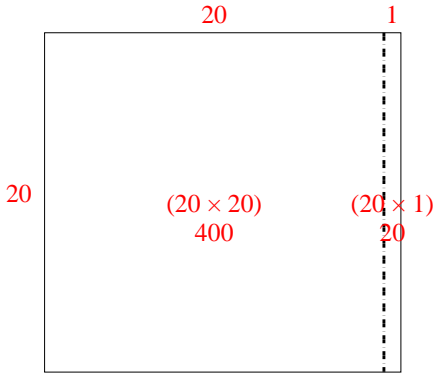

20×21 =

Risposte

1. **1.170**
2. **560**
3. **420**
4. **540**
5. **560**
6. **420**

1-6	83	67	50	33	17	0