Riscrivi i problemi con le moltiplicazioni Nome:

Determina come scriveresti ogni gruppo sotto forma di moltiplicazione.

Es)

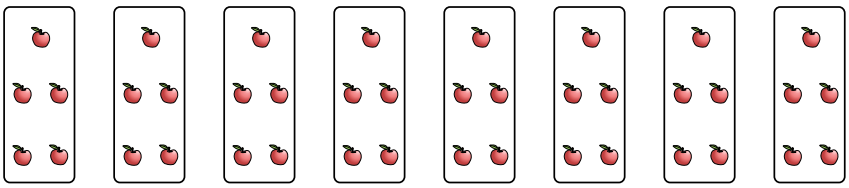

1)

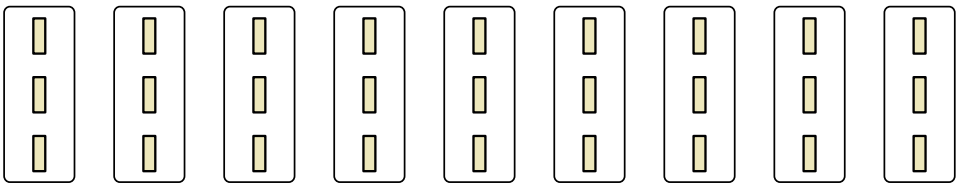

2)

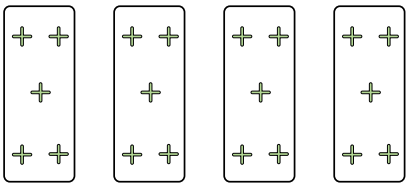

3)

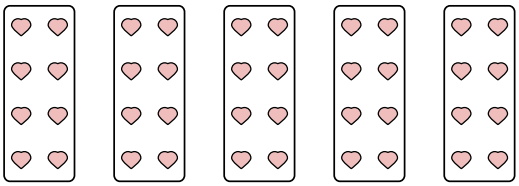

4)

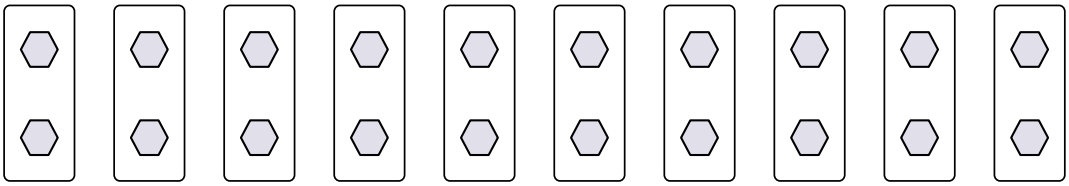

5)

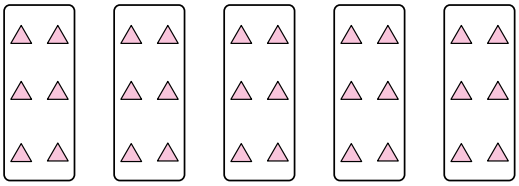

6)

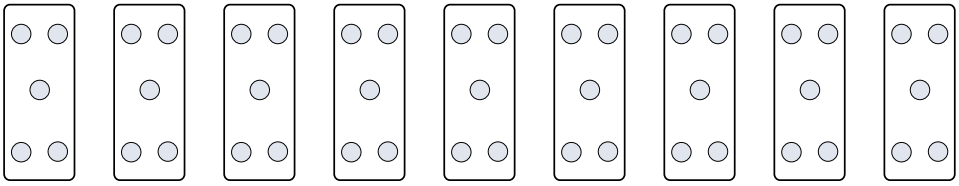

7)

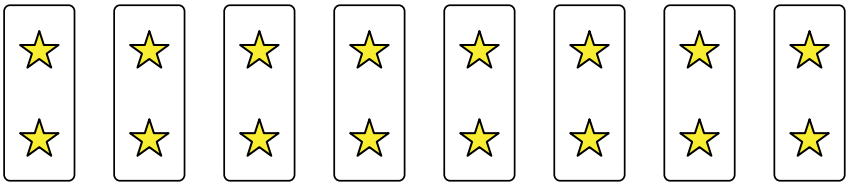

8)

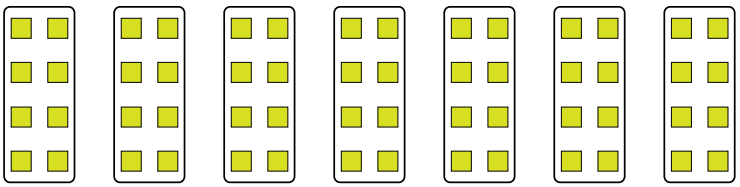

Risposte

Es. 8×5=40

1. _____

2. _____

3. _____

4. _____

5. _____

6. _____

7. _____

8. _____

1-8	88	75	63	50	38	25	13	0

Riscrivi i problemi con le moltiplicazioni Nome: **Soluzioni**

Determina come scriveresti ogni gruppo sotto forma di moltiplicazione.

Es)

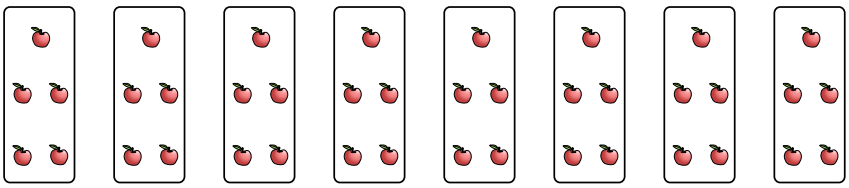

1)

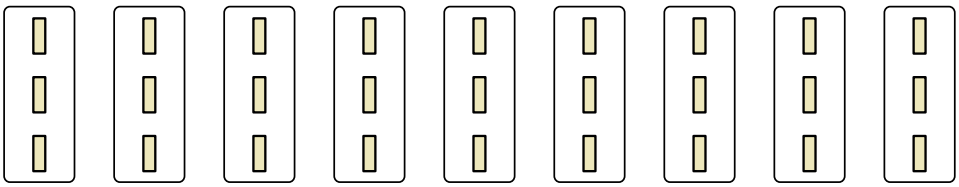

2)

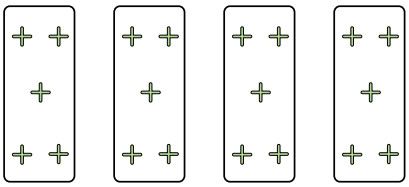

3)

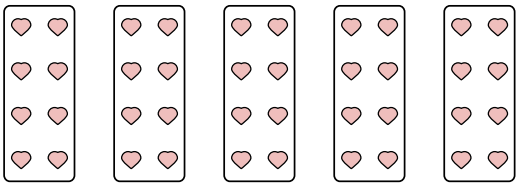

4)

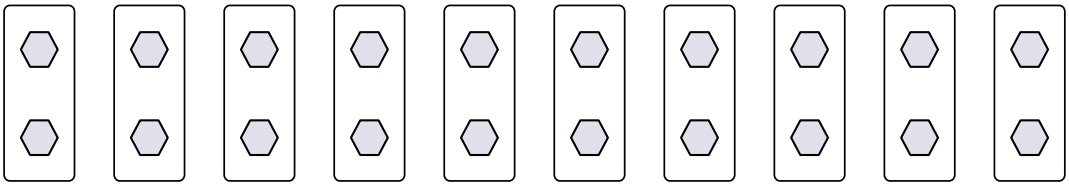

5)

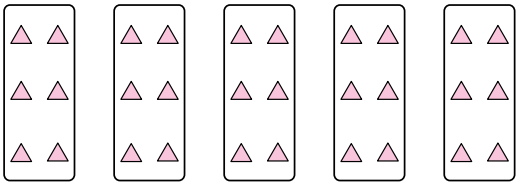

6)

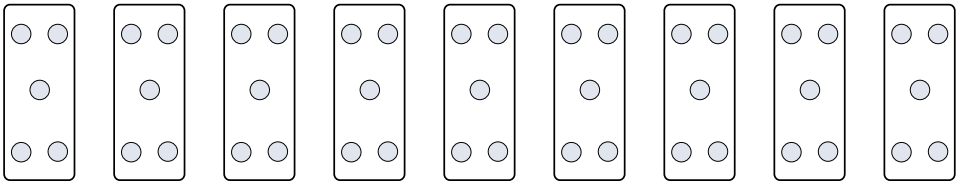

7)

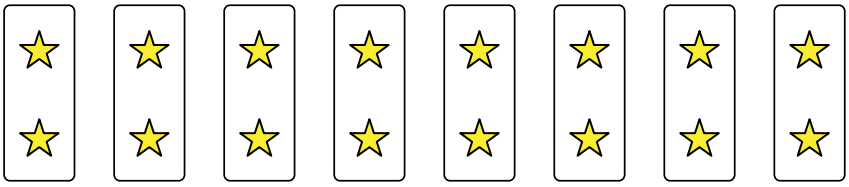

8)

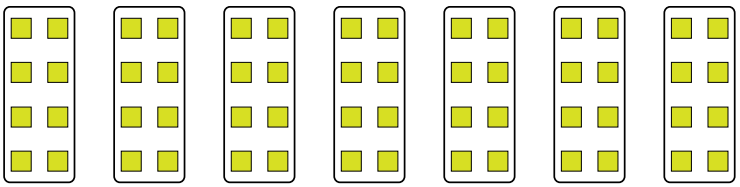

Risposte

Es. 8×5=40

1. 9×3=27

2. 4×5=20

3. 5×8=40

4. 10×2=20

5. 5×6=30

6. 9×5=45

7. 8×2=16

8. 7×8=56

1-8	88	75	63	50	38	25	13	0