Riscrivi i problemi con le moltiplicazioni Nome:

Determina come scriveresti ogni gruppo sotto forma di moltiplicazione.

Es)

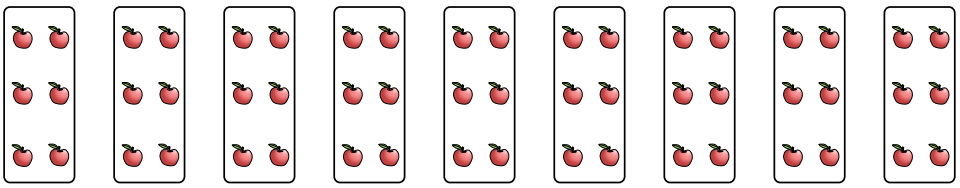

1)

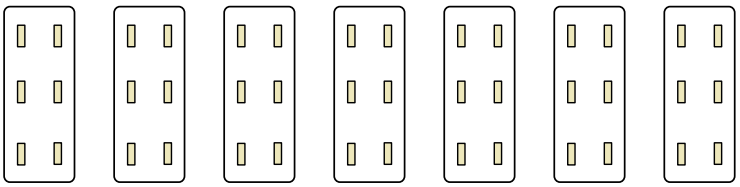

2)

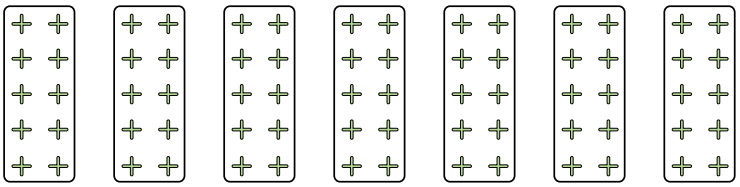

3)

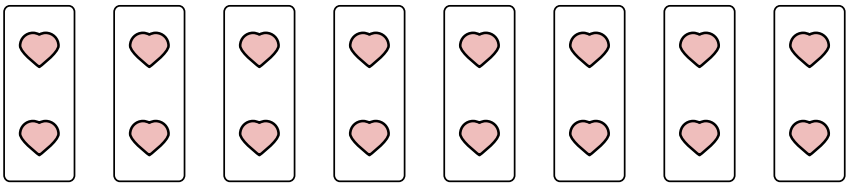

4)

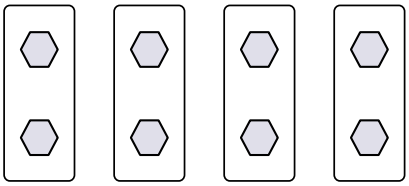

5)

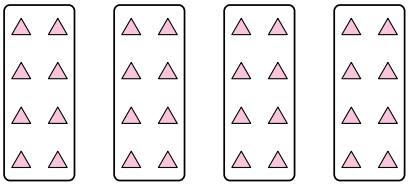

6)

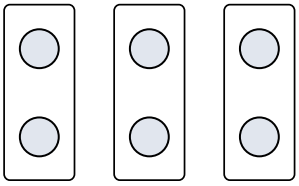

7)

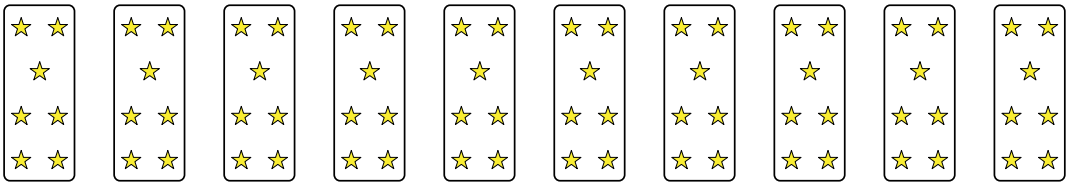

8)

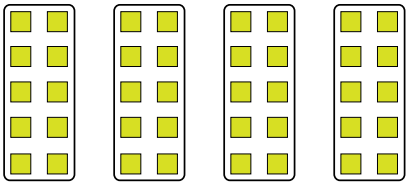

Risposte

Es. 9×6=54

1. _____

2. _____

3. _____

4. _____

5. _____

6. _____

7. _____

8. _____

1-8	88	75	63	50	38	25	13	0

Riscrivi i problemi con le moltiplicazioni

Nome: **Soluzioni**

Determina come scriveresti ogni gruppo sotto forma di moltiplicazione.

Es)

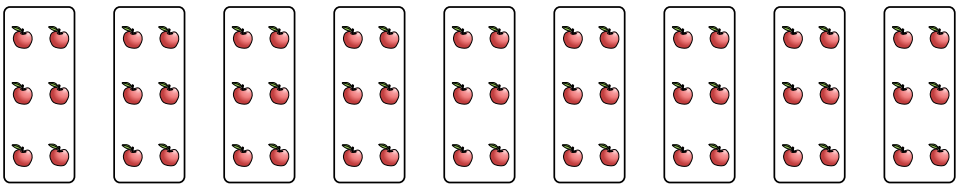

1)

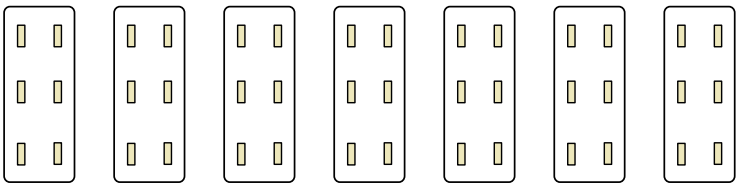

2)

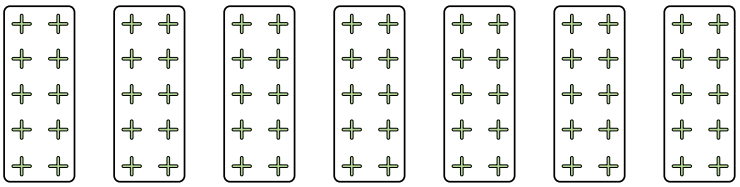

3)

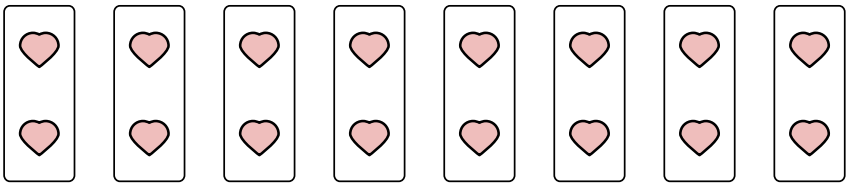

4)

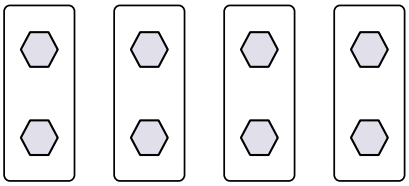

5)

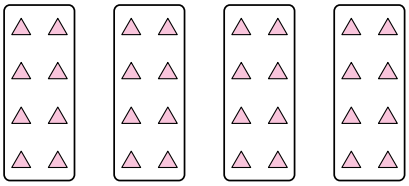

6)

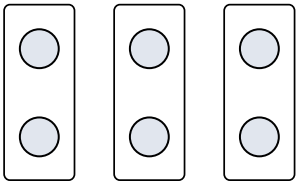

7)

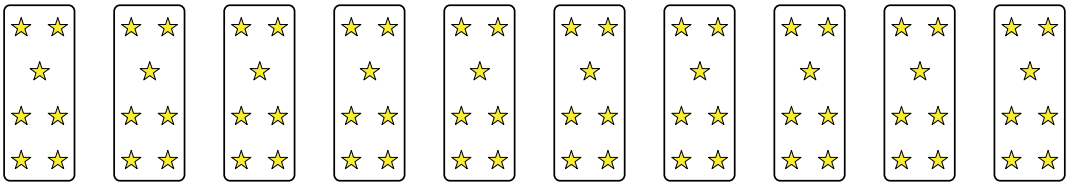

8)

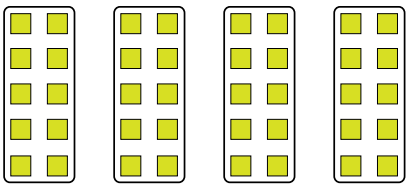

Risposte

Es. 9×6=54

1. 7×6=42

2. 7×10=70

3. 8×2=16

4. 4×2=8

5. 4×8=32

6. 3×2=6

7. 10×7=70

8. 4×10=40

1-8	88	75	63	50	38	25	13	0