Riscrivi i problemi con le moltiplicazioni Nome:

Determina come scriveresti ogni gruppo sotto forma di moltiplicazione.

Es)

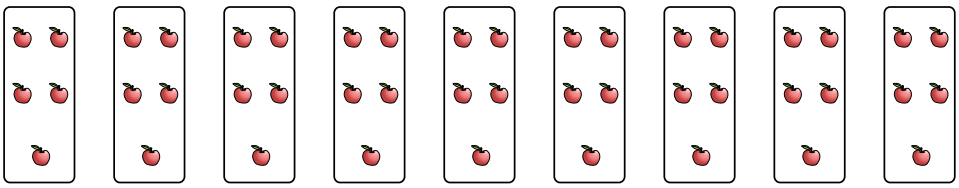

1)

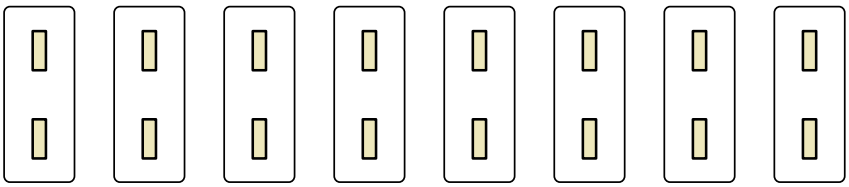

2)

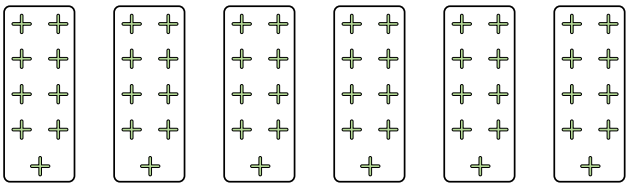

3)

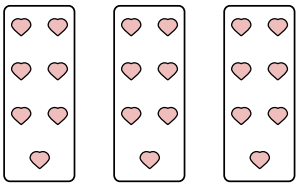

4)

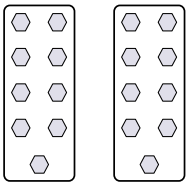

5)

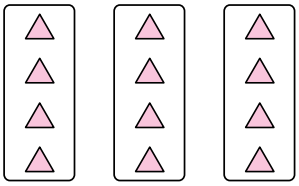

6)

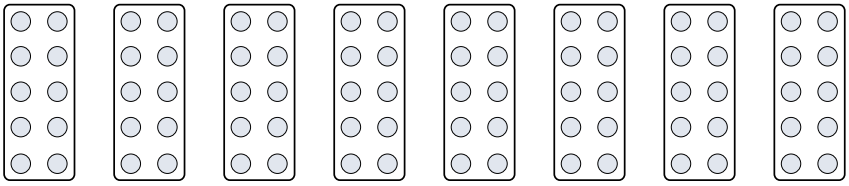

7)

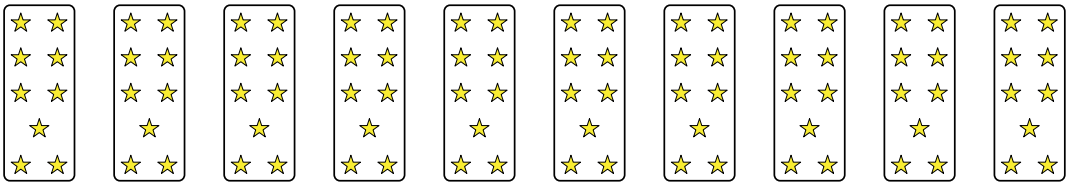

8)

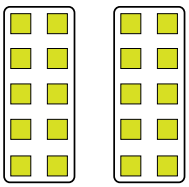

Risposte

Es. 9×5=45

1. _____

2. _____

3. _____

4. _____

5. _____

6. _____

7. _____

8. _____

1-8	88	75	63	50	38	25	13	0

Riscrivi i problemi con le moltiplicazioni Nome: **Soluzioni**

Determina come scriveresti ogni gruppo sotto forma di moltiplicazione.

Es)

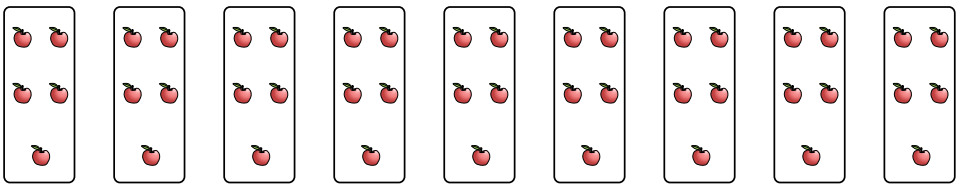

1)

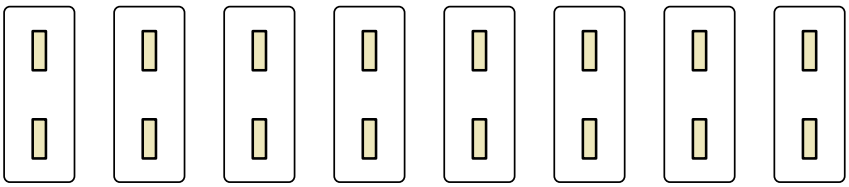

2)

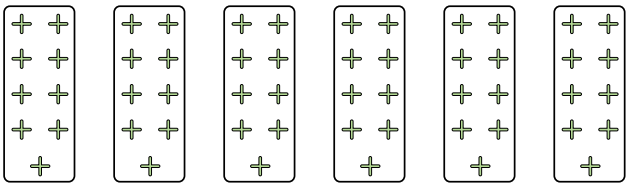

3)

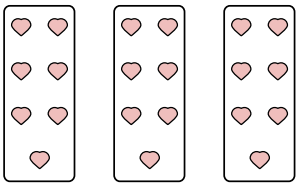

4)

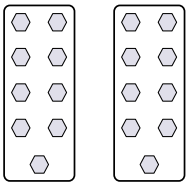

5)

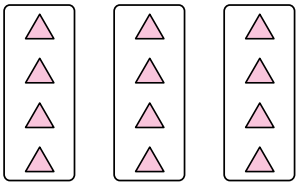

6)

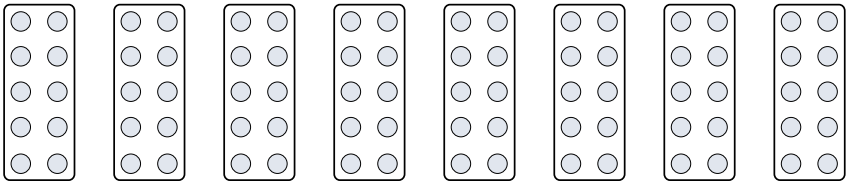

7)

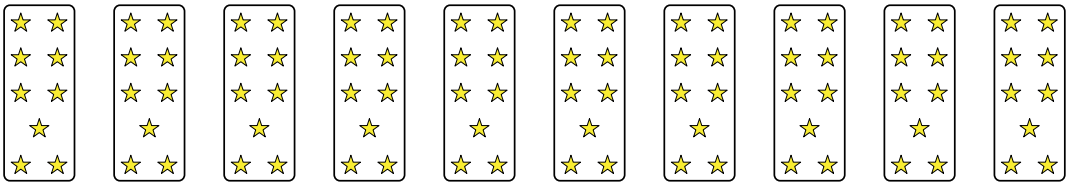

8)

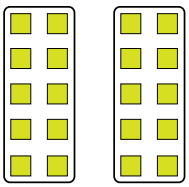

Risposte

Es. 9×5=45

1. 8×2=16
2. 6×9=54
3. 3×7=21
4. 2×9=18
5. 3×4=12
6. 8×10=80
7. 10×9=90
8. 2×10=20

1-8	88	75	63	50	38	25	13	0