Riscrivi i problemi con le moltiplicazioni Nome:

Determina come scriveresti ogni gruppo sotto forma di moltiplicazione.

Es)

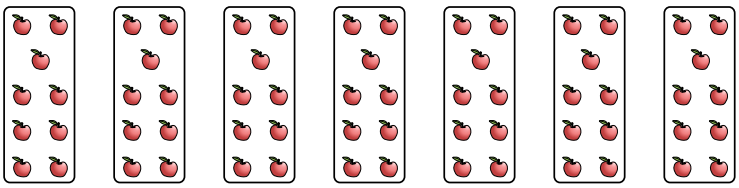

1)

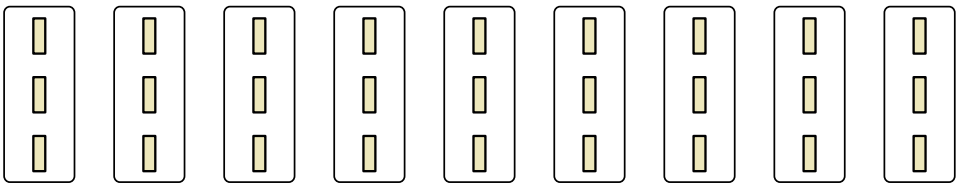

2)

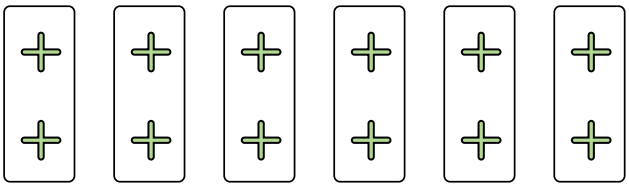

3)

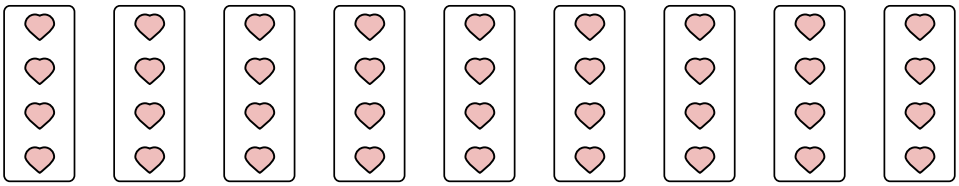

4)

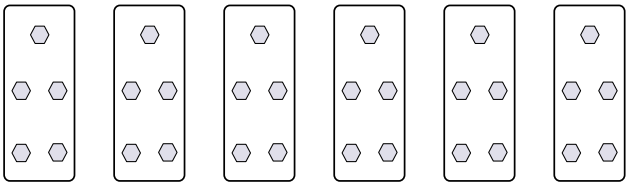

5)

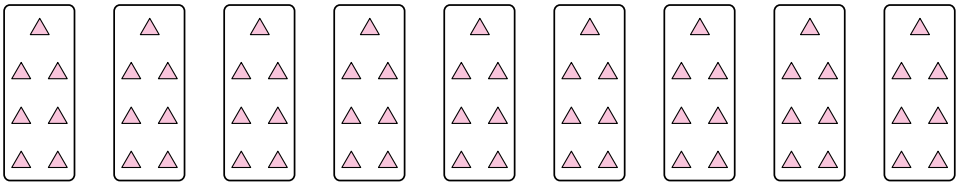

6)

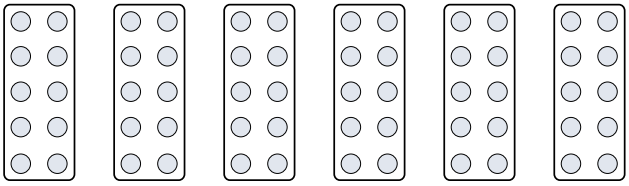

7)

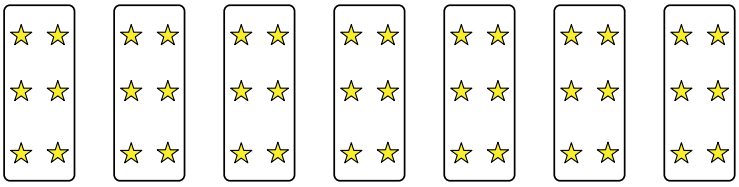

8)

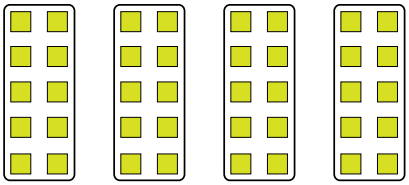

Risposte

Es. 7×9=63

1. _____

2. _____

3. _____

4. _____

5. _____

6. _____

7. _____

8. _____

1-8	88	75	63	50	38	25	13	0

Riscrivi i problemi con le moltiplicazioni Nome: **Soluzioni**

Determina come scriveresti ogni gruppo sotto forma di moltiplicazione.

Es)

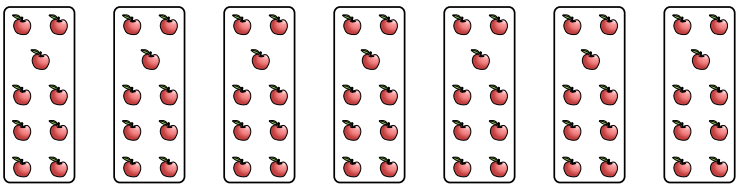

1)

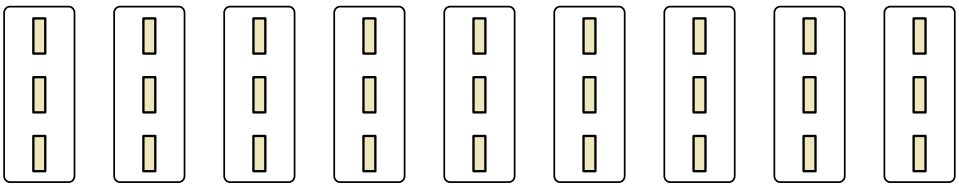

2)

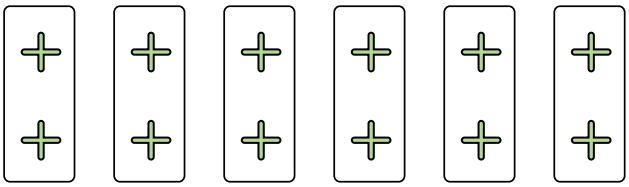

3)

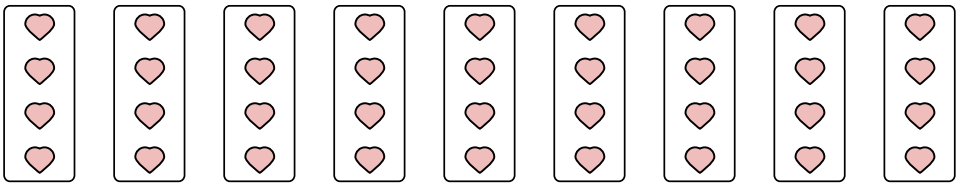

4)

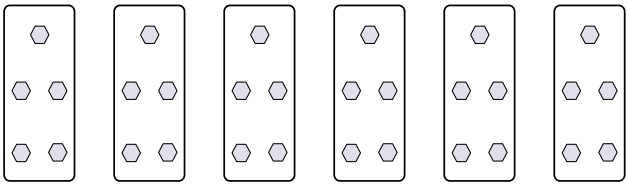

5)

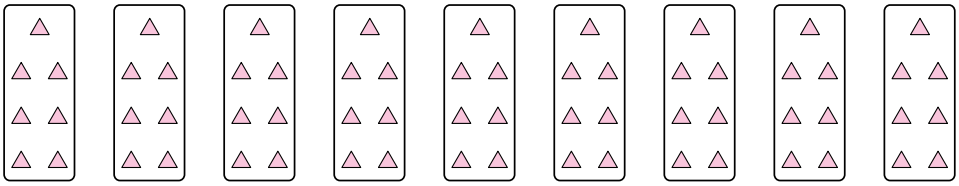

6)

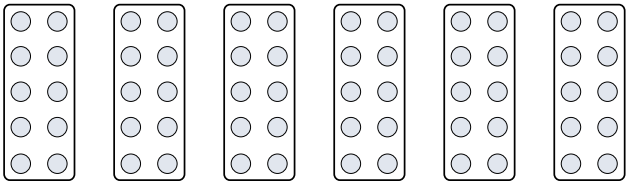

7)

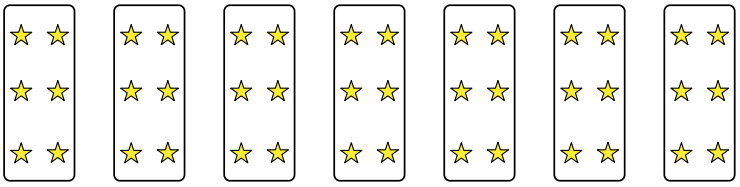

8)

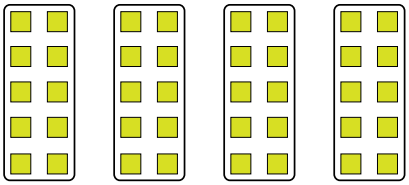

Risposte

Es. 7×9=63

1. 9×3=27
2. 6×2=12
3. 9×4=36
4. 6×5=30
5. 9×7=63
6. 6×10=60
7. 7×6=42
8. 4×10=40

1-8	88	75	63	50	38	25	13	0

Riscrivi i problemi con le moltiplicazioni Nome:

Determina come scriveresti ogni gruppo sotto forma di moltiplicazione.

Es)

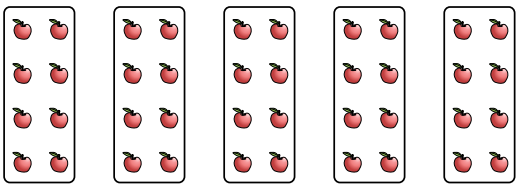

1)

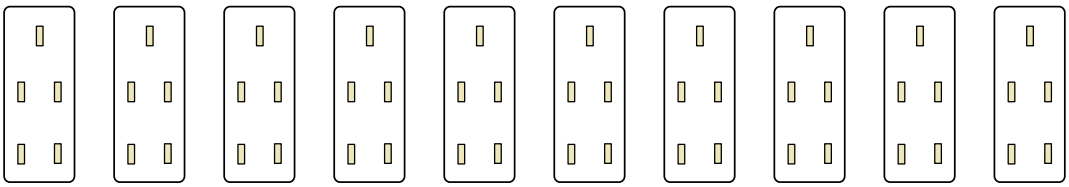

2)

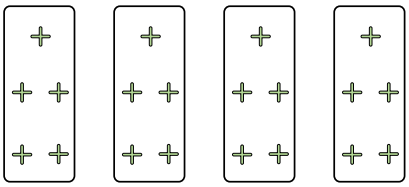

3)

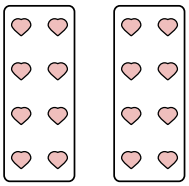

4)

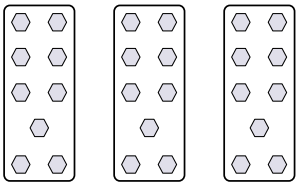

5)

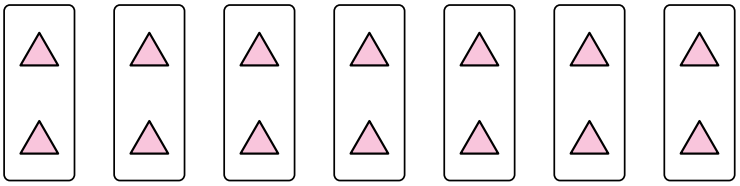

6)

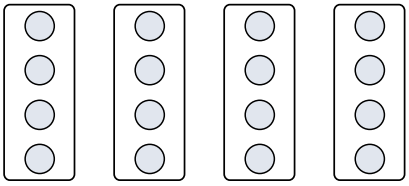

7)

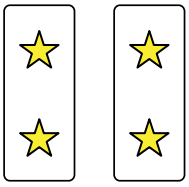

8)

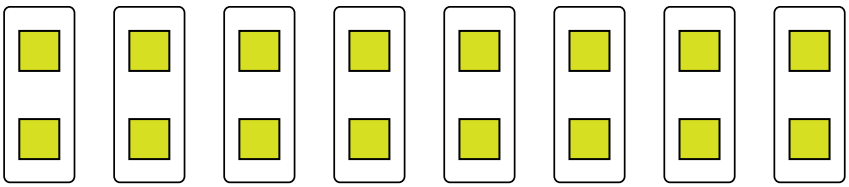

Risposte

Es. 5×8=40

1. _____

2. _____

3. _____

4. _____

5. _____

6. _____

7. _____

8. _____

1-8	88	75	63	50	38	25	13	0

Riscrivi i problemi con le moltiplicazioni Nome: **Soluzioni**

Determina come scriveresti ogni gruppo sotto forma di moltiplicazione.

Es)

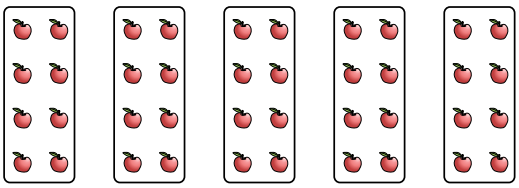

1)

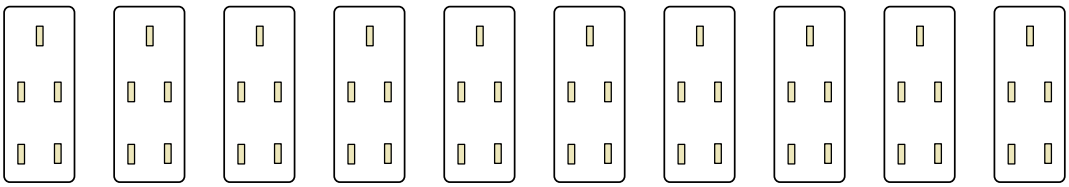

2)

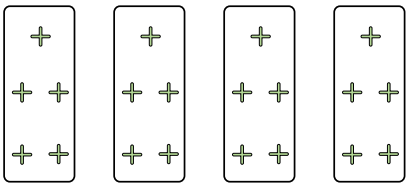

3)

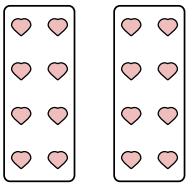

4)

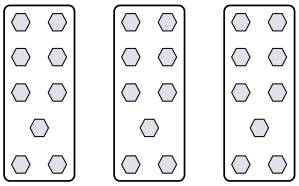

5)

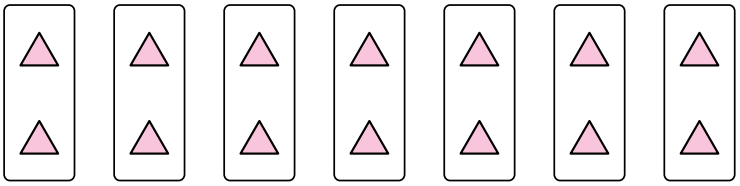

6)

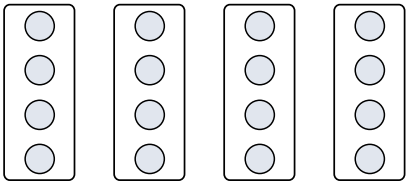

7)

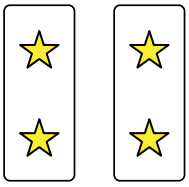

8)

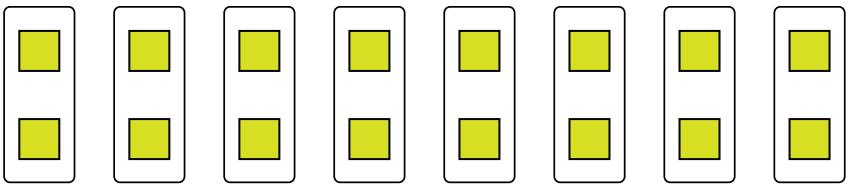

Risposte

Es. 5×8=40

1. 10×5=50

2. 4×5=20

3. 2×8=16

4. 3×9=27

5. 7×2=14

6. 4×4=16

7. 2×2=4

8. 8×2=16

1-8	88	75	63	50	38	25	13	0

Riscrivi i problemi con le moltiplicazioni Nome:

Determina come scriveresti ogni gruppo sotto forma di moltiplicazione.

Es)

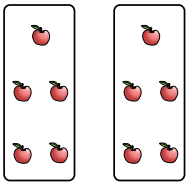

1)

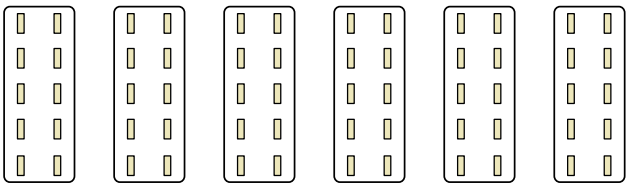

2)

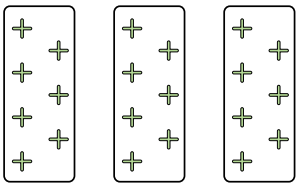

3)

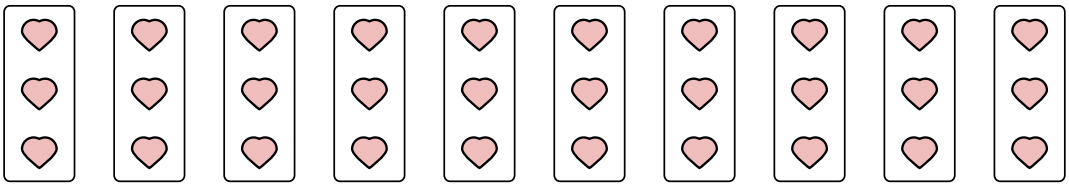

4)

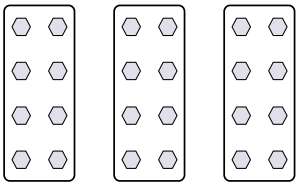

5)

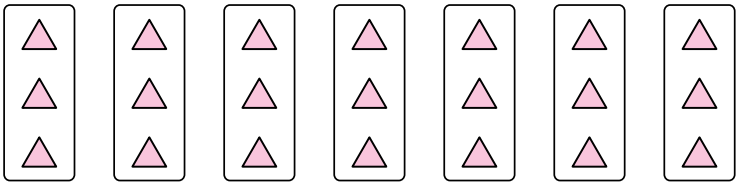

6)

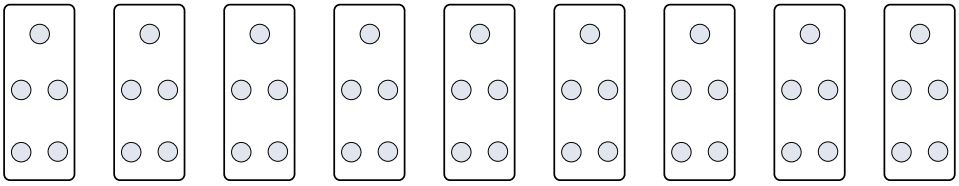

7)

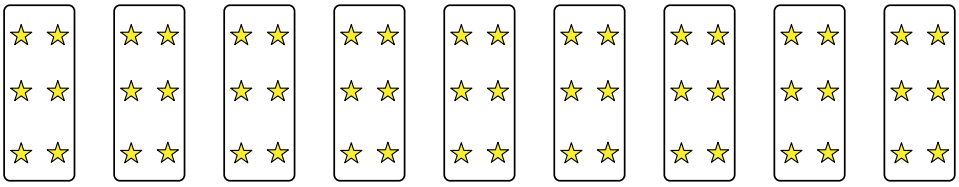

8)

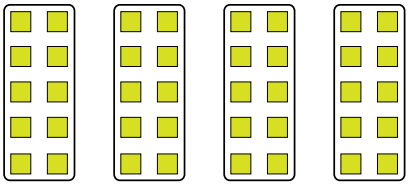

Risposte

Es. 2×5=10

1. _____

2. _____

3. _____

4. _____

5. _____

6. _____

7. _____

8. _____

1-8	88	75	63	50	38	25	13	0

Riscrivi i problemi con le moltiplicazioni Nome: **Soluzioni**

Determina come scriveresti ogni gruppo sotto forma di moltiplicazione.

Es)

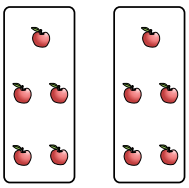

1)

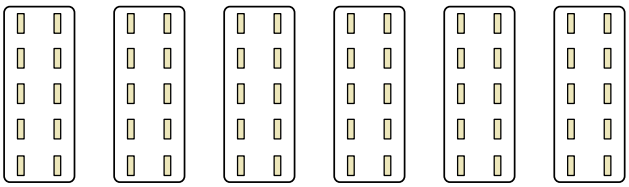

2)

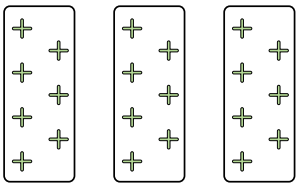

3)

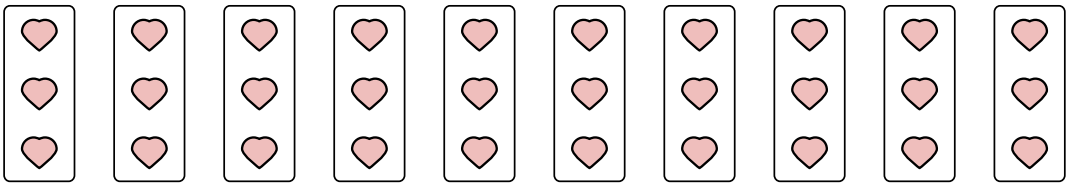

4)

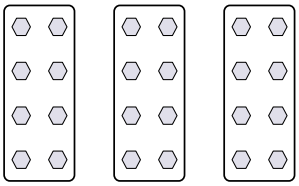

5)

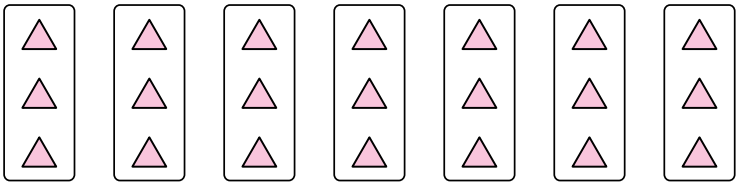

6)

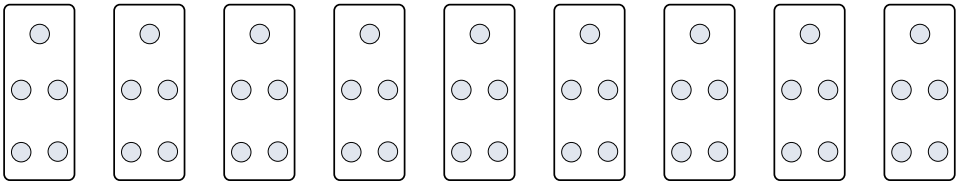

7)

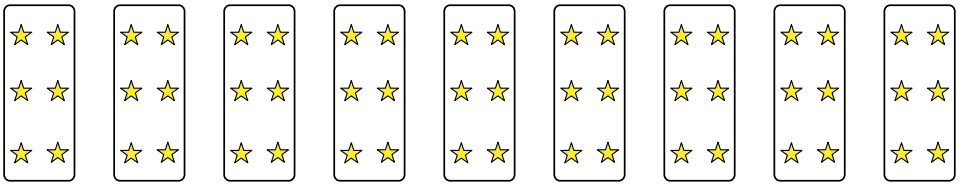

8)

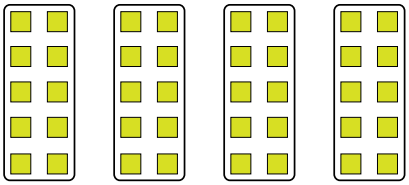

Risposte

Es. 2×5=10

1. 6×10=60
2. 3×7=21
3. 10×3=30
4. 3×8=24
5. 7×3=21
6. 9×5=45
7. 9×6=54
8. 4×10=40

1-8	88	75	63	50	38	25	13	0

Riscrivi i problemi con le moltiplicazioni Nome:

Determina come scriveresti ogni gruppo sotto forma di moltiplicazione.

Es)

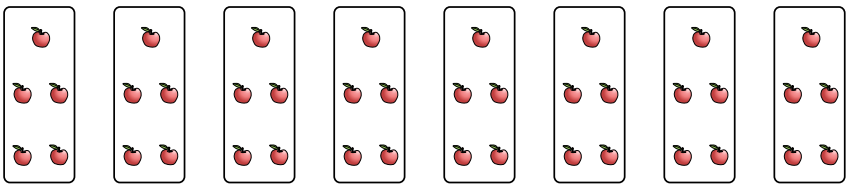

1)

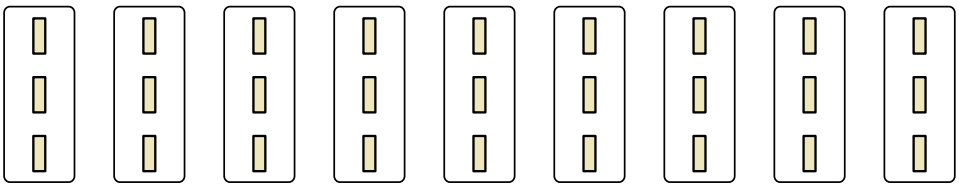

2)

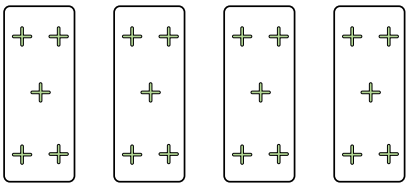

3)

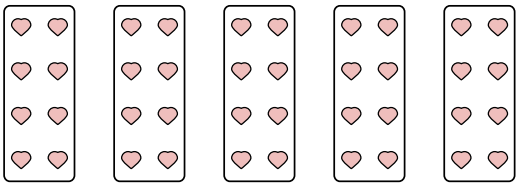

4)

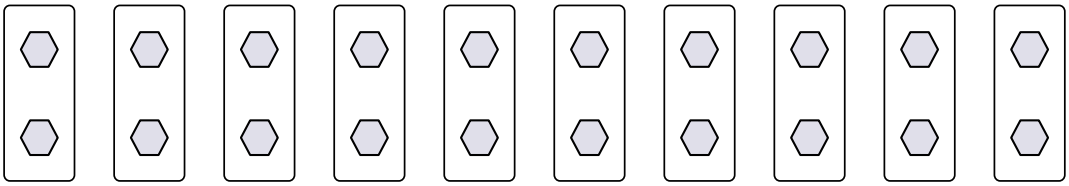

5)

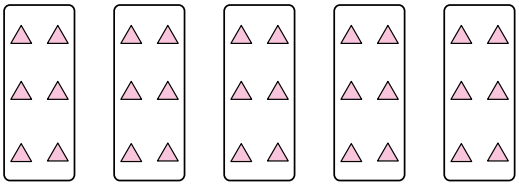

6)

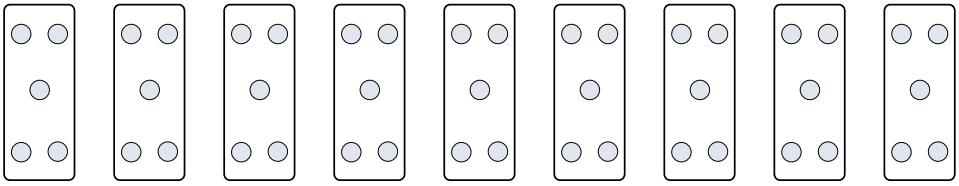

7)

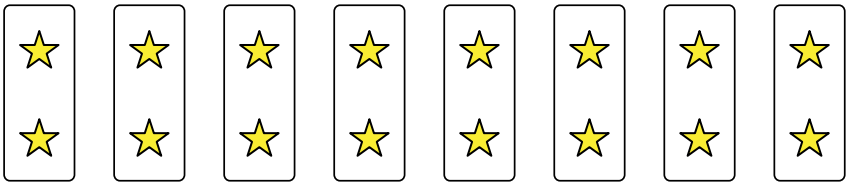

8)

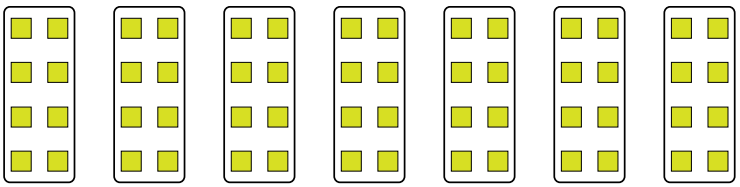

Risposte

Es. 8×5=40

1. _____

2. _____

3. _____

4. _____

5. _____

6. _____

7. _____

8. _____

1-8	88	75	63	50	38	25	13	0

Riscrivi i problemi con le moltiplicazioni Nome: **Soluzioni**

Determina come scriveresti ogni gruppo sotto forma di moltiplicazione.

Es)

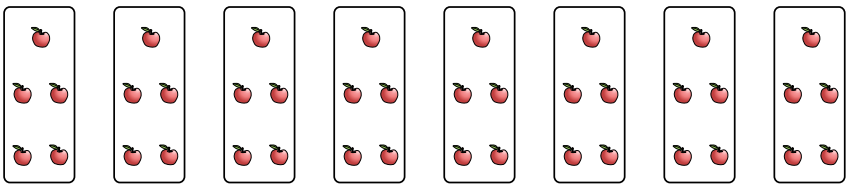

1)

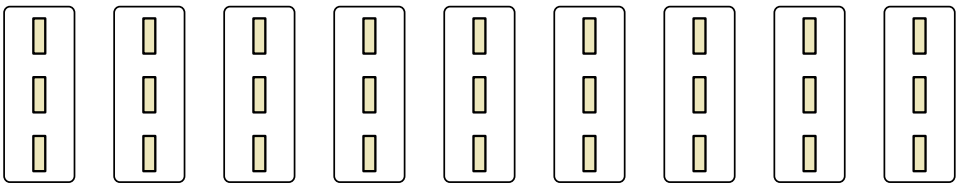

2)

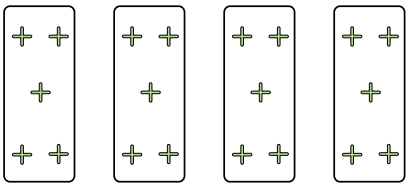

3)

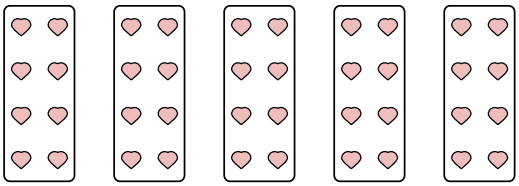

4)

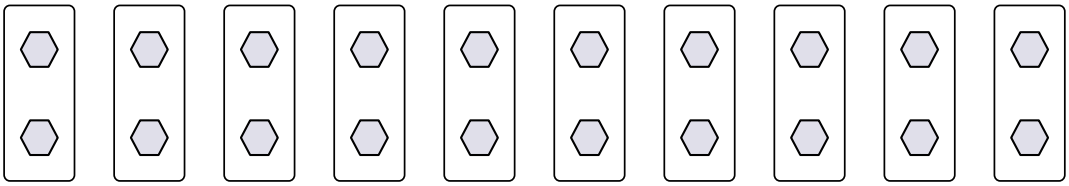

5)

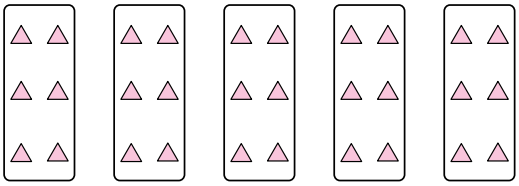

6)

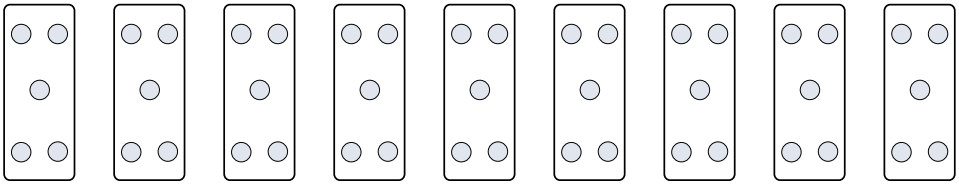

7)

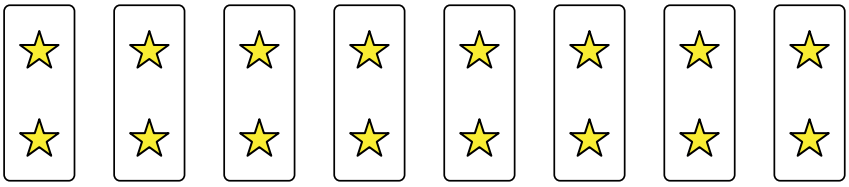

8)

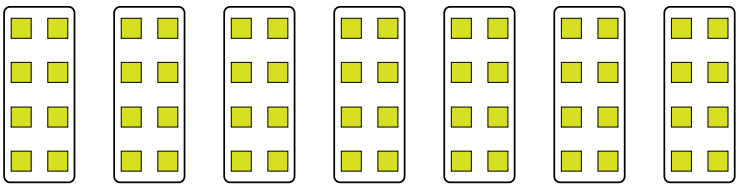

Risposte

Es. 8×5=40

1. 9×3=27

2. 4×5=20

3. 5×8=40

4. 10×2=20

5. 5×6=30

6. 9×5=45

7. 8×2=16

8. 7×8=56

1-8	88	75	63	50	38	25	13	0

Riscrivi i problemi con le moltiplicazioni Nome:

Determina come scriveresti ogni gruppo sotto forma di moltiplicazione.

Es)

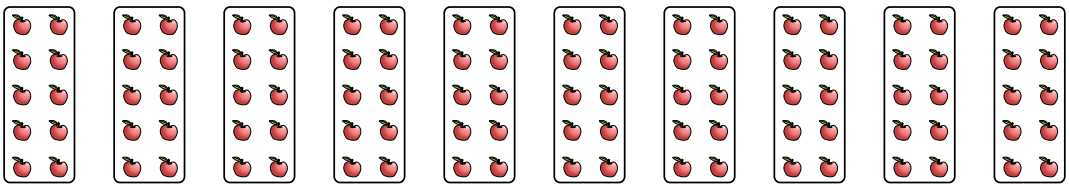

1)

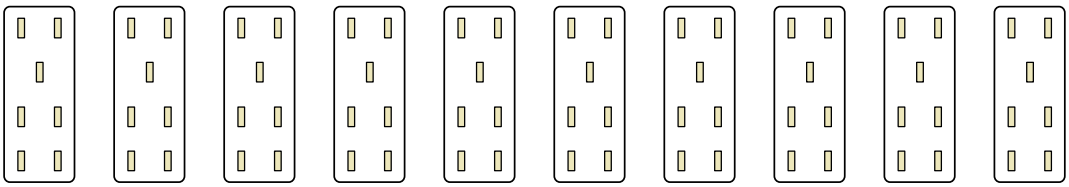

2)

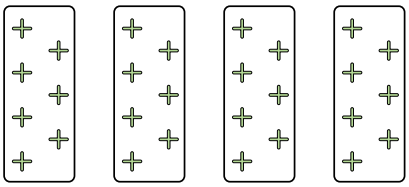

3)

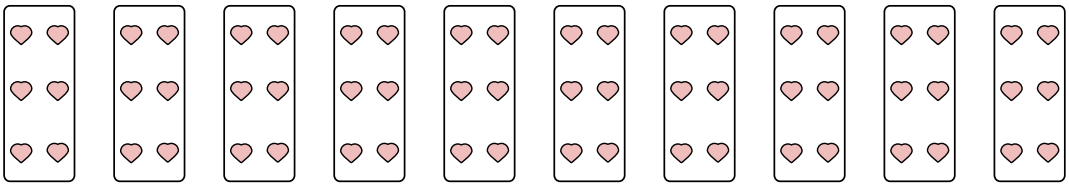

4)

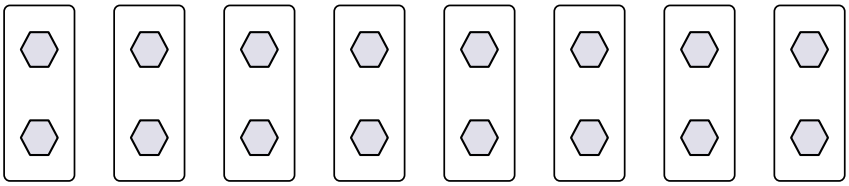

5)

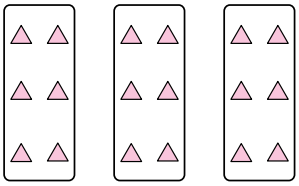

6)

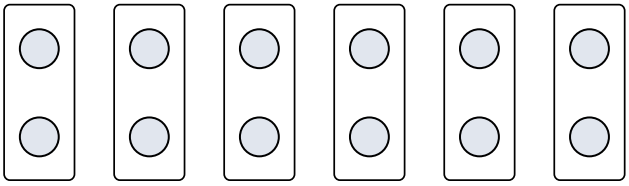

7)

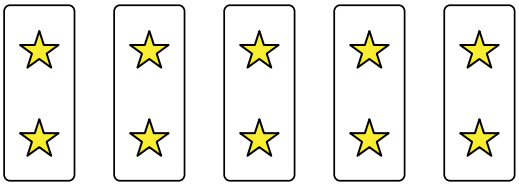

8)

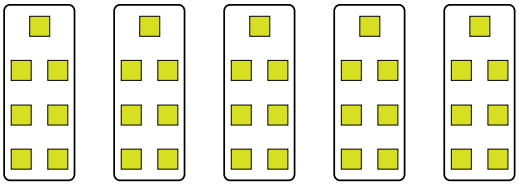

Risposte

Es. 10×10=100

1. _____

2. _____

3. _____

4. _____

5. _____

6. _____

7. _____

8. _____

1-8	88	75	63	50	38	25	13	0

Riscrivi i problemi con le moltiplicazioni Nome: **Soluzioni**

Determina come scriveresti ogni gruppo sotto forma di moltiplicazione.

Es)

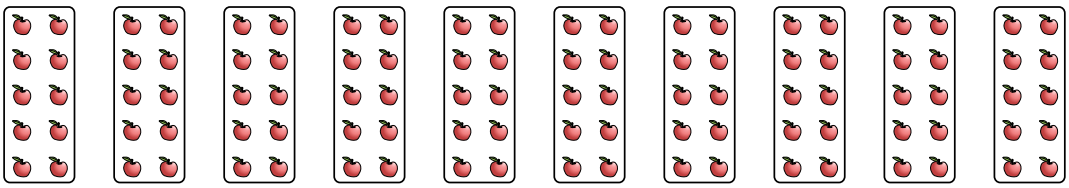

1)

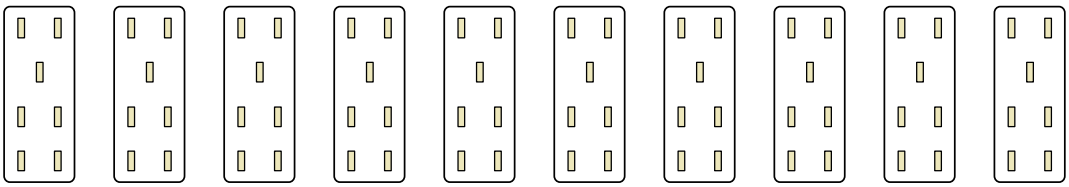

2)

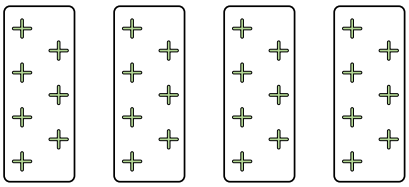

3)

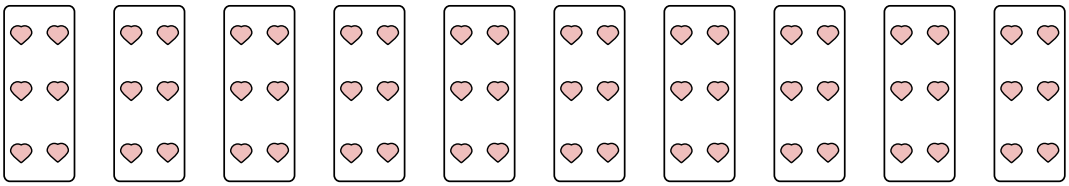

4)

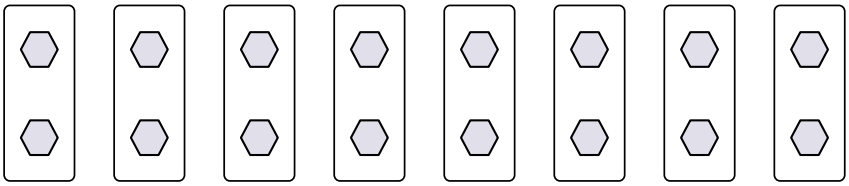

5)

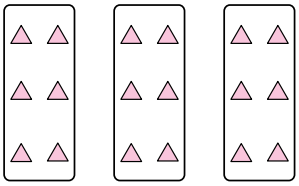

6)

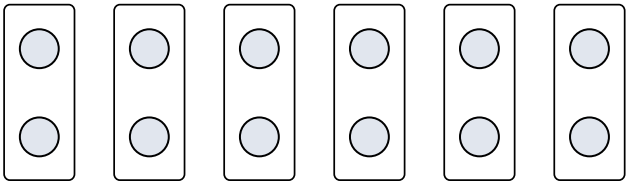

7)

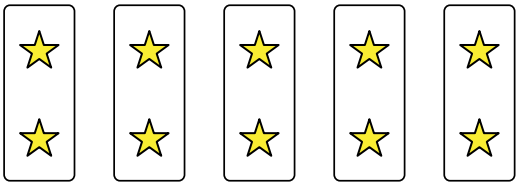

8)

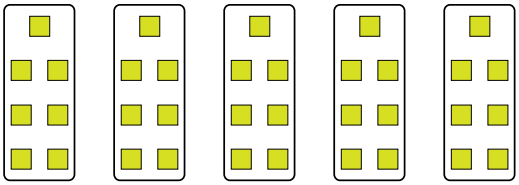

Risposte

Es. 10×10=100

1. 10×7=70
2. 4×7=28
3. 10×6=60
4. 8×2=16
5. 3×6=18
6. 6×2=12
7. 5×2=10
8. 5×7=35

1-8	88	75	63	50	38	25	13	0

Riscrivi i problemi con le moltiplicazioni Nome:

Determina come scriveresti ogni gruppo sotto forma di moltiplicazione.

Es)

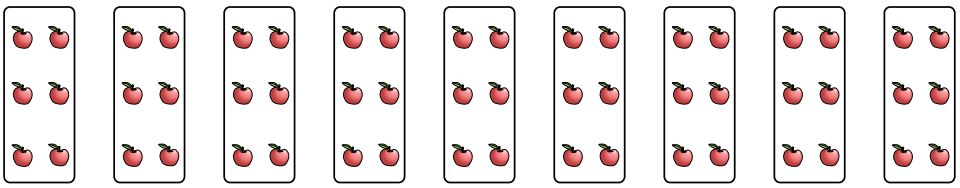

1)

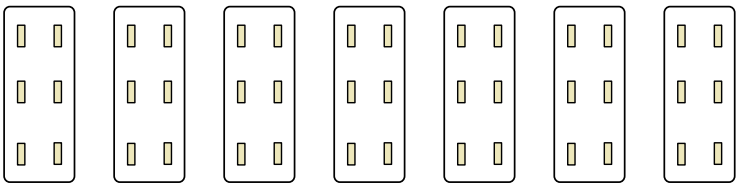

2)

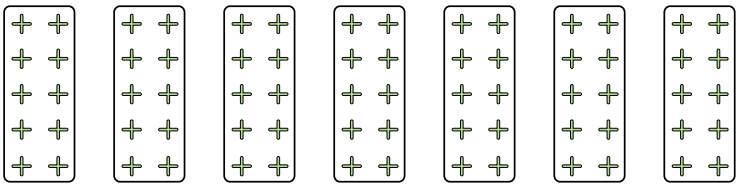

3)

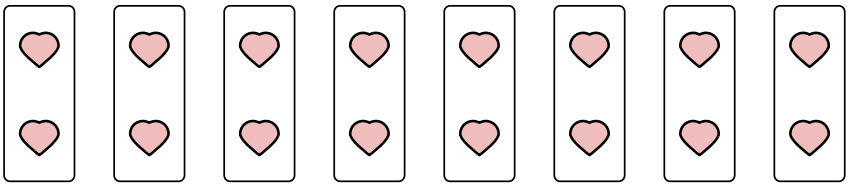

4)

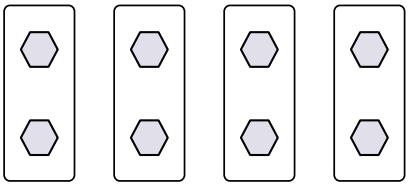

5)

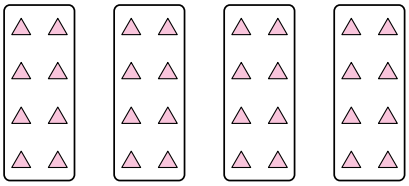

6)

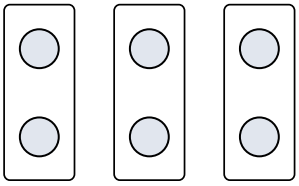

7)

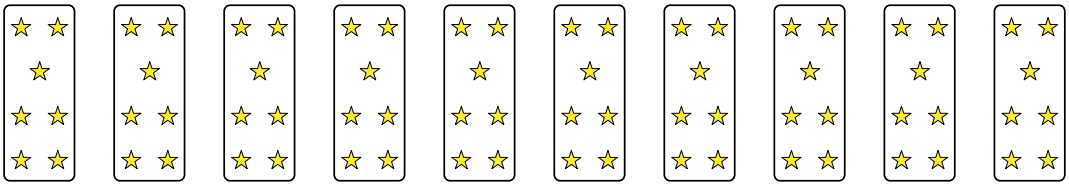

8)

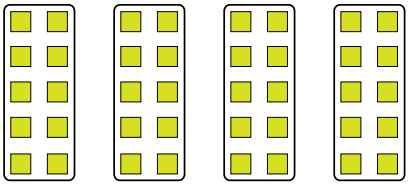

Risposte

Es. 9×6=54

1. _____

2. _____

3. _____

4. _____

5. _____

6. _____

7. _____

8. _____

1-8	88	75	63	50	38	25	13	0

Riscrivi i problemi con le moltiplicazioni

Nome: **Soluzioni**

Determina come scriveresti ogni gruppo sotto forma di moltiplicazione.

Es)

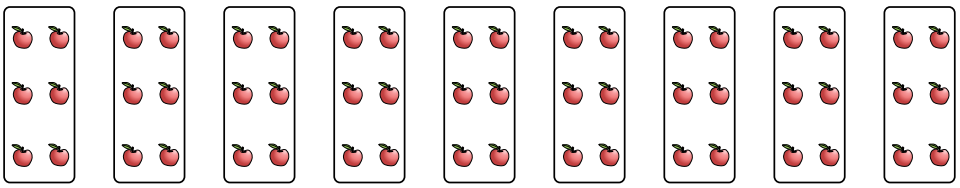

1)

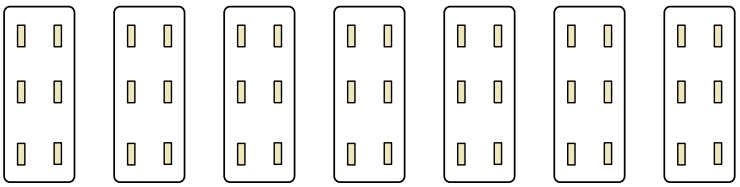

2)

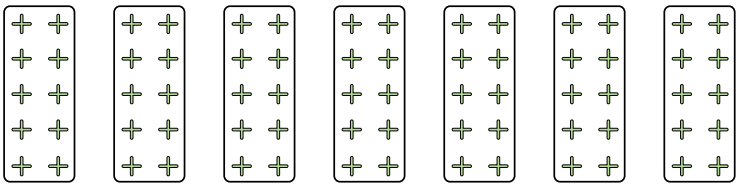

3)

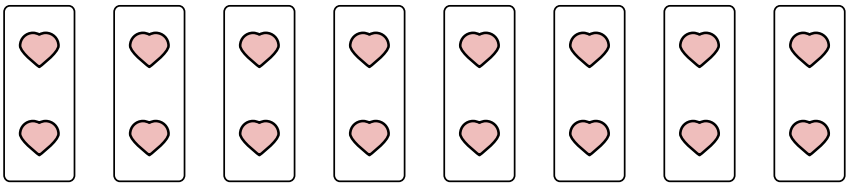

4)

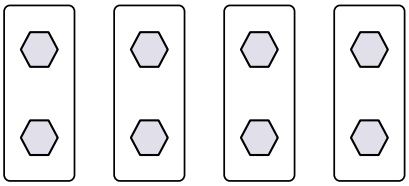

5)

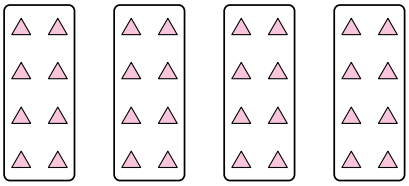

6)

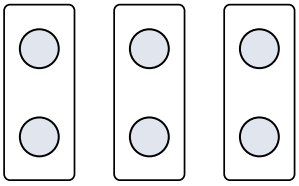

7)

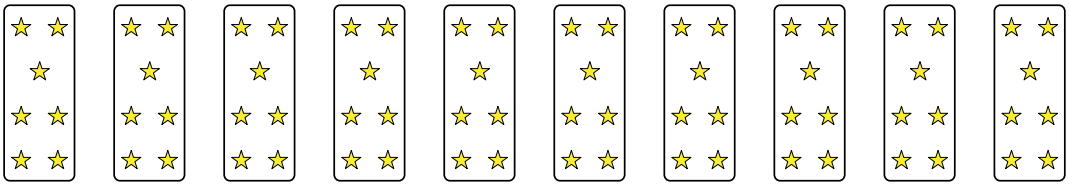

8)

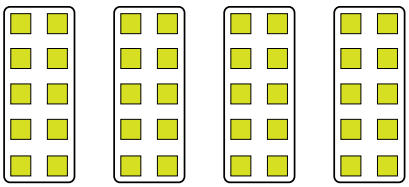

Risposte

Es. 9×6=54

1. 7×6=42

2. 7×10=70

3. 8×2=16

4. 4×2=8

5. 4×8=32

6. 3×2=6

7. 10×7=70

8. 4×10=40

1-8	88	75	63	50	38	25	13	0

Riscrivi i problemi con le moltiplicazioni Nome:

Determina come scriveresti ogni gruppo sotto forma di moltiplicazione.

Es)

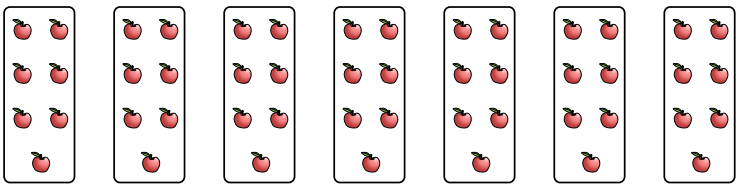

1)

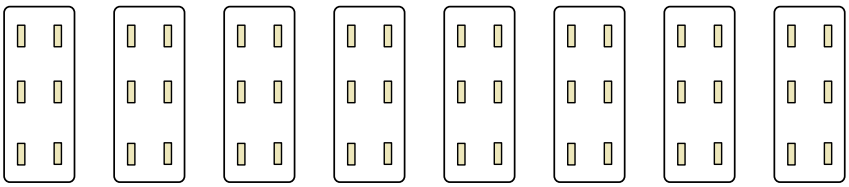

2)

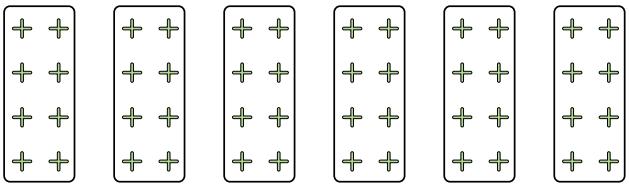

3)

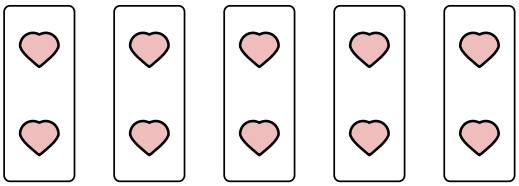

4)

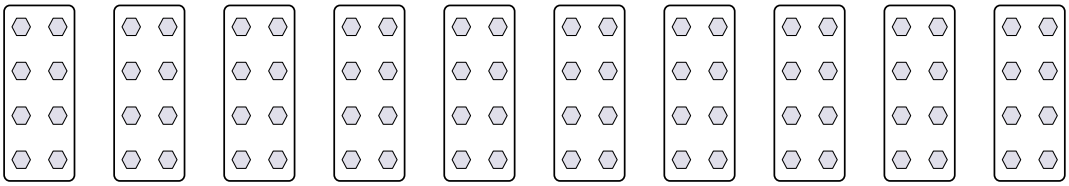

5)

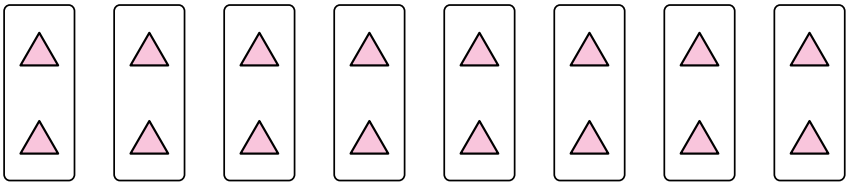

6)

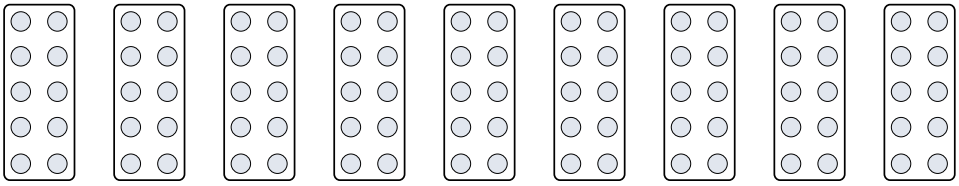

7)

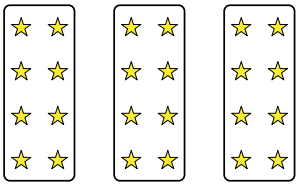

8)

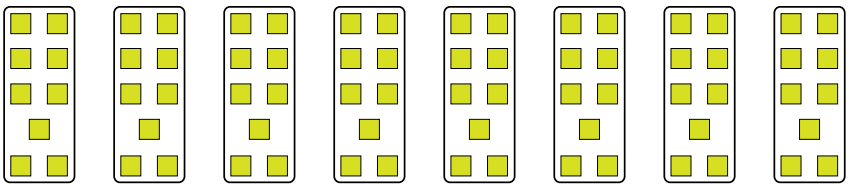

Risposte

Es. 7×7=49

1. _____

2. _____

3. _____

4. _____

5. _____

6. _____

7. _____

8. _____

1-8	88	75	63	50	38	25	13	0

Riscrivi i problemi con le moltiplicazioni Nome: **Soluzioni**

Determina come scriveresti ogni gruppo sotto forma di moltiplicazione.

Es)

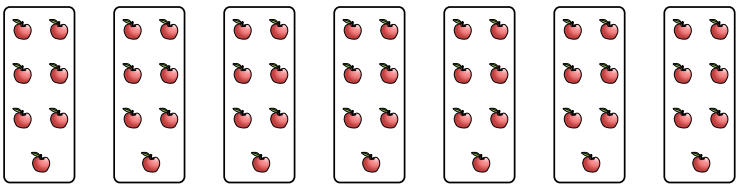

1)

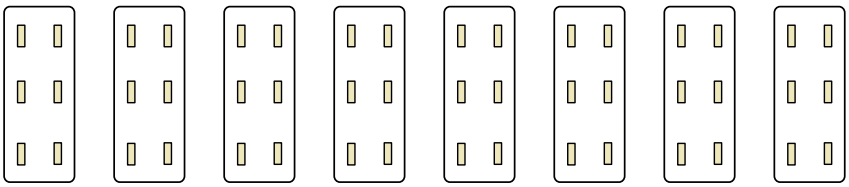

2)

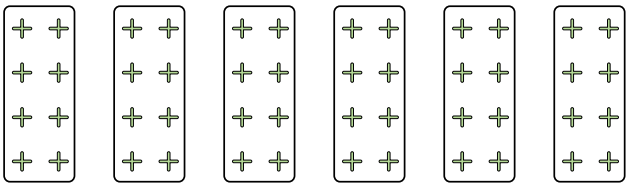

3)

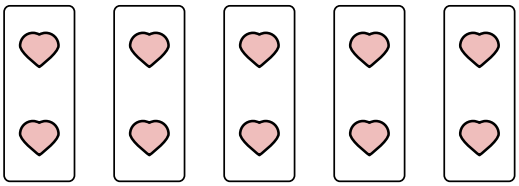

4)

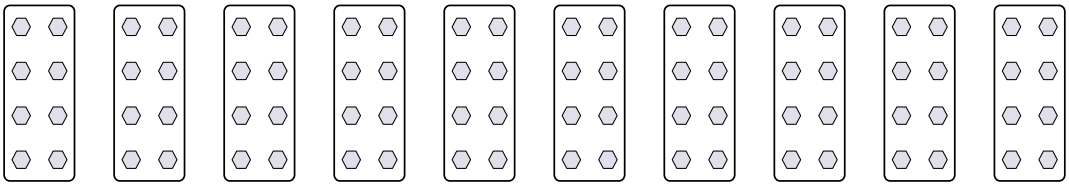

5)

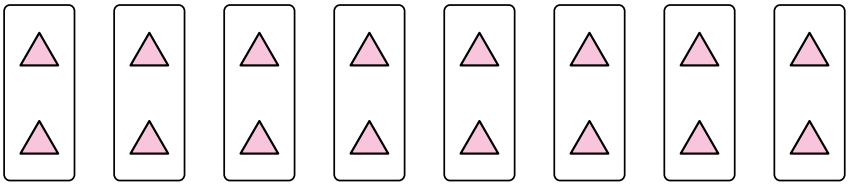

6)

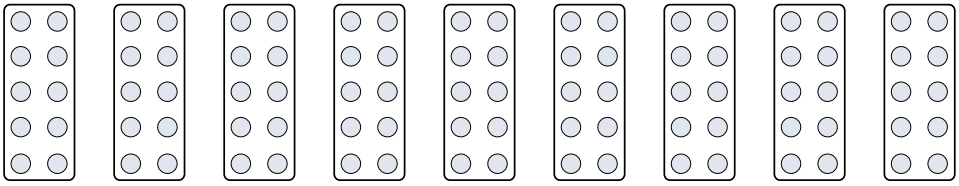

7)

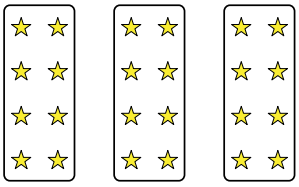

8)

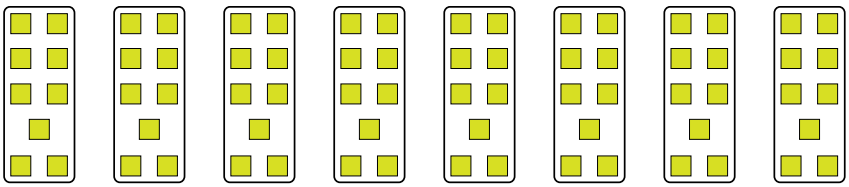

Risposte

Es. 7×7=49

1. 8×6=48

2. 6×8=48

3. 5×2=10

4. 10×8=80

5. 8×2=16

6. 9×10=90

7. 3×8=24

8. 8×9=72

1-8	88	75	63	50	38	25	13	0

Riscrivi i problemi con le moltiplicazioni Nome:

Determina come scriveresti ogni gruppo sotto forma di moltiplicazione.

Es)

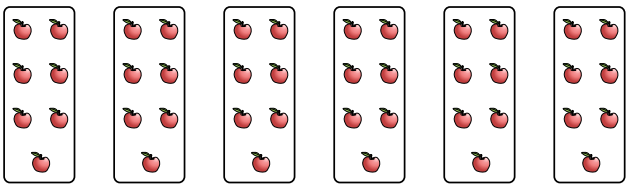

1)

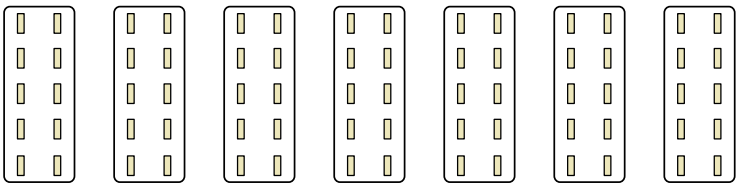

2)

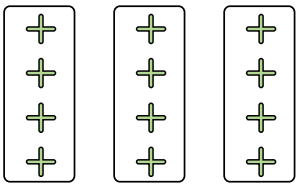

3)

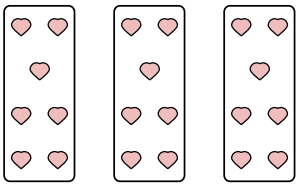

4)

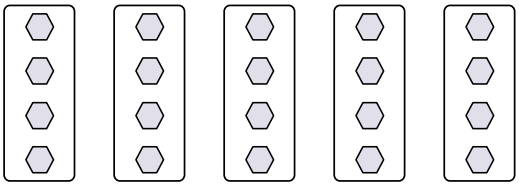

5)

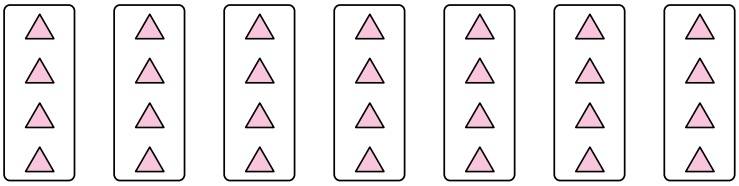

6)

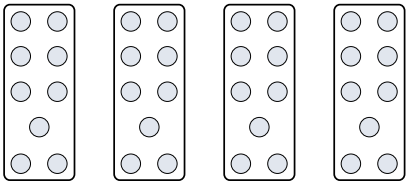

7)

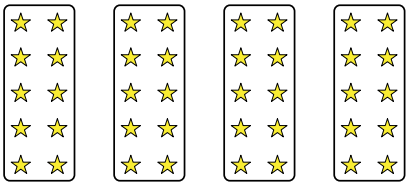

8)

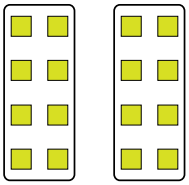

Risposte

Es. 6×7=42

1. _____

2. _____

3. _____

4. _____

5. _____

6. _____

7. _____

8. _____

1-8	88	75	63	50	38	25	13	0

Riscrivi i problemi con le moltiplicazioni Nome: **Soluzioni**

Determina come scriveresti ogni gruppo sotto forma di moltiplicazione.

Es)

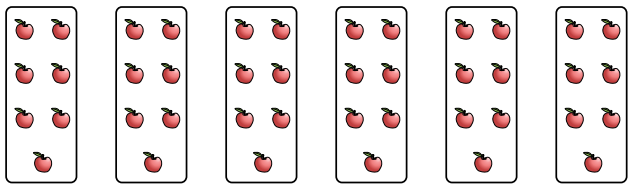

1)

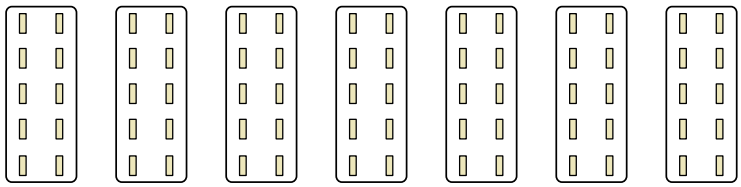

2)

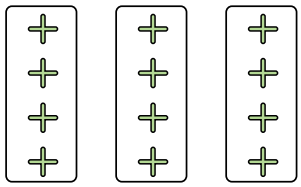

3)

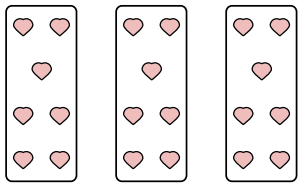

4)

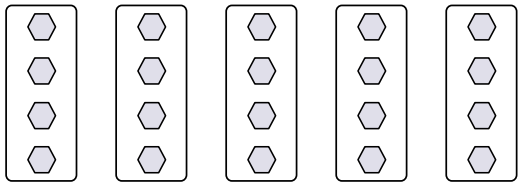

5)

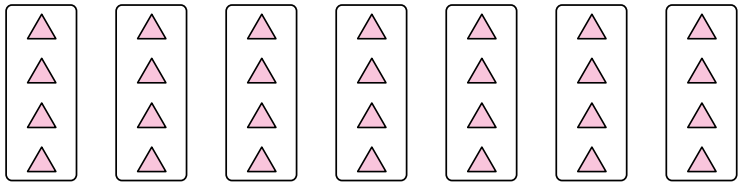

6)

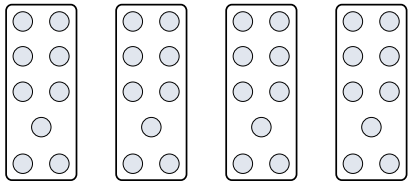

7)

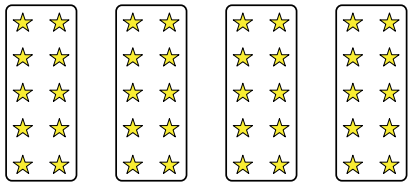

8)

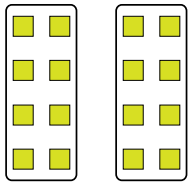

Risposte

Es. 6×7=42

1. 7×10=70
2. 3×4=12
3. 3×7=21
4. 5×4=20
5. 7×4=28
6. 4×9=36
7. 4×10=40
8. 2×8=16

1-8	88	75	63	50	38	25	13	0

Riscrivi i problemi con le moltiplicazioni Nome:

Determina come scriveresti ogni gruppo sotto forma di moltiplicazione.

Es)

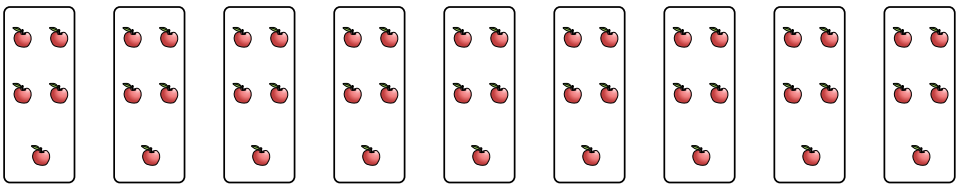

1)

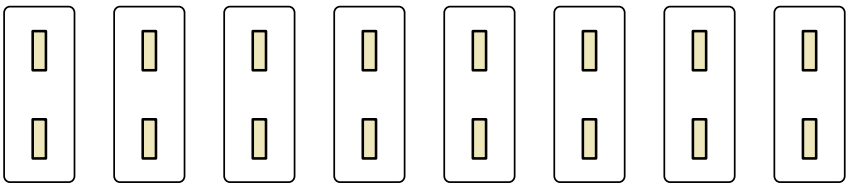

2)

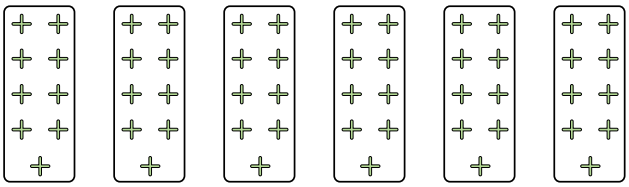

3)

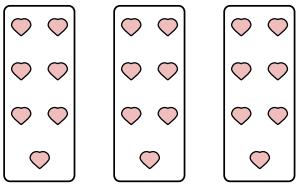

4)

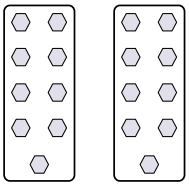

5)

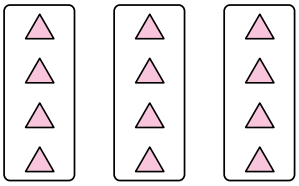

6)

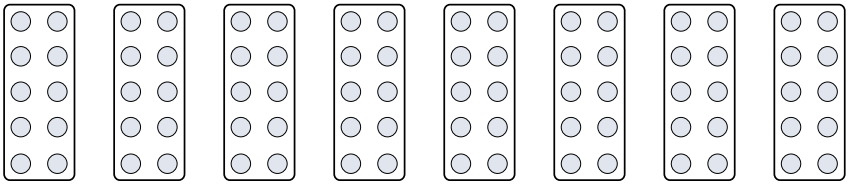

7)

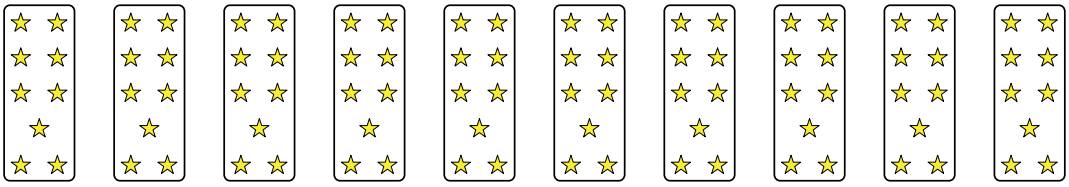

8)

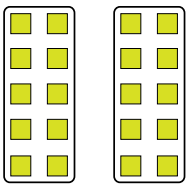

Risposte

Es. 9×5=45

1. _____

2. _____

3. _____

4. _____

5. _____

6. _____

7. _____

8. _____

1-8	88	75	63	50	38	25	13	0

Riscrivi i problemi con le moltiplicazioni Nome: **Soluzioni**

Determina come scriveresti ogni gruppo sotto forma di moltiplicazione.

Es)

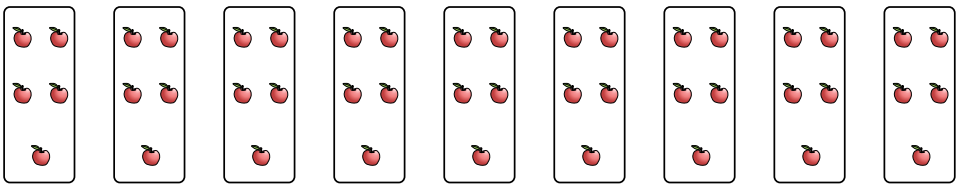

1)

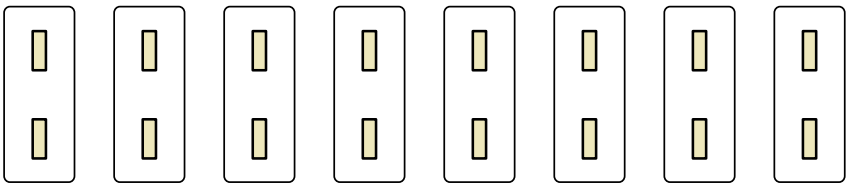

2)

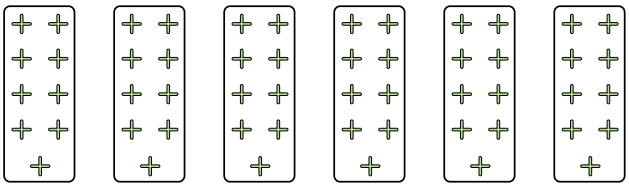

3)

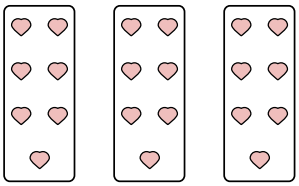

4)

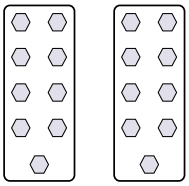

5)

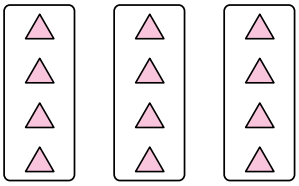

6)

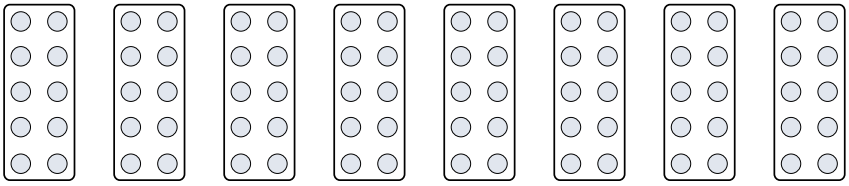

7)

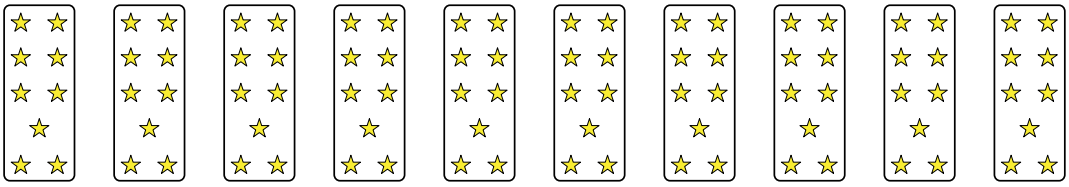

8)

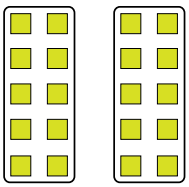

Risposte

Es. 9×5=45

1. 8×2=16
2. 6×9=54
3. 3×7=21
4. 2×9=18
5. 3×4=12
6. 8×10=80
7. 10×9=90
8. 2×10=20

1-8	88	75	63	50	38	25	13	0

Riscrivi i problemi con le moltiplicazioni Nome:

Determina come scriveresti ogni gruppo sotto forma di moltiplicazione.

Es)

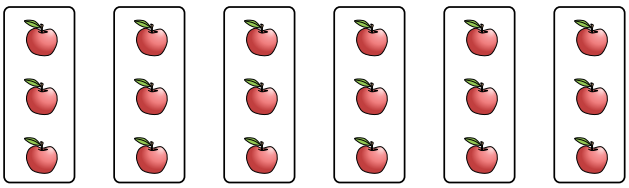

1)

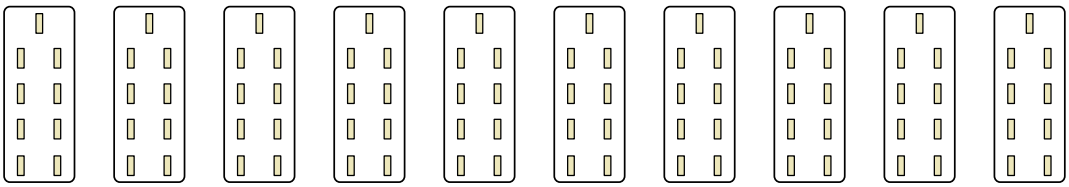

2)

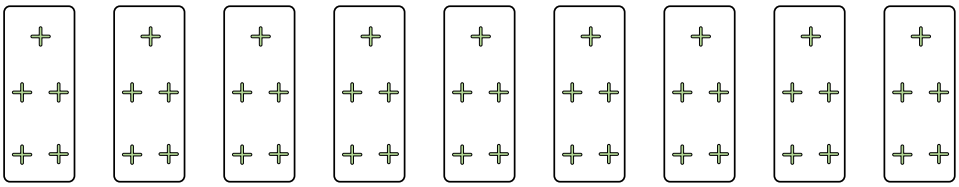

3)

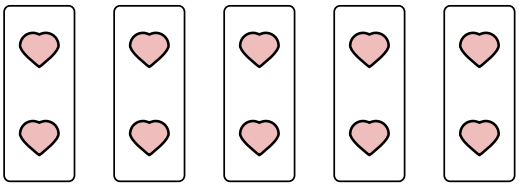

4)

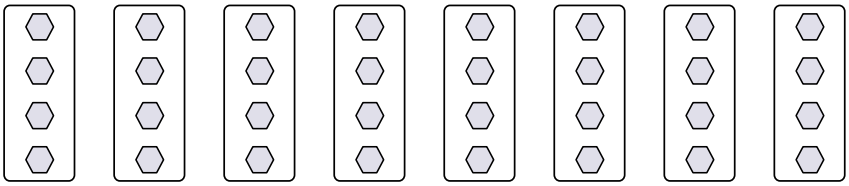

5)

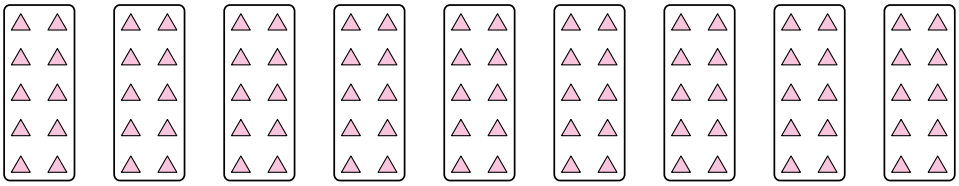

6)

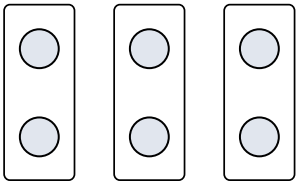

7)

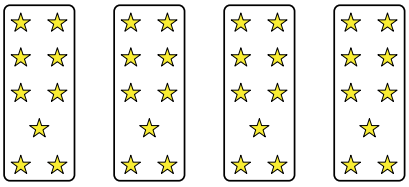

8)

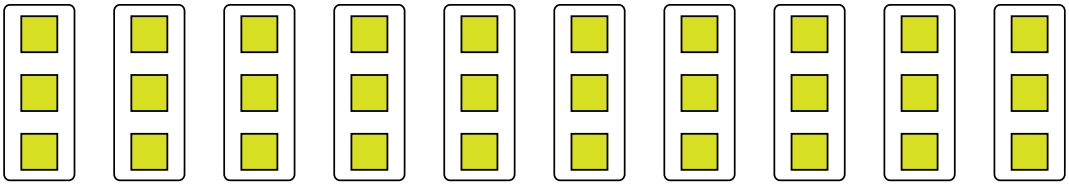

Risposte

Es. 6×3=18

1. _____

2. _____

3. _____

4. _____

5. _____

6. _____

7. _____

8. _____

1-8	88	75	63	50	38	25	13	0

Riscrivi i problemi con le moltiplicazioni Nome: **Soluzioni**

Determina come scriveresti ogni gruppo sotto forma di moltiplicazione.

Es)

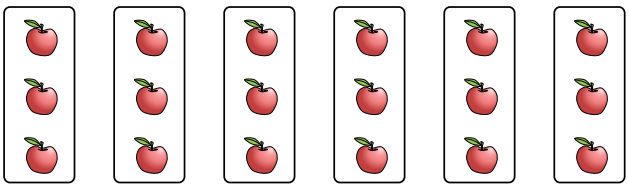

1)

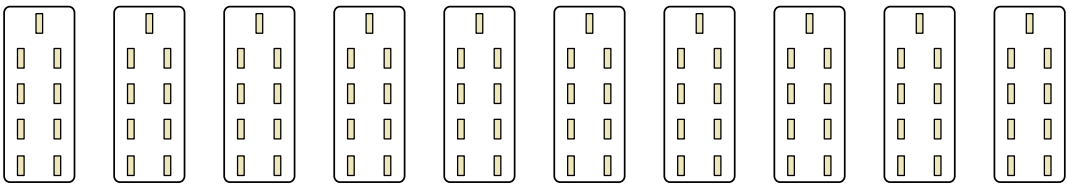

2)

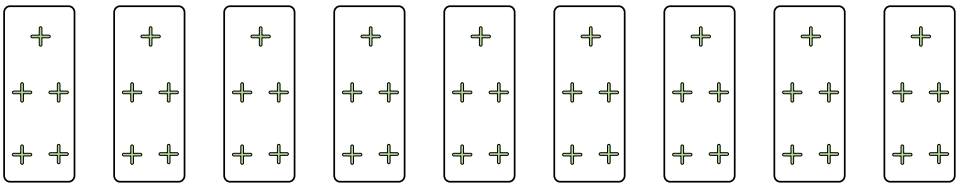

3)

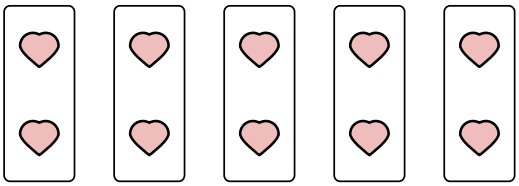

4)

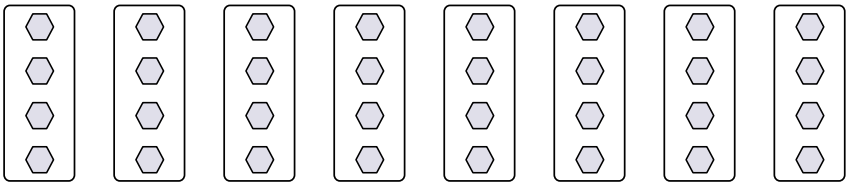

5)

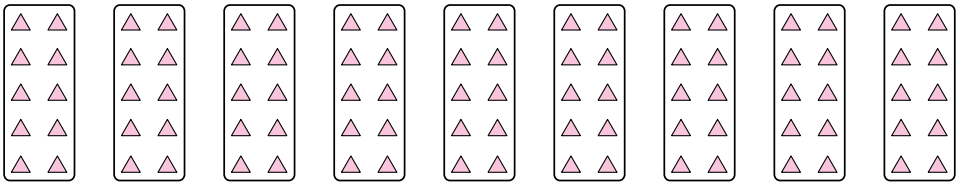

6)

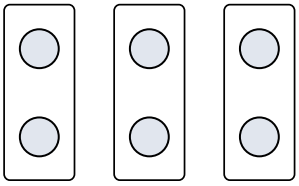

7)

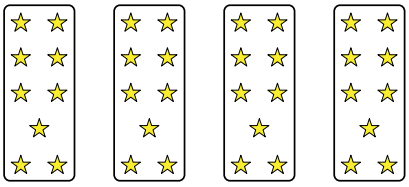

8)

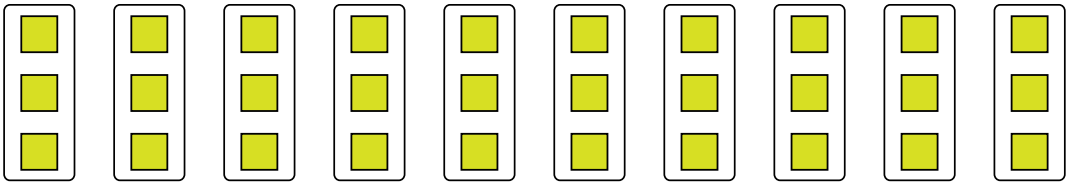

Risposte

Es. 6×3=18

1. 10×9=90

2. 9×5=45

3. 5×2=10

4. 8×4=32

5. 9×10=90

6. 3×2=6

7. 4×9=36

8. 10×3=30

1-8	88	75	63	50	38	25	13	0