Identifica i triangoli rettangoli

Nome:

Determina se i triangoli mostrati sono rettangoli oppure no.

1)

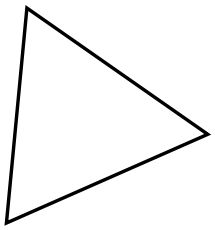

2)

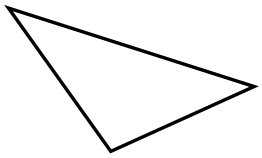

3)

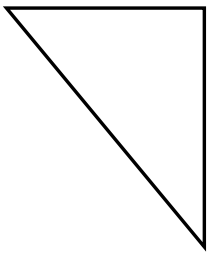

4)

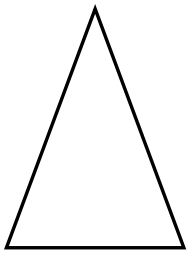

5)

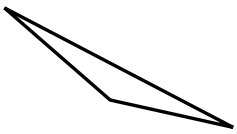

6)

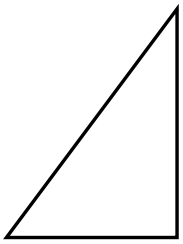

7)

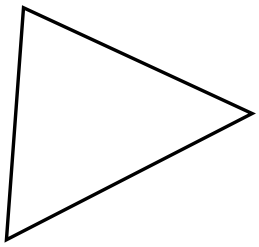

8)

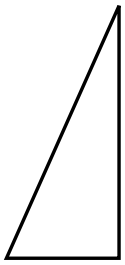

9)

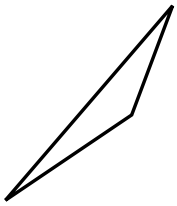

10)

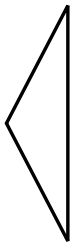

11)

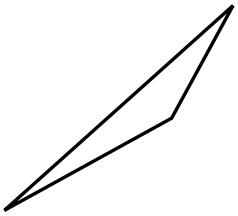

12)

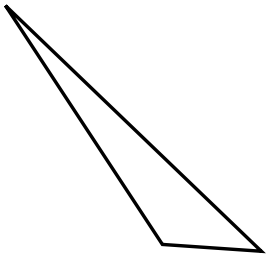

13)

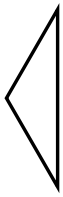

14)

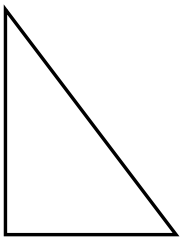

15)

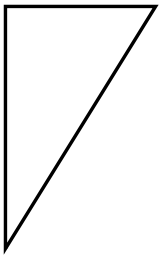

Risposte

1. _____
2. _____
3. _____
4. _____
5. _____
6. _____
7. _____
8. _____
9. _____
10. _____
11. _____
12. _____
13. _____
14. _____
15. _____

1-10	93	87	80	73	67	60	53	47	40	33
11-15	27	20	13	7	0					

Identifica i triangoli rettangoli

Nome: **Soluzioni**

Determina se i triangoli mostrati sono rettangoli oppure no.

1)

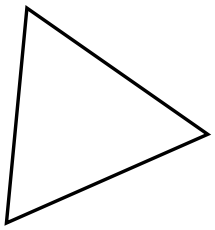

2)

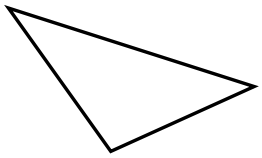

3)

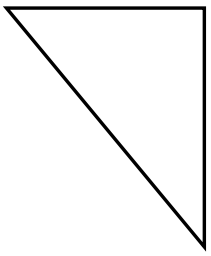

4)

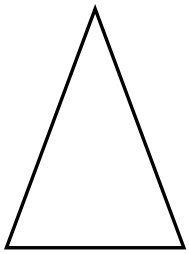

5)

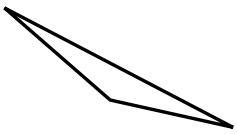

6)

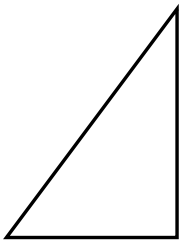

7)

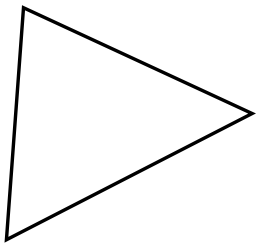

8)

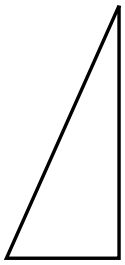

9)

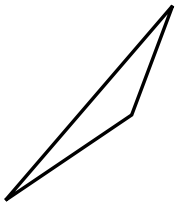

10)

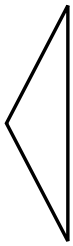

11)

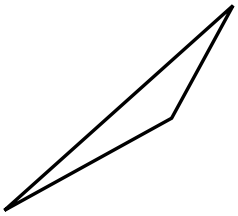

12)

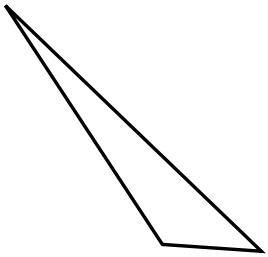

13)

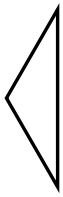

14)

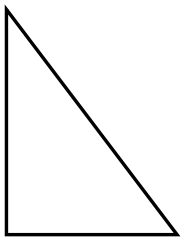

15)

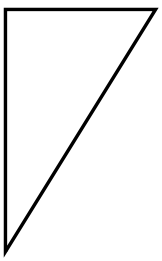

Risposte

1. no
2. no
3. si
4. no
5. no
6. si
7. no
8. si
9. no
10. no
11. no
12. no
13. no
14. si
15. si

1-10	93	87	80	73	67	60	53	47	40	33
11-15	27	20	13	7	0					