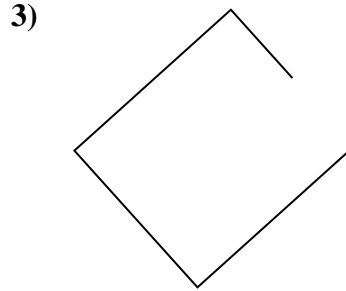
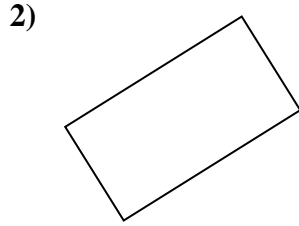
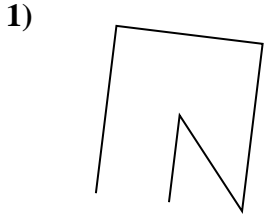


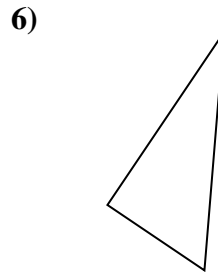
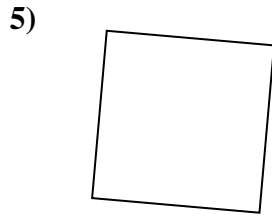



Determina se le figure rappresentate sono 'Triangolo', 'Quadrato', 'Rettangolo', 'Esagono' o 'Altro'.

Risposte



1. _____



2. _____

3. _____

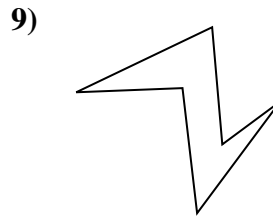
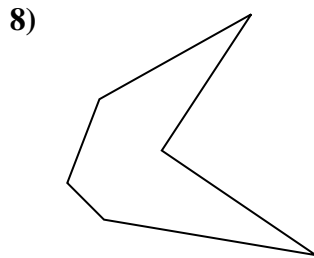
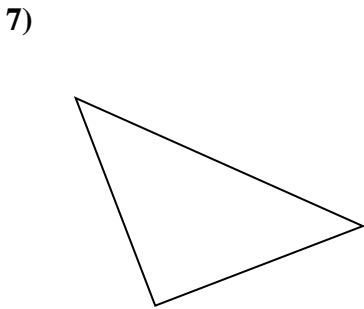
4. _____

5. _____

6. _____

7. _____

8. _____

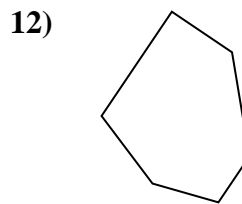
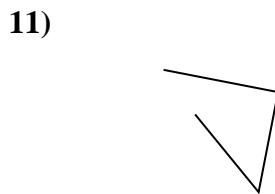
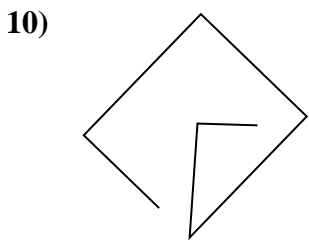


9. _____

10. _____

11. _____

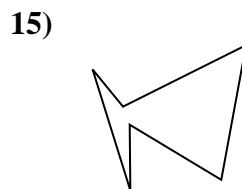
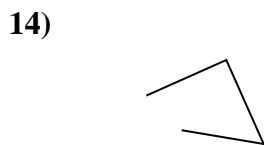

12. _____



13. _____

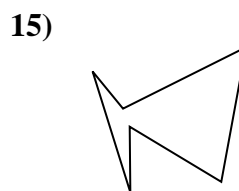
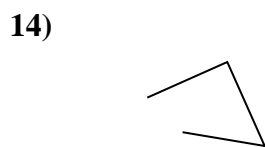

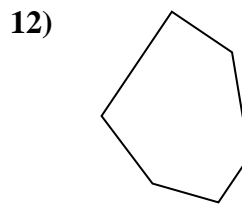
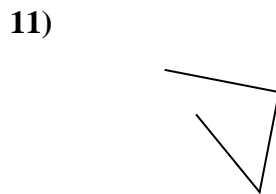
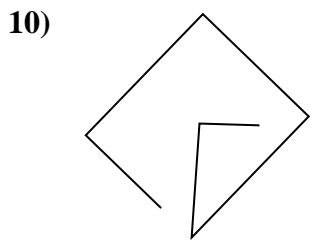
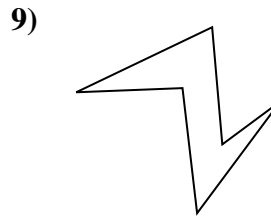
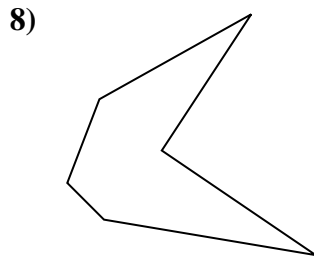
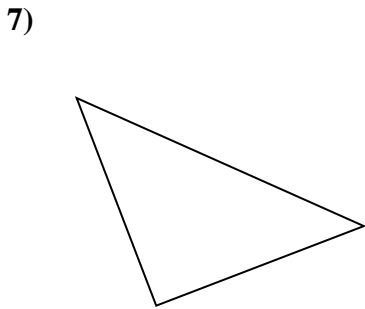
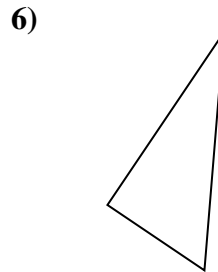
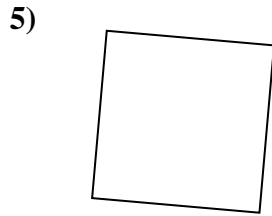

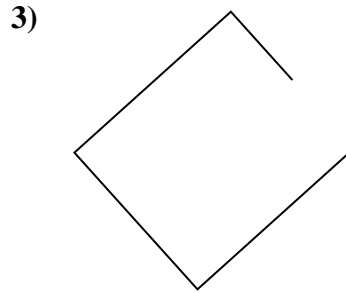
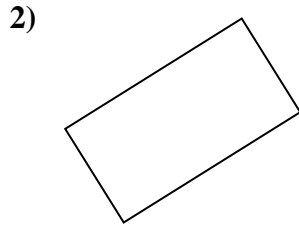
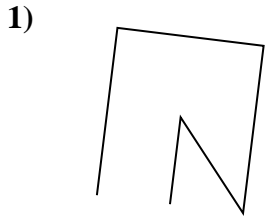
14. _____

15. _____





Determina se le figure rappresentate sono 'Triangolo', 'Quadrato', 'Rettangolo', 'Esagono' o 'Altro'.



Risposte

1. Altro

2. rectangle

3. Altro

4. rectangle

5. square

6. triangle

7. triangle

8. Esagono

9. Esagono

10. Altro

11. Altro

12. Esagono

13. rectangle

14. Altro

15. Esagono