Identifica le forme irregolari

Nome:

Identifica il tipo di forma rappresentata.

1)

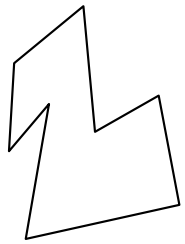

2)

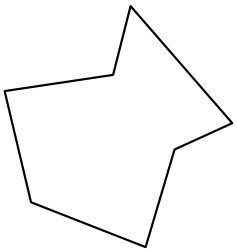

3)

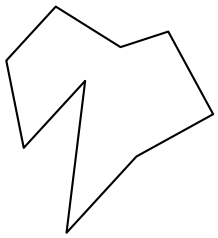

4)

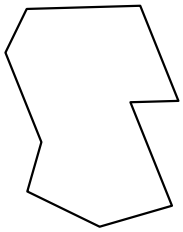

5)

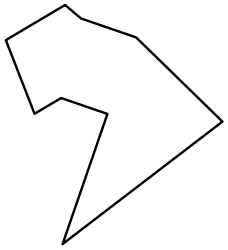

6)

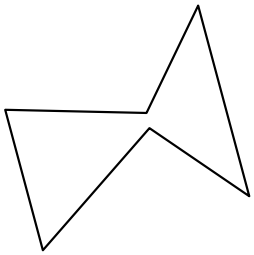

7)

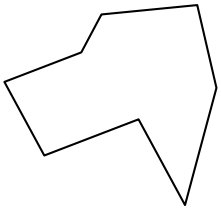

8)

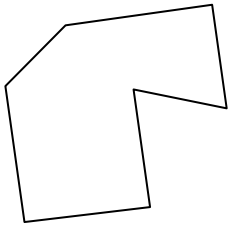

9)

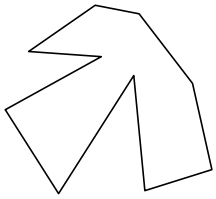

10)

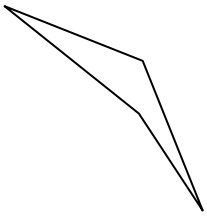

11)

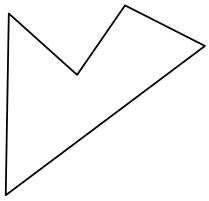

12)

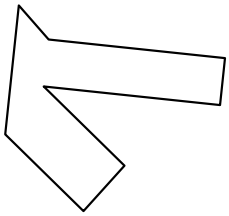

13)

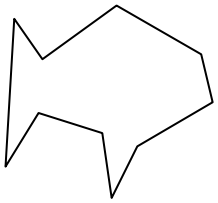

14)

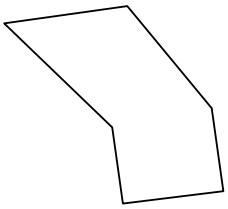

15)

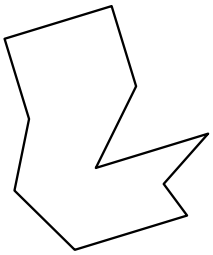

16)

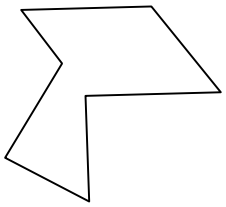

17)

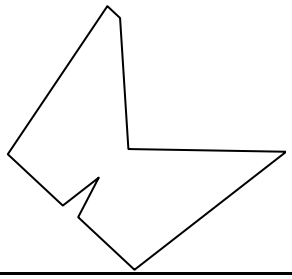

18)

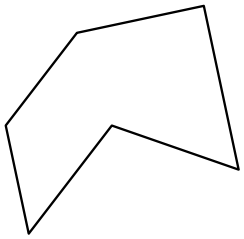

Risposte

1. _____
2. _____
3. _____
4. _____
5. _____
6. _____
7. _____
8. _____
9. _____
10. _____
11. _____
12. _____
13. _____
14. _____
15. _____
16. _____
17. _____
18. _____
19. _____
20. _____
21.

1-10	93	87	80	73	67	60	53	47	40	33
11-15	27	20	13	7	0					

Identifica le forme irregolari

Nome: **Soluzioni**

Identifica il tipo di forma rappresentata.

1)

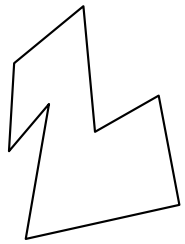

2)

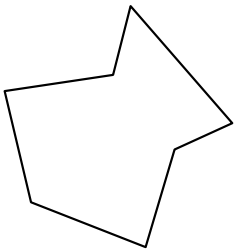

3)

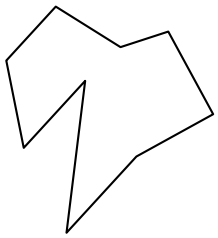

4)

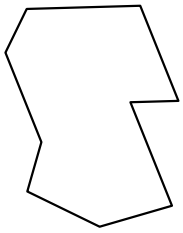

5)

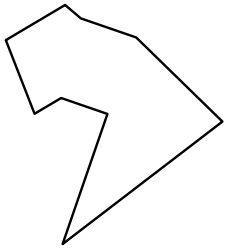

6)

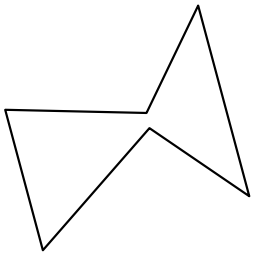

7)

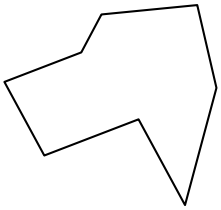

8)

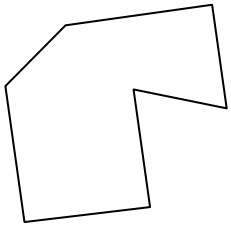

9)

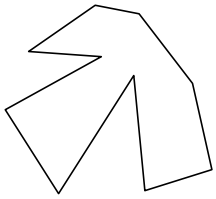

10)

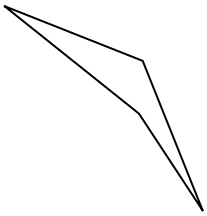

11)

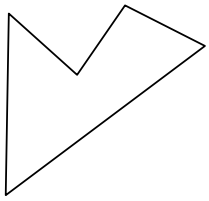

12)

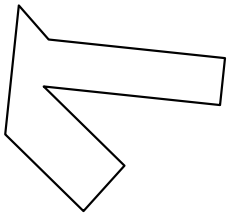

13)

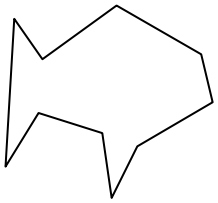

14)

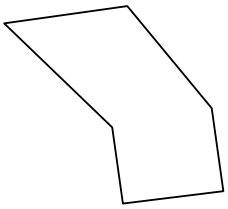

15)

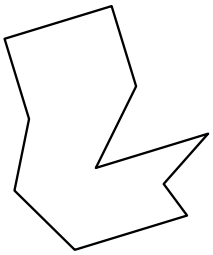

16)

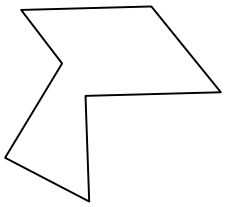

17)

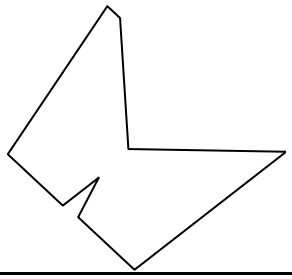

18)

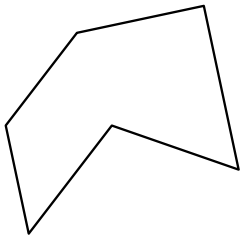

Risposte

1. Ottagono
2. Ettagono
3. Ennagono
4. Ennagono
5. Ennagono
6. Esagono
7. Ottagono
8. Ettagono
9. Decagono
10. Quadrilatero
11. Pentagono
12. Ottagono
13. Decagono
14. Esagono
15. Decagono
16. Ettagono
17. Ennagono
18. Esagono
19. Ettagono
20. Esagono
21. Quadrilatero

1-10	93	87	80	73	67	60	53	47	40	33
11-15	27	20	13	7	0					