Sottrazione con gli zeri

Nome:

Usa la sottrazione per risolvere i seguenti problemi.

1) 80.002
- 43.686

2) 50.001
- 40.152

3) 80.003
- 26.807

4) 50.004
- 13.174

5) 80.006
- 11.177

6) 50.009
- 21.388

7) 60.005
- 31.066

8) 30.009
- 8.316

9) 40.005
- 5.387

10) 10.002
- 3.968

11) 50.005
- 21.273

12) 90.008
- 64.349

13) 70.001
- 10.539

14) 40.002
- 24.150

15) 90.009
- 6.149

16) 90.009
- 25.981

17) 10.007
- 6.110

18) 90.006
- 24.941

19) 90.006
- 13.233

20) 90.002
- 37.555

Risposte

1. _____
2. _____
3. _____
4. _____
5. _____
6. _____
7. _____
8. _____
9. _____
10. _____
11. _____
12. _____
13. _____
14. _____
15. _____
16. _____
17. _____
18. _____
19. _____
20. _____

1-10	95	90	85	80	75	70	65	60	55	50
11-20	45	40	35	30	25	20	15	10	5	0

Sottrazione con gli zeri

Nome: **Soluzioni**

Usa la sottrazione per risolvere i seguenti problemi.

1) 80.002 - 43.686 = 36.316

2) 50.001 - 40.152 = 9.849

3) 80.003 - 26.807 = 53.196

4) 50.004 - 13.174 = 36.830

5) 80.006 - 11.177 = 68.829

6) 50.009 - 21.388 = 28.621

7) 60.005 - 31.066 = 28.939

8) 30.009 - 8.316 = 21.693

9) 40.005 - 5.387 = 34.618

10) 10.002 - 3.968 = 6.034

11) 50.005 - 21.273 = 28.732

12) 90.008 - 64.349 = 25.659

13) 70.001 - 10.539 = 59.462

14) 40.002 - 24.150 = 15.852

15) 90.009 - 6.149 = 83.860

16) 90.009 - 25.981 = 64.028

17) 10.007 - 6.110 = 3.897

18) 90.006 - 24.941 = 65.065

19) 90.006 - 13.233 = 76.773

20) 90.002 - 37.555 = 52.447

Risposte

1. **36.316**
2. **9.849**
3. **53.196**
4. **36.830**
5. **68.829**
6. **28.621**
7. **28.939**
8. **21.693**
9. **34.618**
10. **6.034**
11. **28.732**
12. **25.659**
13. **59.462**
14. **15.852**
15. **83.860**
16. **64.028**
17. **3.897**
18. **65.065**
19. **76.773**
20. **52.447**

1-10	95	90	85	80	75	70	65	60	55	50
11-20	45	40	35	30	25	20	15	10	5	0

Sottrazione con gli zeri

Nome:

Usa la sottrazione per risolvere i seguenti problemi.

68.829	6.034	36.830	21.693
53.196	28.939	34.618	25.659
28.732	28.621	36.316	9.849

1) 80.002
- 43.686

2) 50.001
- 40.152

3) 80.003
- 26.807

4) 50.004
- 13.174

5) 80.006
- 11.177

6) 50.009
- 21.388

7) 60.005
- 31.066

8) 30.009
- 8.316

9) 40.005
- 5.387

10) 10.002
- 3.968

11) 50.005
- 21.273

12) 90.008
- 64.349

Risposte

1. _____
2. _____
3. _____
4. _____
5. _____
6. _____
7. _____
8. _____
9. _____
10. _____
11. _____
12. _____

1-10	92	83	75	67	58	50	42	33	25	17
11-12	8	0								

Sottrazione con gli zeri

Nome:

Usa la sottrazione per risolvere i seguenti problemi.

1) 90.004
- 19.510

2) 30.004
- 25.855

3) 10.007
- 4.878

4) 20.008
- 660

5) 60.001
- 26.783

6) 30.003
- 6.087

7) 10.001
- 1.809

8) 70.001
- 56.528

9) 60.002
- 55.845

10) 30.001
- 11.979

11) 70.001
- 8.448

12) 20.006
- 3.555

13) 20.006
- 13.030

14) 10.001
- 5.128

15) 50.001
- 43.996

16) 30.006
- 935

17) 70.007
- 62.249

18) 60.006
- 48.081

19) 90.006
- 1.216

20) 30.006
- 253

Risposte

1. _____
2. _____
3. _____
4. _____
5. _____
6. _____
7. _____
8. _____
9. _____
10. _____
11. _____
12. _____
13. _____
14. _____
15. _____
16. _____
17. _____
18. _____
19. _____
20. _____

1-10	95	90	85	80	75	70	65	60	55	50
11-20	45	40	35	30	25	20	15	10	5	0

Sottrazione con gli zeri

Nome: **Soluzioni**

Usa la sottrazione per risolvere i seguenti problemi.

1) 90.004 - 19.510 = 70.494

2) 30.004 - 25.855 = 4.149

3) 10.007 - 4.878 = 5.129

4) 20.008 - 660 = 19.348

5) 60.001 - 26.783 = 33.218

6) 30.003 - 6.087 = 23.916

7) 10.001 - 1.809 = 8.192

8) 70.001 - 56.528 = 13.473

9) 60.002 - 55.845 = 4.157

10) 30.001 - 11.979 = 18.022

11) 70.001 - 8.448 = 61.553

12) 20.006 - 3.555 = 16.451

13) 20.006 - 13.030 = 6.976

14) 10.001 - 5.128 = 4.873

15) 50.001 - 43.996 = 6.005

16) 30.006 - 935 = 29.071

17) 70.007 - 62.249 = 7.758

18) 60.006 - 48.081 = 11.925

19) 90.006 - 1.216 = 88.790

20) 30.006 - 253 = 29.753

Risposte

1. **70.494**
2. **4.149**
3. **5.129**
4. **19.348**
5. **33.218**
6. **23.916**
7. **8.192**
8. **13.473**
9. **4.157**
10. **18.022**
11. **61.553**
12. **16.451**
13. **6.976**
14. **4.873**
15. **6.005**
16. **29.071**
17. **7.758**
18. **11.925**
19. **88.790**
20. **29.753**

1-10	95	90	85	80	75	70	65	60	55	50
11-20	45	40	35	30	25	20	15	10	5	0

Sottrazione con gli zeri

Nome:

Usa la sottrazione per risolvere i seguenti problemi.

16.451	33.218	5.129	13.473
61.553	19.348	8.192	4.149
70.494	23.916	18.022	4.157

1) 90.004 - 19.510

2) 30.004 - 25.855

3) 10.007 - 4.878

4) 20.008 - 660

5) 60.001 - 26.783

6) 30.003 - 6.087

7) 10.001 - 1.809

8) 70.001 - 56.528

9) 60.002 - 55.845

10) 30.001 - 11.979

11) 70.001 - 8.448

12) 20.006 - 3.555

Risposte

1. _____
2. _____
3. _____
4. _____
5. _____
6. _____
7. _____
8. _____
9. _____
10. _____
11. _____
12. _____

1-10	92	83	75	67	58	50	42	33	25	17
11-12	8	0								

Sottrazione con gli zeri

Nome:

Usa la sottrazione per risolvere i seguenti problemi.

1) 50.009
- 16.231

2) 20.006
- 10.365

3) 90.002
- 74.074

4) 20.007
- 14.601

5) 60.002
- 56.764

6) 80.004
- 40.974

7) 80.005
- 67.731

8) 30.009
- 2.036

9) 50.008
- 17.114

10) 50.004
- 23.972

11) 10.002
- 4.406

12) 80.005
- 75.320

13) 40.008
- 34.596

14) 90.007
- 14.811

15) 10.007
- 6.082

16) 10.006
- 5.498

17) 80.005
- 16.666

18) 70.002
- 66.514

19) 90.006
- 79.244

20) 60.005
- 13.046

Risposte

1. _____
2. _____
3. _____
4. _____
5. _____
6. _____
7. _____
8. _____
9. _____
10. _____
11. _____
12. _____
13. _____
14. _____
15. _____
16. _____
17. _____
18. _____
19. _____
20. _____

1-10	95	90	85	80	75	70	65	60	55	50
11-20	45	40	35	30	25	20	15	10	5	0

Sottrazione con gli zeri

Nome: **Soluzioni**

Usa la sottrazione per risolvere i seguenti problemi.

1) 50.009 - 16.231 = 33.778

2) 20.006 - 10.365 = 9.641

3) 90.002 - 74.074 = 15.928

4) 20.007 - 14.601 = 5.406

5) 60.002 - 56.764 = 3.238

6) 80.004 - 40.974 = 39.030

7) 80.005 - 67.731 = 12.274

8) 30.009 - 2.036 = 27.973

9) 50.008 - 17.114 = 32.894

10) 50.004 - 23.972 = 26.032

11) 10.002 - 4.406 = 5.596

12) 80.005 - 75.320 = 4.685

13) 40.008 - 34.596 = 5.412

14) 90.007 - 14.811 = 75.196

15) 10.007 - 6.082 = 3.925

16) 10.006 - 5.498 = 4.508

17) 80.005 - 16.666 = 63.339

18) 70.002 - 66.514 = 3.488

19) 90.006 - 79.244 = 10.762

20) 60.005 - 13.046 = 46.959

Risposte

1. **33.778**
2. **9.641**
3. **15.928**
4. **5.406**
5. **3.238**
6. **39.030**
7. **12.274**
8. **27.973**
9. **32.894**
10. **26.032**
11. **5.596**
12. **4.685**
13. **5.412**
14. **75.196**
15. **3.925**
16. **4.508**
17. **63.339**
18. **3.488**
19. **10.762**
20. **46.959**

1-10	95	90	85	80	75	70	65	60	55	50
11-20	45	40	35	30	25	20	15	10	5	0

Sottrazione con gli zeri

Nome:

Usa la sottrazione per risolvere i seguenti problemi.

5.596	26.032	3.238	27.973
5.406	12.274	33.778	39.030
9.641	15.928	32.894	4.685

1) 50.009 - 16.231

2) 20.006 - 10.365

3) 90.002 - 74.074

4) 20.007 - 14.601

5) 60.002 - 56.764

6) 80.004 - 40.974

7) 80.005 - 67.731

8) 30.009 - 2.036

9) 50.008 - 17.114

10) 50.004 - 23.972

11) 10.002 - 4.406

12) 80.005 - 75.320

Risposte

1. _____
2. _____
3. _____
4. _____
5. _____
6. _____
7. _____
8. _____
9. _____
10. _____
11. _____
12. _____

1-10	92	83	75	67	58	50	42	33	25	17
11-12	8	0								

Sottrazione con gli zeri

Nome:

Usa la sottrazione per risolvere i seguenti problemi.

1) 80.002
- 54.453

2) 30.004
- 25.016

3) 40.007
- 23.036

4) 90.001
- 22.923

5) 40.005
- 23.516

6) 80.004
- 7.979

7) 70.001
- 26.319

8) 40.005
- 16.114

9) 10.003
- 680

10) 80.004
- 7.098

11) 20.003
- 18.237

12) 70.003
- 52.999

13) 60.007
- 33.478

14) 30.004
- 969

15) 40.007
- 16.174

16) 50.009
- 1.388

17) 40.001
- 21.590

18) 60.005
- 45.952

19) 50.008
- 4.663

20) 70.007
- 47.015

Risposte

1. _____
2. _____
3. _____
4. _____
5. _____
6. _____
7. _____
8. _____
9. _____
10. _____
11. _____
12. _____
13. _____
14. _____
15. _____
16. _____
17. _____
18. _____
19. _____
20. _____

1-10	95	90	85	80	75	70	65	60	55	50
11-20	45	40	35	30	25	20	15	10	5	0

Sottrazione con gli zeri

Nome: **Soluzioni**

Usa la sottrazione per risolvere i seguenti problemi.

1) 80.002 - 54.453 = 25.549

2) 30.004 - 25.016 = 4.988

3) 40.007 - 23.036 = 16.971

4) 90.001 - 22.923 = 67.078

5) 40.005 - 23.516 = 16.489

6) 80.004 - 7.979 = 72.025

7) 70.001 - 26.319 = 43.682

8) 40.005 - 16.114 = 23.891

9) 10.003 - 680 = 9.323

10) 80.004 - 7.098 = 72.906

11) 20.003 - 18.237 = 1.766

12) 70.003 - 52.999 = 17.004

13) 60.007 - 33.478 = 26.529

14) 30.004 - 969 = 29.035

15) 40.007 - 16.174 = 23.833

16) 50.009 - 1.388 = 48.621

17) 40.001 - 21.590 = 18.411

18) 60.005 - 45.952 = 14.053

19) 50.008 - 4.663 = 45.345

20) 70.007 - 47.015 = 22.992

Risposte

1. 25.549
2. 4.988
3. 16.971
4. 67.078
5. 16.489
6. 72.025
7. 43.682
8. 23.891
9. 9.323
10. 72.906
11. 1.766
12. 17.004
13. 26.529
14. 29.035
15. 23.833
16. 48.621
17. 18.411
18. 14.053
19. 45.345
20. 22.992

1-10	95	90	85	80	75	70	65	60	55	50
11-20	45	40	35	30	25	20	15	10	5	0

Sottrazione con gli zeri

Nome:

Usa la sottrazione per risolvere i seguenti problemi.

43.682	72.906	9.323	1.766
25.549	17.004	16.489	72.025
67.078	23.891	4.988	16.971

1) 80.002 - 54.453

2) 30.004 - 25.016

3) 40.007 - 23.036

4) 90.001 - 22.923

5) 40.005 - 23.516

6) 80.004 - 7.979

7) 70.001 - 26.319

8) 40.005 - 16.114

9) 10.003 - 680

10) 80.004 - 7.098

11) 20.003 - 18.237

12) 70.003 - 52.999

Risposte

1. _____
2. _____
3. _____
4. _____
5. _____
6. _____
7. _____
8. _____
9. _____
10. _____
11. _____
12. _____

1-10	92	83	75	67	58	50	42	33	25	17
11-12	8	0								

Sottrazione con gli zeri

Nome:

Usa la sottrazione per risolvere i seguenti problemi.

1) 90.006 - 77.914

2) 30.006 - 3.623

3) 90.005 - 5.664

4) 70.001 - 15.821

5) 20.005 - 10.312

6) 50.001 - 25.754

7) 40.001 - 27.738

8) 40.006 - 17.337

9) 40.004 - 6.580

10) 80.008 - 79.963

11) 20.005 - 18.823

12) 40.009 - 7.145

13) 90.002 - 77.548

14) 60.006 - 58.335

15) 40.005 - 20.097

16) 60.002 - 15.765

17) 80.004 - 61.460

18) 50.003 - 8.218

19) 30.008 - 11.577

20) 40.001 - 7.425

Risposte

1. _____
2. _____
3. _____
4. _____
5. _____
6. _____
7. _____
8. _____
9. _____
10. _____
11. _____
12. _____
13. _____
14. _____
15. _____
16. _____
17. _____
18. _____
19. _____
20. _____

1-10	95	90	85	80	75	70	65	60	55	50
11-20	45	40	35	30	25	20	15	10	5	0

Sottrazione con gli zeri

Nome: **Soluzioni**

Usa la sottrazione per risolvere i seguenti problemi.

1) 90.006 - 77.914 = 12.092

2) 30.006 - 3.623 = 26.383

3) 90.005 - 5.664 = 84.341

4) 70.001 - 15.821 = 54.180

5) 20.005 - 10.312 = 9.693

6) 50.001 - 25.754 = 24.247

7) 40.001 - 27.738 = 12.263

8) 40.006 - 17.337 = 22.669

9) 40.004 - 6.580 = 33.424

10) 80.008 - 79.963 = 45

11) 20.005 - 18.823 = 1.182

12) 40.009 - 7.145 = 32.864

13) 90.002 - 77.548 = 12.454

14) 60.006 - 58.335 = 1.671

15) 40.005 - 20.097 = 19.908

16) 60.002 - 15.765 = 44.237

17) 80.004 - 61.460 = 18.544

18) 50.003 - 8.218 = 41.785

19) 30.008 - 11.577 = 18.431

20) 40.001 - 7.425 = 32.576

Risposte

1. **12.092**
2. **26.383**
3. **84.341**
4. **54.180**
5. **9.693**
6. **24.247**
7. **12.263**
8. **22.669**
9. **33.424**
10. **45**
11. **1.182**
12. **32.864**
13. **12.454**
14. **1.671**
15. **19.908**
16. **44.237**
17. **18.544**
18. **41.785**
19. **18.431**
20. **32.576**

1-10	95	90	85	80	75	70	65	60	55	50
11-20	45	40	35	30	25	20	15	10	5	0

Sottrazione con gli zeri

Nome:

Usa la sottrazione per risolvere i seguenti problemi.

33.424	45	24.247	1.182
9.693	32.864	12.092	12.263
26.383	54.180	22.669	84.341

1) 90.006 - 77.914

2) 30.006 - 3.623

3) 90.005 - 5.664

4) 70.001 - 15.821

5) 20.005 - 10.312

6) 50.001 - 25.754

7) 40.001 - 27.738

8) 40.006 - 17.337

9) 40.004 - 6.580

10) 80.008 - 79.963

11) 20.005 - 18.823

12) 40.009 - 7.145

Risposte

1. _____
2. _____
3. _____
4. _____
5. _____
6. _____
7. _____
8. _____
9. _____
10. _____
11. _____
12. _____

1-10	92	83	75	67	58	50	42	33	25	17
11-12	8	0								

Sottrazione con gli zeri

Nome:

Usa la sottrazione per risolvere i seguenti problemi.

1) 60.005 - 49.425

2) 60.009 - 41.683

3) 70.001 - 8.816

4) 30.001 - 19.245

5) 30.007 - 23.141

6) 20.001 - 2.291

7) 90.006 - 71.344

8) 30.009 - 2.555

9) 20.005 - 8.860

10) 90.006 - 31.393

11) 30.005 - 18.508

12) 30.003 - 21.144

13) 40.005 - 31.214

14) 10.003 - 5.985

15) 10.004 - 4.392

16) 70.001 - 56.454

17) 10.009 - 8.070

18) 40.001 - 7.109

19) 50.003 - 7.572

20) 60.001 - 59.302

Risposte

1. _____
2. _____
3. _____
4. _____
5. _____
6. _____
7. _____
8. _____
9. _____
10. _____
11. _____
12. _____
13. _____
14. _____
15. _____
16. _____
17. _____
18. _____
19. _____
20. _____

1-10	95	90	85	80	75	70	65	60	55	50
11-20	45	40	35	30	25	20	15	10	5	0

Sottrazione con gli zeri

Nome: **Soluzioni**

Usa la sottrazione per risolvere i seguenti problemi.

1) 60.005 - 49.425 = 10.580

2) 60.009 - 41.683 = 18.326

3) 70.001 - 8.816 = 61.185

4) 30.001 - 19.245 = 10.756

5) 30.007 - 23.141 = 6.866

6) 20.001 - 2.291 = 17.710

7) 90.006 - 71.344 = 18.662

8) 30.009 - 2.555 = 27.454

9) 20.005 - 8.860 = 11.145

10) 90.006 - 31.393 = 58.613

11) 30.005 - 18.508 = 11.497

12) 30.003 - 21.144 = 8.859

13) 40.005 - 31.214 = 8.791

14) 10.003 - 5.985 = 4.018

15) 10.004 - 4.392 = 5.612

16) 70.001 - 56.454 = 13.547

17) 10.009 - 8.070 = 1.939

18) 40.001 - 7.109 = 32.892

19) 50.003 - 7.572 = 42.431

20) 60.001 - 59.302 = 699

Risposte

1. **10.580**
2. **18.326**
3. **61.185**
4. **10.756**
5. **6.866**
6. **17.710**
7. **18.662**
8. **27.454**
9. **11.145**
10. **58.613**
11. **11.497**
12. **8.859**
13. **8.791**
14. **4.018**
15. **5.612**
16. **13.547**
17. **1.939**
18. **32.892**
19. **42.431**
20. **699**

1-10	95	90	85	80	75	70	65	60	55	50
11-20	45	40	35	30	25	20	15	10	5	0

Sottrazione con gli zeri

Nome:

Usa la sottrazione per risolvere i seguenti problemi.

10.756	18.662	18.326	6.866
61.185	27.454	11.497	11.145
17.710	8.859	10.580	58.613

1) 60.005
- 49.425

2) 60.009
- 41.683

3) 70.001
- 8.816

4) 30.001
- 19.245

5) 30.007
- 23.141

6) 20.001
- 2.291

7) 90.006
- 71.344

8) 30.009
- 2.555

9) 20.005
- 8.860

10) 90.006
- 31.393

11) 30.005
- 18.508

12) 30.003
- 21.144

Risposte

1. _____
2. _____
3. _____
4. _____
5. _____
6. _____
7. _____
8. _____
9. _____
10. _____
11. _____
12. _____

1-10	92	83	75	67	58	50	42	33	25	17
11-12	8	0								

Sottrazione con gli zeri

Nome:

Usa la sottrazione per risolvere i seguenti problemi.

1) 70.005
- 50.791

2) 50.007
- 5.840

3) 40.001
- 9.942

4) 90.007
- 28.302

5) 70.001
- 14.994

6) 80.009
- 51.013

7) 20.007
- 19.473

8) 70.008
- 10.080

9) 20.008
- 16.304

10) 80.008
- 30.944

11) 50.003
- 38.481

12) 60.006
- 24.297

13) 20.002
- 11.821

14) 70.001
- 42.390

15) 70.005
- 28.878

16) 70.005
- 46.471

17) 40.002
- 12.858

18) 40.008
- 1.200

19) 90.005
- 27.350

20) 50.002
- 23.189

Risposte

1. _____
2. _____
3. _____
4. _____
5. _____
6. _____
7. _____
8. _____
9. _____
10. _____
11. _____
12. _____
13. _____
14. _____
15. _____
16. _____
17. _____
18. _____
19. _____
20. _____

1-10	95	90	85	80	75	70	65	60	55	50
11-20	45	40	35	30	25	20	15	10	5	0

Sottrazione con gli zeri

Nome: **Soluzioni**

Usa la sottrazione per risolvere i seguenti problemi.

1) 70.005 - 50.791 = 19.214

2) 50.007 - 5.840 = 44.167

3) 40.001 - 9.942 = 30.059

4) 90.007 - 28.302 = 61.705

5) 70.001 - 14.994 = 55.007

6) 80.009 - 51.013 = 28.996

7) 20.007 - 19.473 = 534

8) 70.008 - 10.080 = 59.928

9) 20.008 - 16.304 = 3.704

10) 80.008 - 30.944 = 49.064

11) 50.003 - 38.481 = 11.522

12) 60.006 - 24.297 = 35.709

13) 20.002 - 11.821 = 8.181

14) 70.001 - 42.390 = 27.611

15) 70.005 - 28.878 = 41.127

16) 70.005 - 46.471 = 23.534

17) 40.002 - 12.858 = 27.144

18) 40.008 - 1.200 = 38.808

19) 90.005 - 27.350 = 62.655

20) 50.002 - 23.189 = 26.813

Risposte

1. **19.214**
2. **44.167**
3. **30.059**
4. **61.705**
5. **55.007**
6. **28.996**
7. **534**
8. **59.928**
9. **3.704**
10. **49.064**
11. **11.522**
12. **35.709**
13. **8.181**
14. **27.611**
15. **41.127**
16. **23.534**
17. **27.144**
18. **38.808**
19. **62.655**
20. **26.813**

1-10	95	90	85	80	75	70	65	60	55	50
11-20	45	40	35	30	25	20	15	10	5	0

Sottrazione con gli zeri

Nome:

Usa la sottrazione per risolvere i seguenti problemi.

49.064	19.214	534	55.007
61.705	59.928	11.522	28.996
35.709	44.167	3.704	30.059

1) 70.005
- 50.791

2) 50.007
- 5.840

3) 40.001
- 9.942

4) 90.007
- 28.302

5) 70.001
- 14.994

6) 80.009
- 51.013

7) 20.007
- 19.473

8) 70.008
- 10.080

9) 20.008
- 16.304

10) 80.008
- 30.944

11) 50.003
- 38.481

12) 60.006
- 24.297

Risposte

1. _____
2. _____
3. _____
4. _____
5. _____
6. _____
7. _____
8. _____
9. _____
10. _____
11. _____
12. _____

1-10	92	83	75	67	58	50	42	33	25	17
11-12	8	0								

Sottrazione con gli zeri

Nome:

Usa la sottrazione per risolvere i seguenti problemi.

1) 60.009
- 59.735

2) 20.003
- 3.030

3) 20.006
- 7.664

4) 50.006
- 28.536

5) 60.003
- 34.398

6) 30.008
- 10.036

7) 30.009
- 17.309

8) 10.007
- 3.060

9) 70.008
- 65.660

10) 30.003
- 9.683

11) 60.008
- 14.519

12) 10.001
- 8.022

13) 20.009
- 14.998

14) 40.008
- 28.442

15) 40.002
- 38.950

16) 60.004
- 3.265

17) 40.003
- 11.751

18) 60.006
- 60.005

19) 30.008
- 12.775

20) 70.001
- 38.630

Risposte

1. _____
2. _____
3. _____
4. _____
5. _____
6. _____
7. _____
8. _____
9. _____
10. _____
11. _____
12. _____
13. _____
14. _____
15. _____
16. _____
17. _____
18. _____
19. _____
20. _____

1-10	95	90	85	80	75	70	65	60	55	50
11-20	45	40	35	30	25	20	15	10	5	0

Sottrazione con gli zeri

Nome: **Soluzioni**

Usa la sottrazione per risolvere i seguenti problemi.

1) 60.009 - 59.735 = 274

2) 20.003 - 3.030 = 16.973

3) 20.006 - 7.664 = 12.342

4) 50.006 - 28.536 = 21.470

5) 60.003 - 34.398 = 25.605

6) 30.008 - 10.036 = 19.972

7) 30.009 - 17.309 = 12.700

8) 10.007 - 3.060 = 6.947

9) 70.008 - 65.660 = 4.348

10) 30.003 - 9.683 = 20.320

11) 60.008 - 14.519 = 45.489

12) 10.001 - 8.022 = 1.979

13) 20.009 - 14.998 = 5.011

14) 40.008 - 28.442 = 11.566

15) 40.002 - 38.950 = 1.052

16) 60.004 - 3.265 = 56.739

17) 40.003 - 11.751 = 28.252

18) 60.006 - 60.005 = 1

19) 30.008 - 12.775 = 17.233

20) 70.001 - 38.630 = 31.371

Risposte

1. 274
2. 16.973
3. 12.342
4. 21.470
5. 25.605
6. 19.972
7. 12.700
8. 6.947
9. 4.348
10. 20.320
11. 45.489
12. 1.979
13. 5.011
14. 11.566
15. 1.052
16. 56.739
17. 28.252
18. 1
19. 17.233
20. 31.371

1-10	95	90	85	80	75	70	65	60	55	50
11-20	45	40	35	30	25	20	15	10	5	0

Sottrazione con gli zeri

Nome:

Usa la sottrazione per risolvere i seguenti problemi.

19.972	6.947	45.489	25.605
12.342	21.470	12.700	20.320
16.973	274	1.979	4.348

1) 60.009 - 59.735

2) 20.003 - 3.030

3) 20.006 - 7.664

4) 50.006 - 28.536

5) 60.003 - 34.398

6) 30.008 - 10.036

7) 30.009 - 17.309

8) 10.007 - 3.060

9) 70.008 - 65.660

10) 30.003 - 9.683

11) 60.008 - 14.519

12) 10.001 - 8.022

Risposte

1. _____
2. _____
3. _____
4. _____
5. _____
6. _____
7. _____
8. _____
9. _____
10. _____
11. _____
12. _____

1-10	92	83	75	67	58	50	42	33	25	17
11-12	8	0								

Sottrazione con gli zeri

Nome:

Usa la sottrazione per risolvere i seguenti problemi.

1) 70.001
- 18.159

2) 50.008
- 24.468

3) 20.006
- 14.810

4) 10.008
- 8.735

5) 20.003
- 12.082

6) 70.009
- 23.369

7) 90.008
- 85.003

8) 10.009
- 8.290

9) 50.008
- 25.413

10) 20.005
- 7.414

11) 90.004
- 25.730

12) 70.008
- 51.082

13) 40.009
- 25.660

14) 30.008
- 24.654

15) 50.003
- 13.898

16) 60.005
- 35.123

17) 90.005
- 67.062

18) 50.004
- 25.212

19) 20.004
- 18.690

20) 60.002
- 35.014

Risposte

1. _____
2. _____
3. _____
4. _____
5. _____
6. _____
7. _____
8. _____
9. _____
10. _____
11. _____
12. _____
13. _____
14. _____
15. _____
16. _____
17. _____
18. _____
19. _____
20. _____

1-10	95	90	85	80	75	70	65	60	55	50
11-20	45	40	35	30	25	20	15	10	5	0

Sottrazione con gli zeri

Nome: **Soluzioni**

Usa la sottrazione per risolvere i seguenti problemi.

1) 70.001 - 18.159 = 51.842

2) 50.008 - 24.468 = 25.540

3) 20.006 - 14.810 = 5.196

4) 10.008 - 8.735 = 1.273

5) 20.003 - 12.082 = 7.921

6) 70.009 - 23.369 = 46.640

7) 90.008 - 85.003 = 5.005

8) 10.009 - 8.290 = 1.719

9) 50.008 - 25.413 = 24.595

10) 20.005 - 7.414 = 12.591

11) 90.004 - 25.730 = 64.274

12) 70.008 - 51.082 = 18.926

13) 40.009 - 25.660 = 14.349

14) 30.008 - 24.654 = 5.354

15) 50.003 - 13.898 = 36.105

16) 60.005 - 35.123 = 24.882

17) 90.005 - 67.062 = 22.943

18) 50.004 - 25.212 = 24.792

19) 20.004 - 18.690 = 1.314

20) 60.002 - 35.014 = 24.988

Risposte

1. **51.842**
2. **25.540**
3. **5.196**
4. **1.273**
5. **7.921**
6. **46.640**
7. **5.005**
8. **1.719**
9. **24.595**
10. **12.591**
11. **64.274**
12. **18.926**
13. **14.349**
14. **5.354**
15. **36.105**
16. **24.882**
17. **22.943**
18. **24.792**
19. **1.314**
20. **24.988**

1-10	95	90	85	80	75	70	65	60	55	50
11-20	45	40	35	30	25	20	15	10	5	0

Sottrazione con gli zeri

Nome:

Usa la sottrazione per risolvere i seguenti problemi.

51.842	46.640	24.595	25.540
7.921	1.719	5.005	64.274
12.591	5.196	1.273	18.926

1) 70.001 - 18.159

2) 50.008 - 24.468

3) 20.006 - 14.810

4) 10.008 - 8.735

5) 20.003 - 12.082

6) 70.009 - 23.369

7) 90.008 - 85.003

8) 10.009 - 8.290

9) 50.008 - 25.413

10) 20.005 - 7.414

11) 90.004 - 25.730

12) 70.008 - 51.082

Risposte

1. _____
2. _____
3. _____
4. _____
5. _____
6. _____
7. _____
8. _____
9. _____
10. _____
11. _____
12. _____

1-10	92	83	75	67	58	50	42	33	25	17
11-12	8	0								

Sottrazione con gli zeri

Nome:

Usa la sottrazione per risolvere i seguenti problemi.

1) 90.008
- 46.262

2) 80.004
- 57.613

3) 40.001
- 33.879

4) 70.003
- 25.457

5) 80.009
- 39.347

6) 20.001
- 7.699

7) 30.008
- 12.137

8) 90.002
- 4.170

9) 90.006
- 82.016

10) 10.007
- 7.735

11) 20.003
- 18.707

12) 70.007
- 52.086

13) 10.001
- 1.223

14) 50.009
- 5.013

15) 40.002
- 26.803

16) 60.008
- 40.096

17) 20.001
- 8.623

18) 40.008
- 12.380

19) 10.007
- 8.237

20) 70.002
- 53.155

Risposte

1. _____
2. _____
3. _____
4. _____
5. _____
6. _____
7. _____
8. _____
9. _____
10. _____
11. _____
12. _____
13. _____
14. _____
15. _____
16. _____
17. _____
18. _____
19. _____
20. _____

1-10	95	90	85	80	75	70	65	60	55	50
11-20	45	40	35	30	25	20	15	10	5	0

Sottrazione con gli zeri

Nome: **Soluzioni**

Usa la sottrazione per risolvere i seguenti problemi.

1) 90.008 - 46.262 = 43.746

2) 80.004 - 57.613 = 22.391

3) 40.001 - 33.879 = 6.122

4) 70.003 - 25.457 = 44.546

5) 80.009 - 39.347 = 40.662

6) 20.001 - 7.699 = 12.302

7) 30.008 - 12.137 = 17.871

8) 90.002 - 4.170 = 85.832

9) 90.006 - 82.016 = 7.990

10) 10.007 - 7.735 = 2.272

11) 20.003 - 18.707 = 1.296

12) 70.007 - 52.086 = 17.921

13) 10.001 - 1.223 = 8.778

14) 50.009 - 5.013 = 44.996

15) 40.002 - 26.803 = 13.199

16) 60.008 - 40.096 = 19.912

17) 20.001 - 8.623 = 11.378

18) 40.008 - 12.380 = 27.628

19) 10.007 - 8.237 = 1.770

20) 70.002 - 53.155 = 16.847

Risposte

1. **43.746**
2. **22.391**
3. **6.122**
4. **44.546**
5. **40.662**
6. **12.302**
7. **17.871**
8. **85.832**
9. **7.990**
10. **2.272**
11. **1.296**
12. **17.921**
13. **8.778**
14. **44.996**
15. **13.199**
16. **19.912**
17. **11.378**
18. **27.628**
19. **1.770**
20. **16.847**

1-10	95	90	85	80	75	70	65	60	55	50
11-20	45	40	35	30	25	20	15	10	5	0

Sottrazione con gli zeri

Nome:

Usa la sottrazione per risolvere i seguenti problemi.

7.990	1.296	2.272	17.921
40.662	12.302	44.546	85.832
6.122	17.871	22.391	43.746

1) 90.008
- 46.262

2) 80.004
- 57.613

3) 40.001
- 33.879

4) 70.003
- 25.457

5) 80.009
- 39.347

6) 20.001
- 7.699

7) 30.008
- 12.137

8) 90.002
- 4.170

9) 90.006
- 82.016

10) 10.007
- 7.735

11) 20.003
- 18.707

12) 70.007
- 52.086

Risposte

1. _____
2. _____
3. _____
4. _____
5. _____
6. _____
7. _____
8. _____
9. _____
10. _____
11. _____
12. _____

1-10	92	83	75	67	58	50	42	33	25	17
11-12	8	0								