Orologi abbinati

Nome:

Abbina l'orologio analogico all'orologio digitale.

1) 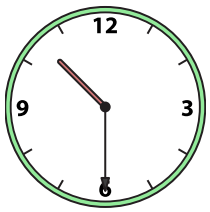

2) 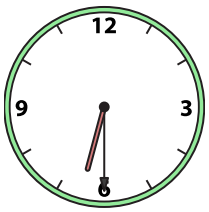

3) 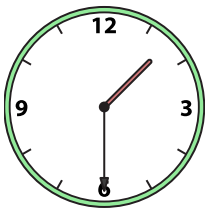

4) 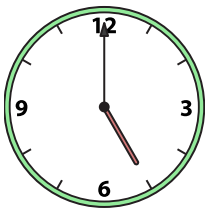

5) 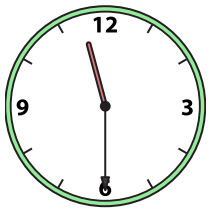

6) 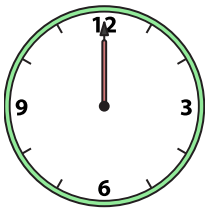

7) 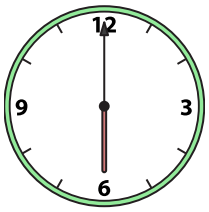

8) 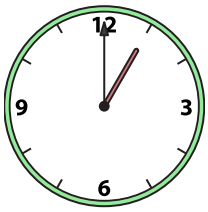

9) 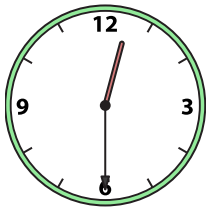

10) 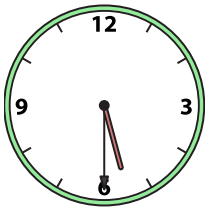

11) 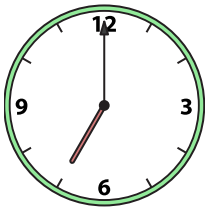

12) 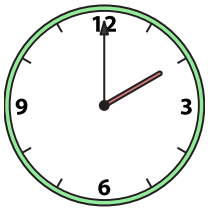

13) 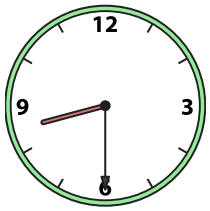

14) 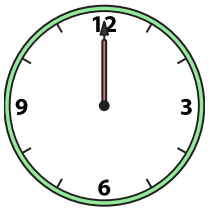

15) 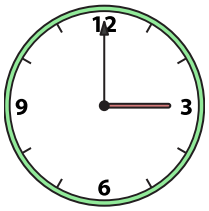

16) 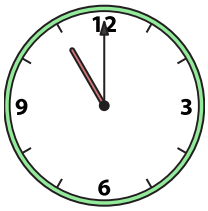

A. 6:00 B. 1:30 C. 6:30 D. 12:00

E. 2:00 F. 12:30 G. 10:30 H. 1:00

I. 8:30 J. 5:30 K. 11:00 L. 5:00

M. 12:00 N. 7:00 O. 3:00 P. 11:30

Risposte

1. _____
2. _____
3. _____
4. _____
5. _____
6. _____
7. _____
8. _____
9. _____
10. _____
11. _____
12. _____
13. _____
14. _____
15. _____
16. _____

1-10	94	88	81	75	69	63	56	50	44	38
11-16	31	25	19	13	6	0				

Orologi abbinati

Nome: **Soluzioni**

Abbina l'orologio analogico all'orologio digitale.

1) 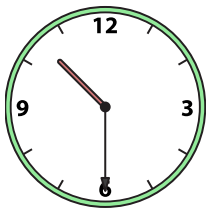
2) 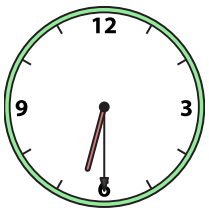
3) 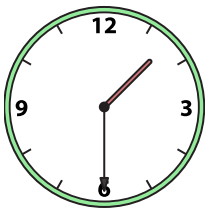
4) 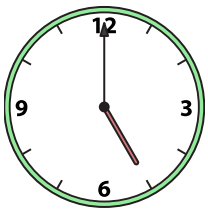

5) 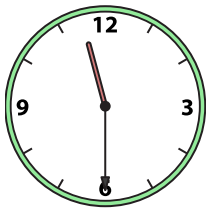
6) 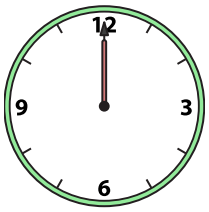
7) 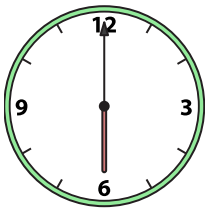
8) 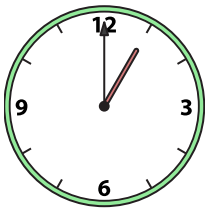

9) 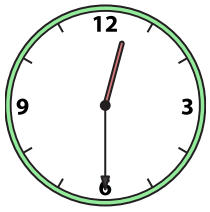
10) 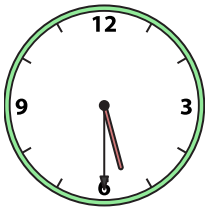
11) 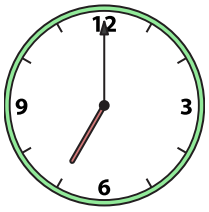
12) 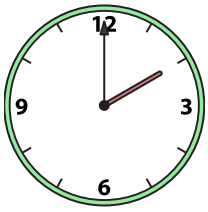

13) 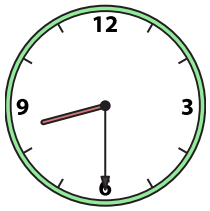
14) 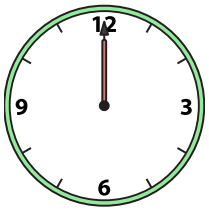
15) 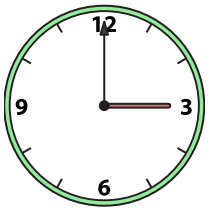
16) 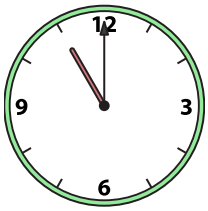

A. 6:00
B. 1:30
C. 6:30
D. 12:00
E. 2:00
F. 12:30
G. 10:30
H. 1:00
I. 8:30
J. 5:30
K. 11:00
L. 5:00
M. 12:00
N. 7:00
O. 3:00
P. 11:30

Risposte

1. G
2. C
3. B
4. L
5. P
6. D
7. A
8. H
9. F
10. J
11. N
12. E
13. I
14. M
15. O
16. K

1-10	94	88	81	75	69	63	56	50	44	38
11-16	31	25	19	13	6	0				